www.xtrapapers.com

AQA

A-level
GEOGRAPHY

Paper 2 Human geography

Insert

This insert contains:

- Figures 5a and 5b for use with Question 3
- Figures 7a and 7b for use with Question 4

www.xtrapapers.com

Figure 5a

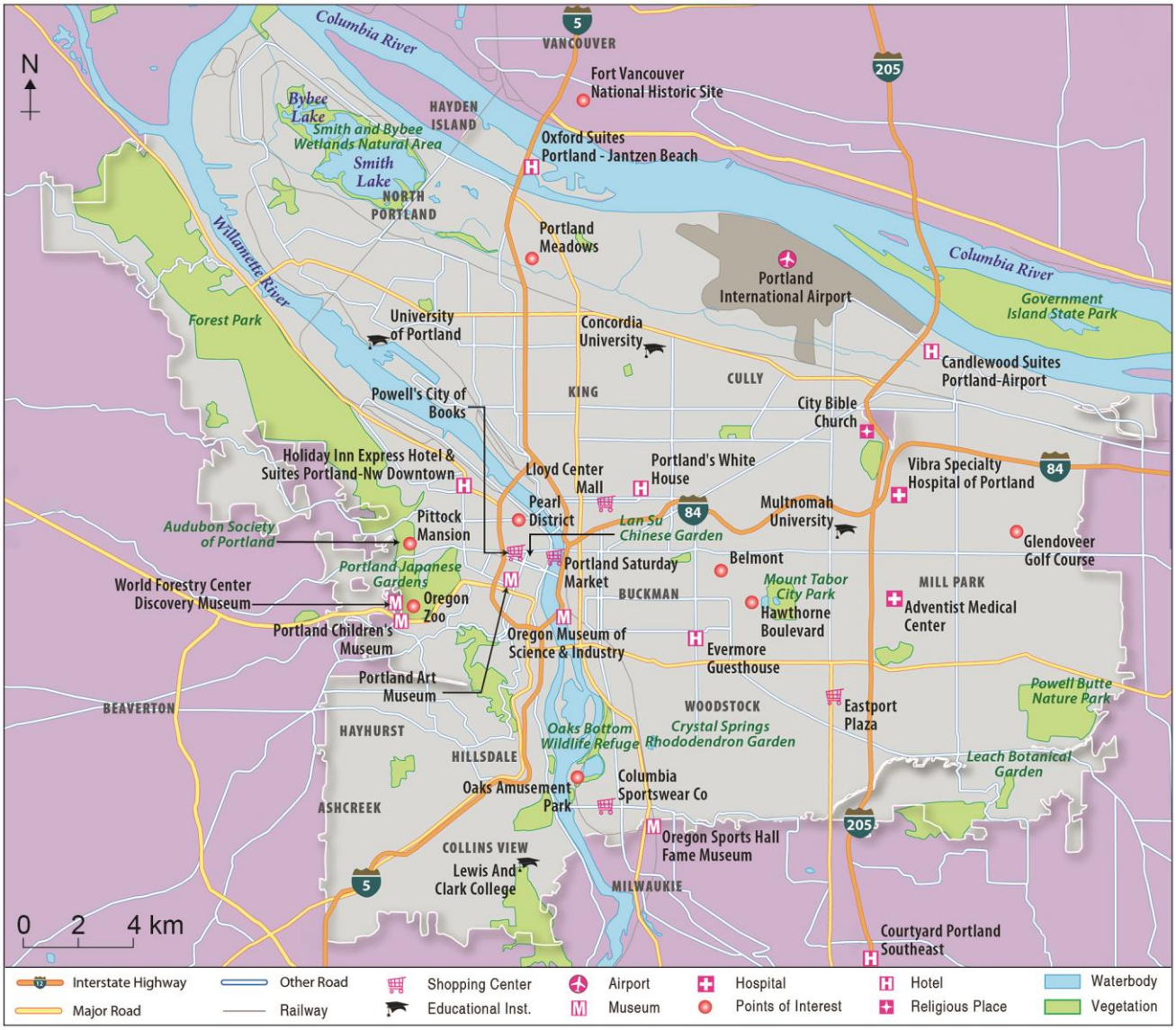

www.xtrapapers.com

Figure 5b

[Map showing temperatures in Portland cannot be reproduced here due to third-party copyright restrictions.]

www.xtrapapers.com

Figure 7a

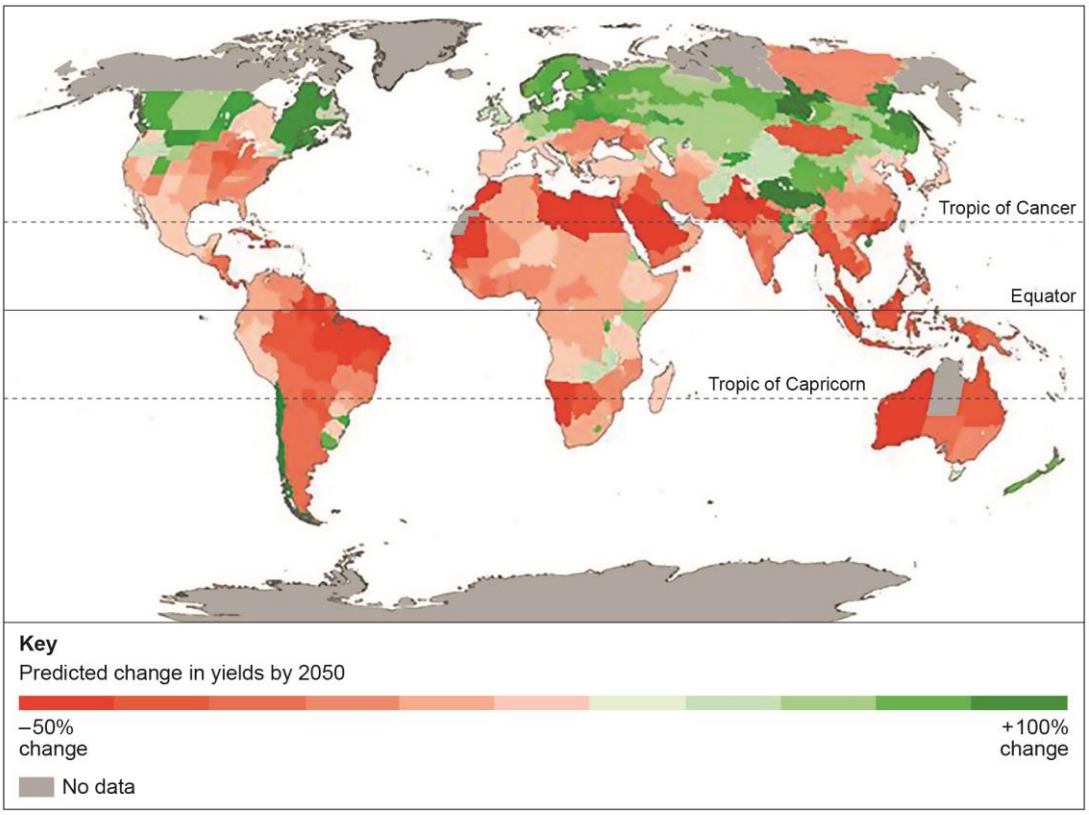

Figure 7b

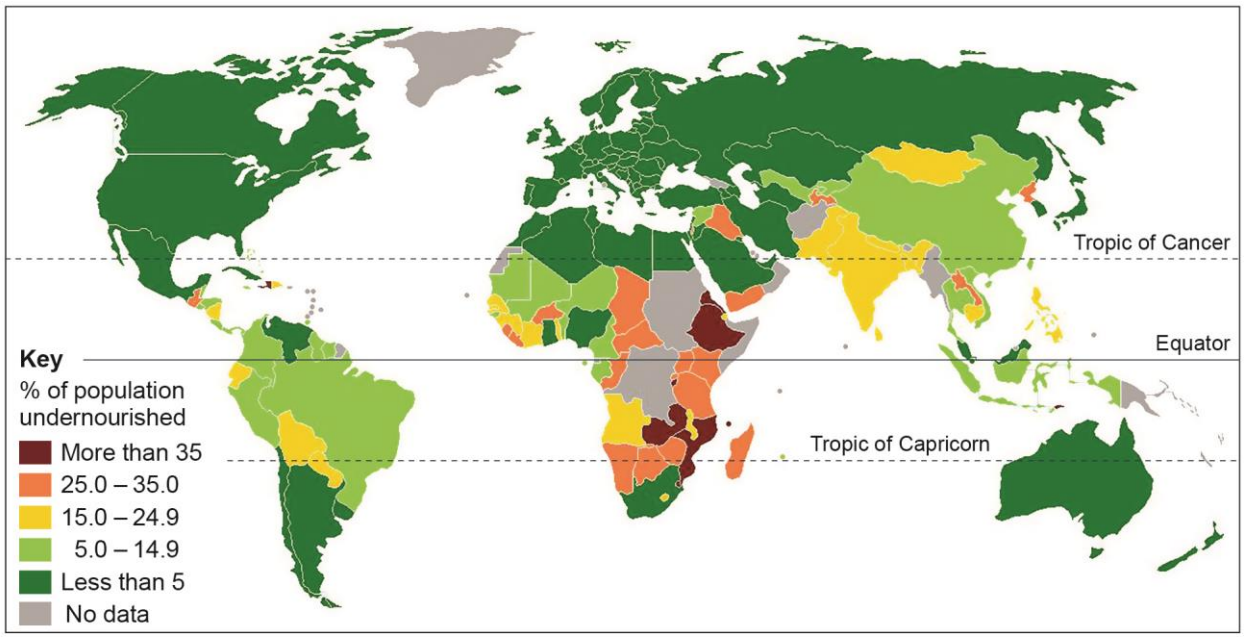

END OF SOURCES

Copyright information

For confidentiality purposes, from the November 2015 examination series, acknowledgements of third party copyright material will be published in a separate booklet rather than including them on the examination paper or support materials. This booklet is published after each examination series and is available for free download from www.aqa.org.uk after the live examination series.

Permission to reproduce all copyright material has been applied for. In some cases, efforts to contact copyright-holders may have been unsuccessful and AQA will be happy to rectify any omissions of acknowledgements. If you have any queries please contact the Copyright Team, AQA, Stag Hill House, Guildford, GU2 7XJ.

Copyright © 2018 AQA and its licensors. All rights reserved.