www.xtrapapers.com

AQA

Please write clearly in block capitals.

Centre number | | | | | | Candidate number | | | | |

Surname _____

Forename(s) _____

Candidate signature _____

A-level
PHYSICS

Paper 2

Wednesday 21 June 2017 Morning Time allowed: 2 hours

Materials

For this paper you must have:
- a pencil and a ruler
- a scientific calculator
- a Data and Formulae booklet.

Instructions
- Use black ink or black ball-point pen.
- Fill in the boxes at the top of this page.
- Answer **all** questions.
- You must answer the questions in the spaces provided. Do not write outside the box around each page or on blank pages.
- Do all rough work in this book. Cross through any work you do not want to be marked.
- Show all your working.

Information
- The marks for questions are shown in brackets.
- The maximum mark for this paper is 85.
- You are expected to use a scientific calculator where appropriate.
- A Data and Formulae Booklet is provided as a loose insert.

For Examiner's Use	
Question	Mark
1	
2	
3	
4	
5	
6	
7	
8–32	
TOTAL	

www.xtrapapers.com

Do not write outside the box

Section A

Answer **all** questions in this section.

0 1 . 1

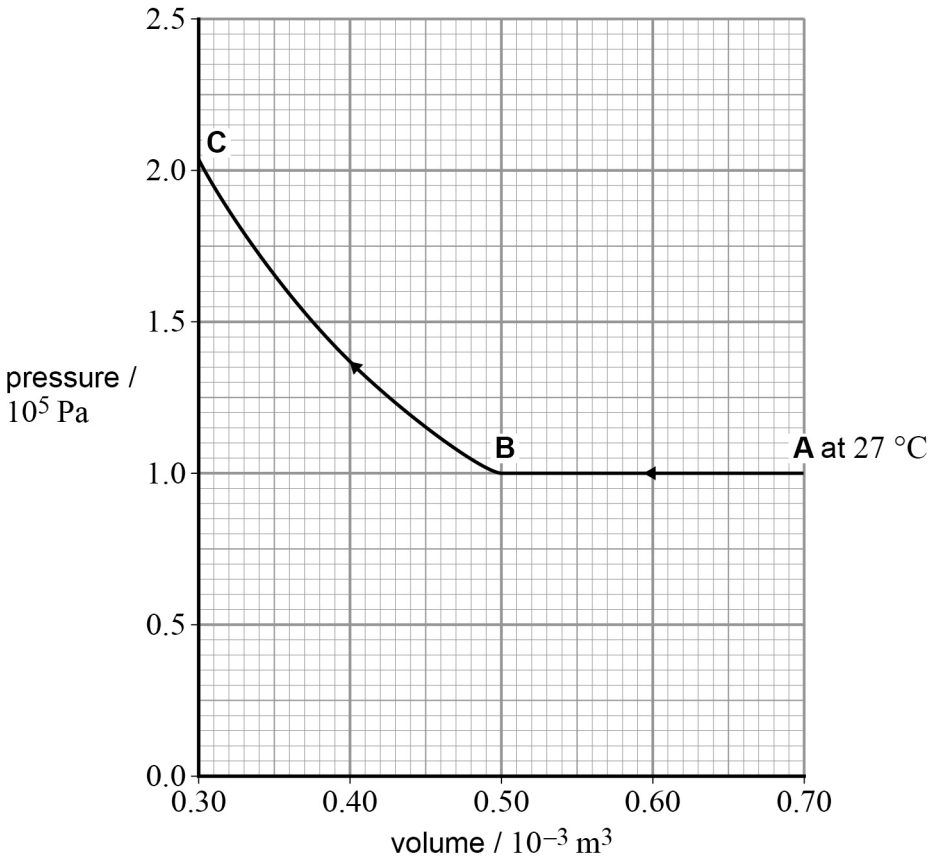

Figure 1

A number of assumptions are made when explaining the behaviour of a gas using the molecular kinetic theory model.

State **one** assumption about the size of molecules.

[1 mark]

_____

_____

_____

Figure 1 shows how the pressure changes with volume for a fixed mass of an ideal gas.

At **A** the temperature of the gas is 27 °C. The gas then undergoes two changes, one from **A** to **B** and then one from **B** to **C**.

www.xtrapapers.com

Do not write outside the box

0 1 . 2 Calculate the number of gas molecules trapped in the cylinder using information from the initial situation at **A**.

[2 marks]

number of molecules = _____

0 1 . 3 Calculate, in K, the change in temperature of the gas during the compression that occurs between **A** and **B**.

[2 marks]

change in temperature = _____ K

0 1 . 4 Deduce whether the temperature of the gas changes during the compression from **B** to **C**.

[2 marks]

_____

_____

Question 1 continues on the next page

www.xtrapapers.com

Do not write outside the box

0 1 . 5 Compare the work done on the gas during the change from **A** to **B** with that from **B** to **C** on **Figure 1**.

[3 marks]

10

www.xtrapapers.com

Do not write outside the box

Turn over for the next question

DO NOT WRITE ON THIS PAGE
ANSWER IN THE SPACES PROVIDED

www.xtrapapers.com

Do not write outside the box

0 2

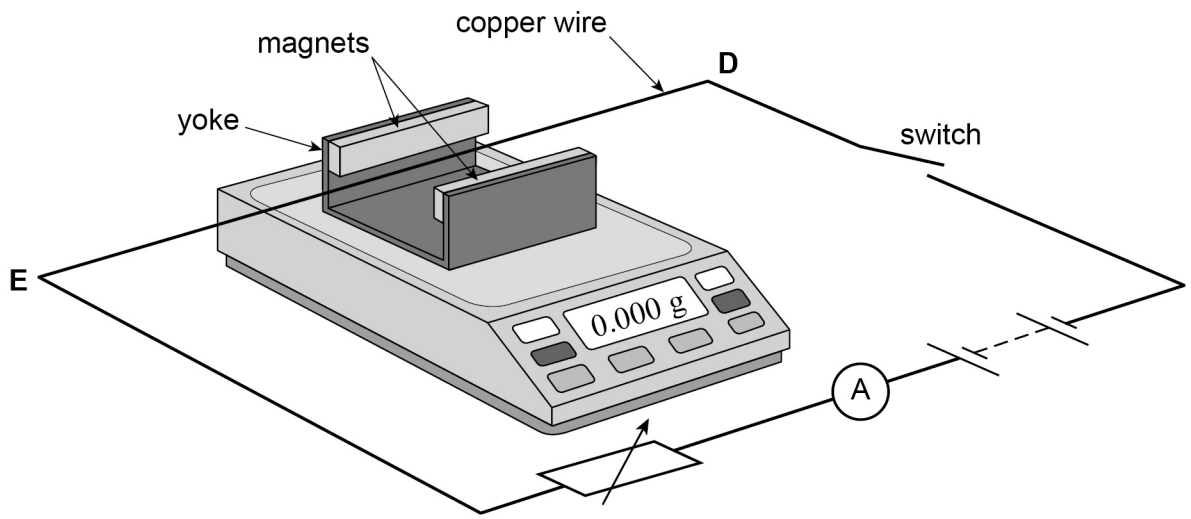

Figure 2

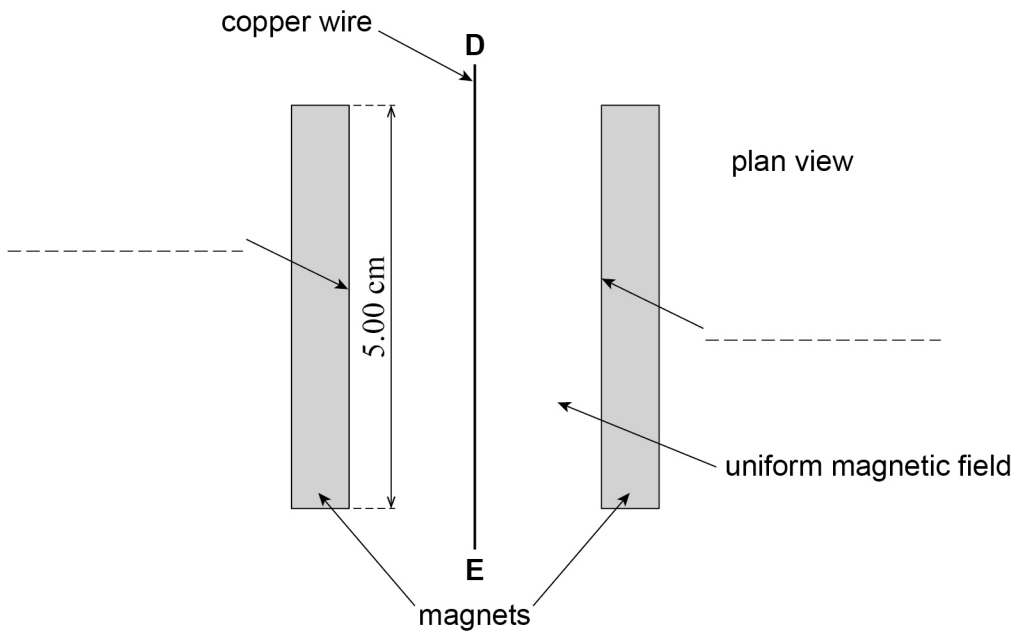

Figure 3

Figure 2 shows two magnets, supported on a yoke, placed on an electronic balance.

The magnets produce a uniform horizontal magnetic field in the region between them. A copper wire **DE** is connected in the circuit shown in **Figure 2** and is clamped horizontally at right angles to the magnetic field.

Figure 3 shows a simplified plan view of the copper wire and magnets.

When the apparatus is assembled with the switch open, the reading on the electronic balance is set to 0.000 g. This reading changes to a positive value when the switch is closed.

www.xtrapapers.com

Do not write outside the box

0 2 . 1 Which of the following correctly describes the direction of the force acting on the wire **DE** due to the magnetic field when the switch is closed?

Tick (✓) the correct box.

[1 mark]

towards the left magnet in **Figure 3** ☐

towards the right magnet in **Figure 3** ☐

vertically up ☐

vertically down ☐

0 2 . 2 Label the poles of the magnets by putting **N** or **S** on each of the two dashed lines in **Figure 3**.

[1 mark]

0 2 . 3 Define the tesla.

[1 mark]

_____

_____

_____

0 2 . 4 The magnets are 5.00 cm long. When the current in the wire is 3.43 A the reading on the electronic balance is 0.620 g.

Assume the field is uniform and is zero beyond the length of the magnets.

Calculate the magnetic flux density between the magnets.

[2 marks]

magnetic flux density = _____ T

5

www.xtrapapers.com

Do not write outside the box

0 3

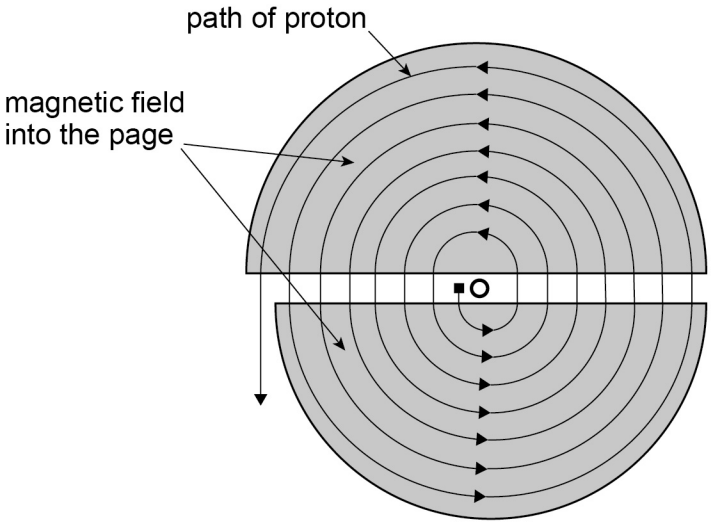

Figure 4

A cyclotron has two D-shaped regions where the magnetic flux density is constant. The D-shaped regions are separated by a small gap.
An alternating electric field between the D-shaped regions accelerates charged particles. The magnetic field causes the charged particles to follow a circular path.

Figure 4 shows the path followed by a proton that starts from **O**.

0 3 . 1 Explain why it is **not** possible for the magnetic field to alter the speed of a proton while it is in one of the D-shaped regions.

[1 mark]

www.xtrapapers.com

Do not write outside the box

0 3 . 2 Derive an expression to show that the time taken by a proton to travel round one semi-circular path is independent of the radius of the path.

[3 marks]

0 3 . 3 The maximum radius of the path followed by the proton is $0.55\ \mathrm{m}$ and the magnetic flux density of the uniform field is $0.44\ \mathrm{T}$.

Ignore any relativistic effects.

Calculate the maximum speed of a proton when it leaves the cyclotron.

[2 marks]

maximum speed = _____ $\mathrm{m\ s^{-1}}$

Turn over for the next question

6

www.xtrapapers.com

Do not write outside the box

0 4 The core of a thermal nuclear reactor contains a number of components that are exposed to moving neutrons.

0 4 . 1 State what happens to a neutron that is incident on the moderator.

[1 mark]

0 4 . 2 State what happens to a neutron that is incident on a control rod.

[1 mark]

0 4 . 3 A slow-moving neutron is in collision with a nucleus of an atom of the fuel which causes fission.

Describe what happens in the process.

[3 marks]

www.xtrapapers.com

Do not write outside the box

0 4 . 4 A thermal nuclear reactor produces radioactive waste.

State the source of this waste and discuss some of the problems faced in dealing with the waste at various stages of its treatment.

Your answer should include:

- the main source of the most dangerous waste
- a brief outline of how waste is treated
- problems faced in dealing with the waste, with suggestions for overcoming these problems.

[6 marks]

Extra space is available on the next page if needed

www.xtrapapers.com

Do not write outside the box

11

www.xtrapapers.com

Do not write outside the box

0 5 . 1 Calculate the binding energy, in MeV, of a nucleus of $^{59}_{27}Co$.

nuclear mass of $^{59}_{27}Co$ = 58.93320 u

[3 marks]

binding energy = _____ MeV

Question 5 continues on the next page

www.xtrapapers.com

Do not write outside the box

0 5 . 2

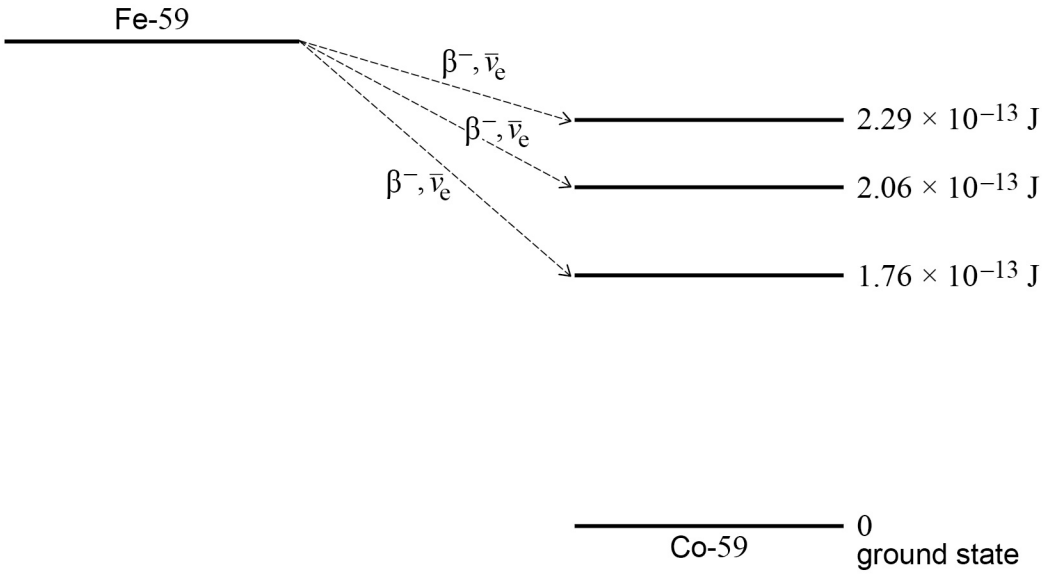

Figure 5

A nucleus of iron Fe-59 decays into a stable nucleus of cobalt Co-59. It decays by β^- emission followed by the emission of γ-radiation as the Co-59 nucleus de-excites into its ground state.

The total energy released when the Fe-59 nucleus decays is 2.52×10^{-13} J.

The Fe-59 nucleus can decay to one of three excited states of the cobalt-59 nucleus as shown in **Figure 5**. The energies of the excited states are shown relative to the ground state.

Calculate the maximum possible kinetic energy, in MeV, of the β^- particle emitted when the Fe-59 nucleus decays into an excited state that has energy above the ground state.

[2 marks]

maximum kinetic energy = _____ MeV

www.xtrapapers.com

Do not write outside the box

0 5 . 3 Following the production of excited states of $^{59}_{27}\mathrm{Co}$, γ-radiation of discrete wavelengths is emitted.

State the maximum number of discrete wavelengths that could be emitted.

[1 mark]

maximum number = _____

0 5 . 4 Calculate the longest wavelength of the emitted γ-radiation.

[3 marks]

longest wavelength = _____ m

9

Turn over for the next question

www.xtrapapers.com

Do not write outside the box

0 6 . 1 State what is represented by gravitational field lines.

[1 mark]

0 6 . 2

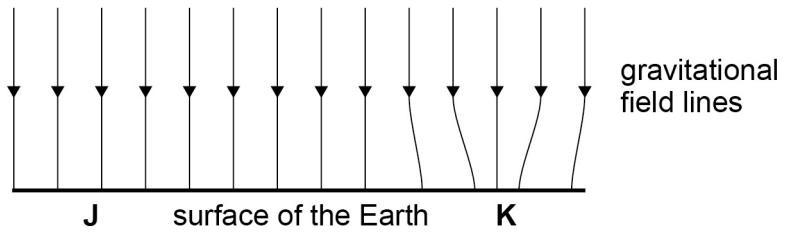

Figure 6

Figure 6 shows the gravitational field above a small horizontal region on the surface of the Earth.

Suggest why the field lines converge over a small area at **K**.

[2 marks]

0 6 . 3 A ball travelling at constant speed passes position **J** moving towards position **K** in **Figure 6**.

Assume friction is negligible.

Explain any change in the speed of the ball as it approaches **K**.

[2 marks]

www.xtrapapers.com

Do not write outside the box

0 6 . 4 **Figure 7** shows lines of force for the electric field surrounding two charged objects **L** and **M**.

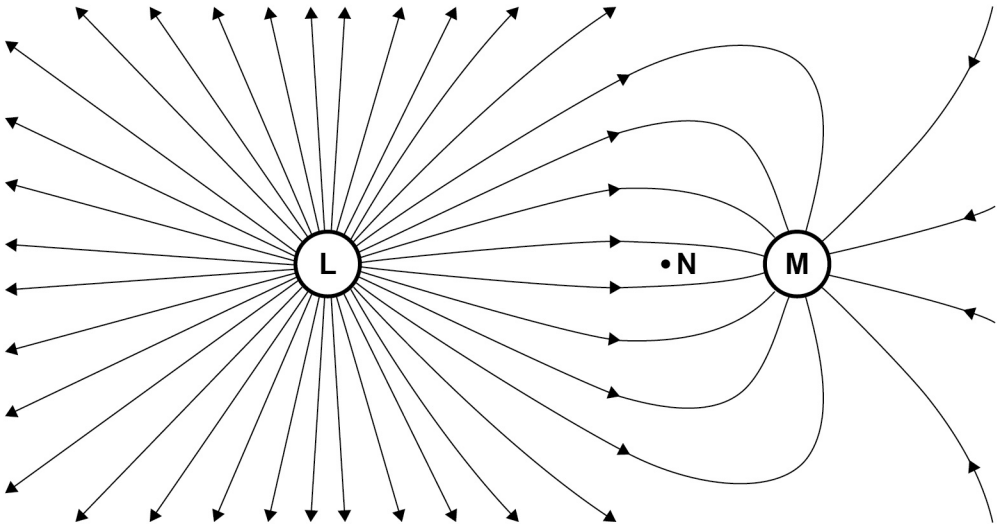

Figure 7

Explain why the lines of force shown in **Figure 7** cannot represent a gravitational field.

[1 mark]

_____

_____

0 6 . 5 State which object **L** or **M** has a charge with the greater magnitude.

object _____

State which object **L** or **M** has a positive charge.

object _____

[1 mark]

0 6 . 6 Draw, on **Figure 7**, an equipotential line that passes through point **N**.
Do **not** extend your line beyond the given field lines.

[2 marks]

9

Turn over ►

www.xtrapapers.com

Do not write outside the box

0 7 . 1 Derive an expression to show that for satellites in a circular orbit

$$T^2 \propto r^3$$

where T is the period of orbit and r is the radius of the orbit.

[2 marks]

0 7 . 2 Pluto is a dwarf planet. The mean orbital radius of Pluto around the Sun is 5.91×10^9 km compared to a mean orbital radius of 1.50×10^8 km for the Earth.

Calculate in years the orbital period of Pluto.

[2 marks]

orbital period of Pluto = _____ yr

www.xtrapapers.com

Do not write outside the box

0 7 . 3 A small mass released from rest just above the surface of Pluto has an acceleration of $0.617\ \mathrm{m\ s^{-2}}$.

Assume Pluto has no atmosphere that could provide any resistance to motion.

Calculate the mass of Pluto.

Give your answer to an appropriate number of significant figures.

radius of Pluto = $1.19 \times 10^{6}\ \mathrm{m}$

[3 marks]

mass of Pluto = _____ kg

Question 7 continues on the next page

www.xtrapapers.com

Do not write outside the box

0 7 . 4 **Figure 8** shows the variation in gravitational potential with distance from the centre of Pluto for points at and above its surface.

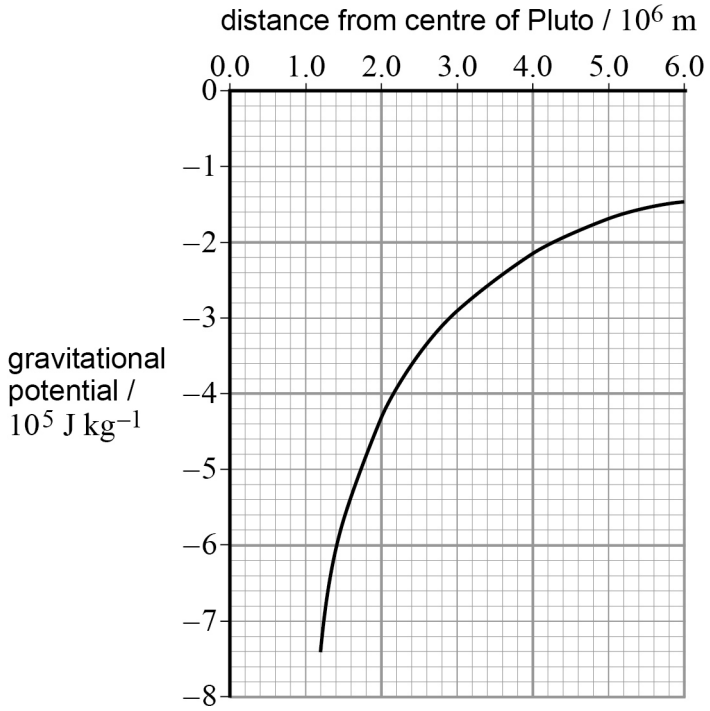

Figure 8

A meteorite hits Pluto and ejects a lump of ice from the surface that travels vertically at an initial speed of $1400\ \text{m s}^{-1}$.

Determine whether this lump of ice can escape from Pluto.

[3 marks]

10

END OF SECTION A

www.xtrapapers.com

Do not write outside the box

Section B

Each of Questions **8** to **32** is followed by four responses, **A**, **B**, **C** and **D**.

For each question select the best response.

Only **one** answer per question is allowed.

For each answer completely fill in the circle alongside the appropriate answer.

CORRECT METHOD ⬬ WRONG METHODS

If you want to change your answer you must cross out your original answer as shown.

If you wish to return to an answer previously crossed out, ring the answer you now wish to select as shown.

You may do your working in the blank space around each question but this will not be marked.

0 8 A continuous stream of water falls through a vertical distance of $100\ \mathrm{m}$.
Assume no thermal energy is transferred to the surroundings.
The specific heat capacity of water is $4200\ \mathrm{J\ kg^{-1}\ K^{-1}}$.

What is the temperature difference of the water between the top and bottom of the waterfall?

[1 mark]

A $0.023\ \mathrm{K}$ ⬭

B $0.23\ \mathrm{K}$ ⬭

C $2.3\ \mathrm{K}$ ⬭

D $4.3\ \mathrm{K}$ ⬭

www.xtrapapers.com

Do not write outside the box

0 9 A student measures the power of a microwave oven. He places 200 g of water at 23 °C into the microwave and heats it on full power for 1 minute. When he removes it, the temperature of the water is 79 °C.

The specific heat capacity of water is 4200 J kg^{-1} K^{-1}.

What is the average rate at which thermal energy is gained by the water?

[1 mark]

A 780 W

B 840 W

C 1.1 kW

D 4.6 kW

1 0 The composition of a carbon dioxide (CO_2) molecule is one atom of $^{12}_{6}C$ and two atoms of $^{16}_{8}O$.

What is the number of molecules of CO_2 in 2.2 kg of the gas?

[1 mark]

A 1.0×10^{22}

B 3.0×10^{22}

C 3.0×10^{25}

D 4.7×10^{25}

1 1 What is the total internal energy of 2.4 mol of an ideal gas which has a temperature of 15 °C?

[1 mark]

A 6.0×10^{-21} J

B 1.4×10^{-20} J

C 4.5×10^{2} J

D 8.6×10^{3} J

www.xtrapapers.com

Do not write outside the box

1 2

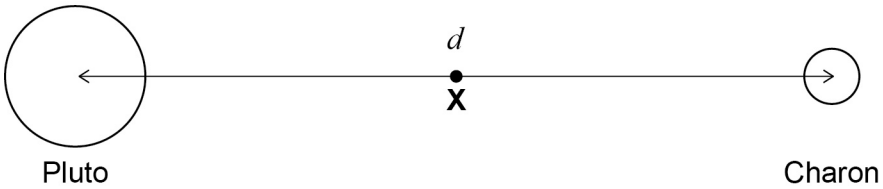

Charon is a moon of Pluto that has a mass equal to $\frac{1}{9}$ that of Pluto.

The distance between the centre of Pluto and the centre of Charon is d.
X is the point at which the resultant gravitational field due to Pluto and Charon is zero.

not to scale

What is the distance of **X** from the centre of Pluto?

[1 mark]

A $\frac{2}{9}d$

B $\frac{2}{3}d$

C $\frac{3}{4}d$

D $\frac{8}{9}d$

1 3 The distance between the Sun and Mars varies from 2.1×10^{11} m to 2.5×10^{11} m.
When Mars is closest to the Sun, the force of gravitational attraction between them is F.

What is the force of gravitational attraction between them when they are furthest apart?

[1 mark]

A $0.71F$

B $0.84F$

C $1.2F$

D $1.4F$

www.xtrapapers.com

Do not write outside the box

1 4

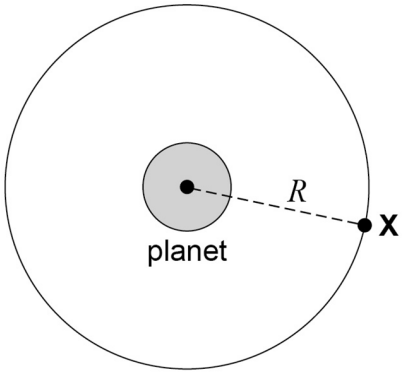

A satellite **X** of mass m is in a concentric circular orbit of radius R about a planet of mass M.

What is the kinetic energy of **X**?

[1 mark]

A $\dfrac{GMm}{2R}$

B $\dfrac{GMm}{R}$

C $\dfrac{2GMm}{R}$

D $\dfrac{4GMm}{R}$

www.xtrapapers.com

Do not write outside the box

1 5

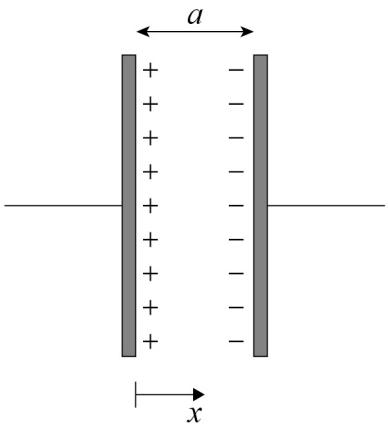

Two parallel metal plates of separation a carry equal and opposite charges.

Which graph best represents how the electric field strength E varies with the distance x in the space between the two plates?

[1 mark]

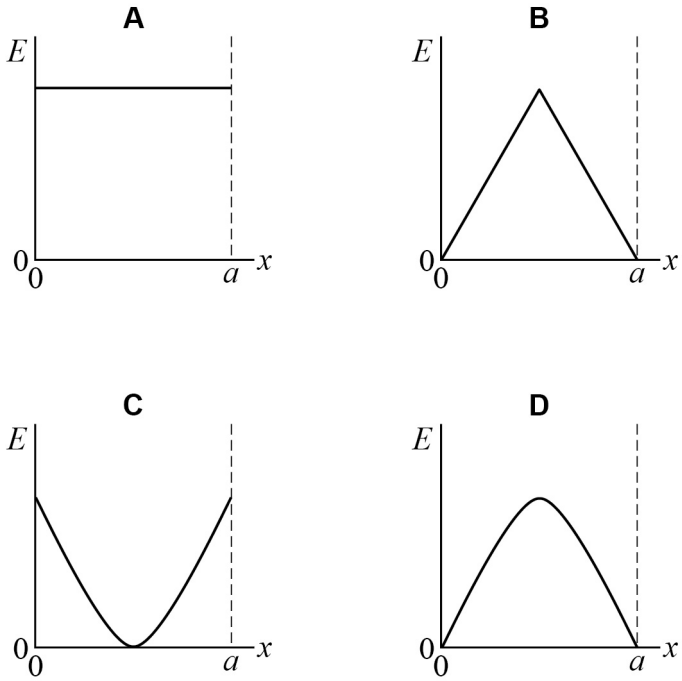

A ⬭

B ⬭

C ⬭

D ⬭

www.xtrapapers.com

Do not write outside the box

1 6 A particle of mass m and charge q is accelerated through a potential difference V over a distance d.

What is the average acceleration of the particle?

[1 mark]

A $\frac{qV}{md}$

B $\frac{mV}{qd}$

C $\frac{V}{mqd}$

D $\frac{dV}{mq}$

1 7 An electron moves through a distance of $0.10\ \mathrm{m}$ parallel to the field lines of a uniform electric field of strength $2.0\ \mathrm{kN\ C^{-1}}$.

What is the work done on the electron?

[1 mark]

A zero

B $1.6 \times 10^{-17}\ \mathrm{J}$

C $3.2 \times 10^{-17}\ \mathrm{J}$

D $1.6 \times 10^{-21}\ \mathrm{J}$

www.xtrapapers.com

Do not write outside the box

1 8 A parallel-plate capacitor is fully charged and then disconnected from the power supply. A dielectric is then inserted between the plates.

Which row correctly identifies the charge on the plates and the electric field strength between the plates?

[1 mark]

	Charge	Electric field strength	
A	Stays the same	Increases	⬭
B	Increases	Decreases	⬭
C	Increases	Increases	⬭
D	Stays the same	Decreases	⬭

1 9 A capacitor of capacitance C has a charge of Q stored on the plates. The potential difference between the plates is doubled.

What is the change in the energy stored by the capacitor?

[1 mark]

A $\frac{Q^2}{2C}$ ⬭

B $\frac{Q^2}{C}$ ⬭

C $\frac{3Q^2}{2C}$ ⬭

D $\frac{2Q^2}{C}$ ⬭

Turn over for the next question

www.xtrapapers.com

Do not write outside the box

2 0 A capacitor consists of two parallel square plates of side l separated by distance d. The capacitance of the arrangement is C.

What is the capacitance of a capacitor with square plates of side $2l$ separated by a distance $\frac{d}{2}$?

[1 mark]

A C

B $2C$

C $4C$

D $8C$

2 1 A capacitor of capacitance $120\ \mu\text{F}$ is charged and then discharged through a $20\ \text{k}\Omega$ resistor.

What fraction of the original charge remains on the capacitor $4.8\ \text{s}$ after the discharge begins?

[1 mark]

A 0.14

B 0.37

C 0.63

D 0.86

www.xtrapapers.com

Do not write outside the box

2 2

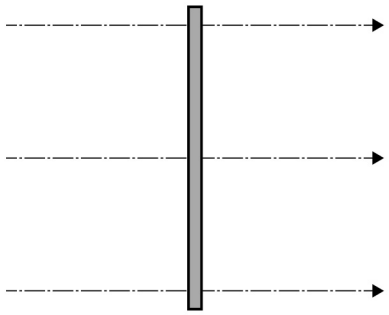

Figure X

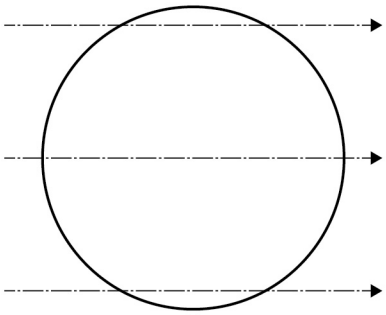

Figure Y

A coil with 20 circular turns each of diameter 60 mm is placed in a uniform magnetic field of flux density 90 mT.

Initially the plane of the coil is perpendicular to the magnetic field lines as shown in **Figure X**.

The coil is rotated about a vertical axis by 90° in a time of 0.20 s so that its plane becomes parallel to the field lines as shown in **Figure Y**.
Assume that the rate of change of flux linkage remains constant.

What is the emf induced in the coil?

[1 mark]

A zero

B 1.3 mV

C 25 mV

D 100 mV

2 3 The mean power dissipated in a resistor is 47.5 μW when the root mean square (rms) voltage across the resistor is 150 mV.

What is the peak current in the resistor?

[1 mark]

A 2.3×10^{-4} A

B 4.5×10^{-4} A

C 2.3×10^{3} A

D 4.5×10^{3} A

www.xtrapapers.com

Do not write outside the box

2 4 The National Grid is used to transfer electrical energy from power stations to consumers.

What conditions for the transmission voltage and the transmission current give the most efficient transfer of energy through the National Grid?

[1 mark]

	Transmission voltage	Transmission current	
A	High	High	⬭
B	High	Low	⬭
C	Low	High	⬭
D	Low	Low	⬭

2 5 A mains transformer has a primary coil of 2500 turns and a secondary coil of 130 turns.
The primary coil is connected to a mains supply where V_{rms} is 230 V.
The secondary coil is connected to a lamp of resistance 6.0 Ω.
The transformer is 100% efficient.

What is the peak power dissipated in the lamp?

[1 mark]

A 12 W ⬭

B 24 W ⬭

C 48 W ⬭

D 96 W ⬭

2 6 The Rutherford scattering experiment led to

[1 mark]

A the discovery of the electron. ⬭

B the quark model of hadrons. ⬭

C the discovery of the nucleus. ⬭

D evidence for wave-particle duality. ⬭

www.xtrapapers.com

Do not write outside the box

2 7 A Geiger counter is placed near a radioactive source and different materials are placed between the source and the Geiger counter.

The results of the tests are shown in the table.

Material	Count rate of Geiger counter / s^{-1}
None	1000
Paper	1000
Aluminium foil	250
Thick steel	50

What is the radiation emitted by the source?

[1 mark]

A α only

B α and γ

C α and β

D β and γ

2 8 Nobelium-259 has a half-life of 3500 s.

What is the decay constant of nobelium-259?

[1 mark]

A $8.7 \times 10^{-5}\ s^{-1}$

B $2.0 \times 10^{-4}\ s^{-1}$

C $1.7 \times 10^{-2}\ s^{-1}$

D $1.2 \times 10^{-2}\ s^{-1}$

www.xtrapapers.com

Do not write outside the box

2 9 A pure sample of nuclide **X** containing N nuclei has an activity A.
The half-life of **X** is 6000 years.

A pure sample of nuclide **Y** containing $3N$ nuclei has an activity $6A$.

What is the half-life of nuclide **Y**?

[1 mark]

A 1000 years

B 3000 years

C 12 000 years

D 18 000 years

3 0 Cobalt-60 has a half-life of 5.27 years.

What is the total activity of 1.0 g of cobalt-60?

[1 mark]

A 4.2×10^{13} Bq

B 2.2×10^{14} Bq

C 2.5×10^{15} Bq

D 1.3×10^{21} Bq

www.xtrapapers.com

Do not write outside the box

3 1 The radius of a nucleus of the iron nuclide $^{56}_{27}Fe$ is 4.35×10^{-15} m.

What is the radius of a nucleus of the uranium nuclide $^{238}_{92}U$?

[1 mark]

A 2.69×10^{-15} m

B 2.89×10^{-15} m

C 6.55×10^{-15} m

D 7.05×10^{-15} m

3 2 Uranium-236 undergoes nuclear fission to produce barium-144, krypton-89 and three free neutrons.

What is the energy released in this process?

Nuclide	Binding energy per nucleon / MeV
$^{236}_{92}U$	7.5
$^{144}_{56}Ba$	8.3
$^{89}_{36}Kr$	8.6

[1 mark]

A 84 MeV

B 106 MeV

C 191 MeV

D 3730 MeV

END OF QUESTIONS

www.xtrapapers.com

Do not write outside the box

There are no questions printed on this page

DO NOT WRITE ON THIS PAGE
ANSWER IN THE SPACES PROVIDED

www.xtrapapers.com

Do not write outside the box

There are no questions printed on this page

DO NOT WRITE ON THIS PAGE
ANSWER IN THE SPACES PROVIDED

www.xtrapapers.com

Do not write outside the box

There are no questions printed on this page

DO NOT WRITE ON THIS PAGE
ANSWER IN THE SPACES PROVIDED

Copyright Information

For confidentiality purposes, from the November 2015 examination series, acknowledgements of third party copyright material will be published in a separate booklet rather than including them on the examination paper or support materials. This booklet is published after each examination series and is available for free download from www.aqa.org.uk after the live examination series.

Permission to reproduce all copyright material has been applied for. In some cases, efforts to contact copyright-holders may have been unsuccessful and AQA will be happy to rectify any omissions of acknowledgements. If you have any queries please contact the Copyright Team, AQA, Stag Hill House, Guildford, GU2 7XJ.

Copyright © 2017 AQA and its licensors. All rights reserved.