www.xtrapapers.com

AQA

Please write clearly in block capitals.

Centre number | | | | | | Candidate number | | | | |

Surname _____

Forename(s) _____

Candidate signature _____

AS
DESIGN AND TECHNOLOGY: FASHION AND TEXTILES

Paper 1 Written Paper

Monday 14 May 2018 Afternoon Time allowed: 1 hour 30 minutes

Materials

For this paper you must have:
- normal writing and drawing instruments
- a scientific calculator.

Instructions
- Use black ink or black ball-point pen. Use pencil only for drawing.
- Fill in the boxes at the top of this page.
- Answer **all** questions.
- You must answer the questions in the spaces provided. Do not write on blank pages.
- Do all rough work in this book. Cross through any work you do not want to be marked.

Information
- The marks for questions are shown in brackets.
- The maximum mark for this paper is 80.
- There are 45 marks in **Section A** and 35 marks in **Section B**.

For Examiner's Use	
Question	Mark
1	
2	
3	
4	
5	
6	
7	
8	
9	
10	
11	
12	
TOTAL	

www.xtrapapers.com

Do not write outside the box

Section A: Technical Principles

Answer **all** questions in this section.

Question 1 is a multiple-choice question. Only **one** answer is allowed.

Completely fill in the circle alongside the appropriate answer.

CORRECT METHOD ⬬ WRONG METHODS

If you want to change your answer you must cross out your original answer as shown.

If you wish to return to an answer previously crossed out, ring the answer you now wish to select as shown.

0 1 Which **one** of the following is a chemical finish?

[1 mark]

A Brushing to raise fibres from fabric surface ⬭

B Calendaring to smooth fabric surface ⬭

C Heat setting thermoplastic fibres to give permanent pleats ⬭

D Treating cotton fabric to make it flame retardant ⬭

1

www.xtrapapers.com

Do not write outside the box

0 2 Describe the method for preparing and conducting a workshop test to measure fabric shrinkage.

Explain how you would interpret the results.

[6 marks]

6

Turn over for the next question

www.xtrapapers.com

Do not write outside the box

0 3 Explain how non-woven fabrics are produced.

In your answer give examples of different non-woven fabrics and reasons for their use in fashion and textile products.

[9 marks]

9

www.xtrapapers.com

Do not write outside the box

0 4 Complete the table below to give the type of woven structure for each named fabric.

An example has been completed for you.

[5 marks]

Fabric name	**Type of woven fabric structure**
Chiffon	Plain weave
Denim	
Gabardine	
Velvet	
Calico	
Terry towelling	

5

0 5 . 1 Describe the type of production system used to manufacture a seasonal high street fashion top.

Explain how manufacturers ensure that processes, systems and the workforce keep up with changes in demand.

[6 marks]

www.xtrapapers.com

Do not write outside the box

0 5 . 2 The high street fashion top includes standardised components.

Give **three** advantages of using standardised components when manufacturing a garment.

[3 marks]

1 _____

_____

_____

2 _____

_____

_____

3 _____

_____

_____

0 5 . 3 A manufacturer produces fashion tops. In a batch of 2600 fashion tops, 9% are faulty.

The manufacturer introduces further training for the workforce in order to reduce the number of faulty fashion tops.

A new batch of 1250 is now produced. The percentage of faulty fashion tops in this batch is reduced by 12%

Work out the number of faulty fashion tops in each batch, to the nearest whole number. Show your working.

[3 marks]

_____

_____

_____

_____

_____

_____

_____

12

www.xtrapapers.com

Do not write outside the box

0 6 Discuss how fabric choice can affect the wider issues surrounding the care and disposal of fashion and textile products.

In your answer give examples of different types of fibres, fabric structures and applied finishes.

[12 marks]

12

www.xtrapapers.com

Do not write outside the box

Section B: Design and Making Principles

Answer **all** questions in this section.

0 7 Music and film often influence fashion. Explain some of these influences, giving examples from different periods since 1900.

[8 marks]

8

www.xtrapapers.com

Do not write outside the box

0 8 Discuss why there was a mixed reaction to Christian Dior's 'New Look' fashion.

Describe the main features of the style and how they influenced fashion design.

[6 marks]

6

Turn over for the next question

www.xtrapapers.com

Do not write outside the box

0 9 Explain how a basic bodice block could be adapted to move fullness from the bust to the waist.

You may use diagrams in your answer to explain the method.

[6 marks]

6

www.xtrapapers.com

Do not write outside the box

1 0 Evaluate the influence of different types of third party feedback on product development.

[6 marks]

6

Turn over for the next question

www.xtrapapers.com

Do not write outside the box

1 1 In a survey, students were asked about their preference for style of school bag. Each student had one vote only.

Complete the table to show the results of the survey for presentation in a pie chart.

Show your working.

[3 marks]

Style of school bag	**Number of votes**	**Percentage of votes (%)**	**Pie chart degrees (°)**
Rucksack	72		
Shoulder bag	45		
Tote bag	33		

Use this space for your working.

3

www.xtrapapers.com

Do not write outside the box

Turn over for the next question

DO NOT WRITE ON THIS PAGE
ANSWER IN THE SPACES PROVIDED

www.xtrapapers.com

Do not write outside the box

1 2

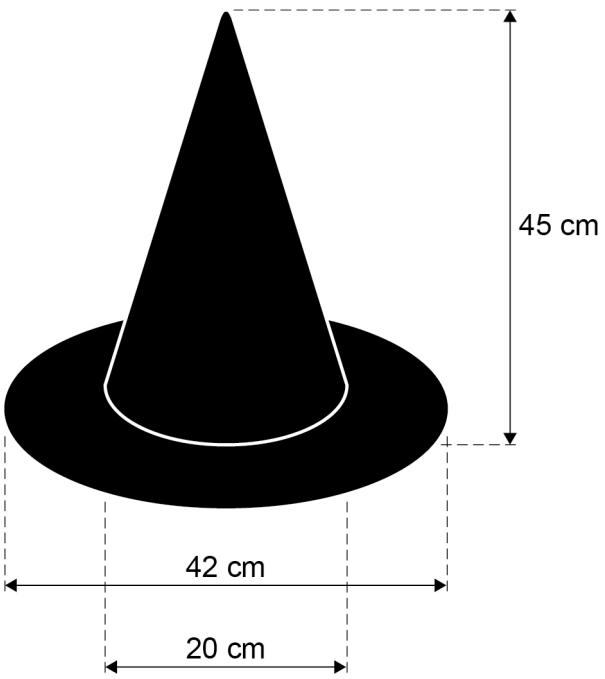

A fancy dress costume includes a witch's hat made of felt.

- One piece of felt is used for the cone shape (excluding the base of the cone).
- Two rings of felt are used for the brim as it is a double thickness.

Work out the amount of felt used for each hat, excluding the waste fabric. Give your answer to two significant figures.

Curved surface area of cone = $\pi r\sqrt{h^2 + r^2}$ where r is the radius of the cone base and h is the vertical height of the cone.

Show your working.

Not to scale

[6 marks]

Use this space and the following page for your working.

www.xtrapapers.com

Do not write outside the box

6

END OF QUESTIONS

www.xtrapapers.com

Do not write outside the box

There are no questions printed on this page

DO NOT WRITE ON THIS PAGE
ANSWER IN THE SPACES PROVIDED

Copyright information

For confidentiality purposes, from the November 2015 examination series, acknowledgements of third party copyright material will be published in a separate booklet rather than including them on the examination paper or support materials. This booklet is published after each examination series and is available for free download from www.aqa.org.uk after the live examination series.

Permission to reproduce all copyright material has been applied for. In some cases, efforts to contact copyright-holders may have been unsuccessful and AQA will be happy to rectify any omissions of acknowledgements. If you have any queries please contact the Copyright Team, AQA, Stag Hill House, Guildford, GU2 7XJ.

Copyright © 2018 AQA and its licensors. All rights reserved.