www.xtrapapers.com

AQA

Surname _____

Other Names _____

Centre Number _____

Candidate Number _____

Candidate Signature _____

GCSE MATHEMATICS

F

Foundation Tier

Paper 1 Non-Calculator

8300/1F

Thursday 24 May 2018 Morning

Time allowed: 1 hour 30 minutes

At the top of the page, write your surname and other names, your centre number, your candidate number and add your signature.

[Turn over]

JUN1883001F01

www.xtrapapers.com

For this paper you must have:
- **mathematical instruments**

You must NOT use a calculator.

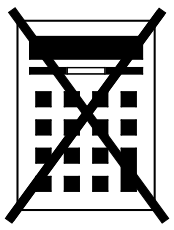

INSTRUCTIONS

- **Use black ink or black ball-point pen. Draw diagrams in pencil.**
- **Answer ALL questions.**
- **You must answer the questions in the spaces provided. Do not write on blank pages.**
- **Do all rough work in this book. Cross through any work you do not want to be marked.**

www.xtrapapers.com

INFORMATION

- The marks for questions are shown in brackets.
- The maximum mark for this paper is 80.
- You may ask for graph paper, tracing paper and more answer paper. These must be tagged securely to this answer book.

ADVICE

- In all calculations, show clearly how you work out your answer.

DO NOT TURN OVER UNTIL TOLD TO DO SO

www.xtrapapers.com

Answer ALL questions in the spaces provided

1 Work out $\frac{1}{2} \times 5$

Circle your answer. [1 mark]

$\frac{5}{10}$ $2\frac{1}{2}$ $\frac{1}{10}$ $2\frac{1}{5}$

2 Circle the number that is 5 LESS than –2 [1 mark]

–10 –7 –3 3

3 Simplify $3 \times a \times 3 \times a$

Circle your answer. [1 mark]

$9a$ $6a^2$ $9a^2$ $6a$

www.xtrapapers.com

4

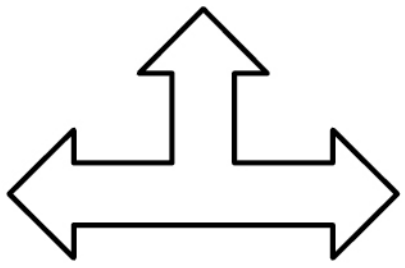

Which shape is SIMILAR to shape X?

X

Circle the correct letter.
[1 mark]

A

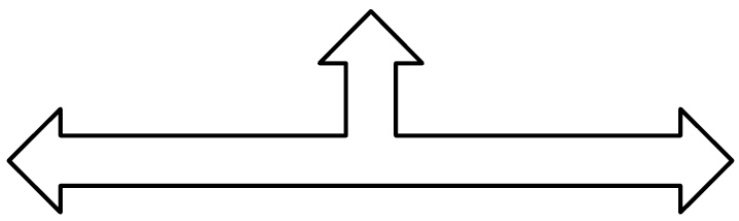

B

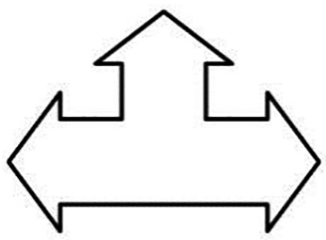

C

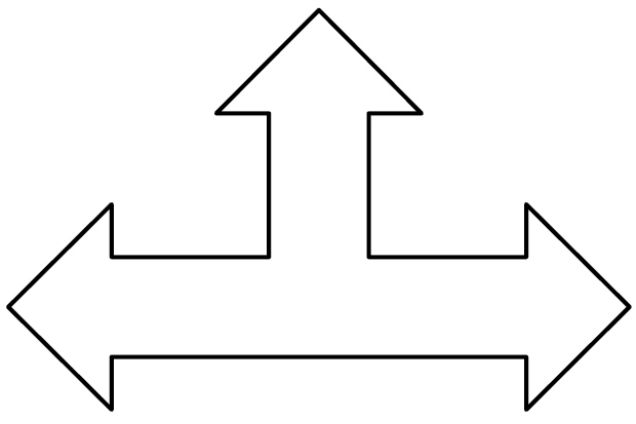

D

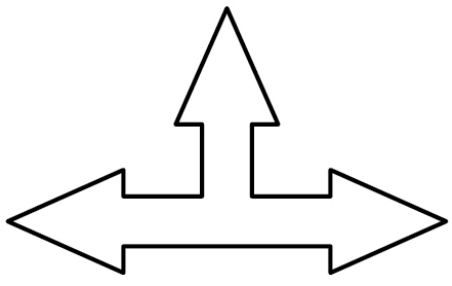

[Turn over]

4

www.xtrapapers.com

5 **Work out 20% of 14 000**
[2 marks]

Answer _____

www.xtrapapers.com

6 (a) Write 0.85 as a fraction in its simplest form. [2 marks]

Answer _____

6 (b) Write $\frac{5}{8}$ as a decimal. [1 mark]

Answer _____

www.xtrapapers.com

7

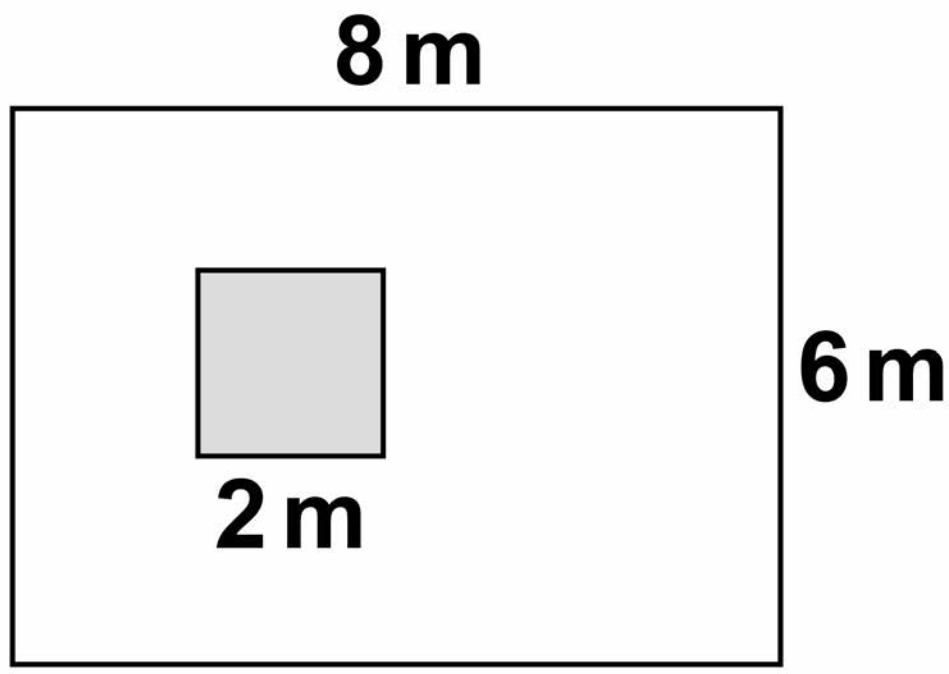

A rectangular carpet measures 8 m by 6 m

Part of the carpet is covered by a square rug of length 2 m

The diagram is not drawn accurately.

Show that $\frac{1}{12}$ of the carpet is covered by the rug. [2 marks]

www.xtrapapers.com

7

www.xtrapapers.com

8 Sam, Carl and Erik share 40 sweets.

Erik gets the largest share.

What is the SMALLEST possible number of sweets that Erik could get? [2 marks]

Answer _____

www.xtrapapers.com

9 The time in Rio is three hours behind London.

The time in New York is five hours behind London.

What is the time in New York when it is 1.00 am in Rio?

[2 marks]

Answer _____

www.xtrapapers.com

10 **Here is a list of numbers.**

5 6 1 3 5 5 8 4 2 2

10 (a) Work out the median.
[2 marks]

Answer _____

www.xtrapapers.com

10 (b) Work out the mean. [2 marks]

Answer _____

8

[Turn over]

www.xtrapapers.com

11 300 passengers go on a coach trip.
Each coach takes 50 passengers.
Each passenger pays £25

The table shows the costs for the coach company.

	Cost for each coach
Pay for driver	£90
Fuel	70p per mile

Each coach travels 200 miles.
Work out the TOTAL profit the company makes from this trip.
[6 marks]

www.xtrapapers.com

Answer £ _____

www.xtrapapers.com

12 (a) **Work out 16.4 – 3.92 + 7.8**
[2 marks]

Answer _____

www.xtrapapers.com

12 (b) **Work out 2843.61 ÷ 7**
[2 marks]

Answer _____

10

www.xtrapapers.com

13 In a game, two fair spinners are spun.

Spinner A

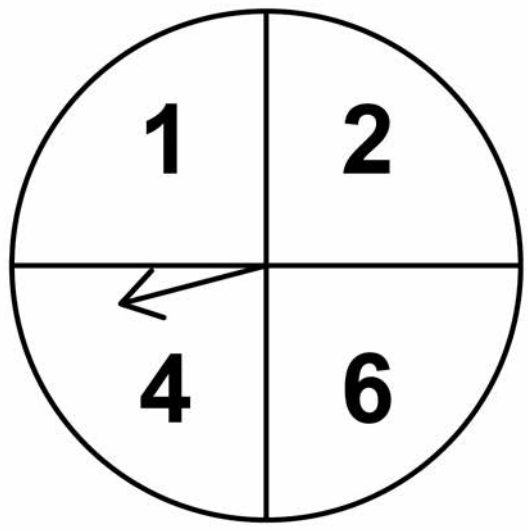

Spinner B

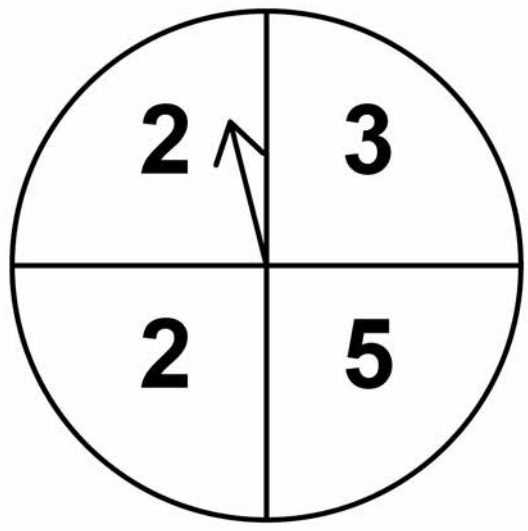

If the numbers the arrows land on are different, the score is the HIGHER number.

If the numbers the arrows land on are the same, the score is 0

www.xtrapapers.com

13 (a) Complete the table to show the possible scores. [2 marks]

		Spinner B			
		2	2	3	5
Spinner A	1	2			
	2		0		
	4				
	6				

13 (b) Write down the probability that the score is an ODD number. [1 mark]

Answer _____

www.xtrapapers.com

13 (c) The same game is played using spinners C and D.

The numbers on C are shown.

Spinner C

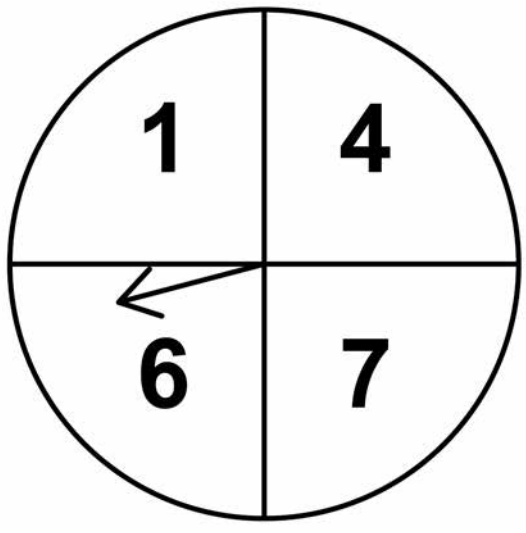

Spinner D

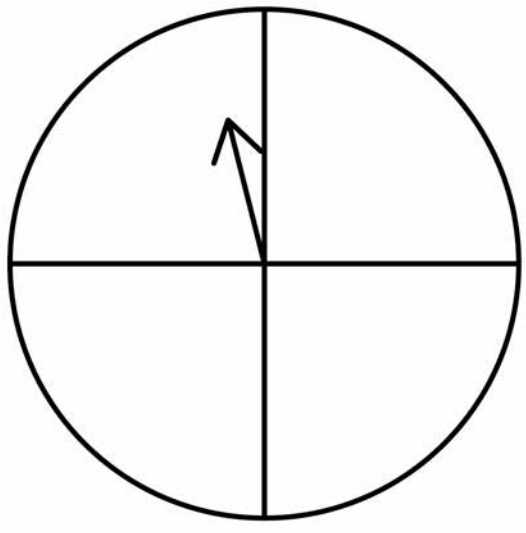

www.xtrapapers.com

The table shows some of the possible scores.

		Spinner D			
Spinner C	1	4			
	4		0		
	6				
	7			0	8

Write the missing numbers on spinner D. [2 marks]

5

[Turn over]

www.xtrapapers.com

14 2 people working at the same rate will take 6 hours to paint a room.

14 (a) Assuming that they ALL work at this rate, how long will it take 3 people to paint the room? [2 marks]

Answer _____ hours

www.xtrapapers.com

14 (b) **In fact, the THIRD person works at a faster rate.**

How does this affect the time to paint the room? [1 mark]

_____

_____

www.xtrapapers.com

15 $3a + b = 7$ and $6x + 8y = 40$

Show that $9a + 3b$ has a GREATER value than $3x + 4y$
[2 marks]

5

www.xtrapapers.com

16 Circle the point that lies on the line $x - 3 = 0$
[1 mark]

(3, 0) (0, 3) (–3, 0) (0, –3)

17 a is a negative odd number.

Circle the words that describe a^2
[1 mark]

negative and odd

negative and even

positive and odd

positive and even

www.xtrapapers.com

18 Circle the ratio which is the same as the scale 1 cm represents 1 km [1 mark]

1 : 100 1 : 1000

1 : 10 000 1 : 100 000

19 Circle the percentage that is closest in value to $\frac{1}{3}$ [1 mark]

30% 33%

33.3% 33.4%

www.xtrapapers.com

20 Work out $\sqrt{121} - (13 - 5 \times 2)^2$

[3 marks]

Answer

7

www.xtrapapers.com

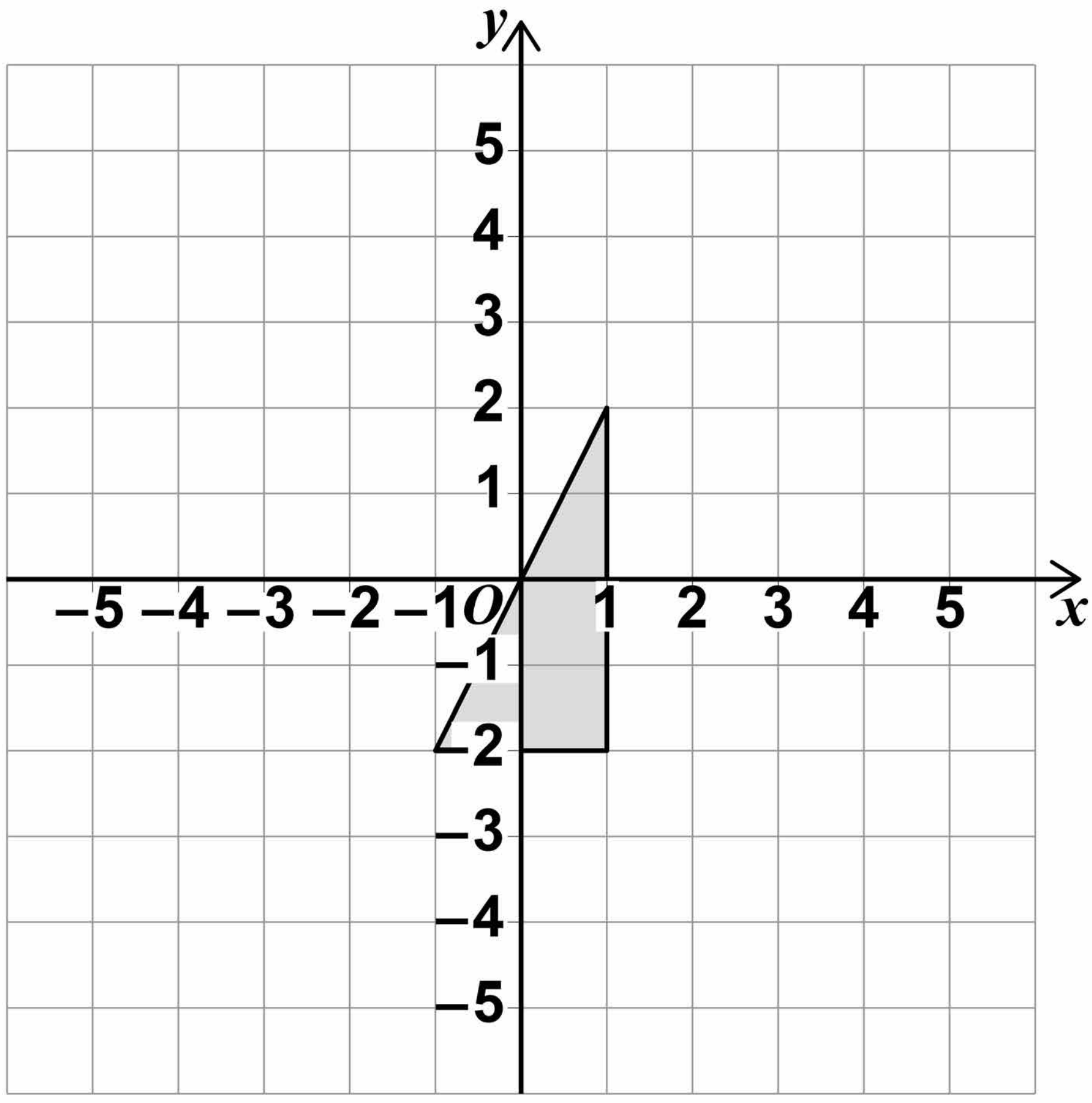

21 (a) Reflect the triangle in the line $x = 2$
[2 marks]

www.xtrapapers.com

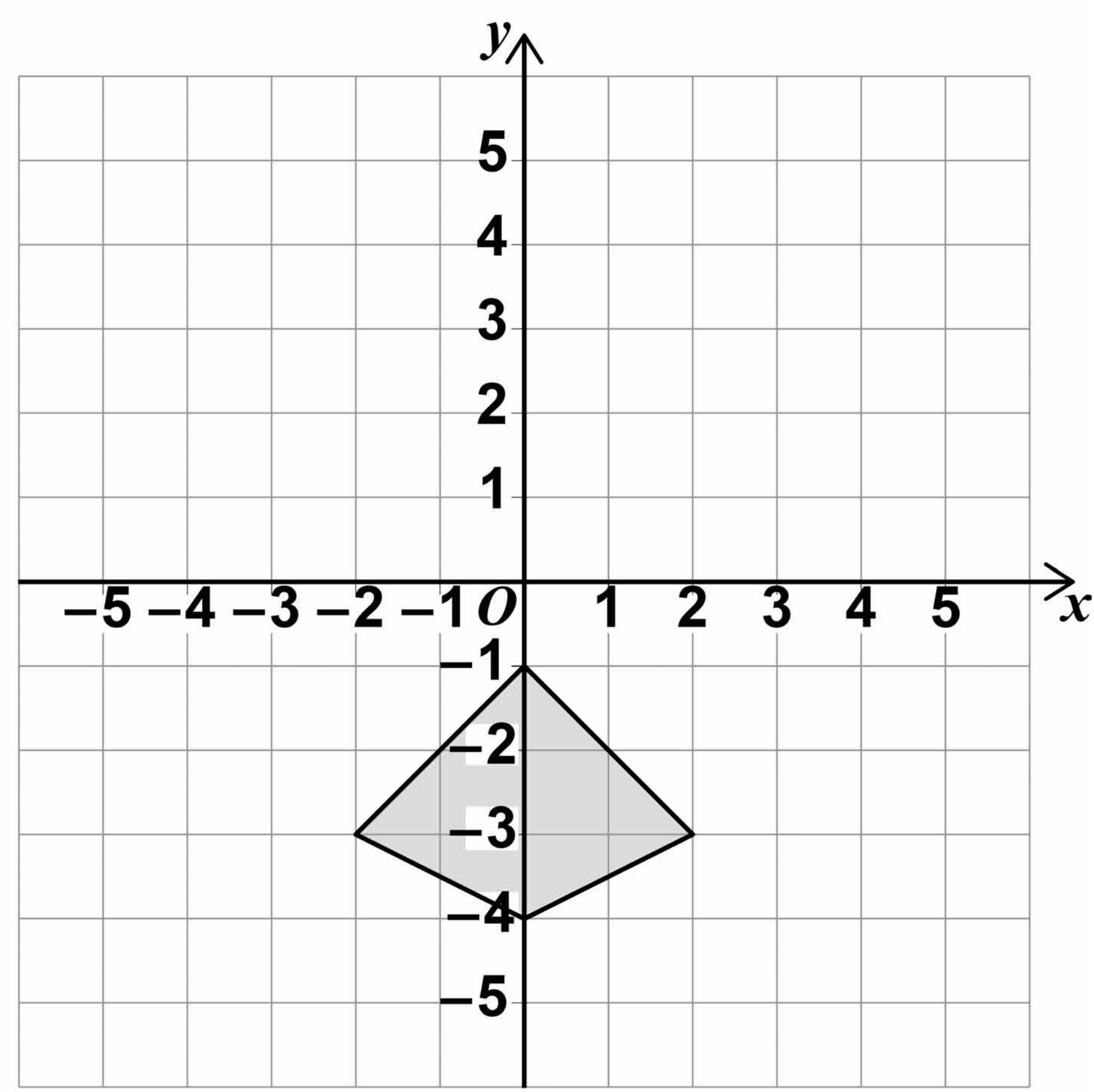

21 (b) Rotate the kite 90° anticlockwise about (0, 0)
[2 marks]

4

[Turn over]

www.xtrapapers.com

22 Anna plays a computer game.
Each game is a win or a loss.
She wins three quarters of her first 24 games.
She then wins her next 12 games.

For all 36 games, work out the ratio

wins : losses

Give your answer in its simplest form. [3 marks]

www.xtrapapers.com

Answer _____ : _____

[Turn over]

www.xtrapapers.com

23 A solid shape is made from centimetre cubes.

Here are the plan, side elevation and front elevation of the shape.

Plan

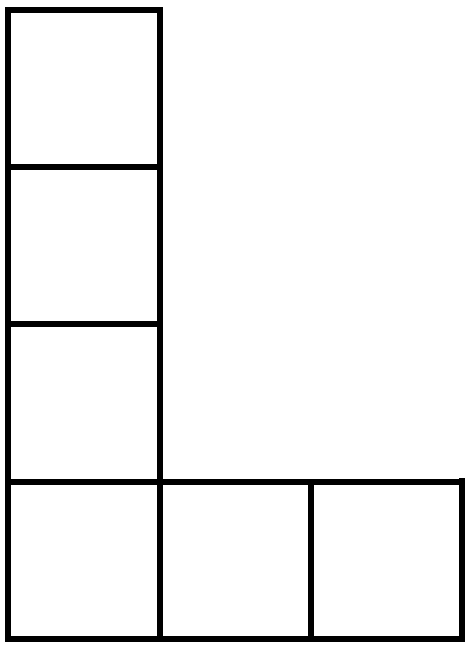

Side elevation

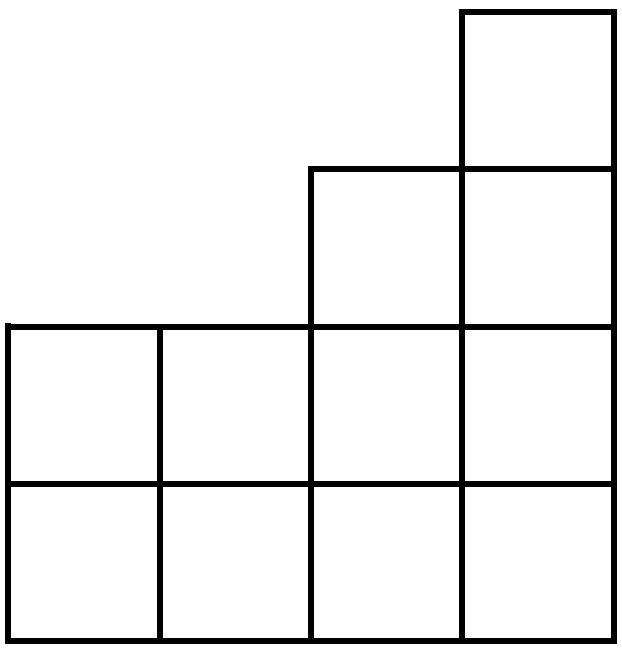

Front elevation

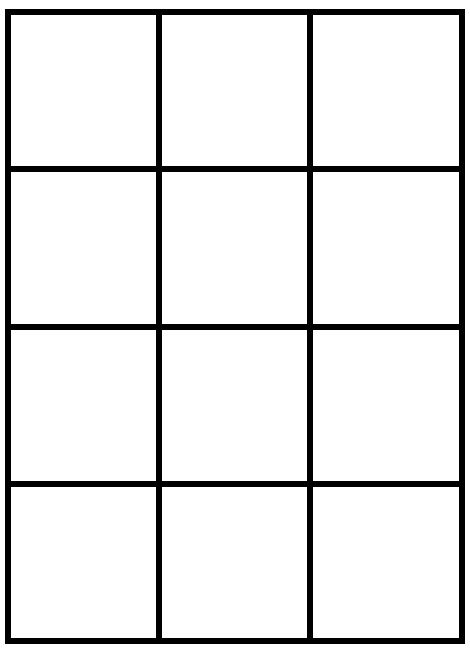

www.xtrapapers.com

Centimetre cubes are added to make this cuboid.

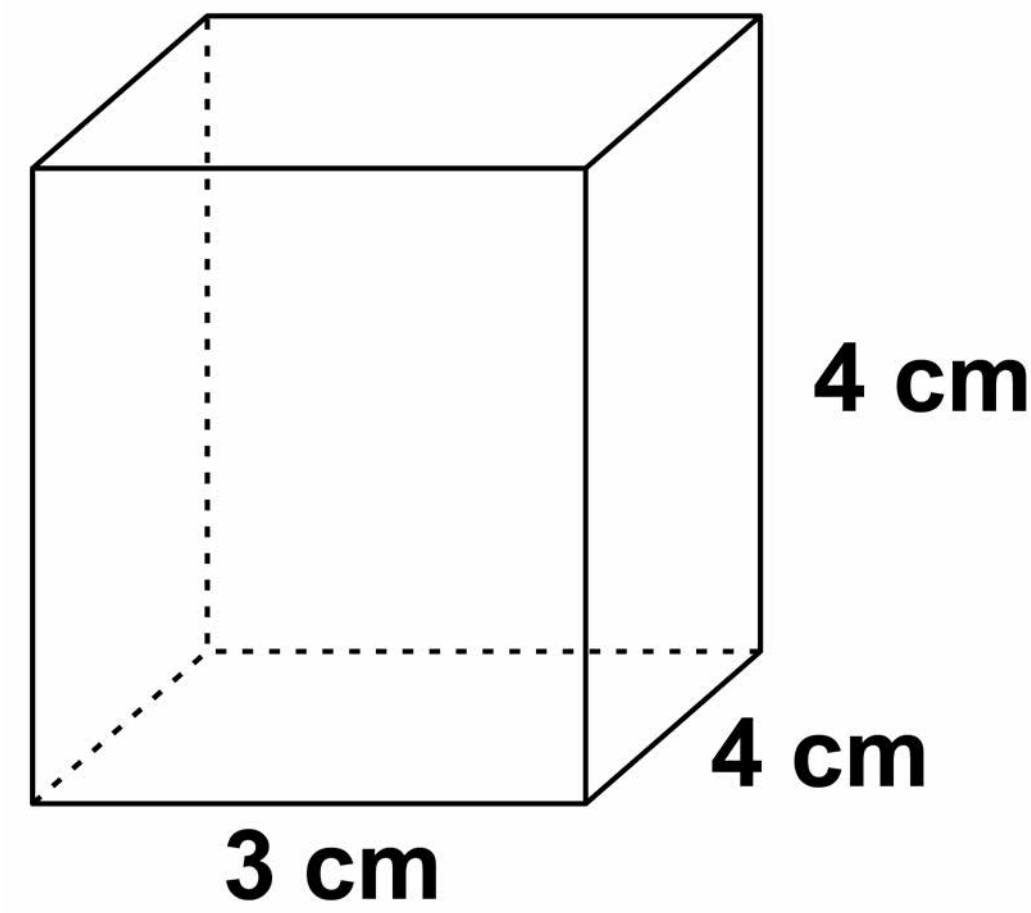

The width of the cuboid is 3 cm, the height is 4 cm and the depth is 4 cm.

How many cubes are added? [3 marks]

Answer _____

[Turn over]

6

www.xtrapapers.com

24 Divide 405 in the ratio 4 : 11
[3 marks]

Answer _____ and _____

www.xtrapapers.com

25 The height of Zak is 1.86 metres.

The height of Fred is 1.6 metres.

Write the height of Zak as a fraction of the height of Fred.

Give your answer in its simplest form. [3 marks]

Answer _____

www.xtrapapers.com

26

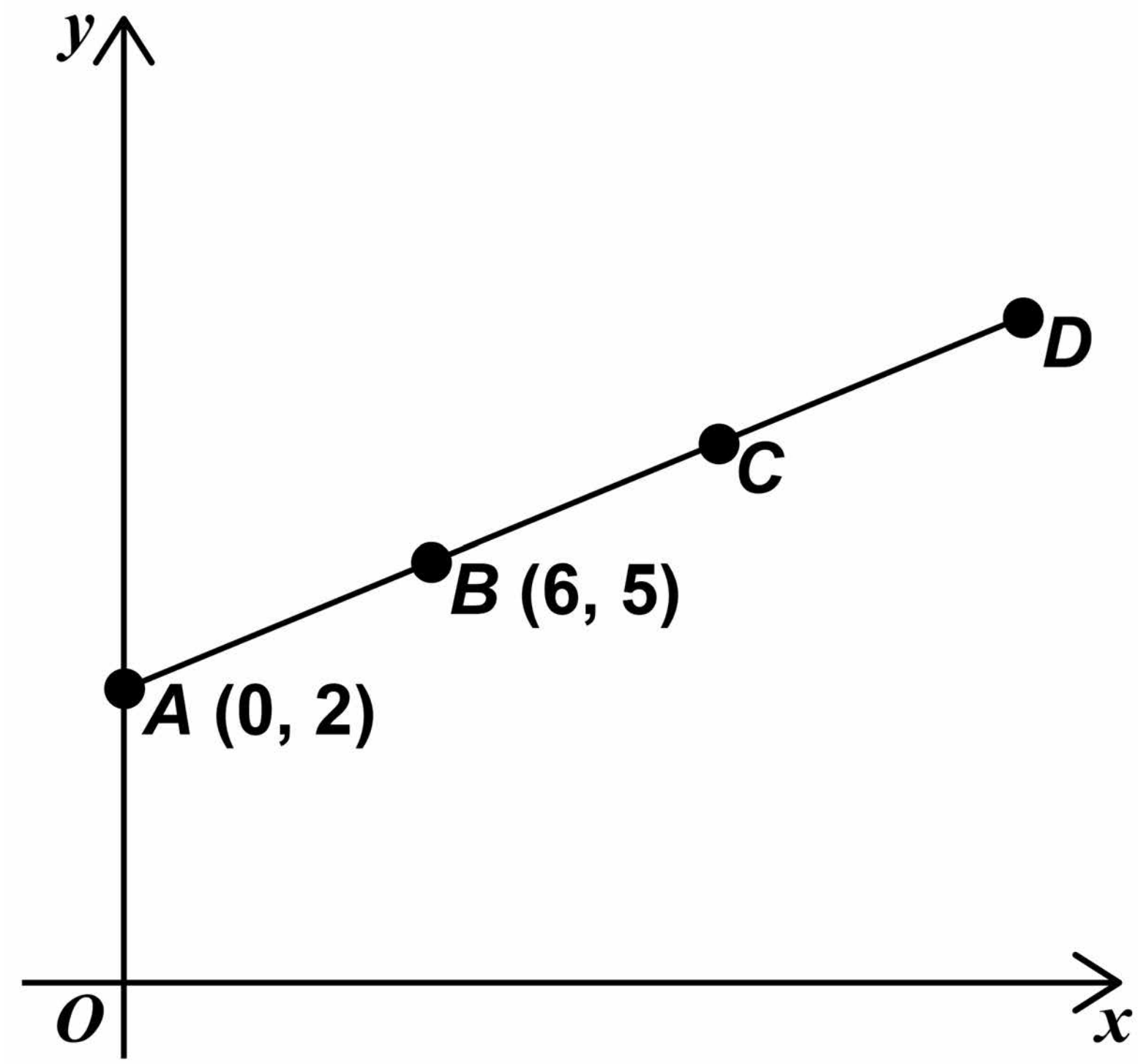

A **(0, 2) and** ***B*** **(6, 5) are points on the straight line** ***ABCD*****.**

The diagram is not drawn accurately.

www.xtrapapers.com

$AB = BC = CD$

Work out the coordinates of *D*.
[3 marks]

Answer (_____ , _____)

9

www.xtrapapers.com

27 A coin is thrown 50 times.
It lands on heads 31 times.

27 (a) Write down the relative frequency it lands on heads.
[1 mark]

Answer _____

www.xtrapapers.com

27 (b) Raj says,

"The coin is biased towards heads."

Use the data to give a reason why he might be correct.
[1 mark]

28 Solve $5(x + 3) < 60$
[2 marks]

Answer

www.xtrapapers.com

29 The range of a set of numbers is $15\frac{1}{4}$

The smallest number is $-2\frac{7}{8}$

Work out the largest number.

[3 marks]

Answer _____

www.xtrapapers.com

30 y is inversely proportional to x.
Complete the table. [2 marks]

x	12	6	
y		4	8

9

[Turn over]

www.xtrapapers.com

31

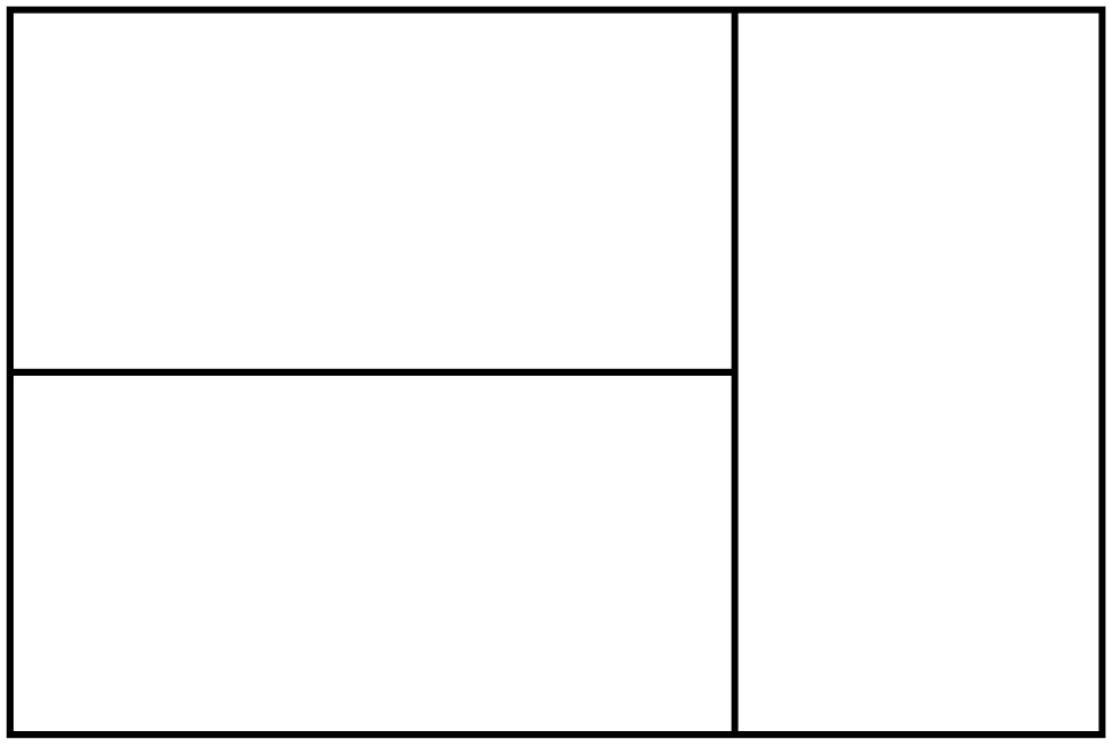

A large rectangle is made by joining three identical small rectangles as shown.

The diagram is not drawn accurately.

The perimeter of one small rectangle is 15 cm

Work out the perimeter of the large rectangle.
[4 marks]

www.xtrapapers.com

Answer _____ cm

[Turn over]

www.xtrapapers.com

32 **Put these numbers in order from smallest to largest.**
[2 marks]

8×10^{-4} 4×10^{-2}

6×10^{-4} 0.07

Smallest _____

_____

_____

Largest _____

END OF QUESTIONS

6

www.xtrapapers.com

There are no questions printed on this page

www.xtrapapers.com

There are no questions printed on this page

For Examiner's Use	
Pages	Mark
4–5	
6–9	
10–13	
14–17	
18–21	
22–24	
25–27	
28–29	
30–33	
34–37	
38–41	
42–44	
TOTAL	

Copyright information

For confidentiality purposes, from the November 2015 examination series, acknowledgements of third party copyright material will be published in a separate booklet rather than including them on the examination paper or support materials. This booklet is published after each examination series and is available for free download from www.aqa.org.uk after the live examination series.

Permission to reproduce all copyright material has been applied for. In some cases, efforts to contact copyright-holders may have been unsuccessful and AQA will be happy to rectify any omissions of acknowledgements. If you have any queries please contact the Copyright Team, AQA, Stag Hill House, Guildford, GU2 7XJ.

Copyright © 2018 AQA and its licensors. All rights reserved.