www.xtrapapers.com
www.PapaCambridge.com

UNIVERSITY OF CAMBRIDGE INTERNATIONAL EXAMINATIONS
International General Certificate of Secondary Education

CANDIDATE NAME	

CENTRE NUMBER						CANDIDATE NUMBER				

* 2 8 8 0 7 5 8 7 8 6 *

BIOLOGY **0610/53**

Paper 5 Practical Test **May/June 2010**

1 hour 15 minutes

Candidates answer on the Question Paper.

Additional Materials: As listed in Confidential Instructions.

READ THESE INSTRUCTIONS FIRST

Write your Centre number, candidate number and name on all the work you hand in.
Write in dark blue or black pen.
You may use a medium (HB) pencil for any diagrams or graphs.
Do not use staples, paper clips, highlighters, glue or correction fluid.
DO **NOT** WRITE IN ANY BARCODES.

Answer **both** questions.

At the end of the examination, fasten all your work securely together.
The number of marks is given in brackets [ ] at the end of each question or part question.

For Examiner's Use	
1	
2	
Total	

This document consists of **10** printed pages and **2** blank pages.

© UCLES 2010

www.xtrapapers.com

www.PapaCambridge.com

For
iner's

1 A herbivore is an animal that gets its energy by eating plants.
A carnivore is an animal that gets its energy by eating other animals.

Fig. 1.1 shows the skulls with teeth of a sheep and of a dog.

sheep

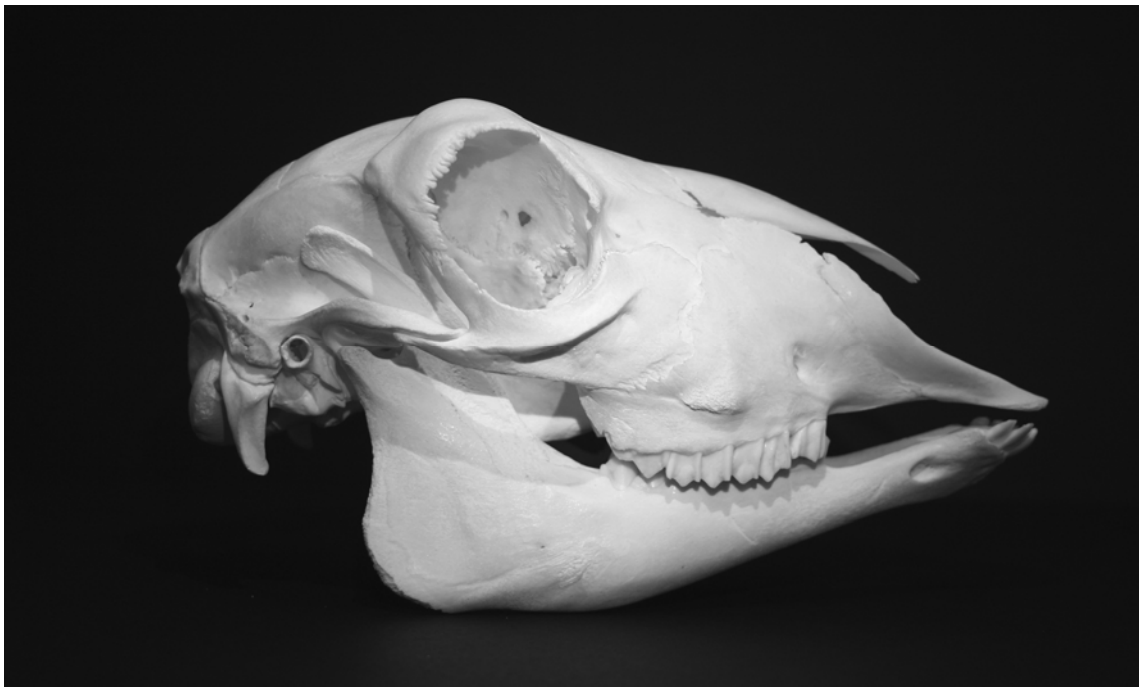

dog

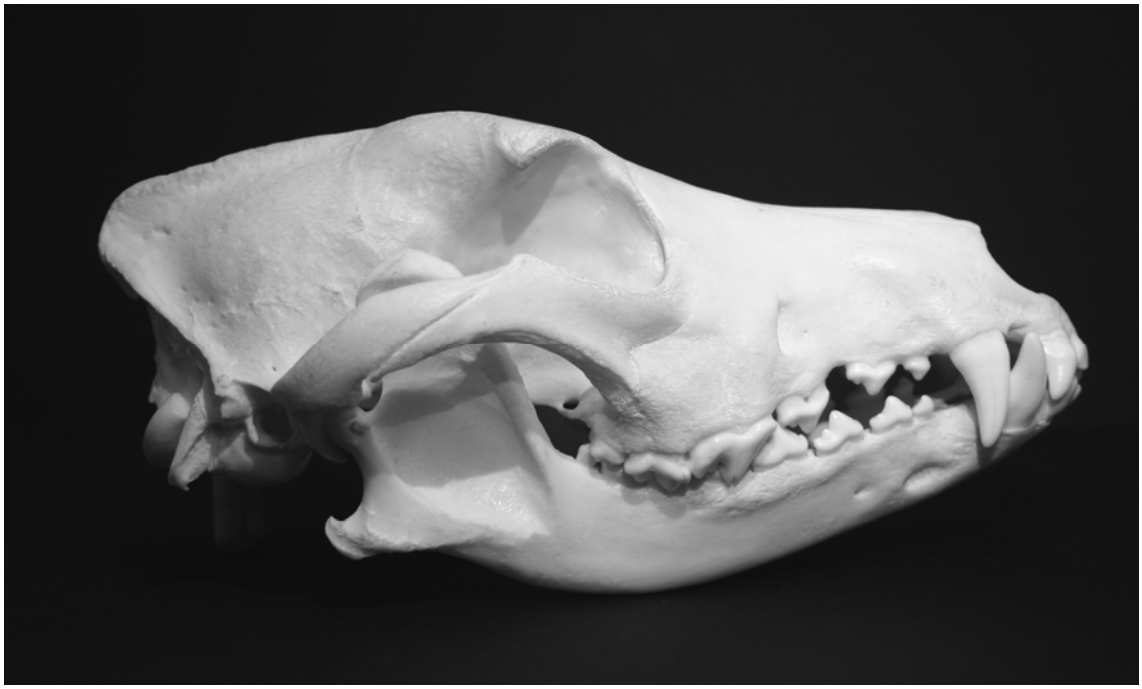

Fig. 1.1

www.xtrapapers.com

www.PapaCambridge.com

For Examiner's

(a) **(i)** Describe **one** similarity, related to nutrition, that you can observe betwe teeth of the two skulls.

.....

..... [1]

(ii) Complete Table 1.1. to give two differences, related to nutrition, that you can observe between the teeth of the two skulls.

Table 1.1

	sheep	dog
difference 1		
difference 2		

[2]

www.xtrapapers.com

www.PapaCambridge.com

For Examiner's

(b) (i) Using the mirror provided, view your teeth.

Complete the Table 1.2 to show which type of teeth you have present. Write letter in each box to show the type of tooth, using the following letters to identify your teeth:

C = canine
I = incisor
M = molar
P = premolar
X = no tooth present

Table 1.2

teeth of upper jaw

middle of jaw

teeth of lower jaw

[2]

(ii) Describe two ways in which your teeth differ from the teeth of the dog shown in Fig. 1.1.

.....

.....

.....

..... [2]

www.xtrapapers.com

www.PapaCambridge.com

For Examiner's

Much of the food that we eat is cooked. This softens the materials.

You are provided with a sample of raw leaves, labelled **S1** and a sample of cooked leaves of the same species, labelled **S2.**

You are going to investigate the effect of cooking on the carbohydrate content of these leaves.

(c) **(i)** Describe how you would safely test **S1** and **S2** to compare their reducing sugar content.

.....

.....

.....

.....

.....

.....

..... [5]

(ii) Describe how you would test **S1** and **S2** to compare their starch content.

.....

.....

..... [2]

www.xtrapapers.com

www.PapaCambridge.com

For Examiner's

(iii) Carry out these tests on **S1** and **S2** and record your observations in Table 1.

Table 1.3

	S1	**S1**
reducing sugar	....	....
starch	.....	.....

[4]

(iv) What do your results indicate about the effect of cooking on the carbohydrate content of these leaves?

.....

.....

.....

..... [2]

(v) Suggest an explanation for the results you obtained.

.....

.....

..... [1]

[Total: 21]

www.xtrapapers.com

www.PapaCambridge.com

For Examiner's

2 You are provided with ten leaves attached to a branch, labelled **S3**.

The leaves vary in size as they are at different stages of development along the branch.

Lay the branch flat on the bench.

(a) **(i)** Describe the arrangement of the leaves on the branch.

.....

.....

..... [2]

(ii) Make a large, labelled drawing of the lower surface of the largest leaf while still attached to the branch.

[4]

www.xtrapapers.com

www.PapaCambridge.com

Question 2 continues on Page 9

www.xtrapapers.com

www.PapaCambridge.com

For Examiner's

(iii)

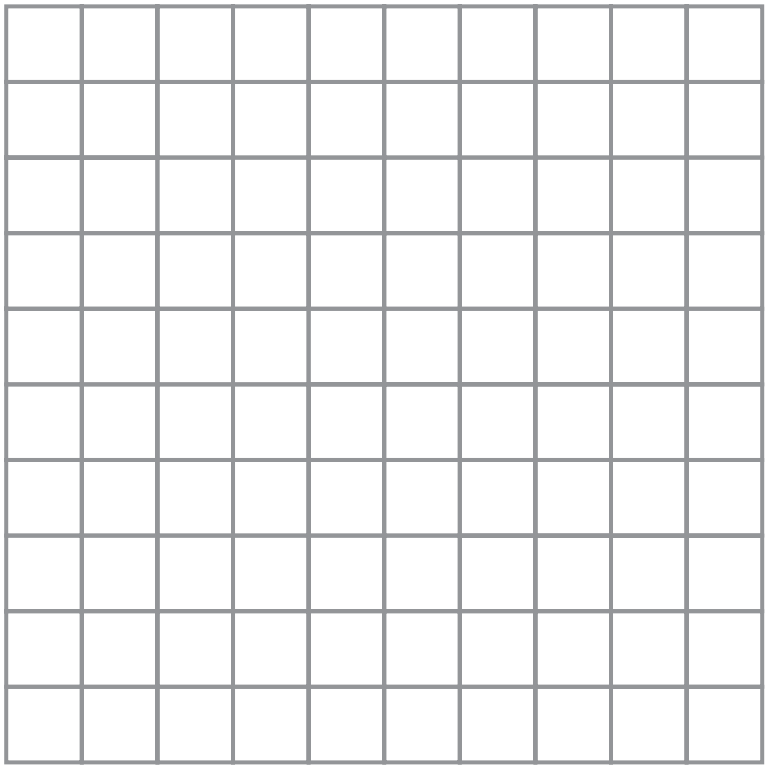

Measure the size of the grid squares.

Remove the leaf you have drawn and lay it flat on the printed grid below.

Draw the outline of the leaf and calculate the leaf area of this leaf.

Show your working.

Space for working

leaf area ..... [2]

www.xtrapapers.com

www.PapaCambridge.com

For Examiner's

(b) Detach the leaf at one end of the branch.

(i) Measure the length of the blade of this leaf in mm and record it in Table 2.1. If the leaf has a leaf stalk, do **not** include this in the measurement.

Repeat for all the remaining leaves on the branch, in order, including the leaf you measured in **(a)(iii)**.

Table 2.1

Leaf number from end of branch	Length of leaf blade / mm
1	
2	
3	
4	
5	
6	
7	
8	
9	
10	

[3]

www.xtrapapers.com

www.PapaCambridge.com

For Examiner's

(ii)

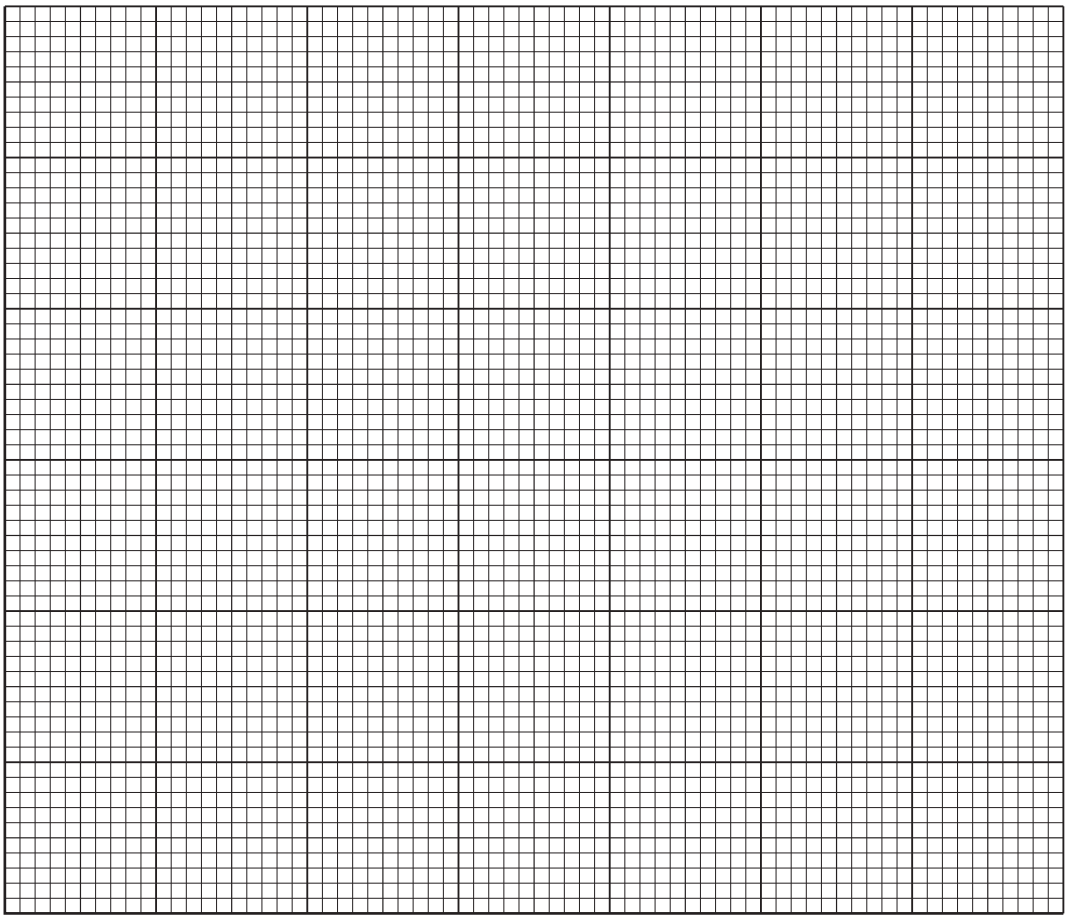

Plot the data to show the relationship between the position of the leaf on the branch and the length of leaf blade.

[5]

(iii) Using your graph, describe the relationship between the position of the leaf on the branch and the length of leaf blade.

.....

.....

.....

..... [3]

[Total: 19]

www.xtrapapers.com

www.PapaCambridge.com

BLANK PAGE

Permission to reproduce items where third-party owned material protected by copyright is included has been sought and cleared where possible. Every reasonable effort has been made by the publisher (UCLES) to trace copyright holders, but if any items requiring clearance have unwittingly been included, the publisher will be pleased to make amends at the earliest possible opportunity.

University of Cambridge International Examinations is part of the Cambridge Assessment Group. Cambridge Assessment is the brand name of University of