www.xtrapapers.com

UNIVERSITY OF CAMBRIDGE INTERNATIONAL EXAMINATIONS
International General Certificate of Secondary Education

CANDIDATE NAME	

CENTRE NUMBER						CANDIDATE NUMBER				

BIOLOGY **0610/63**

Paper 6 Alternative to Practical **May/June 2011**

1 hour

Candidates answer on the Question Paper

Additional Materials: ruler

READ THESE INSTRUCTIONS FIRST

Write your Centre number, candidate number and name on all the work you hand in.
Write in dark blue or black pen.
You may use a pencil for any diagrams or graphs.
Do not use staples, paper clips, highlighters, glue or correction fluid.
DO **NOT** WRITE IN ANY BARCODES.

Answer **all** questions.
At the end of the examination, fasten all your work securely together.
The number of marks is given in brackets [ ] at the end of each question or part question.

For Examiner's Use	
1	
2	
3	
Total	

This document consists of **9** printed pages and **3** blank pages.

© UCLES 2011

www.xtrapapers.com

For Examiner's Use

1 Some students carried out tests for vitamin C.

They were provided with three vitamin C solutions, **S1**, **S2** and **S3**.

S1 had a concentration of 0.2% vitamin C.
S2 had a concentration of 0.05% vitamin C.
The concentration of **S3** was not known.

- The students measured 1 cm^3 of starch solution into a test-tube.
- They added 1 cm^3 of solution **S1**.
- The students added iodine solution, counting drop by drop, until a blue colour appeared. This was the end-point for solution **S1**.
- They repeated the test on solutions **S2** and **S3**.

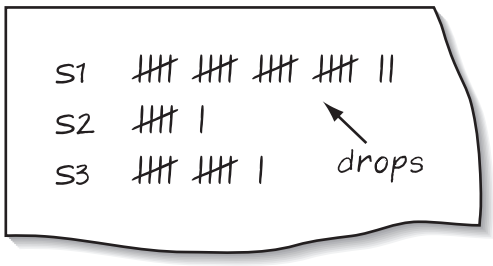

These are the results that the students recorded.

(a) Record the students' observations in a suitable table using the space below.

[4]

www.xtrapapers.com

For Examiner's Use

(b) Use these results to suggest the approximate vitamin C concentration of **S3**.

Give reasons for your answer.

.....

.....

.....

.....

.....

..... [3]

(c) Suggest **four** ways in which you could improve this method to find the concentration of an unknown vitamin C solution.

1. .....

.....

2. .....

.....

3. .....

.....

4. .....

..... [4]

www.xtrapapers.com

For Examiner's Use

(d) Fig. 1.1 shows the results of a similar investigation into the concentration of vitamin C in five fruit juices. The students counted the number of drops of iodine solution used to reach the end-point for each fruit juice.

Blackcurrant 48	Pineapple 5
Orange 16	Lemon 12
Strawberry 22	

Fig. 1.1

(i)

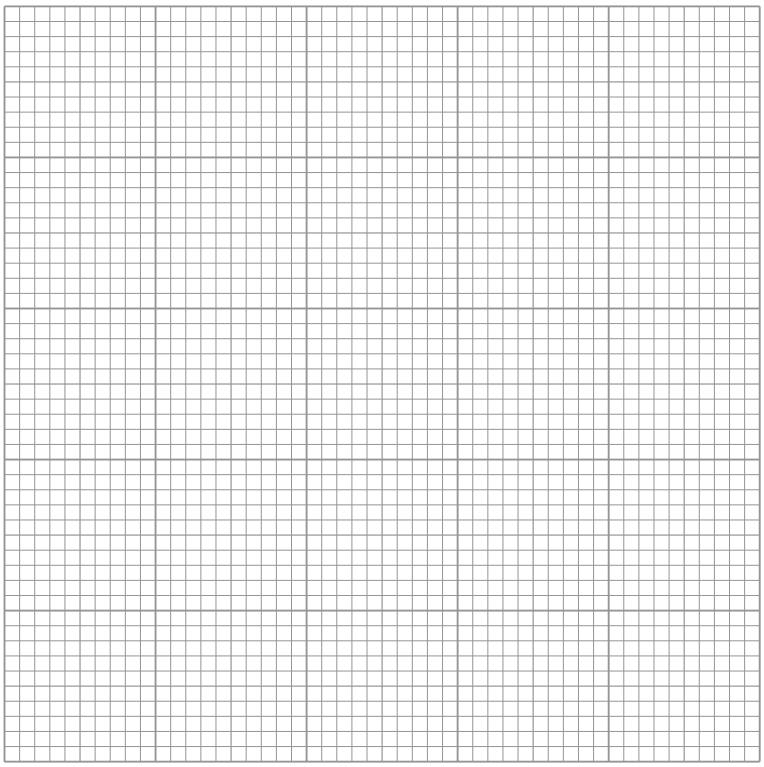

On the grid below plot the data from Fig. 1.1 to show the variation in the number of drops of iodine solution required to reach the end-point.

[5]

(ii) State which fruit juice has the highest concentration of vitamin C.

..... [1]

[Total: 17]

www.xtrapapers.com

BLANK PAGE

Question 2 begins on Page 6

www.xtrapapers.com

For Examiner's Use

2

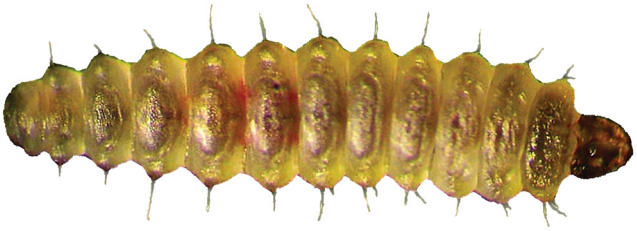

Fig. 2.1

Fig. 2.1 shows a photograph of the larva of an insect.

(a) **(i)** In the space below make a large drawing of the larva shown in Fig. 2.1.

Labels are **not** needed.

[5]

www.xtrapapers.com

For Examiner's Use

(ii) Measure the length of the larva in Fig. 2.1 and in your drawing.

length of larva in Fig. 2.1 .....

length of larva in your drawing ..... [2]

(iii) Calculate the magnification of your drawing compared with the larva in Fig. 2.1.

Show your working.

magnification ..... [2]

www.xtrapapers.com

For Examiner's Use

(b) The larva eats through leaf tissue making tunnels in which it lives.

Fig 2.2 shows part of a leaf that has been damaged by these tunnels.

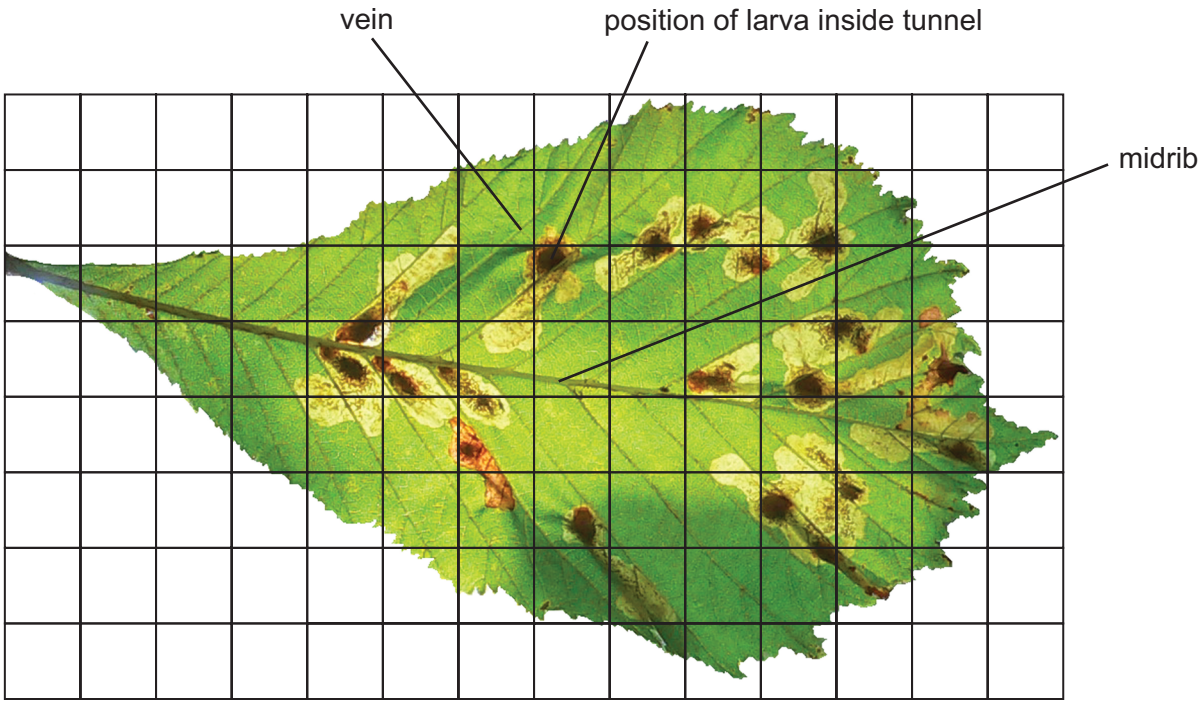

Fig. 2.2

(i) Calculate the percentage of the leaf area which has been damaged by the tunnels.

Show your working.

answer ..... % [3]

(ii) Suggest and explain why the tunnels do not extend across the leaf midrib.

.....

.....

.....

..... [2]

www.xtrapapers.com

For Examiner's Use

(iii) Suggest two reasons why the leaf in Fig. 2.2 may die and fall off.

1. .....

.....

2. .....

..... [2]

(c)

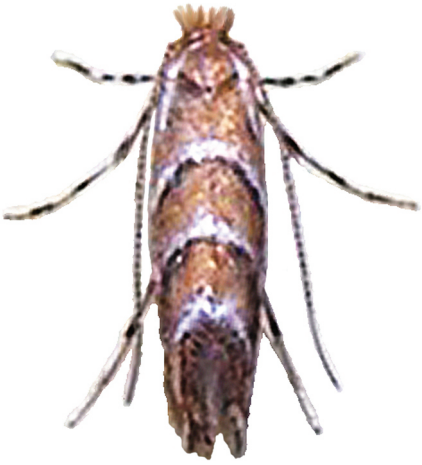

Fig. 2.3 and Fig. 2.4 show the moth.

The larva in Fig. 2.1 becomes a moth.

Fig. 2.3

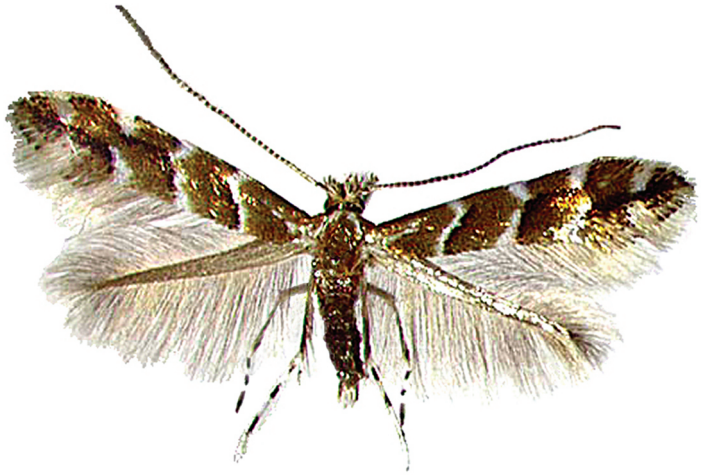

Fig. 2.4

Look at Fig. 2.3 and Fig. 2.4.

(i) State **one** visible feature of this moth which is used to classify it as an arthropod.

..... [1]

(ii) State three visible features of this moth which are used to classify it as an insect.

1. .....

2. .....

3. ..... [3]

[Total: 20]

www.xtrapapers.com

For Examiner's Use

3

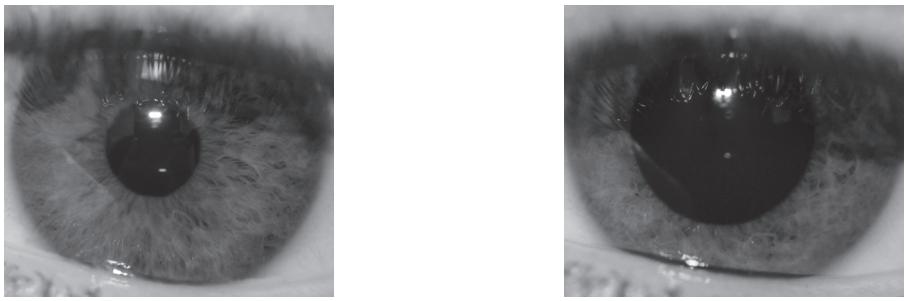

Fig. 3.1 shows two photographs of a person's eye.

In photograph **A** the person was looking out of a window.

In photograph **B** the person had turned away from the window.

A **B**

Fig 3.1

(a) Describe what happened to the diameter of the pupil in photograph **B**.

..... [1]

(b) Explain your observation.

.....

.....

.....

.....

..... [2]

[Total: 3]

www.xtrapapers.com

BLANK PAGE

www.xtrapapers.com

BLANK PAGE

Permission to reproduce items where third-party owned material protected by copyright is included has been sought and cleared where possible. Every reasonable effort has been made by the publisher (UCLES) to trace copyright holders, but if any items requiring clearance have unwittingly been included, the publisher will be pleased to make amends at the earliest possible opportunity.

University of Cambridge International Examinations is part of the Cambridge Assessment Group. Cambridge Assessment is the brand name of University of Cambridge Local Examinations Syndicate (UCLES), which is itself a department of the University of Cambridge.

© UCLES 2011