www.xtrapapers.com

UNIVERSITY OF CAMBRIDGE INTERNATIONAL EXAMINATIONS
International General Certificate of Secondary Education

CANDIDATE NAME	

CENTRE NUMBER						CANDIDATE NUMBER				

* 4 9 9 0 1 8 1 5 4 9 *

BIOLOGY **0610/62**

Paper 6 Alternative to Practical **October/November 2011**

1 hour

Candidates answer on the Question Paper

Additional Materials: ruler

READ THESE INSTRUCTIONS FIRST

Write your Centre number, candidate number and name on all the work you hand in.
Write in dark blue or black pen.
You may use a pencil for any diagrams or graphs.
Do not use staples, paper clips, highlighters, glue or correction fluid.
DO **NOT** WRITE IN ANY BARCODES.

Answer **all** questions.
At the end of the examination, fasten all your work securely together.
The number of marks is given in brackets [ ] at the end of each question or part question.

For Examiner's Use	
1	
2	
3	
Total	

This document consists of **8** printed pages.

© UCLES 2011

UNIVERSITY of CAMBRIDGE International Examinations

www.xtrapapers.com

For Examiner's Use

1

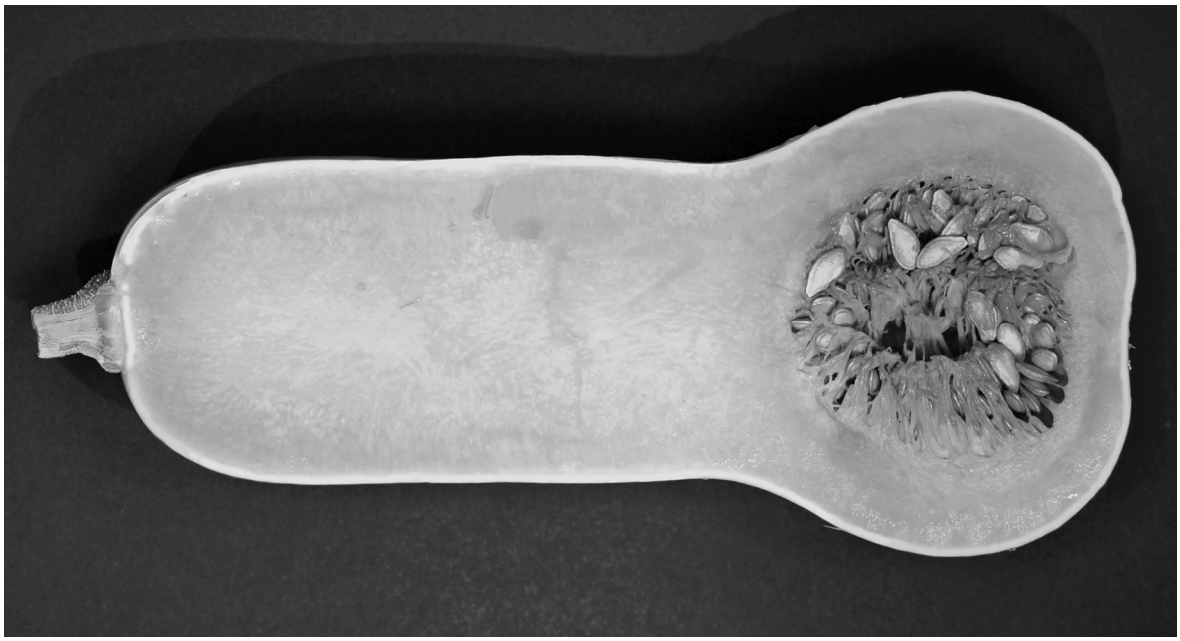

Fig. 1.1

Fig. 1.1 shows a longitudinal section through a butternut squash, *Cucurbita moschata*.

This whole structure is a fruit.

(a) Make a large, labelled diagram of the fruit to show
- the arrangement of the seeds
- the thickness of the fruit wall.

[5]

www.xtrapapers.com

For Examiner's Use

Fig. 1.2 shows two seeds from this fruit.

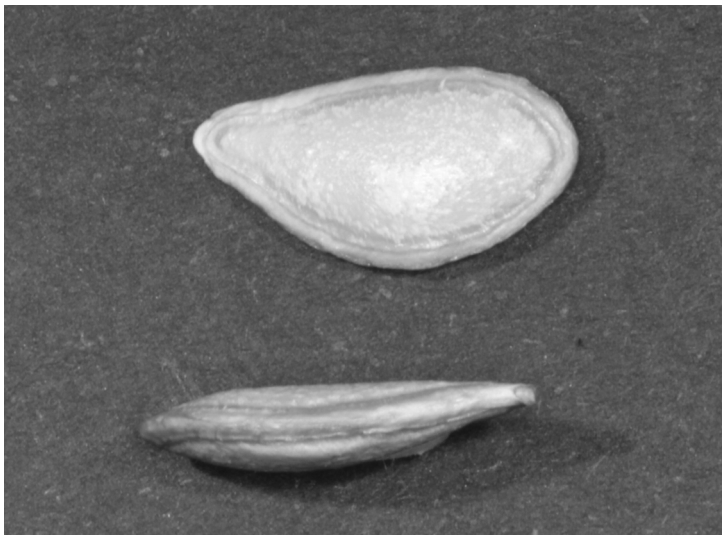

Fig. 1.2

(b) Describe the external appearance of this seed.

.....

.....

.....

..... [2]

www.xtrapapers.com

For Examiner's Use

Fig. 1.3 shows a seedling which has grown from a seed taken from this fruit.

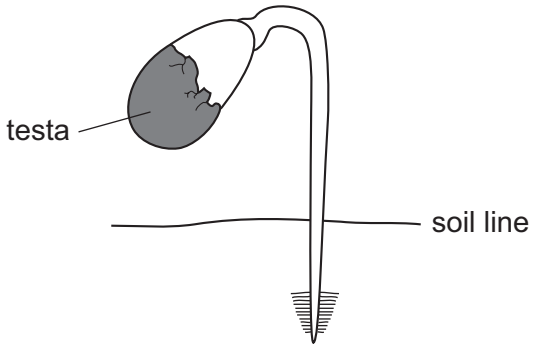

Fig. 1.3

(c) Complete the labelling of the seedling on Fig. 1.3.
The testa (seed coat) of this seedling has been labelled for you. [2]

(d) The internal contents of the seed will contain an embryo and stored food materials for germination.

Describe how you could carry out food tests on the internal structure of the seed to show if the seed contained fat or starch.

fat .....

.....

.....

starch .....

.....

..... [4]

(e) Describe how you would germinate these seeds.
Include the environmental conditions required.

.....

.....

.....

.....

.....

..... [4]

[Total: 17]

www.xtrapapers.com

For Examiner's Use

2 An investigation was carried out to find the effect of salt (sodium chloride) solution, on potato tissue.

A large potato was cut into long thin strips, called chips. Each chip measured 60 mm in length.

One chip was placed in a concentrated salt solution and another chip was placed in distilled water.

After three hours these chips were removed from the liquids.

The chips are shown in Fig. 2.1.

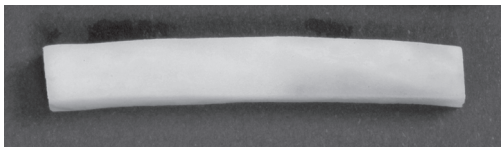

salt solution

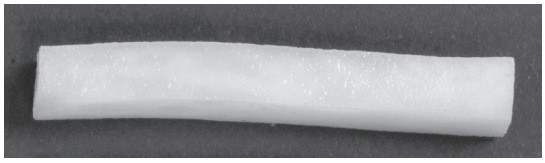

distilled water

Fig. 2.1

(a) (i) Measure the length of the chips in Fig. 2.1.
Calculate any change in length.
Record your measurements in Table 2.1.

Table 2.1

	chip in salt solution	chip in distilled water
length / mm		
change / mm		

[2]

www.xtrapapers.com

For Examiner's Use

(ii) Explain the changes that you have recorded for these two chips.

.....

.....

.....

.....

.....

.....

.....

.....

.....

..... [4]

(b) A similar investigation was carried out by a group of students.
They measured the mass of five chips before putting each chip in a different concentration of **sucrose** solution.
The chips were left in the solution for two hours.
After two hours each chip was removed from the sucrose solution and its mass measured.

Their results are shown in Table 2.2.

Table 2.2

concentration of sucrose solution / g dm^{-3}	mass at start / g	mass after 2 hours / g	difference in mass / g	percentage change
0.0	1.36	1.49	+0.13	+9.56
35.0	1.41	1.48	+0.07	+4.96
70.0	1.46	1.47	+0.01	+0.68
175.0	1.47	1.38	–0.09	–6.12
345.0	1.45	1.31	–0.14	.....

www.xtrapapers.com

For Examiner's Use

(i) Complete Table 2.2 by calculating the percentage change in mass for the most concentrated solution. Show your working.

[1]

(ii) Suggest why it is necessary to calculate the percentage change in mass when comparing the chips.

.....

..... [1]

(iii)

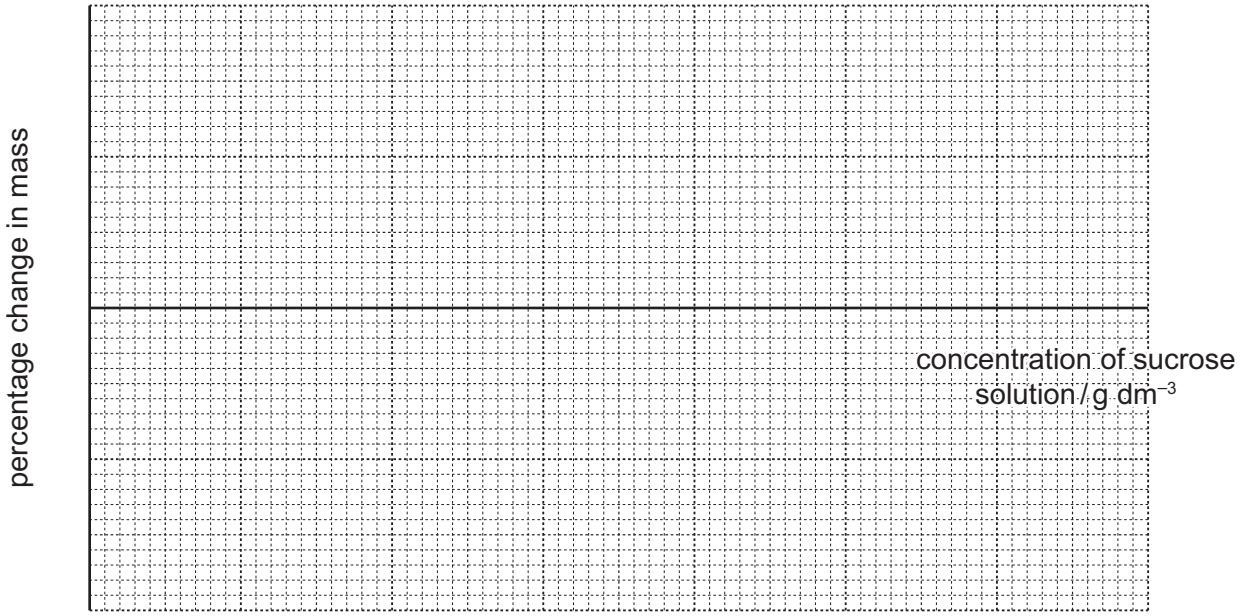

Plot a graph to show the percentage change in mass against the concentration of the sucrose solution. Use the grid and axes provided.

[4]

(c) (i) Use your graph to find the concentration of sucrose solution in which the mass of chip would stay the same.

..... g dm^{-3} [1]

(ii) Explain why the mass of a chip in this solution would stay the same.

.....

.....

..... [1]

[Total: 14]

www.xtrapapers.com

For Examiner's Use

3

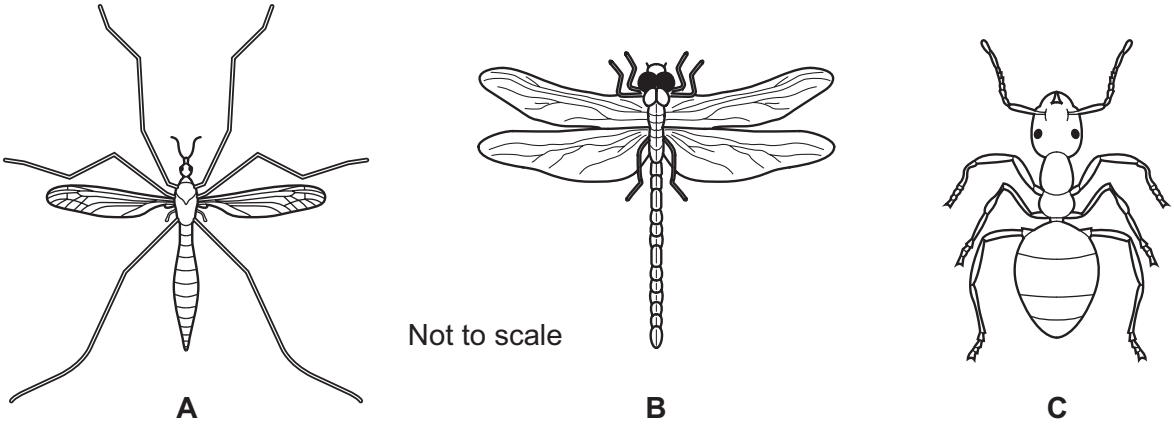

Fig. 3.1

Fig. 3.1 shows three animals **A**, **B** and **C** which belong to the same group of arthropods.

(a) **(i)** List three visible features, other than size, which are used to classify them all in the same group of arthropods.

1 .....

2 .....

3 ..... [3]

(ii) Give one visible difference, other than size, between animal,

A and **B** .....

A and **C** ..... [2]

(iii) Name the group of arthropods to which these three animals belong.

..... [1]

(b) Name one other group of arthropods and describe how this group differs from the one you have named in **(a)(iii)**.

group of arthropods .....

difference 1 .....

difference 2 ..... [3]

[Total: 9]

Permission to reproduce items where third-party owned material protected by copyright is included has been sought and cleared where possible. Every reasonable effort has been made by the publisher (UCLES) to trace copyright holders, but if any items requiring clearance have unwittingly been included, the publisher will be pleased to make amends at the earliest possible opportunity.

University of Cambridge International Examinations is part of the Cambridge Assessment Group. Cambridge Assessment is the brand name of University of Cambridge Local Examinations Syndicate (UCLES), which is itself a department of the University of Cambridge.

© UCLES 2011