www.xtrapapers.com
www.PapaCambridge.com

International General Certificate of Secondary Education
CAMBRIDGE INTERNATIONAL EXAMINATIONS

CHEMISTRY 0620/1

PAPER 1 Multiple Choice

OCTOBER/NOVEMBER SESSION 2002

45 minutes

Additional materials:
- Multiple Choice answer sheet
- Soft clean eraser
- Soft pencil (type B or HB is recommended)

TIME 45 minutes

INSTRUCTIONS TO CANDIDATES

Do not open this booklet until you are told to do so.

Write your name, Centre number and candidate number on the answer sheet in the spaces provided unless this has already been done for you.

There are **forty** questions in this paper. Answer **all** questions. For each question, there are four possible answers, **A**, **B**, **C** and **D**. Choose the **one** you consider correct and record your choice in **soft pencil** on the separate answer sheet.

Read very carefully the instructions on the answer sheet.

INFORMATION FOR CANDIDATES

Each correct answer will score one mark. A mark will not be deducted for a wrong answer.

Any rough working should be done in this booklet.

A copy of the Periodic Table is printed on page 16.

This question paper consists of 16 printed pages.

www.xtrapapers.com
www.PapaCambridge.com

1 Heating a liquid causes it to become a vapour.

What happens to the molecules of the liquid during this process?

	the molecules become bigger	the molecules move further apart
A	✓	✓
B	✓	✗
C	✗	✓
D	✗	✗

2

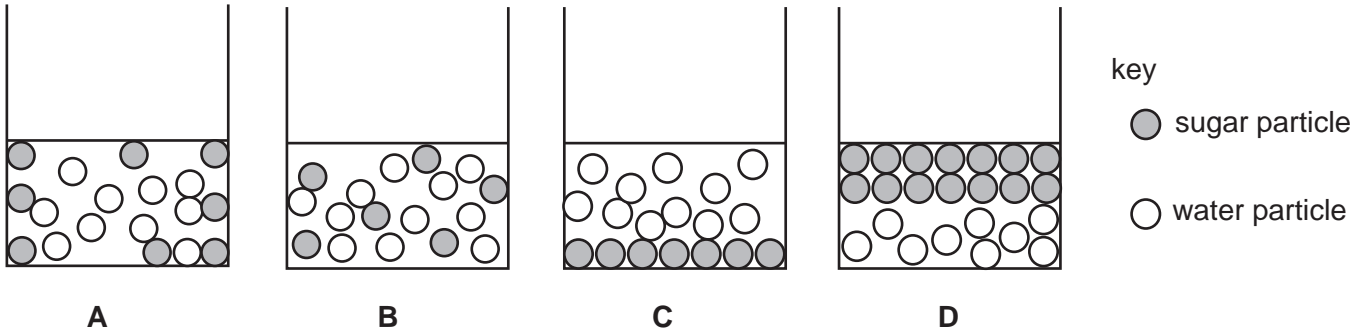

Some sugar is dissolved in water.

Which diagram shows how the particles are arranged in the solution?

3 Which stages occur in distillation?

A condensation then evaporation

B condensation then filtration

C evaporation then condensation

D filtration then evaporation

www.xtrapapers.com
www.PapaCambridge.com

4

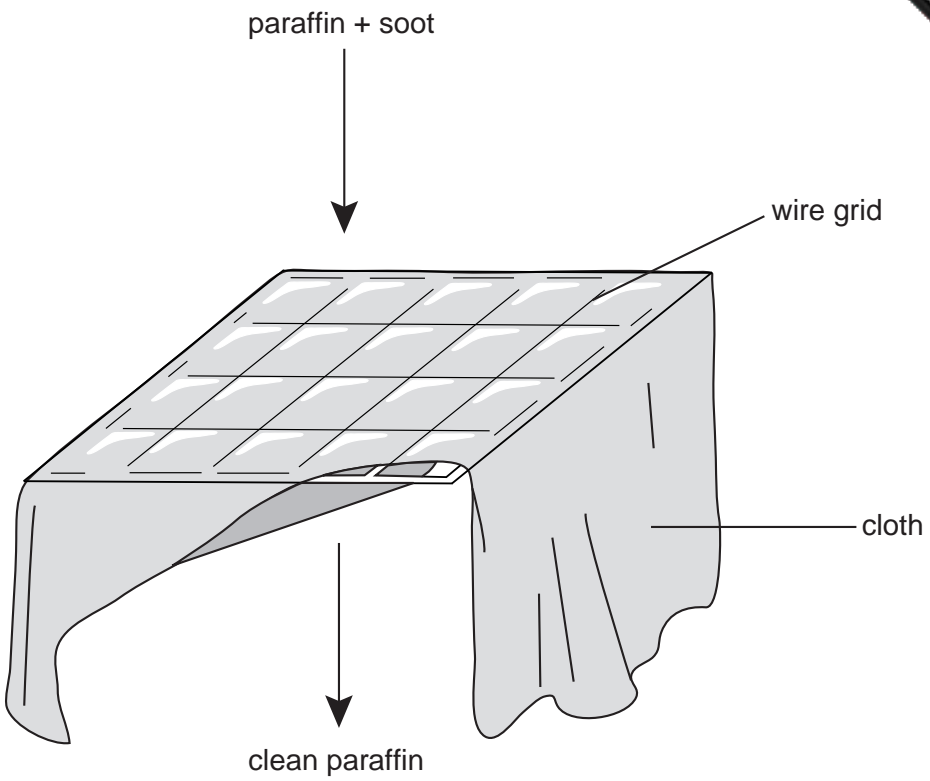

Some paraffin is contaminated with soot (carbon). The soot is removed as shown.

Which method is used to remove the soot?

A cracking

B crystallisation

C diffusion

D filtration

5

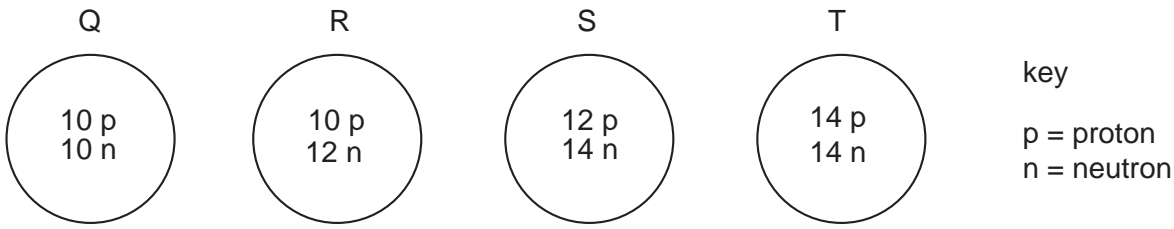

The diagrams show the nuclei of four different atoms.

Which two atoms are isotopes of each other?

A Q and R **B** Q and T **C** R and S **D** S and T

6 Which atom has twice as many neutrons as protons?

A $^{1}_{1}H$ **B** $^{2}_{1}H$ **C** $^{3}_{1}H$ **D** $^{4}_{2}He$

www.xtrapapers.com
www.PapaCambridge.com

7 Which change takes place when an atom becomes a positive ion?

A An electron is added.

B An electron is removed.

C A proton is added.

D A proton is removed.

8

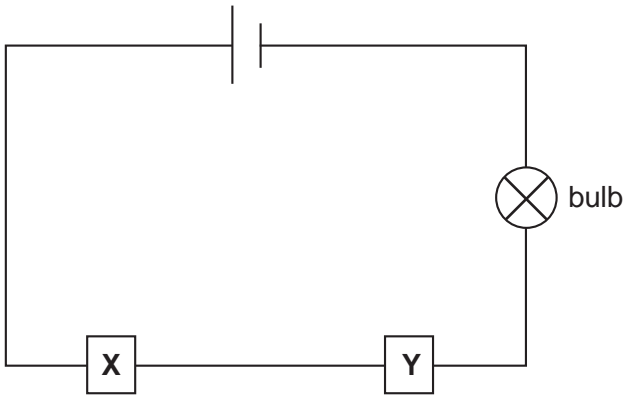

The diagram shows an electric circuit.

For which two substances at **X** and **Y** does the bulb light up?

	X	Y
A	copper	graphite
B	copper	poly(ethene)
C	rubber	graphite
D	rubber	poly(ethene)

9 One method of producing carbon dioxide is to react calcium carbonate with dilute hydrochloric acid.

What is the balanced chemical equation for the reaction?

A $CaCO_3 + HCl \longrightarrow CaO + CO_2 + HCl$

B $CaCO_3 + 2HCl \longrightarrow CaCl_2 + CO_2 + H_2O$

C $CaCO_3 + 4HCl \longrightarrow CaCl_4 + CO_2 + H_2 + H_2O$

D $Ca(HCO_3)_2 + HCl \longrightarrow CaCl + 2CO_2 + H_2O$

www.xtrapapers.com
www.PapaCambridge.com

10

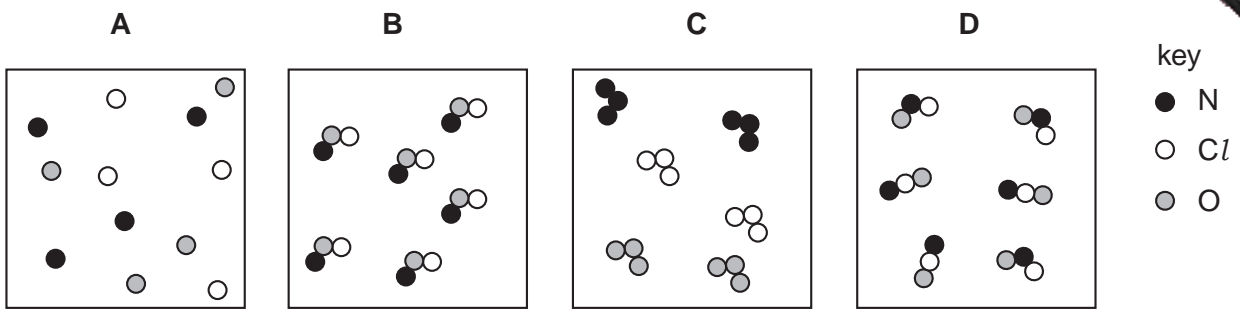

A gas has the molecular formula NOC*l*.

Which diagram could show molecules of the pure gas NOC*l*?

11

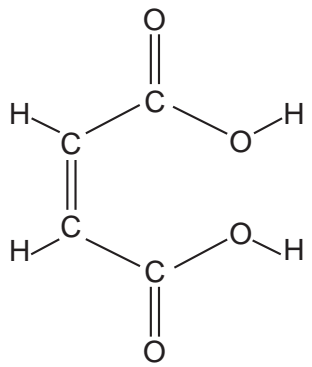

Butenedioic acid has the structure shown.

What is the molecular formula of butenedioic acid?

A CHO **B** $C_4H_4O_4$ **C** $C_6H_4O_2$ **D** $C_6H_4O_6$

www.xtrapapers.com
www.PapaCambridge.com

12

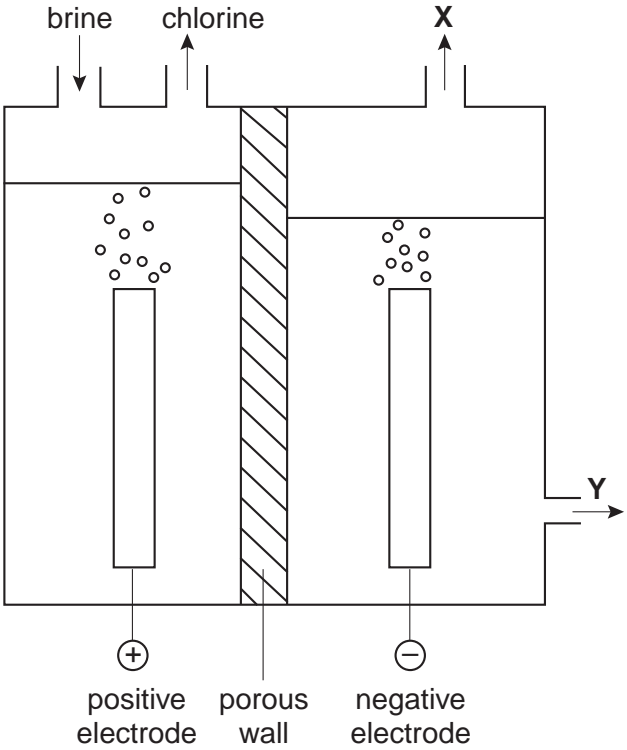

The diagram represents the electrolysis of brine (aqueous sodium chloride).

What are products **X** and **Y**?

	X	Y
A	hydrogen	aqueous sodium hydroxide
B	hydrogen	hydrochloric acid
C	oxygen	aqueous sodium hydroxide
D	oxygen	hydrochloric acid

13

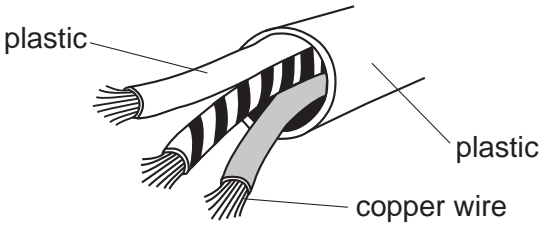

Copper wires in an electricity cable are covered in plastic.

Why is plastic used?

A It is an insulator.

B It is a polymer.

C It is hard.

www.xtrapapers.com
www.PapaCambridge.com

14

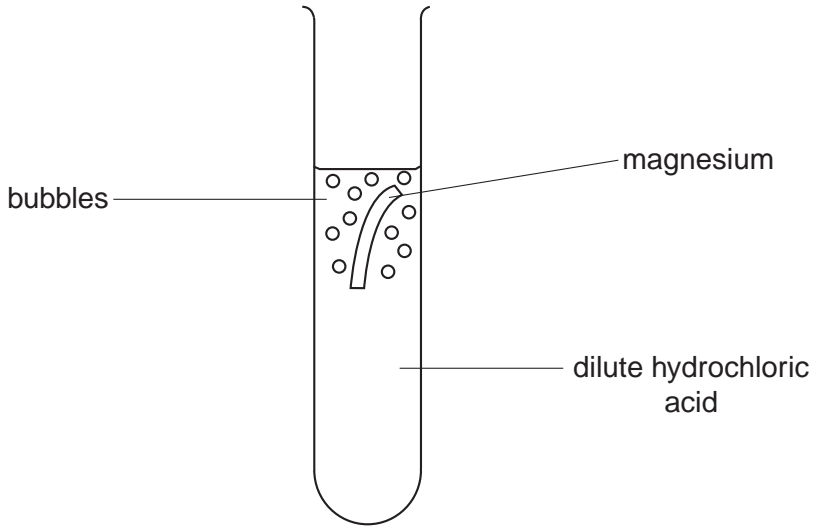

A piece of magnesium is dropped into a test-tube containing dilute hydrochloric acid.

Why does the test-tube become warm?

A Hydrogen is produced.

B The magnesium neutralises the acid.

C The reaction is endothermic.

D The reaction is exothermic.

15 An explosion in a coal mine was caused by the ignition of a mixture of methane and air.

Why did the mixture explode?

A The heat absorbed by burning decreased the rate of burning.

B The heat absorbed by burning increased the rate of burning.

C The heat liberated by burning decreased the rate of burning.

D The heat liberated by burning increased the rate of burning.

www.xtrapapers.com
www.PapaCambridge.com

16

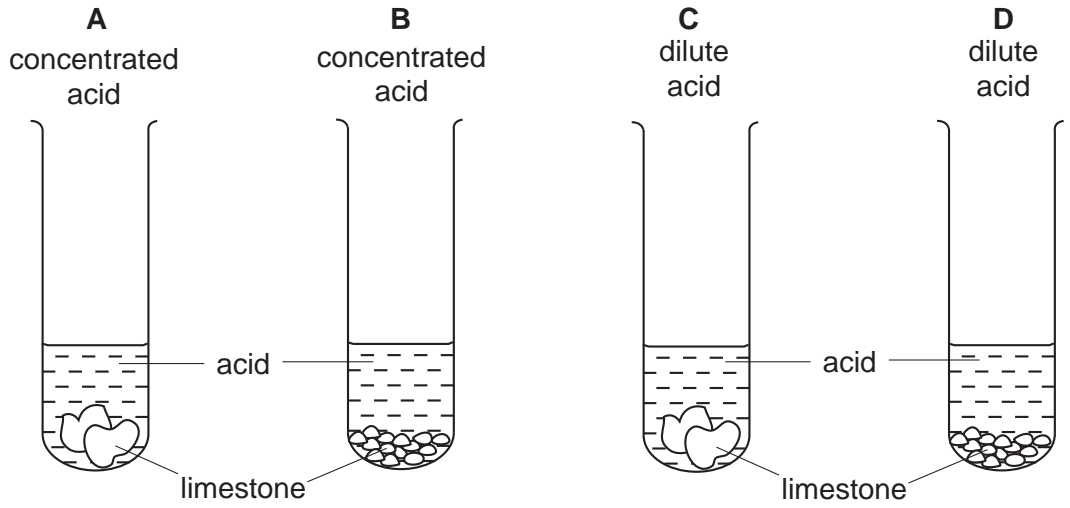

The diagram shows an experiment to compare the speed of reaction when limestone is added to acid.

In which test-tube is the reaction most rapid?

17 Which properties does a transition element have?

	density	melting point
A	high	high
B	high	low
C	low	high
D	low	low

18 Which metals can be obtained by heating their oxides with carbon?

	copper	iron	magnesium
A	✗	✓	✓
B	✓	✓	✗
C	✗	✗	✓
D	✓	✗	✗

19 Aqueous lead(II) nitrate is added to a solution containing iodide ions. Lead(II) iodide is formed.

Which type of reaction takes place?

A neutralisation

B oxidation

C precipitation

www.xtrapapers.com

www.PapaCambridge.com

20 Which element reacts with dilute sulphuric acid to produce hydrogen?

A carbon

B chlorine

C copper

D zinc

21 For which pH change is there the largest increase in acidity?

	initial pH	final pH
A	1	3
B	2	6
C	3	1
D	6	2

22 Which statement about the electrical conductivity of non-metals and the charge on their ions is correct?

	electrical conductivity	charge on ions
A	good	positive
B	good	negative
C	poor	positive
D	poor	negative

23 The corrosion of iron and its extraction from hematite are important processes.

Which terms describe the corrosion of iron and its extraction from hematite?

	corrosion	extraction
A	oxidation	oxidation
B	oxidation	reduction
C	reduction	oxidation
D	reduction	reduction

www.xtrapapers.com

www.PapaCambridge.com

24 A few drops of aqueous bromine are added to separate aqueous solutions of potass
potassium bromide and potassium iodide.

Which solutions do **not** remove the colour of the bromine?

A KBr and KC*l* only

B KBr and KI only

C KC*l* and KI only

D KBr, KC*l* and KI

25 Which metal produces a solution of a metal hydroxide when added to water?

A calcium

B copper

C iron

D zinc

26 A highly reactive metal is likely to

A form negative ions,

B occur naturally as an element,

C occur only as an oxide,

D oxidise rapidly in air.

www.xtrapapers.com
www.PapaCambridge.com

27

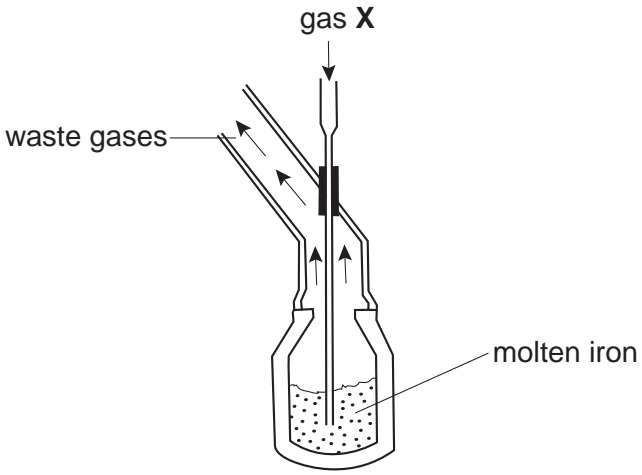

The diagram shows the manufacture of steel.

What could gas **X** be?

A carbon dioxide

B chlorine

C hydrogen

D oxygen

28 A student writes the following statements.

1 Aluminium is used in the manufacture of aircraft bodies.

2 Aluminium is used to make stainless steel.

3 Mild steel is used in the manufacture of car bodies.

Which statements are correct?

A 1 and 2 only

B 1 and 3 only

C 2 and 3 only

D 1, 2 and 3

29 Which substance is used in the purification of water?

A calcium sulphate

B carbon dioxide

C chlorine

D sodium chloride

www.xtrapapers.com
www.PapaCambridge.com

30 Which pollutant, found in car exhaust fumes, does **not** come from the fuel?

A carbon monoxide

B hydrocarbons

C lead compounds

D nitrogen oxides

31

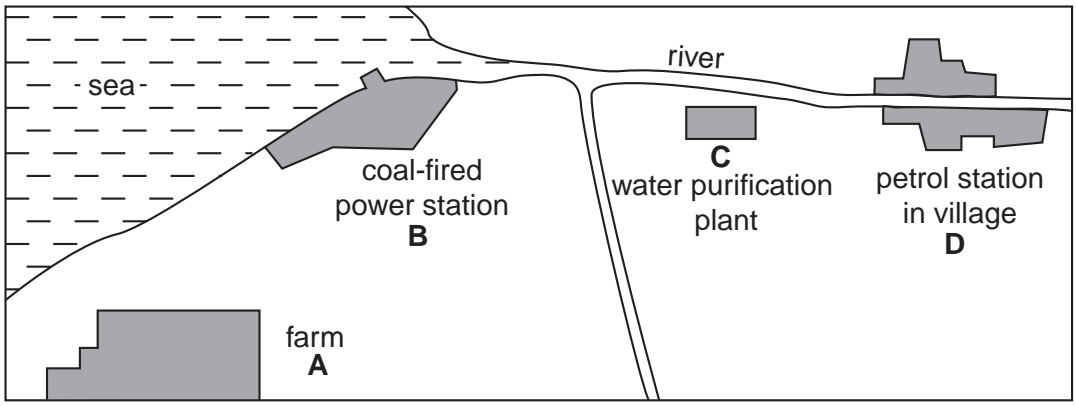

Which place on the map is most likely to be producing large quantities of sulphur dioxide?

32 Why does a bicycle chain that is coated with oil **not** rust?

A Oil dissolves any rust that forms.

B Oil reacts with rust causing oxidation.

C Oil reacts with oxygen so no rust forms.

D Oil stops oxygen and water getting to the chain.

33 Which two other compounds should be added to ammonium sulphate to make a complete NPK fertiliser?

A KNO_3, Na_2HPO_4

B K_2SO_4, KNO_3

C $NaCl$, $Ca_3(PO_4)_2$

D NH_4Cl, Na_2HPO_4

www.xtrapapers.com
www.PapaCambridge.com

34 Two uses of oxygen are

1 burning acetylene in welding,

2 helping the breathing of hospital patients.

Which of these uses form carbon dioxide?

	use 1	use 2
A	✓	✓
B	✓	✗
C	✗	✓
D	✗	✗

35

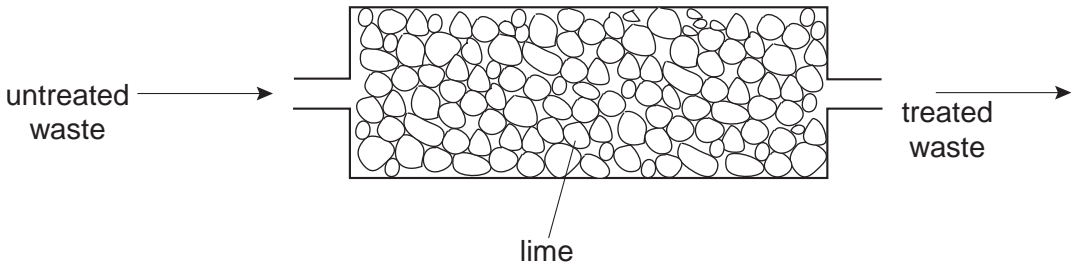

Lime is used to treat an industrial waste.

Which pH change occurs in the treatment?

	untreated waste	→	treated waste
A	acidic	→	neutral
B	alkaline	→	acidic
C	alkaline	→	neutral
D	neutral	→	acidic

36

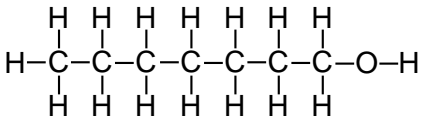

A compound **Q** has the structure shown.

What is the name of **Q**?

A heptane

B heptanoic acid

C heptanol

www.xtrapapers.com
www.PapaCambridge.com

37

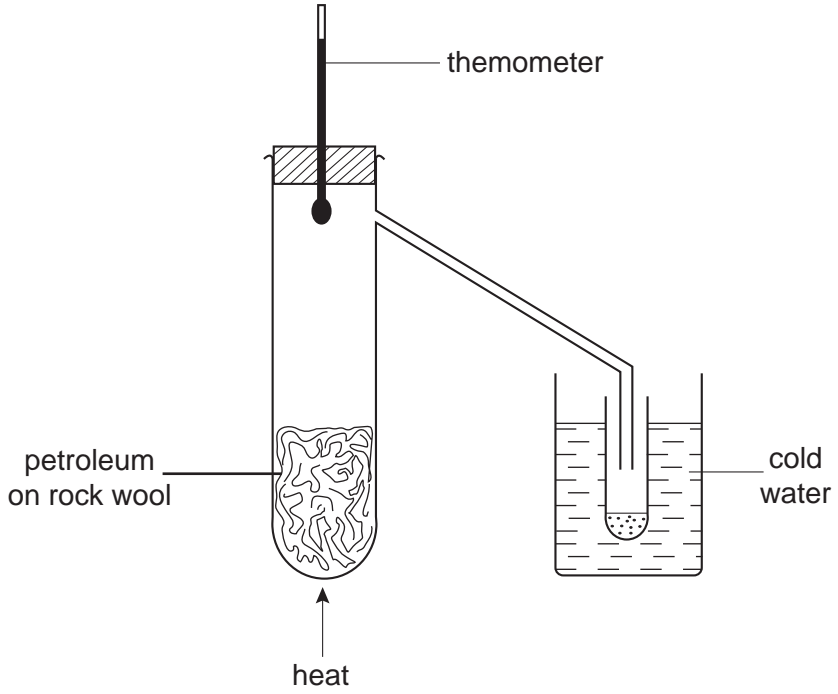

A student sets up the apparatus shown to separate petroleum into its different liquid p

Why does this method of separation work?

The liquids in petroleum have different

A boiling points,

B densities,

C functional groups,

D melting points.

38 Which row in the table correctly shows properties of decane?

	burns	is unsaturated
A	✓	✓
B	✓	✗
C	✗	✓
D	✗	✗

www.xtrapapers.com
www.PapaCambridge.com

39

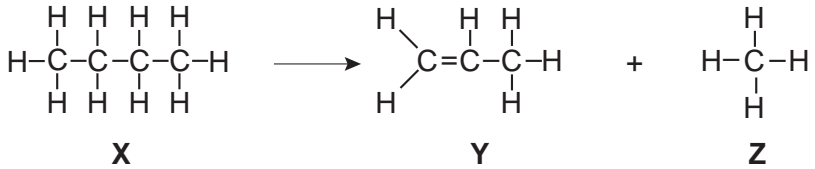

The equation shows the cracking of a hydrocarbon.

Which compounds are unsaturated?

A **X** only **B** **Y** only **C** **X** and **Z** **D** **Y** and **Z**

40 A student states that

ethanol *reacts* *with water to form beer and wine;*

ethanol and water are used as *solvents* *in industry.*

Which of the underlined words are correct?

	reacts	solvents
A	✓	✓
B	✓	✗
C	✗	✓
D	✗	✗

DATA SHEET
The Periodic Table of the Elements

Group I	Group II											Group III	Group IV	Group V	Group VI	Group VII	Group 0
							1 **H** Hydrogen 1										4 **He** Helium 2
7 **Li** Lithium	9 **Be** Beryllium 4											11 **B** Boron 5	12 **C** Carbon 6	14 **N** Nitrogen 7	16 **O** Oxygen 8	19 **F** Fluorine 9	20 **Ne** Neon 10
23 **Na** Sodium	24 **Mg** Magnesium 12											27 **Al** Aluminium 13	28 **Si** Silicon 14	31 **P** Phosphorus 15	32 **S** Sulphur 16	35.5 **Cl** Chlorine 17	40 **Ar** Argon 18
39 **K** otassium	40 **Ca** Calcium 20	45 **Sc** Scandium 21	48 **Ti** Titanium 22	51 **V** Vanadium 23	52 **Cr** Chromium 24	55 **Mn** Manganese 25	56 **Fe** Iron 26	59 **Co** Cobalt 27	59 **Ni** Nickel 28	64 **Cu** Copper 29	65 **Zn** Zinc 30	70 **Ga** Gallium 31	73 **Ge** Germanium 32	75 **As** Arsenic 33	79 **Se** Selenium 34	80 **Br** Bromine 35	84 **Kr** Krypton 36
85 **Rb** Rubidium	88 **Sr** Strontium 38	89 **Y** Yttrium 39	91 **Zr** Zirconium 40	93 **Nb** Niobium 41	96 **Mo** Molybdenum 42	**Tc** Technetium 43	101 **Ru** Ruthenium 44	103 **Rh** Rhodium 45	106 **Pd** Palladium 46	108 **Ag** Silver 47	112 **Cd** Cadmium 48	115 **In** Indium 49	119 **Sn** Tin 50	122 **Sb** Antimony 51	128 **Te** Tellurium 52	127 **I** Iodine 53	131 **Xe** Xenon 54
133 **Cs** Caesium	137 **Ba** Barium 56	139 **La** Lanthanum 57 *	178 **Hf** Hafnium 72	181 **Ta** Tantalum 73	184 **W** Tungsten 74	186 **Re** Rhenium 75	190 **Os** Osmium 76	192 **Ir** Iridium 77	195 **Pt** Platinum 78	197 **Au** Gold 79	201 **Hg** Mercury 80	204 **Tl** Thallium 81	207 **Pb** Lead 82	209 **Bi** Bismuth 83	**Po** Polonium 84	**At** Astatine 85	**Rn** Radon 86
Fr Francium	226 **Ra** Radium 88	227 **Ac** Actinium 89 †															

140 **Ce** Cerium 58	141 **Pr** Praseodymium 59	144 **Nd** Neodymium 60	**Pm** Promethium 61	150 **Sm** Samarium 62	152 **Eu** Europium 63	157 **Gd** Gadolinium 64	159 **Tb** Terbium 65	162 **Dy** Dysprosium 66	165 **Ho** Holmium 67	167 **Er** Erbium 68	169 **Tm** Thulium 69	173 **Yb** Ytterbium 70	175 **Lu** Lutetium 71
232 **Th** Thorium 90	**Pa** Protactinium 91	238 **U** Uranium 92	**Np** Neptunium 93	**Pu** Plutonium 94	**Am** Americium 95	**Cm** Curium 96	**Bk** Berkelium 97	**Cf** Californium 98	**Es** Einsteinium 99	**Fm** Fermium 100	**Md** Mendelevium 101	**No** Nobelium 102	**Lr** Lawr 10

3-71 Lanthanoid series
0-103 Actinoid series

ey

a **X** b	a = relative atomic mass X = atomic symbol b = proton (atomic) number

The volume of one mole of any gas is 24 dm^3 at room temperature and pressure (r.t.p.).

www.xtrapapers.com
www.PapaCambridge.com