www.xtrapapers.com
www.PapaCambridge.com

CAMBRIDGE INTERNATIONAL EXAMINATIONS
International General Certificate of Secondary Education

**CHEMISTRY** **0620/01**

Paper 1 Multiple Choice

October/November 2003

**45 minutes**

Additional Materials: Multiple Choice Answer Sheet
Soft clean eraser
Soft pencil (type B or HB is recommended)

**READ THESE INSTRUCTIONS FIRST**

Write in soft pencil.
Do not use staples, paper clips, highlighters, glue or correction fluid.
Write your name, Centre number and candidate number on the answer sheet in the spaces provided unless this has been done for you.

There are forty questions on this paper. Answer **all** questions.
For each question there are four possible answers **A**, **B**, **C**, and **D**. Choose the **one** you consider correct and record your choice in **soft pencil** on the separate answer sheet.
**Read the instructions on the Answer Sheet very carefully.**

Each correct answer will score one mark. A mark will not be deducted for a wrong answer.
Any rough working should be done in this booklet.
A copy of the Periodic Table is printed on page 20.

This document consists of **19** printed pages and **1** blank page.

UNIVERSITY of CAMBRIDGE

www.xtrapapers.com
www.PapaCambridge.com



**1**

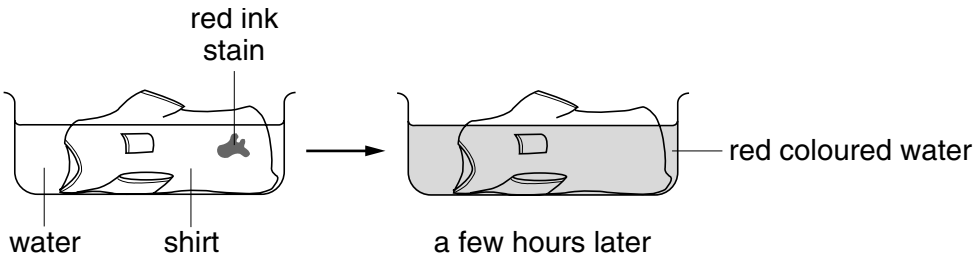

A shirt is stained with red ink from a pen.

The shirt is left to soak in a bowl of water.

Which process causes the red colour to spread?

**A** diffusion

**B** evaporation

**C** melting

**D** neutralisation

**2**

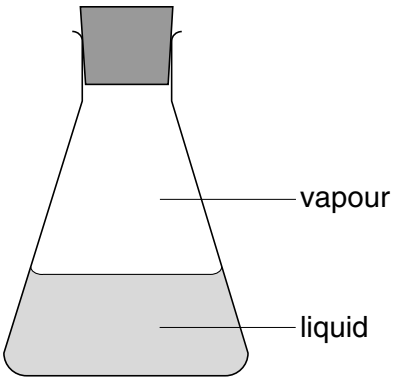

A sealed conical flask contains a liquid and its vapour, as shown.

What happens when a molecule in the vapour enters the liquid?

| | the molecule stops moving | the molecule becomes smaller |
|---|---|---|
| **A** | ✓ | ✓ |
| **B** | ✓ | ✗ |
| **C** | ✗ | ✓ |
| **D** | ✗ | ✗ |

www.xtrapapers.com
www.PapaCambridge.com



**3** Which mixture can be separated by adding water, stirring and filtering?

**A** barium chloride and sodium chloride

**B** calcium carbonate and sodium chloride

**C** copper and magnesium

**D** ethane and ethene

**4**

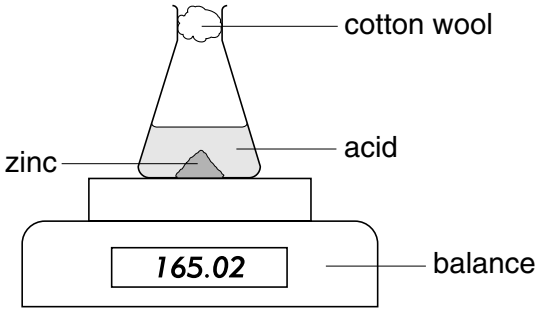

A student investigates the speed of the reaction between a lump of zinc and an acid at room temperature.

Which other item of apparatus does the student need for this experiment?

**A** Bunsen burner

**B** measuring cylinder

**C** stop clock

**D** thermometer

**5** The table shows the electronic structures of four elements.

Which element is a noble gas?

| element | number of electrons | |
|---|---|---|
| | shell 1 | shell 2 |
| **A** | 1 | 0 |
| **B** | 2 | 0 |
| **C** | 2 | 2 |
| **D** | 2 | 6 |

www.xtrapapers.com
www.PapaCambridge.com



**6**

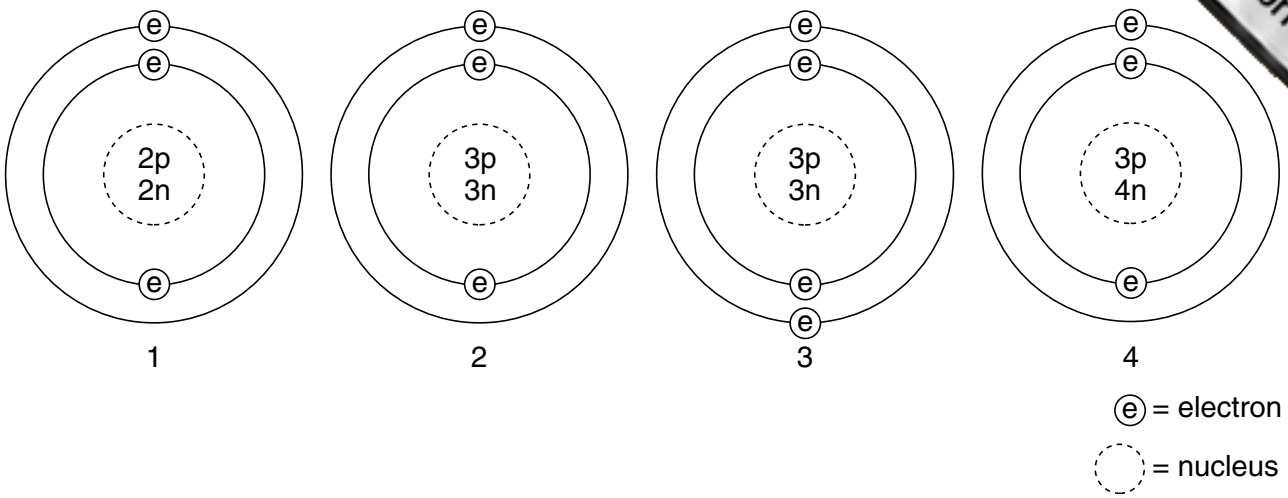

The diagrams show four particles.

Which two diagrams show **atoms** that are isotopes of each other?

**A** 1 and 2

**B** 1 and 3

**C** 2 and 3

**D** 2 and 4

**7** Which of the following can be used as a lubricant?

| | graphite | a liquid fraction from petroleum |
|---|---|---|
| **A** | ✓ | ✓ |
| **B** | ✓ | ✗ |
| **C** | ✗ | ✓ |
| **D** | ✗ | ✗ |

www.xtrapapers.com
www.PapaCambridge.com



**8** Which element is a solid non-metal?

| element | melting point / °C | boiling point / °C | electrical conductance |
|---|---|---|---|
| **A** | –210 | –183 | no |
| **B** | –7 | 58 | no |
| **C** | 119 | 445 | no |
| **D** | 1539 | 2887 | yes |

**9**

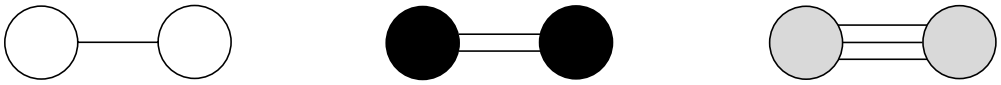

The diagrams show the bonding in three covalent molecules.

1 2 3

Which of these molecules combine to form ammonia?

**A** 1 and 2

**B** 1 and 3

**C** 2 and 3

**D** 1, 2 and 3

**10** Two gases react as shown.

$$\underset{\text{reactants}}{X_2 + Y_2} \rightarrow \underset{\text{product}}{2XY}$$

When measured at the same temperature and pressure, what is the value of

$$\frac{\text{volume of product}}{\text{volume of reactants}} \ ?$$

**A** $\frac{1}{2}$

**B** 1

**C** 2

**D** 4

www.xtrapapers.com
www.PapaCambridge.com



**11** Carbon and chlorine form a chloride.

What is the formula of this chloride?

**A** $CCl_2$

**B** $CCl_4$

**C** $CaCl_2$

**D** $CaCl_4$

**12**

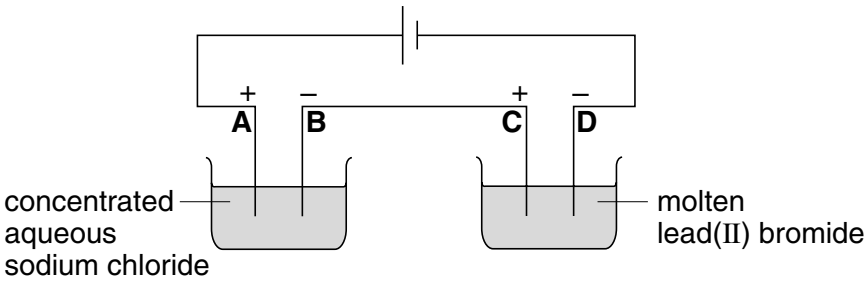

The following electrolysis circuit is set up, using inert electrodes.

At which electrode is a metal deposited?

**13**

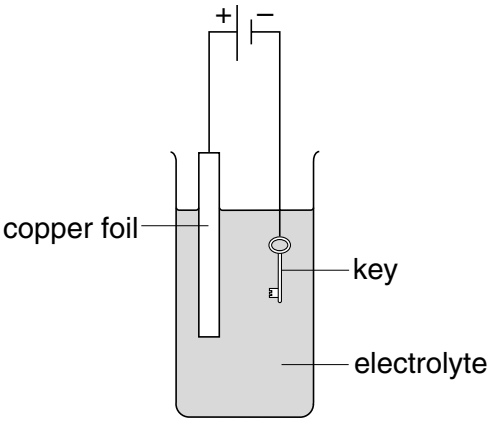

The diagram shows a method used to electroplate a key with copper.

Which aqueous solution is most suitable for the electrolyte?

**A** copper(II) sulphate

**B** ethanol

**C** sodium hydroxide

**D** sulphuric acid

www.xtrapapers.com
www.PapaCambridge.com



**14**

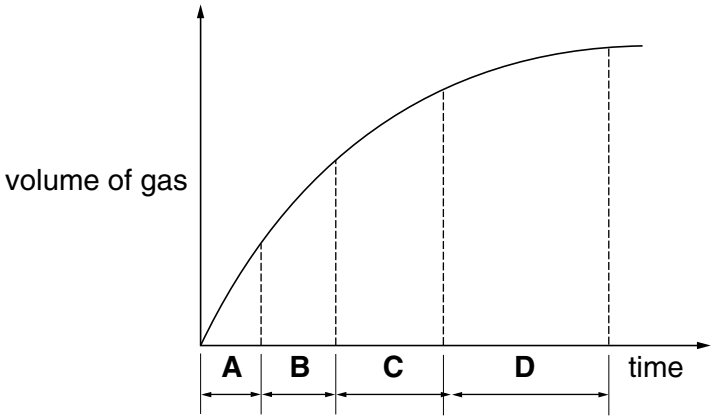

The graph shows how the total volume of a gas given off from a reaction changes wi

In which time interval is **least** gas given off?

**15** Potassium nitrate is a salt and dissolves in water in an endothermic process.

What happens to the temperature and pH of the water as the salt dissolves?

| | temperature increases | pH falls |
|---|---|---|
| **A** | ✓ | ✓ |
| **B** | ✓ | ✗ |
| **C** | ✗ | ✓ |
| **D** | ✗ | ✗ |

www.xtrapapers.com
www.PapaCambridge.com



**16**

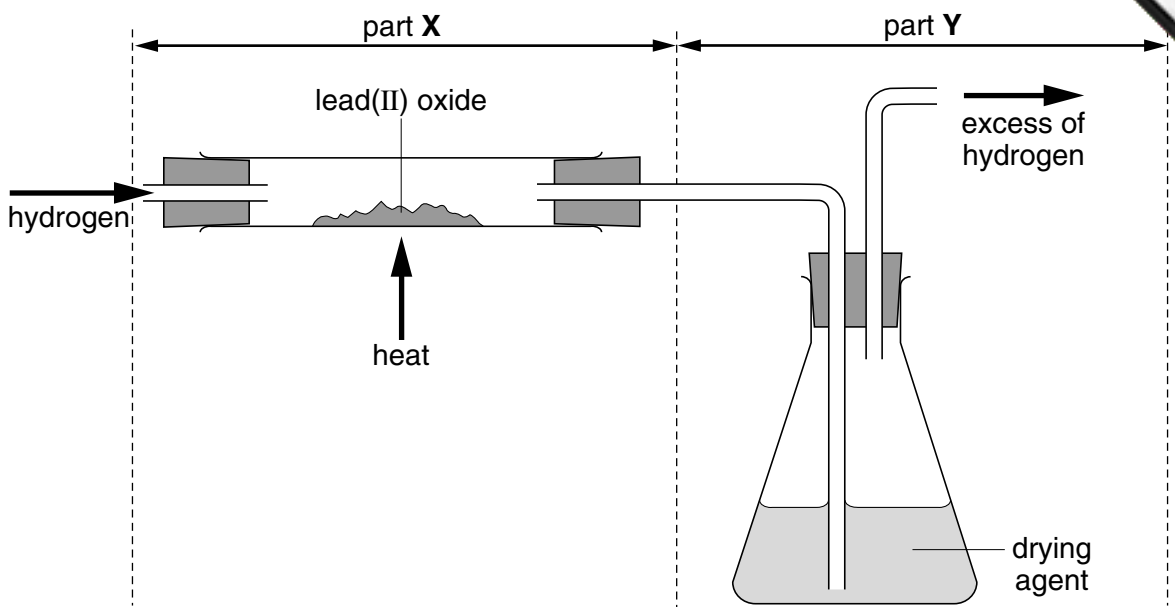

Lead(II) oxide is reduced in the apparatus shown.

How do the masses of parts **X** and **Y** of the apparatus change?

| | X | Y |
|---|---|---|
| **A** | decreases | decreases |
| **B** | decreases | increases |
| **C** | increases | decreases |
| **D** | increases | increases |

**17** The equation shows what happens when hydrated copper(II) sulphate is heated.

$$CuSO_4.5H_2O(s) \rightleftharpoons CuSO_4(s) + 5H_2O(g)$$

What can be deduced from the equation?

**A** The hydrated copper(II) sulphate is oxidised.

**B** The hydrated copper(II) sulphate is reduced.

**C** The reaction is reversible.

**D** There is no colour change.

www.xtrapapers.com
www.PapaCambridge.com



**18**

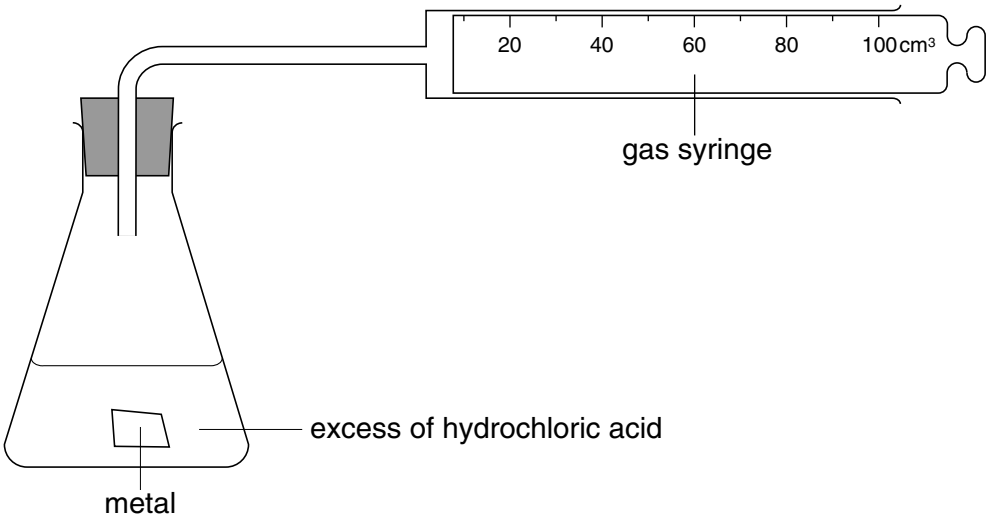

The diagram shows an experiment.

Which metal would fill the syringe with 100 $cm^3$ of gas in the shortest time?

**A** 5 g of copper

**B** 5 g of iron

**C** 5 g of magnesium

**D** 5 g of zinc

**19** Which two processes are involved in the preparation of magnesium sulphate crystals from dilute sulphuric acid and an excess of magnesium oxide?

**A** decomposition and filtration

**B** decomposition and oxidation

**C** neutralisation and filtration

**D** neutralisation and oxidation

www.xtrapapers.com
www.PapaCambridge.com



**20**

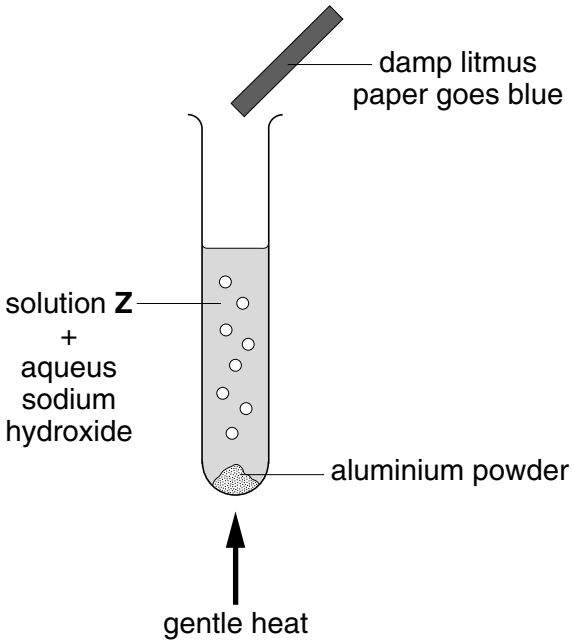

The diagram shows the result of testing an aqueous solution **Z**.

Which ion is present in solution **Z**?

**A** carbonate

**B** chloride

**C** nitrate

**D** sulphate

**21**

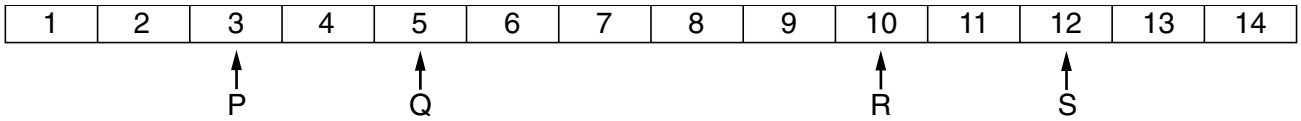

The pH values of four solutions are shown.

Mixing combinations of these solutions can give a solution of pH 6.

Which combination of solutions could **not** do this?

**A** P and R

**B** P and S

**C** Q and R

**D** R and S

www.xtrapapers.com
www.PapaCambridge.com



**22**

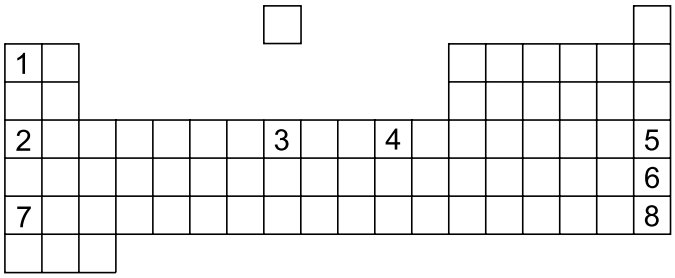

Eight elements are numbered in the diagram of a Periodic Table.

Which numbers represent two relatively soft metals in the same group?

**A** 1 and 2

**B** 3 and 4

**C** 5 and 6

**D** 7 and 8

**23** Vanadium is a transition metal.

What are its likely properties?

| | density | appearance of compounds |
|---|---|---|
| **A** | 0.61 g / $cm^3$ | coloured |
| **B** | 0.61 g / $cm^3$ | white |
| **C** | 6.1 g / $cm^3$ | coloured |
| **D** | 6.1 g / $cm^3$ | white |

**24** The table gives information about four elements.

Which element could be in Group I in the Periodic Table?

| element | metallic or non-metallic | reaction with water |
|---|---|---|
| **A** | metal | reacts |
| **B** | metal | no reaction |
| **C** | non-metal | reacts |
| **D** | non-metal | no reaction |

www.xtrapapers.com
www.PapaCambridge.com



**25** Element **X**

- forms an alloy.
- has a basic oxide.
- is below hydrogen in the reactivity series.

What could **X** and the alloy be?

| | **X** | alloy |
|---|---|---|
| **A** | carbon | steel |
| **B** | copper | brass |
| **C** | iron | steel |
| **D** | sulphur | brass |

**26**

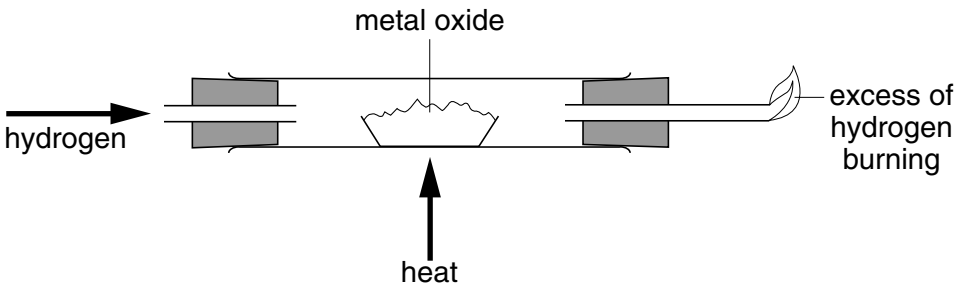

The diagram shows a method for changing a metal oxide into a metal.

Which oxide can be changed into a metal by using this method?

**A** calcium oxide

**B** copper(II) oxide

**C** magnesium oxide

**D** potassium oxide

**27** The table shows properties of four elements.

Which element is used to make aircraft bodies?

| element | density $g/cm^3$ | brittle or malleable |
|---|---|---|
| **A** | 2.1 | brittle |
| **B** | 2.7 | malleable |
| **C** | 4.9 | brittle |
| **D** | 7.9 | malleable |

www.xtrapapers.com
www.PapaCambridge.com



**28** Three metals **X**, **Y**, and **Z** are correctly placed in the reactivity series as shown.

| | |
|---|---|
| most reactive | potassium |
| | **X** |
| | sodium |
| | zinc |
| | **Y** |
| | iron |
| | copper |
| least reactive | **Z** |

How are **X**, **Y** and **Z** obtained from their ores?

| | electrolysis | reduction with carbon | found uncombined |
|---|---|---|---|
| **A** | X | Y | Z |
| **B** | X | Z | Y |
| **C** | Y | X | Z |
| **D** | Z | X | Y |

**29**

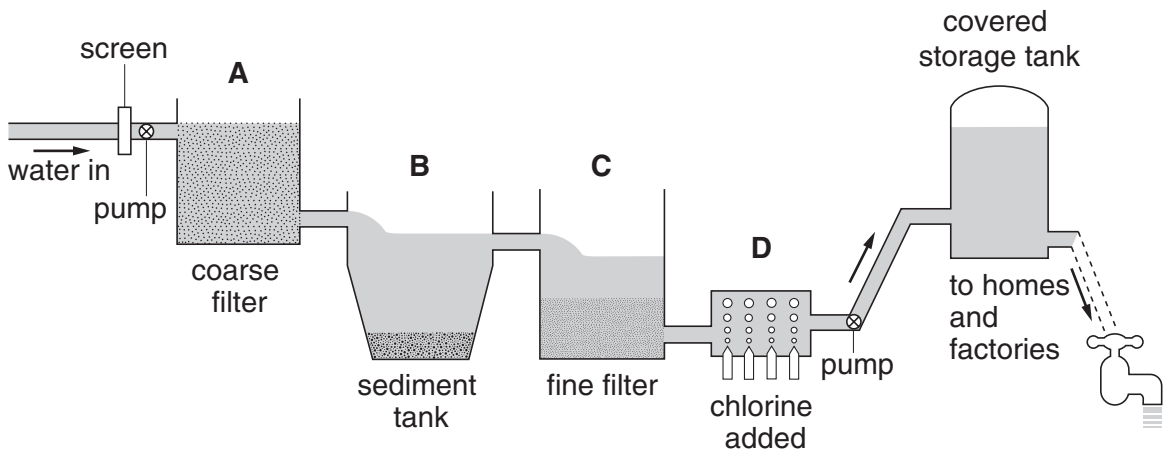

The diagram shows how water is purified.

At which stage are bacteria in the water killed?

**30** Which two fuels each produce both carbon dioxide and water when separately burned in air?

**A** charcoal and hydrogen

**B** charcoal and petrol

**C** natural gas and hydrogen

**D** natural gas and petrol

www.xtrapapers.com
www.PapaCambridge.com



**31** Which compound in polluted air can damage stonework and kill trees?

**A** carbon dioxide

**B** carbon monoxide

**C** lead compounds

**D** sulphur dioxide

**32**

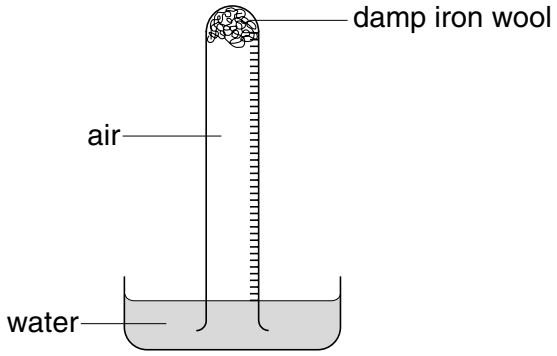

The apparatus shown is set up and left for a week.

Where would the water level be at the end of the week?

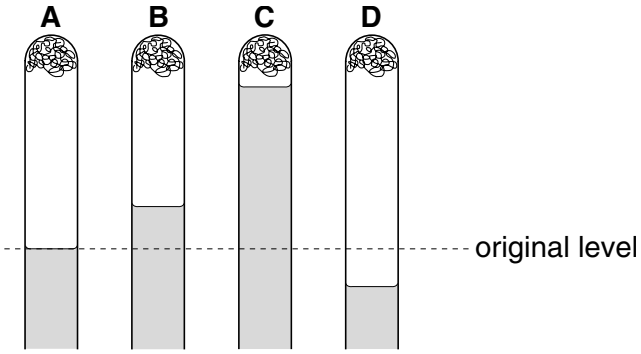


**33** An NPK fertiliser contains three elements required for plant growth.

Which two compounds, when mixed, provide the three elements?

**A** ammonium phosphate + potassium nitrate

**B** ammonium sulphate + potassium nitrate

**C** ammonium sulphate + sodium nitrate

**D** sodium phosphate + potassium chloride

www.xtrapapers.com
www.PapaCambridge.com



**34** Two processes are listed.

1 treating acidic soil with slaked lime

2 using limestone to extract iron

In which of these processes is carbon dioxide produced?

| | 1 | 2 |
|---|---|---|
| **A** | ✓ | ✓ |
| **B** | ✓ | ✗ |
| **C** | ✗ | ✓ |
| **D** | ✗ | ✗ |

**35** Organic compounds may have names ending in –ane, -ene, -ol or –oic acid.

How many of these endings indicate the compounds contain double bonds in their molecules?

**A** 1 **B** 2 **C** 3 **D** 4

**36**

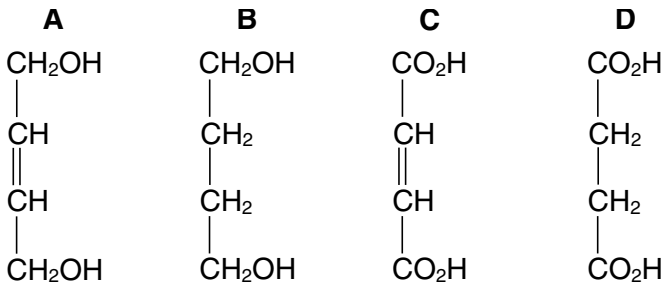

Which compound is unsaturated and forms a neutral solution in water?

**37** Which fraction produced by the distillation of petroleum is used as aircraft fuel?

**A** bitumen

**B** diesel

**C** paraffin

**D** petrol

www.xtrapapers.com

www.PapaCambridge.com



**38**

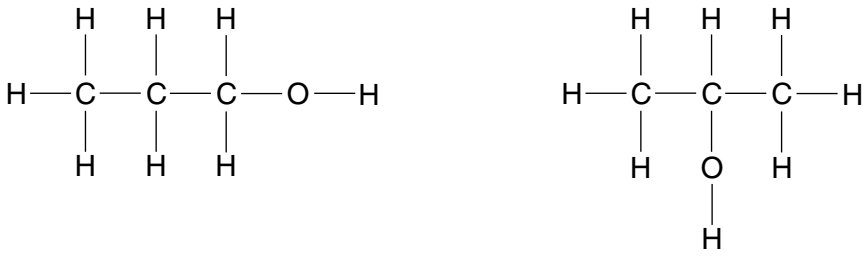

The diagram shows the structures of two compounds.

The two compounds have similar chemical properties.

Why is this?

Their molecules have the same

**A** functional group.

**B** number of carbon atoms.

**C** number of oxygen atoms.

**D** relative molecular mass.

www.xtrapapers.com
www.PapaCambridge.com



**39**

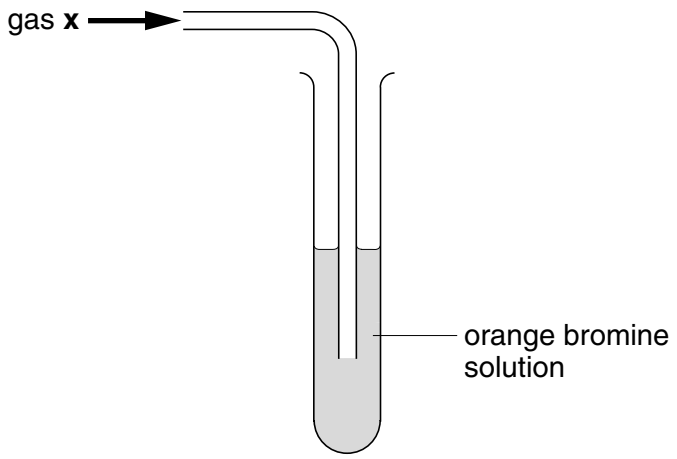

The apparatus shows an experiment used to test gas **X**.

The bromine solution quickly becomes colourless.

What is the structure of gas **X**?

**A**

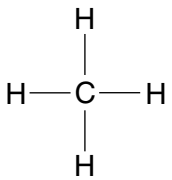

**B**

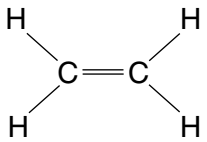

**C**

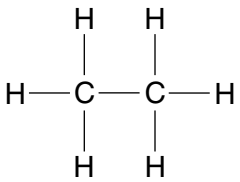

**D**

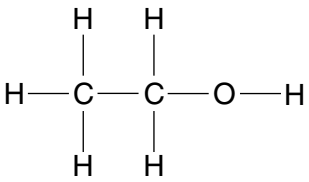

www.xtrapapers.com

www.PapaCambridge.com



**40**

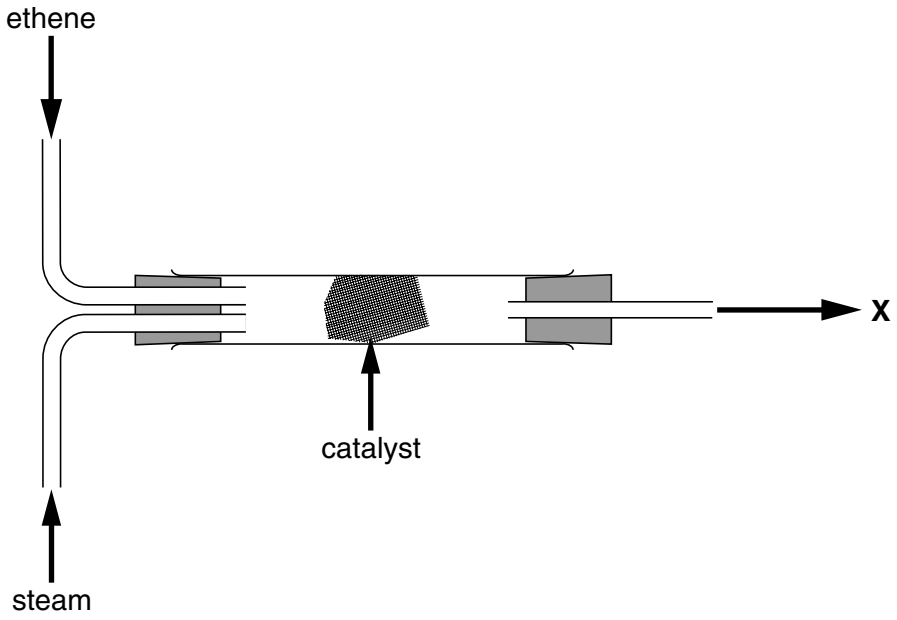

The diagram shows the manufacture of an important organic chemical **X**.

What is **X**?

**A** ethane

**B** ethanol

**C** methane

**D** methanol

www.xtrapapers.com

www.PapaCambridge.com



BLANK PAGE

# DATA SHEET
## The Periodic Table of the Elements

| Group I | Group II | | | | | | | | | | | Group III | Group IV | Group V | Group VI | Group VII | Group 0 |
|---|---|---|---|---|---|---|---|---|---|---|---|---|---|---|---|---|---|
| | | | | | | | 1 **H** Hydrogen 1 | | | | | | | | | | 4 **He** Helium 2 |
| 7 **Li** Lithium | 9 **Be** Beryllium 4 | | | | | | | | | | | 11 **B** Boron 5 | 12 **C** Carbon 6 | 14 **N** Nitrogen 7 | 16 **O** Oxygen 8 | 19 **F** Fluorine 9 | 20 **Ne** Neon 10 |
| 23 **Na** Sodium | 24 **Mg** Magnesium 12 | | | | | | | | | | | 27 **Al** Aluminium 13 | 28 **Si** Silicon 14 | 31 **P** Phosphorus 15 | 32 **S** Sulphur 16 | 35.5 **Cl** Chlorine 17 | 40 **Ar** Argon 18 |
| 39 **K** otassium | 40 **Ca** Calcium 20 | 45 **Sc** Scandium 21 | 48 **Ti** Titanium 22 | 51 **V** Vanadium 23 | 52 **Cr** Chromium 24 | 55 **Mn** Manganese 25 | 56 **Fe** Iron 26 | 59 **Co** Cobalt 27 | 59 **Ni** Nickel 28 | 64 **Cu** Copper 29 | 65 **Zn** Zinc 30 | 70 **Ga** Gallium 31 | 73 **Ge** Germanium 32 | 75 **As** Arsenic 33 | 79 **Se** Selenium 34 | 80 **Br** Bromine 35 | 84 **Kr** Krypton 36 |
| 85 **Rb** Rubidium | 88 **Sr** Strontium 38 | 89 **Y** Yttrium 39 | 91 **Zr** Zirconium 40 | 93 **Nb** Niobium 41 | 96 **Mo** Molybdenum 42 | **Tc** Technetium 43 | 101 **Ru** Ruthenium 44 | 103 **Rh** Rhodium 45 | 106 **Pd** Palladium 46 | 108 **Ag** Silver 47 | 112 **Cd** Cadmium 48 | 115 **In** Indium 49 | 119 **Sn** Tin 50 | 122 **Sb** Antimony 51 | 128 **Te** Tellurium 52 | 127 **I** Iodine 53 | 131 **Xe** Xenon 54 |
| 133 **Cs** Caesium | 137 **Ba** Barium 56 | 139 **La** Lanthanum 57 * | 178 **Hf** Hafnium 72 | 181 **Ta** Tantalum 73 | 184 **W** Tungsten 74 | 186 **Re** Rhenium 75 | 190 **Os** Osmium 76 | 192 **Ir** Iridium 77 | 195 **Pt** Platinum 78 | 197 **Au** Gold 79 | 201 **Hg** Mercury 80 | 204 **Tl** Thallium 81 | 207 **Pb** Lead 82 | 209 **Bi** Bismuth 83 | **Po** Polonium 84 | **At** Astatine 85 | **Rn** Radon 86 |
| **Fr** Francium | 226 **Ra** Radium 88 | 227 **Ac** Actinium 89 † | | | | | | | | | | | | | | | |

| | | | | | | | | | | | | | | |
|---|---|---|---|---|---|---|---|---|---|---|---|---|---|---|
| 140 **Ce** Cerium 58 | 141 **Pr** Praseodymium 59 | 144 **Nd** Neodymium 60 | **Pm** Promethium 61 | 150 **Sm** Samarium 62 | 152 **Eu** Europium 63 | 157 **Gd** Gadolinium 64 | 159 **Tb** Terbium 65 | 162 **Dy** Dysprosium 66 | 165 **Ho** Holmium 67 | 167 **Er** Erbium 68 | 169 **Tm** Thulium 69 | 173 **Yb** Ytterbium 70 | 175 **Lu** Lutetium 71 |
| 232 **Th** Thorium 90 | **Pa** Protactinium 91 | 238 **U** Uranium 92 | **Np** Neptunium 93 | **Pu** Plutonium 94 | **Am** Americium 95 | **Cm** Curium 96 | **Bk** Berkelium 97 | **Cf** Californium 98 | **Es** Einsteinium 99 | **Fm** Fermium 100 | **Md** Mendelevium 101 | **No** Nobelium 102 | **Lr** Lawre 103 |

3-71 Lanthanoid series
0-103 Actinoid series

y

| a |
|---|
| **X** |
| b |

a = relative atomic mass
**X** = atomic symbol
b = proton (atomic) number

The volume of one mole of any gas is 24 $dm^3$ at room temperature and pressure (r.t.p.).

www.xtrapapers.com
www.papacambridge.com