www.xtrapapers.com
www.PapaCambridge.com

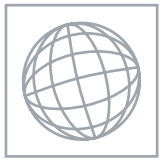

UNIVERSITY OF CAMBRIDGE INTERNATIONAL EXAMINATIONS
International General Certificate of Secondary Education

DESIGN AND TECHNOLOGY **0445/13**

Paper 1 Design **May/June 2010**

1 hour 15 minutes

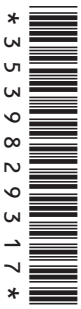

Candidates answer on the pre-printed A3 Answer Sheets.

Additional Materials: Standard drawing equipment

To be taken together with the optional paper for which you have been entered in one session of 2 hours and 15 minutes.

READ THESE INSTRUCTIONS FIRST

Write your Centre number, candidate number and name in the spaces on **both** printed Answer Sheets.
Write in dark blue or black pen.
You may use a soft pencil for any diagrams, graphs or rough working.
Do not use staples, paper clips, highlighters, glue or correction fluid.

Answer **one** question.
Write/draw your answers in the spaces provided on the Answer Sheets.
You may use a calculator.

At the end of the examination, fasten all your work securely together.
The number of marks is given in brackets [ ] at the end of each question or part question.

This document consists of **4** printed A4 pages and an Insert.

© UCLES 2010

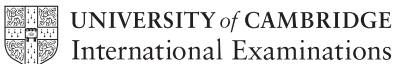

www.xtrapapers.com

www.PapaCambridge.com

Answer **one** question only on the A3 pre-printed answer sheets provided.

1

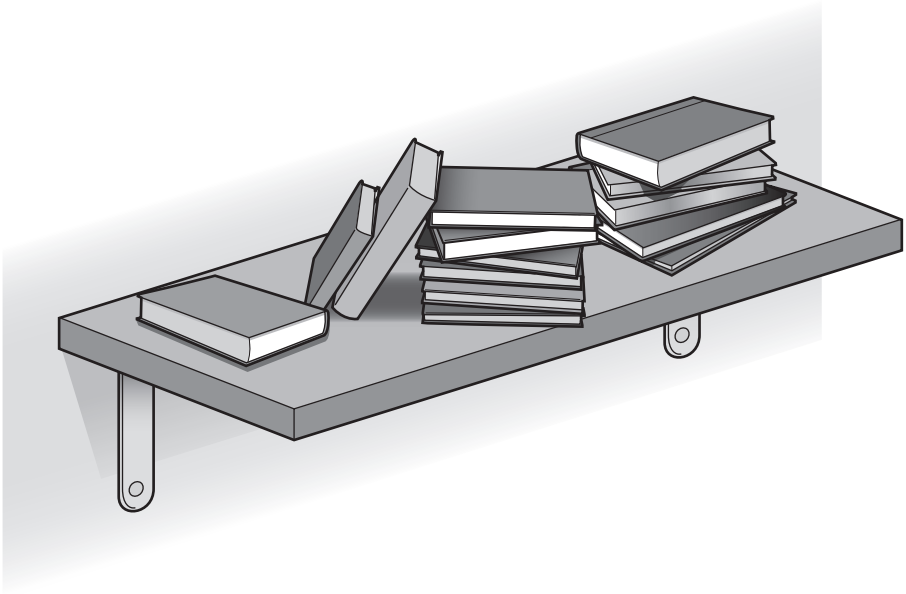

Design and Technology textbooks collect dust and often get damaged when being stored in the school workshop.

Design a storage system for about 20 textbooks of maximum size 300 mm × 220 mm × 20 mm. It should be possible to see the textbooks in the storage system.

(a) List **four** additional points about the function of such a storage system that you consider to be important. [4]

(b) Use sketches and notes to show **two** methods by which items such as storage systems can be fixed securely to walls. [4]

(c) Develop and sketch ideas for the storage system. [12]

(d) Evaluate your ideas and justify why you have chosen **one** idea to develop more fully. [8]

(e) Draw, using a method of your own choice, a full solution to the problem. Include construction details and major dimensions. [12]

(f) Suggest suitable specific materials for your solution and give reasons for your choice. [4]

(g) Outline a method used to manufacture **one** part of your solution in the school workshop. [6]

www.xtrapapers.com
www.PapaCambridge.com

2

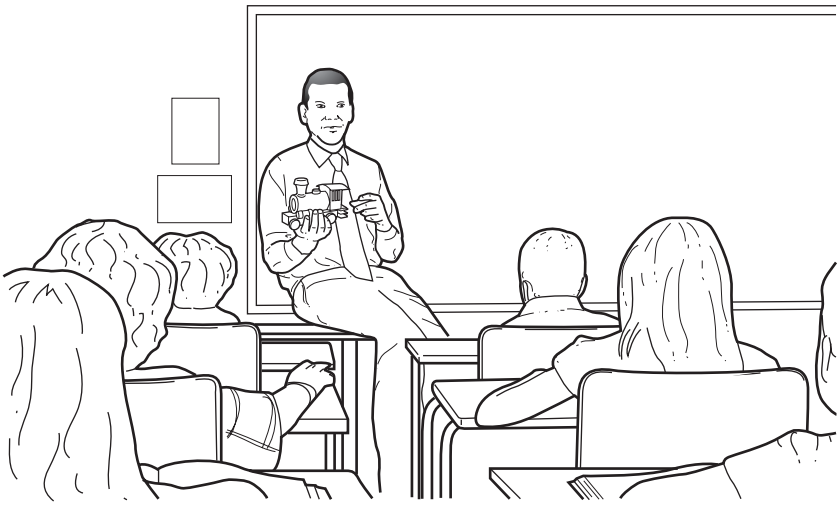

A teacher in a junior school needs to show how linear motion can be converted to rot

Design a simple 2D or 3D working desktop model to show how this conversion takes place.

(a) List **four** additional points about the function of such a model that you consider to be important. [4]

(b) Use sketches and notes to show **two** methods by which card or other lightweight materials can be fixed together to form moving joints. [4]

(c) Develop and sketch ideas for the model. [12]

(d) Evaluate your ideas and justify why you have chosen **one** idea to develop more fully. [8]

(e) Draw, using a method of your own choice, a full solution to the problem. Include construction details and major dimensions. [12]

(f) Suggest suitable specific materials for your solution and give reasons for your choice. [4]

(g) Outline a method of producing a prototype of the model in the school graphics studio. [6]

www.xtrapapers.com
www.PapaCambridge.com

3

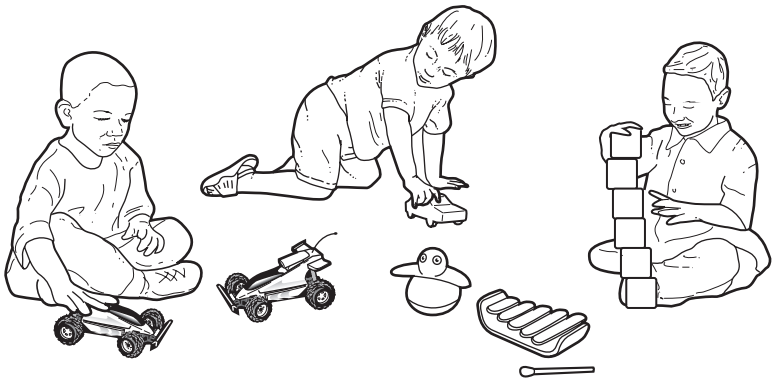

Children enjoy playing with toys, particularly those that create movement or sound.

Design a simple pull-along toy that includes some form of mechanical movement or sound effect.

(a) List **four** additional points about the function of such a toy that you consider to be important. [4]

(b) Use sketches and notes to show **two** methods by which movement or sound could be created in toys. [4]

(c) Develop and sketch ideas for the toy. [12]

(d) Evaluate your ideas and justify why you have chosen **one** idea to develop more fully. [8]

(e) Draw, using a method of your own choice, a full solution to the problem. Include construction details and major dimensions. [12]

(f) Suggest suitable materials for your solution and give reasons for your choice. [4]

(g) Outline a method used to manufacture **one** part of your solution in the school workshop. [6]

Permission to reproduce items where third-party owned material protected by copyright is included has been sought and cleared where possible. Every reasonable effort has been made by the publisher (UCLES) to trace copyright holders, but if any items requiring clearance have unwittingly been included the publisher will be pleased to make amends at the earliest possible opportunity.

University of Cambridge International Examinations is part of the Cambridge Assessment Group. Cambridge Assessment is the brand name of University of