www.xtrapapers.com
www.PapaCambridge.com

UNIVERSITY OF CAMBRIDGE INTERNATIONAL EXAMINATIONS
International General Certificate of Secondary Education

DESIGN AND TECHNOLOGY **0445/11**

Paper 1 Design **October/November 2012**

1 hour 15 minutes

Candidates answer on the pre-printed A3 Answer Sheets.

Additional Materials: Standard drawing equipment

To be taken together with the optional paper for which you have been entered in one session of 2 hours and 15 minutes.

0825970633

READ THESE INSTRUCTIONS FIRST

Write your Centre number, candidate number and name in the spaces on **both** printed Answer Sheets.
Write in dark blue or black pen.
You may use a soft pencil for any diagrams, graphs or rough working.
Do not use staples, paper clips, highlighters, glue or correction fluid.

Answer **one** question.
Write/draw your answers in the spaces provided on the Answer Sheets.
You may use a calculator.

At the end of the examination, fasten all your work securely together.
The number of marks is given in brackets [ ] at the end of each question or part question.

This document consists of **4** printed A4 pages and **2** A3 Inserts.

© UCLES 2012

www.xtrapapers.com
www.PapaCambridge.com

Answer **one** question only on the A3 pre-printed answer sheets provided.

1

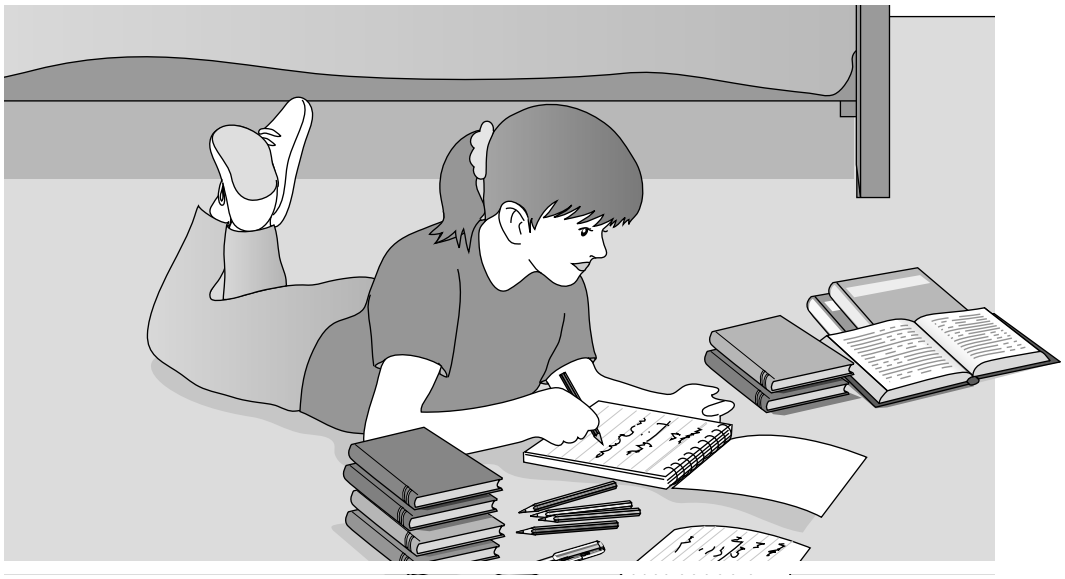

Many students have nowhere in their bedroom to do their homework comfortably.

Design a folding unit that could be used by a student when doing homework in a bedroom.

(a) List **four** additional points about the function of such a unit that you consider to be important. [4]

(b) Use sketches and notes to show **two** ways by which furniture could be made to fold. [4]

(c) Develop and sketch **three** ideas for the unit. [12]

(d) Evaluate your ideas and justify why you have chosen **one** idea to develop more fully. [8]

(e) Draw, using a method of your own choice, a full solution to the problem. Include construction details and major dimensions. [12]

(f) Suggest suitable specific materials for your solution and give reasons for your choice. [4]

(g) Outline a method used to manufacture **one** part of your solution in the school workshop. [6]

www.xtrapapers.com
www.PapaCambridge.com

2

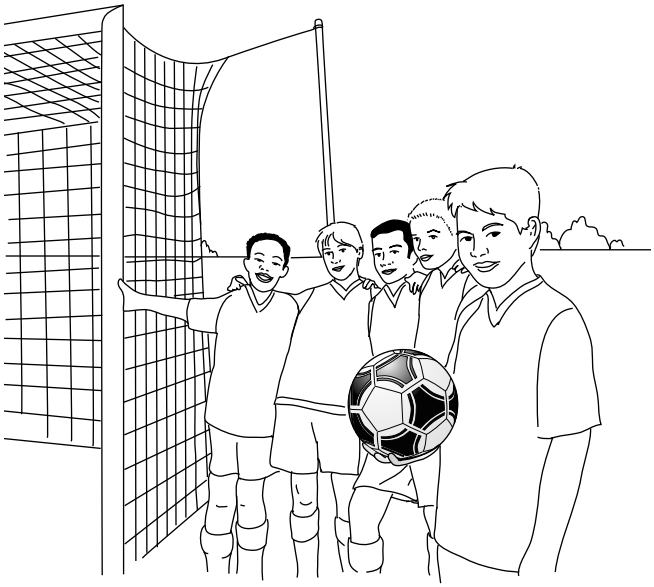

Your school football (soccer) team is going on tour and needs souvenirs to be given to opposing team members.

Design a lightweight folding souvenir that would act as a desk tidy and include the name of your school.

(a) List **four** additional points about the function of such a souvenir that you consider to be important. [4]

(b) Use sketches and notes to show **two** methods by which joints can be made in card and other lightweight materials. [4]

(c) Develop and sketch **three** ideas for the souvenir. [12]

(d) Evaluate your ideas and justify why you have chosen **one** idea to develop more fully. [8]

(e) Draw, using a method of your own choice, a full solution to the problem. Include construction details and major dimensions. [12]

(f) Suggest suitable specific materials for your solution and give reasons for your choice. [4]

(g) Outline a method of producing a prototype of your solution in the school graphics studio. [6]

www.xtrapapers.com
www.PapaCambridge.com

3

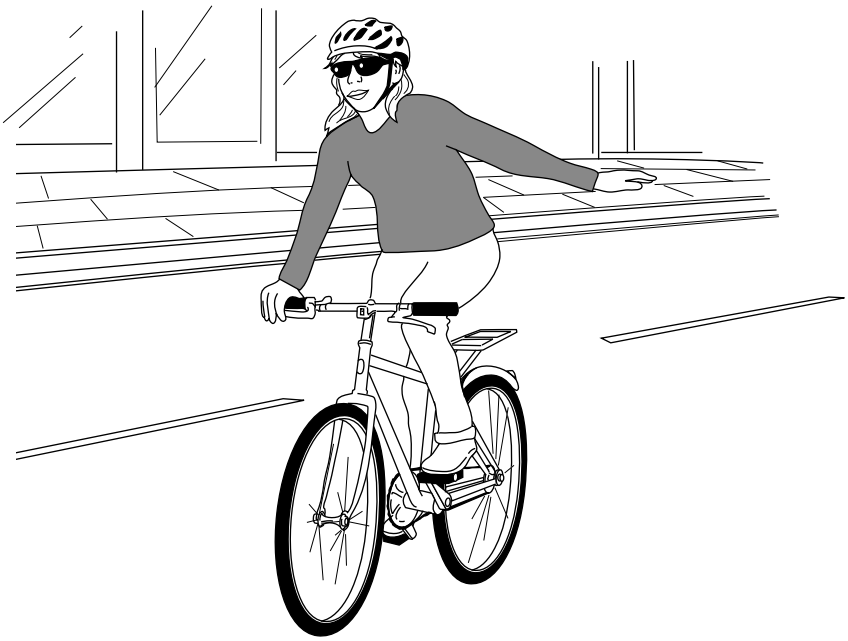

It is difficult to control a bicycle when attempting to give hand signals at a junction.

Design a direction-indicating system that could be attached to a bicycle.

(a) List **four** additional points about the function of such an indicating system that you consider to be important. [4]

(b) Use sketches and notes to show **one** mechanical device and **one** electronic system that could be used to indicate direction. [4]

(c) Develop and sketch **three** ideas for the indicating system. [12]

(d) Evaluate your ideas and justify why you have chosen **one** idea to develop more fully. [8]

(e) Draw, using a method of your own choice, a full solution to the problem. Include construction details and major dimensions. [12]

(f) Suggest suitable materials for your solution and give reasons for your choice. [4]

(g) Outline a method used to manufacture **one** part of your solution in the school workshop. [6]

Permission to reproduce items where third-party owned material protected by copyright is included has been sought and cleared where possible. Every reasonable effort has been made by the publisher (UCLES) to trace copyright holders, but if any items requiring clearance have unwittingly been included, the publisher will be pleased to make amends at the earliest possible opportunity.

University of Cambridge International Examinations is part of the Cambridge Assessment Group. Cambridge Assessment is the brand name of University of