www.xtrapapers.com

Cambridge Assessment International Education

# Cambridge IGCSE™

**DESIGN & TECHNOLOGY** **0445/12**

Paper 1 Product Design **October/November 2022**

**1 hour 15 minutes**

You must answer on the two pre-printed A3 answer sheets.

You will need: Two A3 pre-printed answer sheets (enclosed)
Standard drawing equipment
Coloured pencils

## INSTRUCTIONS

- Answer **one** question.
- Use an HB pencil for any drawings and a black or dark blue pen for any writing.
- Write your name, centre number and candidate number in the space on **both** pre-printed answer sheets.
- Answer in the space provided on the answer sheets.
- Do **not** use an erasable pen, staples, paper clips, glue or correction fluid.
- Do **not** write on any bar codes.
- You may use a calculator.
- You may use standard drawing equipment, including coloured pencils.
- At the end of the examination, hand in your named A3 answer sheets. Do **not** fasten them together and do **not** punch holes in the sheets or tie with string.

## INFORMATION

- The total mark for this paper is 50.
- The number of marks for each question or part question is shown in brackets [ ].
- All dimensions are in millimetres.

This document has **4** pages.

DC (LK/CGW) 218473
© UCLES 2022

www.xtrapapers.com



Answer **one** question only on the A3 pre-printed answer sheets provided.

**1**

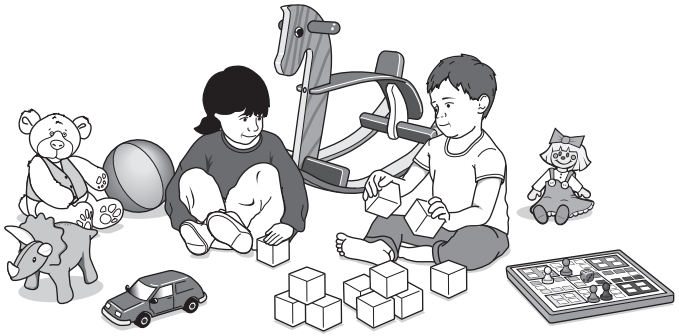

Children have lots of toys and games that need to be stored.

Design a storage unit, based on a cartoon character, that would encourage children to put away toys and games when they have finished playing with them.

**(a)** List **four** additional points about the function of such a storage unit that you consider to be important. [4]

**(b)** Use sketches and notes to show **two** ways that could be used to attach a lid or a door to such a storage unit. [4]

**(c)** Develop and sketch **three** separate ideas for the storage unit. [12]

**(d)** Evaluate your three ideas. Choose **one** idea to develop further and justify your choice. [8]

**(e)** Draw, using a method of your own choice, a full solution to the design problem. Include construction details and important dimensions. [12]

**(f)** Suggest **two** suitable specific materials for the solution you have drawn in part **(e)** and give reasons for your choice. [4]

**(g)** Outline a method that could be used to manufacture **one** part of your solution drawn in part **(e)**. Include the names of the tools used. [6]

www.xtrapapers.com



**2**

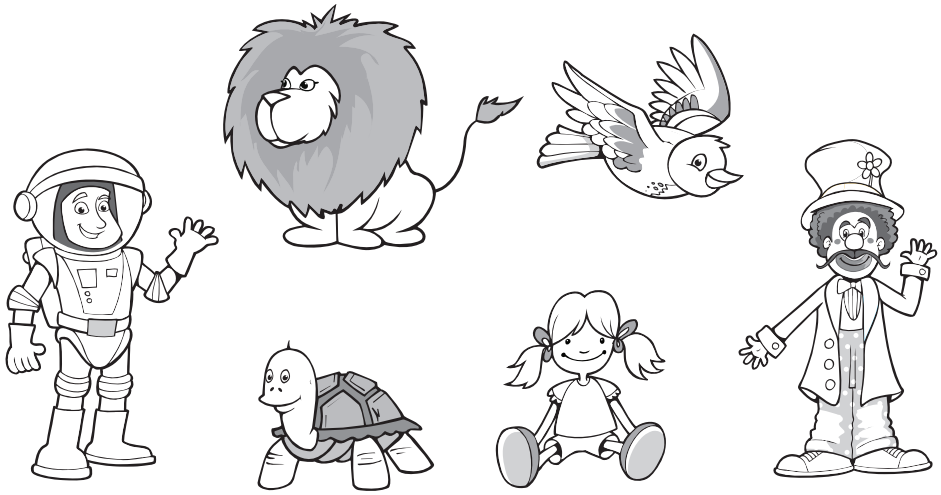

Cartoon characters are often used in the design of children's birthday cards.

Design a children's birthday card. The card should include a pop-up cartoon character when it is opened.

**(a)** List **four** additional points about the function of such a birthday card that you consider to be important. [4]

**(b)** Use sketches and notes to show **two** methods that can be used to produce a pop-up feature in a birthday card. [4]

**(c)** Develop and sketch **three** separate ideas for the birthday card. [12]

**(d)** Evaluate your three ideas. Choose **one** idea to develop further and justify your choice. [8]

**(e)** Draw, using a method of your own choice, a full solution to the problem. Include construction details and important dimensions. [12]

**(f)** Suggest **two** suitable specific materials for the solution you have drawn in part **(e)** and give reasons for your choice. [4]

**(g)** Outline a method that could be used to manufacture **one** part of your solution drawn in part **(e)**. Include the names of the tools used. [6]

www.xtrapapers.com



**3**

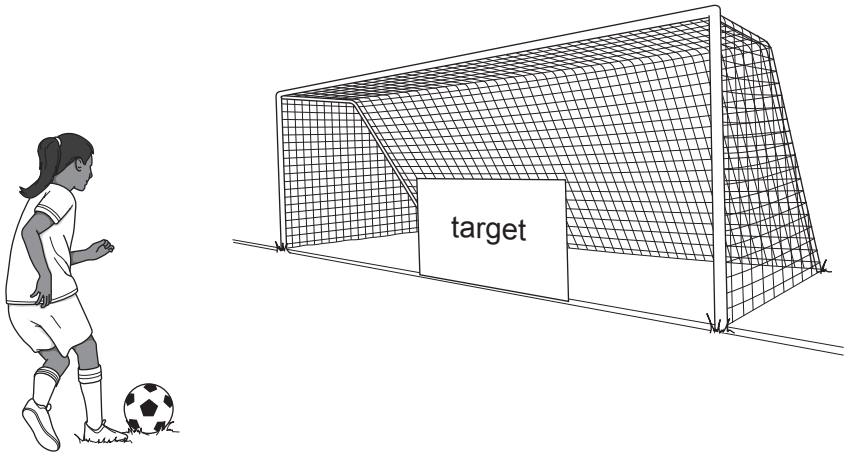

Children enjoy kicking a football towards a target in a goal.

Design a device that will return the ball once it has hit the target. To make it fun for the children, the target should include a cartoon character.

**(a)** List **four** additional points about the function of such a device that you consider to be important. [4]

**(b)** Use sketches and notes to show **two** methods which could be used to propel a football. [4]

**(c)** Develop and sketch **three** separate ideas for the device. [12]

**(d)** Evaluate your three ideas. Choose **one** idea to develop further and justify your choice. [8]

**(e)** Draw, using a method of your own choice, a full solution to the problem. Include construction details and important dimensions. [12]

**(f)** Suggest **two** suitable specific materials for the solution you have drawn in part **(e)** and give reasons for your choice. [4]

**(g)** Outline a method that could be used to manufacture **one** part of your solution drawn in part **(e)**. Include the names of the tools used. [6]

Permission to reproduce items where third-party owned material protected by copyright is included has been sought and cleared where possible. Every reasonable effort has been made by the publisher (UCLES) to trace copyright holders, but if any items requiring clearance have unwittingly been included, the publisher will be pleased to make amends at the earliest possible opportunity.

To avoid the issue of disclosure of answer-related information to candidates, all copyright acknowledgements are reproduced online in the Cambridge Assessment International Education Copyright Acknowledgements Booklet. This is produced for each series of examinations and is freely available to download at www.cambridgeinternational.org after the live examination series.

Cambridge Assessment International Education is part of Cambridge Assessment. Cambridge Assessment is the brand name of the University of Cambridge Local Examinations Syndicate (UCLES), which is a department of the University of Cambridge.

© UCLES 2022