www.xtrapapers.com
www.PapaCambridge.com

UNIVERSITY OF CAMBRIDGE INTERNATIONAL EXAMINATIONS
International General Certificate of Secondary Education

**GEOGRAPHY** **0460/04**

Paper 4 Alternative to Coursework **May/June 2009**

INSERT

**1 hour 30 minutes**

**READ THESE INSTRUCTIONS FIRST**

This Insert contains Table 1 and Fig. 2 for Question 1 and Fig. 4, Table 2 and Fig. 8 for Question 2.

The Insert is **not** required by the Examiner.

This document consists of **4** printed pages.

(DR/DR) T64673/3
© UCLES 2009

UNIVERSITY of CAMBRIDGE
International Examinations

www.xtrapapers.com
www.PapaCambridge.com



**Table 1 for Question 1**

**Traffic survey results**

| survey site | location | number of vehicles counted in 10 minute period | | | | | | total number of vehicles | |
|---|---|---|---|---|---|---|---|---|---|
| | time | 08:00 | | 12:30 | | 17:00 | | | |
| | | into centre of town | out of centre of town | into centre of town | out of centre of town | into centre of town | out of centre of town | into centre of town | out of centre of town |
| 1 | Independence way | 40 | 20 | 28 | 26 | 15 | 50 | 83 | 96 |
| 2 | Parkway | 50 | 18 | 40 | 41 | 38 | 60 | 128 | 119 |
| 3 | Kingsway Road | 105 | 97 | 82 | 78 | 60 | 112 | 247 | 287 |
| 4 | Station Road | 76 | 50 | 44 | 35 | 40 | 90 | 160 | 175 |

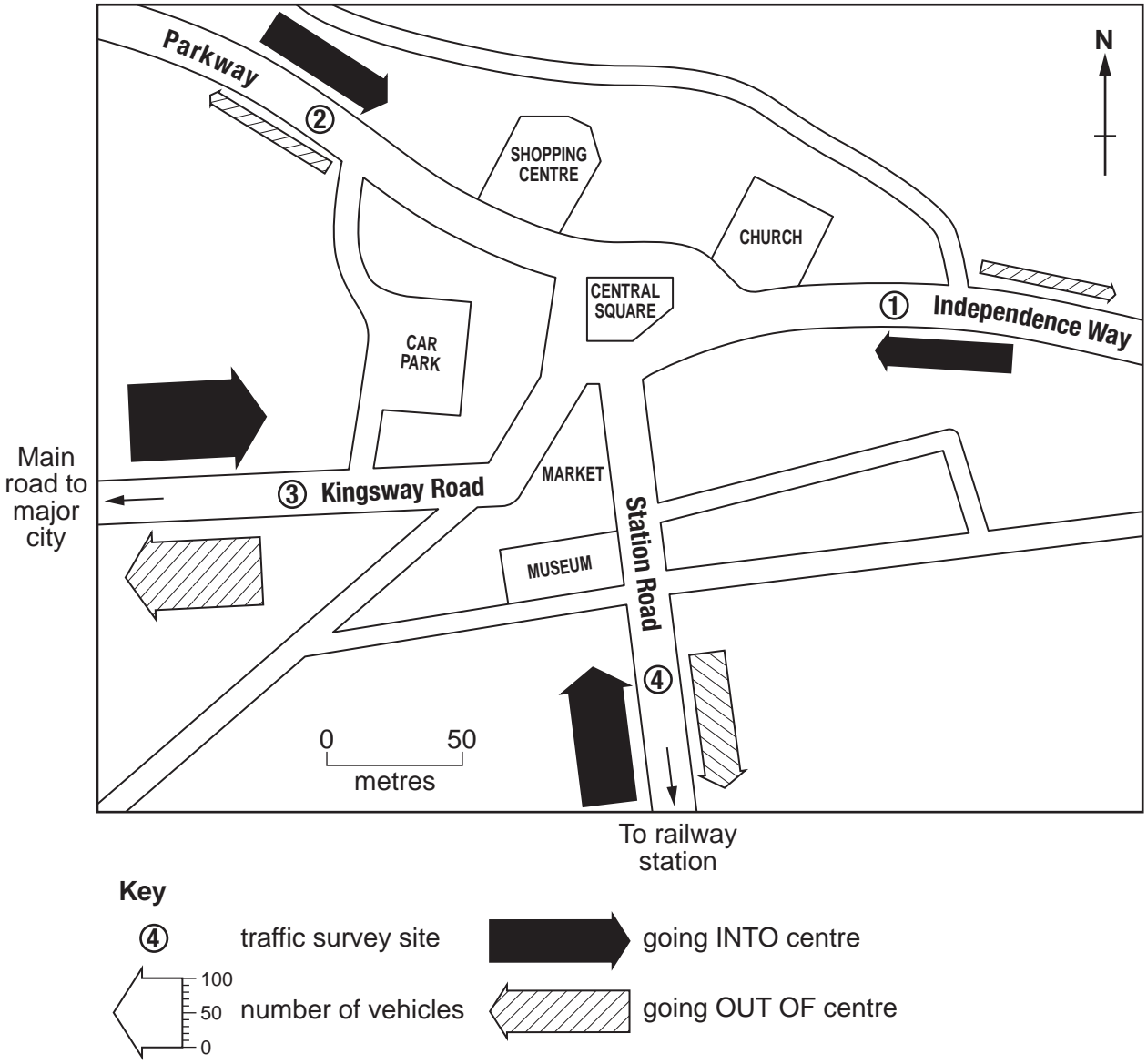

**Fig. 2 for Question 1**

**Traffic flow at 08:00**

www.xtrapapers.com
www.PapaCambridge.com

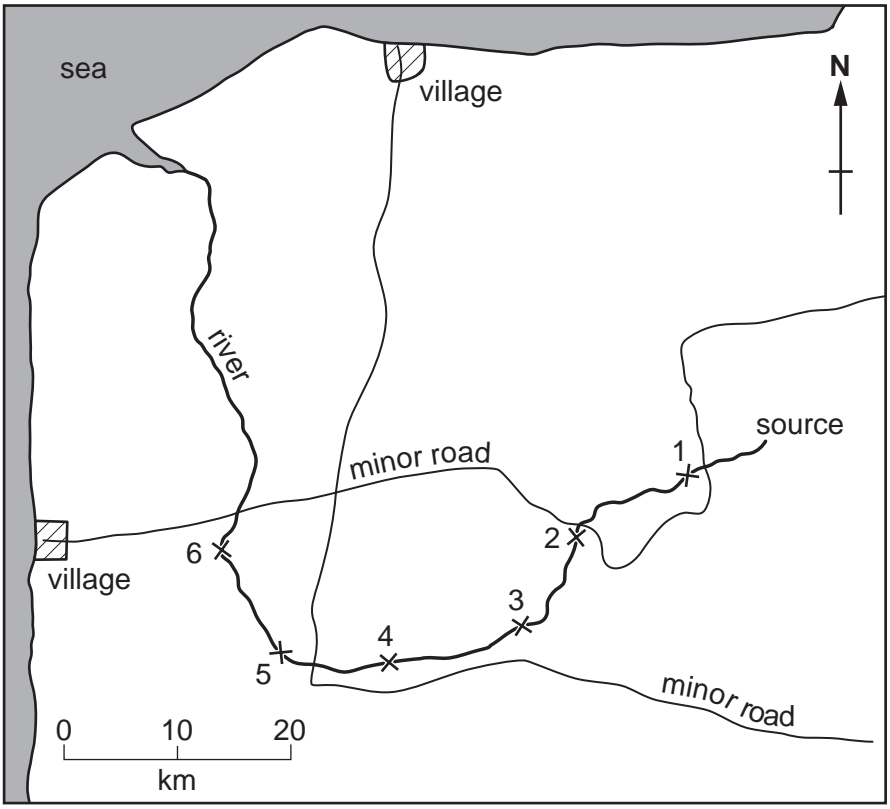

**Fig. 4 for Question 2**

**Sketch map of river**

**Key**

× 1 river sampling sites

**Table 2 for Question 2**

**Results at sampling sites**

| | | Hypothesis 1 | Hypothesis 2 | |
|---|---|---|---|---|
| **sampling site** | **distance from source (km)** | **velocity (metres per second)** | **average length of long axis (cm)** | **average score of roundness** |
| 1 | 4 | 0.50 | 19 | 2 |
| 2 | 13 | 0.60 | 15 | 2 |
| 3 | 24 | 0.52 | 14 | 4 |
| 4 | 33 | 0.68 | 10 | 3 |
| 5 | 43 | 0.70 | 11 | 5 |
| 6 | 53 | 0.75 | 6 | 5 |

www.xtrapapers.com
www.PapaCambridge.com



**Fig. 8 for Question 2**

**Equipment used to test Hypothesis 2**

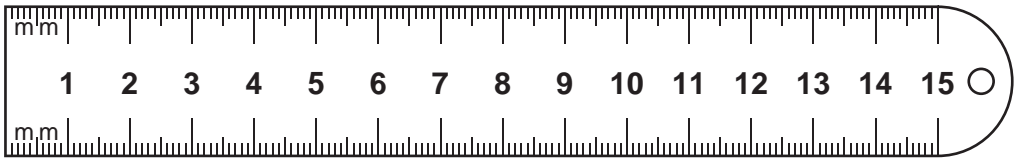


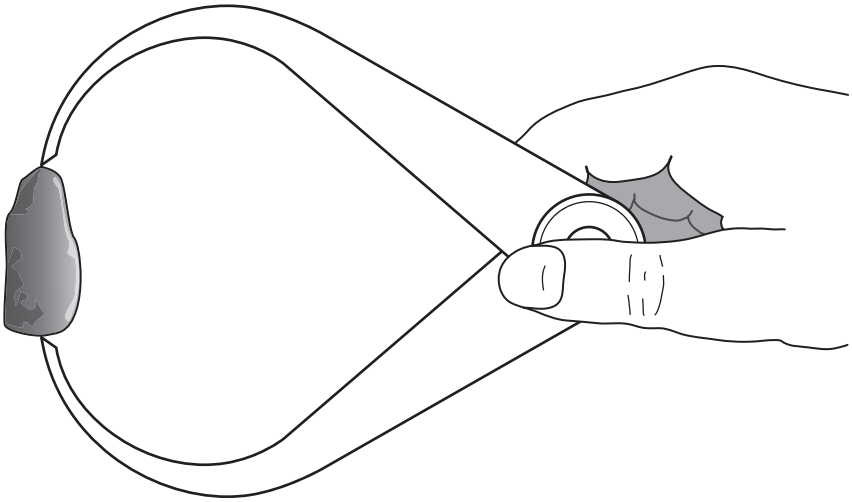

**Roundness index chart**

| **Shape** | | | | | | |
|---|---|---|---|---|---|---|
| **Score** | 0 | 1 | 2 | 3 | 4 | 5 |
| **Description** | very angular | angular | a little angular | a little rounded | rounded | very rounded |

University of Cambridge International Examinations is part of the Cambridge Assessment Group. Cambridge Assessment is the brand name of University of