www.xtrapapers.com

Cambridge IGCSE

Cambridge International Examinations
Cambridge International General Certificate of Secondary Education

GEOGRAPHY **0460/41**

Paper 4 Alternative to Coursework **May/June 2016**

INSERT

1 hour 30 minutes

2286257366-I

READ THESE INSTRUCTIONS FIRST

This Insert contains Fig. 1, Table 1 and Photograph A for Question 1 and Fig. 5, Tables 2, 3 and 4 for Question 2.

The Insert is **not** required by the Examiner.

The syllabus is approved for use in England, Wales and Northern Ireland as a Cambridge International Level 1/Level 2 Certificate.

This document consists of **7** printed pages and **1** blank page.

DC (LK/SW) 114169/4
© UCLES 2016

CAMBRIDGE International Examinations

www.xtrapapers.com

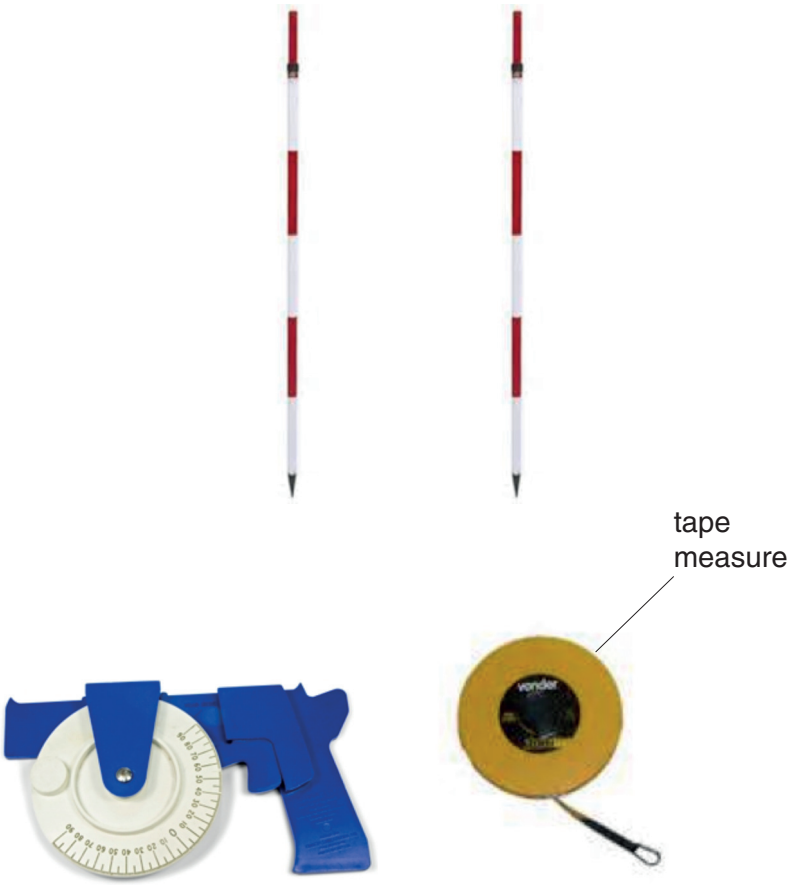

Fig. 1 for Question 1

Measuring equipment (not to scale)

www.xtrapapers.com

Table 1 for Question 1

Results of the students' measurements

	Site	Average gradient (degrees)	Average velocity (m/s)
upstream	1	8	0.76
	2	7	0.38
	3	4	0.48
	4	2	0.21
	5	**4**	**0.63**
	6	3	0.44
	7	10	1.08
	8	4	0.31
	9	1	**0.45**
downstream	10	2	0.30

www.xtrapapers.com

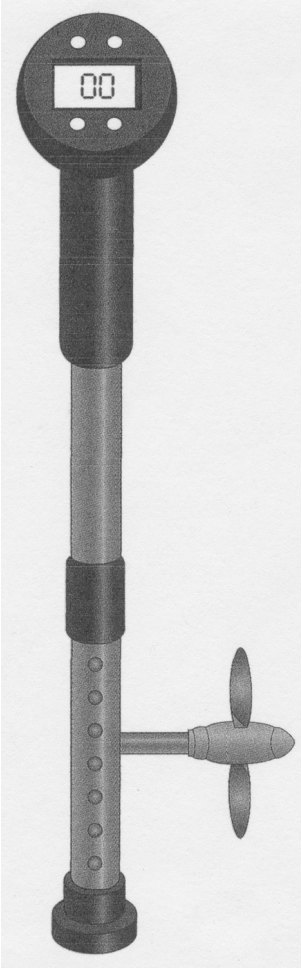

Photograph A for Question 1

Digital flowmeter

www.xtrapapers.com

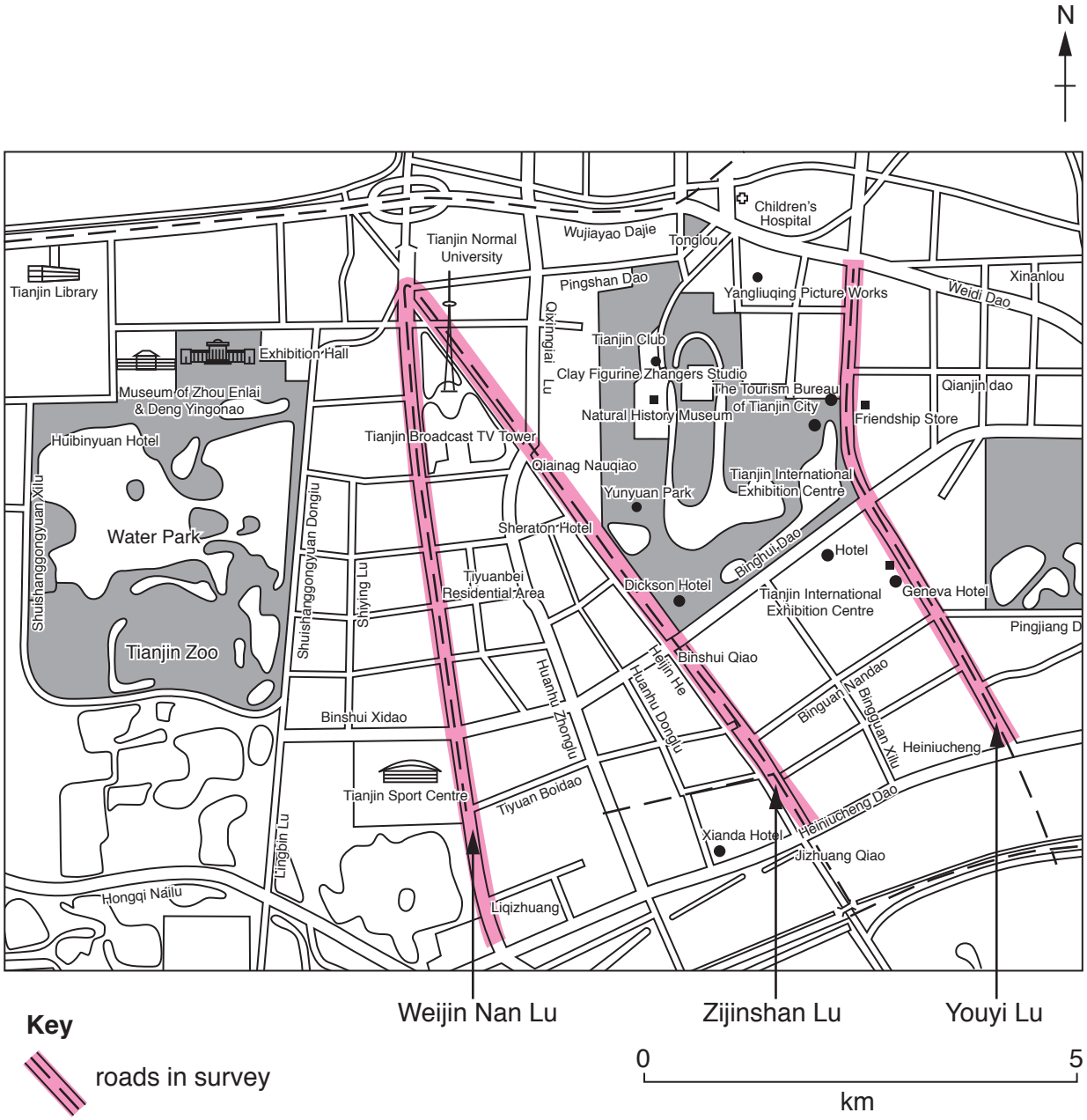

Fig. 5 for Question 2

Local area of Tianjin

www.xtrapapers.com

Table 2 for Question 2

Land use classification on Zijinshan Lu

Land use category	Number of sections along transect	
	Group 1	Group 2
residential	416	420
business	184	172
tourism	39	48
public	36	35
unoccupied	75	68
open land	6	7
Total	756	750

© UCLES 2016

www.xtrapapers.com

Table 3 for Question 2

Percentage of land use along each road

Land use category	Weijin Nan Lu	Zijinshan Lu	Youyi Lu
residential	**45**	55	16
business	**29**	24	59
tourism	**15**	5	**12**
public	1	5	**10**
unoccupied	6	10	**2**
open land	4	1	1

Table 4 for Question 2

Age of buildings along each road (%)

Land use category	Weijin Nan Lu			Zijinshan Lu			Youyi Lu		
	old	recent	new	old	recent	new	old	recent	new
residential	58	13	29	82	14	4	91	2	7
business	7	**25**	**68**	18	45	37	13	51	36

www.xtrapapers.com

BLANK PAGE

Permission to reproduce items where third-party owned material protected by copyright is included has been sought and cleared where possible. Every reasonable effort has been made by the publisher (UCLES) to trace copyright holders, but if any items requiring clearance have unwittingly been included, the publisher will be pleased to make amends at the earliest possible opportunity.

To avoid the issue of disclosure of answer-related information to candidates, all copyright acknowledgements are reproduced online in the Cambridge International Examinations Copyright Acknowledgements Booklet. This is produced for each series of examinations and is freely available to download at www.cie.org.uk after the live examination series.

Cambridge International Examinations is part of the Cambridge Assessment Group. Cambridge Assessment is the brand name of University of Cambridge Local Examinations Syndicate (UCLES), which is itself a department of the University of Cambridge.

© UCLES 2016