www.xtrapapers.com
www.PapaCambridge.com

UNIVERSITY OF CAMBRIDGE INTERNATIONAL EXAMINATIONS
International General Certificate of Secondary Education

CANDIDATE NAME

CENTRE NUMBER

CANDIDATE NUMBER

* 0 2 4 9 7 9 5 5 5 8 *

MATHEMATICS **0580/21**

Paper 2 (Extended) **October/November 2009**

1 hour 30 minutes

Candidates answer on the Question Paper.

Additional Materials: Electronic calculator, Mathematical tables (optional), Geometrical instruments, Tracing paper (optional)

READ THESE INSTRUCTIONS FIRST

Write your Centre number, candidate number and name on all the work you hand in.
Write in dark blue or black pen.
You may use a pencil for any diagrams or graphs.
Do not use staples, paper clips, highlighters, glue or correction fluid.

Answer **all** questions.
If working is needed for any question it must be shown below that question.
Electronic calculators should be used.
If the degree of accuracy is not specified in the question, and if the answer is not exact, give the answer to three significant figures. Give answers in degrees to one decimal place.
For π, use either your calculator value or 3.142.

At the end of the examination, fasten all your work securely together.
The number of marks is given in brackets [ ] at the end of each question or part question.
The total of the marks for this paper is 70.

This document consists of **12** printed pages.

© UCLES 2009

www.xtrapapers.com

www.PapaCambridge.com

For
iner's

1

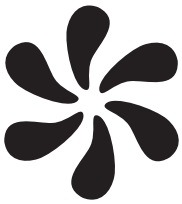

For the diagram above write down

(a) the order of rotational symmetry,

Answer(a) ..... [1]

(b) the number of lines of symmetry.

Answer(b) ..... [1]

---

2 Write down the next two prime numbers after 43.

Answer ..... and ..... [2]

---

3 Use your calculator to find the value of $\dfrac{(\cos 30^{\circ})^2 - (\sin 30^{\circ})^2}{2(\sin 120^{\circ})(\cos 120^{\circ})}$.

Answer ..... [2]

---

4 Simplify $\frac{5}{8}x^{\frac{3}{2}} \div \frac{1}{2}x^{-\frac{5}{2}}$.

Answer ..... [2]

---

www.xtrapapers.com
www.PapaCambridge.com

For Examiner's Use

5 In 1970 the population of China was 8.2×10^8.
In 2007 the population of China was 1.322×10^9.
Calculate the population in 2007 as a percentage of the population in 1970.

Answer ..... % [2]

6

$$\mathbf{A} = \begin{pmatrix} 0 & 1 \\ -8 & -4 \end{pmatrix} \quad \mathbf{B} = \begin{pmatrix} 7 & 1 \\ 0 & -5 \end{pmatrix}$$

Calculate the value of $5\,|\mathbf{A}| + |\mathbf{B}|$, where $|\mathbf{A}|$ and $|\mathbf{B}|$ are the determinants of **A** and **B**.

Answer ..... [2]

---

7 Shade the region required in each Venn Diagram.

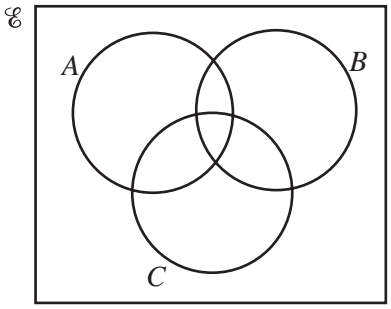

$A' \cap (B \cap C)$

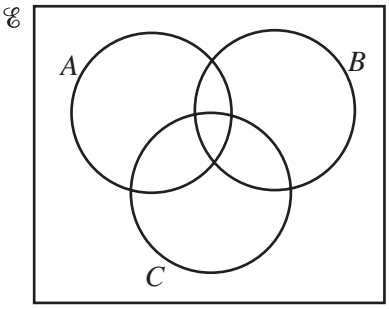

$A' \cap (B \cup C)$

[2]

---

www.xtrapapers.com

www.PapaCambridge.com

For
iner's

8 Find the length of the line joining the points $A(-4, 8)$ and $B(-1, 4)$.

Answer AB = ... [2]

---

9 Solve the simultaneous equations

$$6x + 18y = 57,$$
$$2x - 3y = -8.$$

Answer x = ...

y = ... [3]

---

10 The braking distance, d, of a car is directly proportional to the square of its speed, v.
When $d = 5$, $v = 10$.
Find d when $v = 70$.

Answer d = ... [3]

---

www.xtrapapers.com
www.PapaCambridge.com

For Examiner's

11

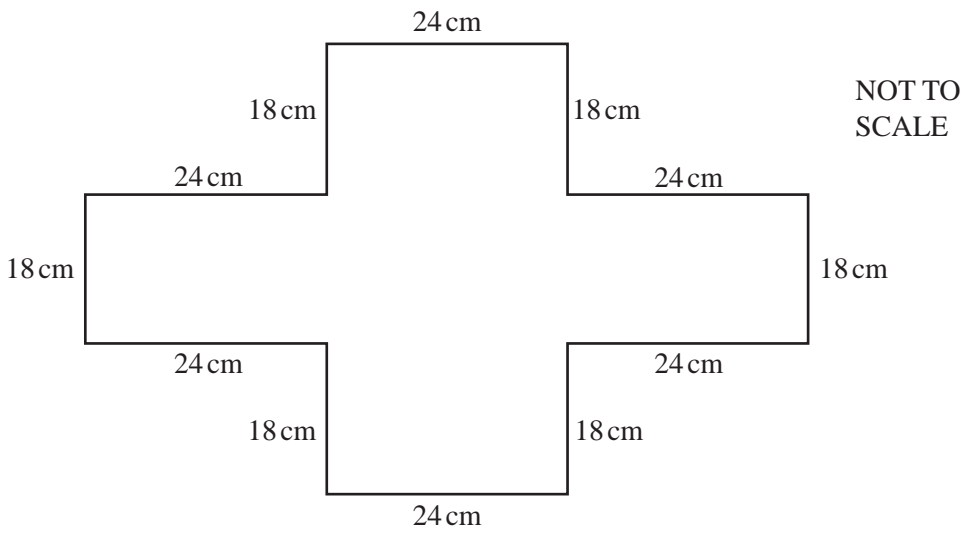

Each of the lengths 24 cm and 18 cm is measured correct to the nearest centimetre.
Calculate the upper bound for the perimeter of the shape.

Answer ..... cm [3]

12 Simplify $16 - 4(3x - 2)^2$.

Answer ..... [3]

www.xtrapapers.com
www.PapaCambridge.com

For Examiner's Use

13 Solve the inequality $6(2 - 3x) - 4(1 - 2x) \leqslant 0$.

Answer ..... [3]

14 Zainab borrows \$198 from a bank to pay for a new bed.
The bank charges compound interest at 1.9 % per month.
Calculate how much **interest** she owes at the end of 3 months.
Give your answer correct to 2 decimal places.

Answer \$ ..... [3]

15

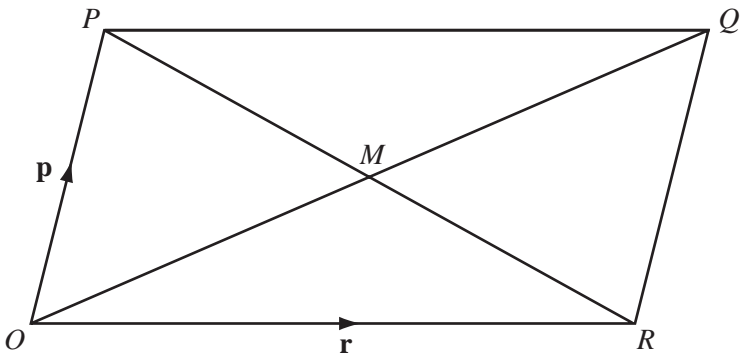

O is the origin and $OPQR$ is a parallelogram whose diagonals intersect at M.

The vector $\overrightarrow{OP}$ is represented by **p** and the vector $\overrightarrow{OR}$ is represented by **r**.

(a) Write down a single vector which is represented by

(i) $\mathbf{p} + \mathbf{r}$,

Answer(a)(i) ..... [1]

(ii) $\frac{1}{2}\mathbf{p} - \frac{1}{2}\mathbf{r}$.

Answer(a)(ii) ..... [1]

(b) On the diagram, mark with a cross (x) and label with the letter S the point with position vector $\frac{1}{2}\mathbf{p} + \frac{3}{4}\mathbf{r}$. [2]

www.xtrapapers.com
www.PapaCambridge.com

For Examiner's Use

16

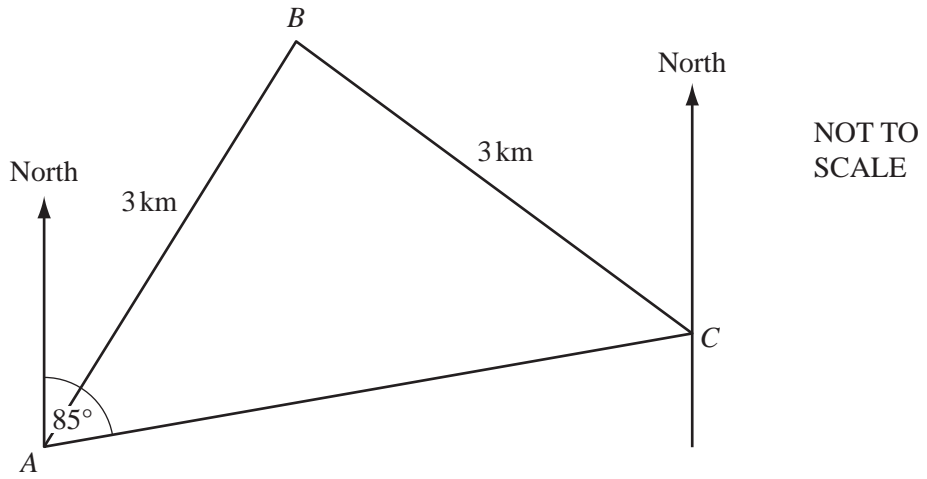

A, *B* and *C* are three places in a desert. Tom leaves *A* at 0640 and takes 30 minutes to walk directly to *B*, a distance of 3 kilometres. He then takes an hour to walk directly from *B* to *C*, also a distance of 3 kilometres.

(a) At what time did Tom arrive at *C*?

Answer (a) ..... [1]

(b) Calculate his average speed for the whole journey.

Answer (b) ..... km/h [2]

(c) The bearing of *C* from *A* is 085°.
Find the bearing of *A* from *C*.

Answer (c) ..... [1]

---

17 **(a)** In 2007, a tourist changed 4000 Chinese Yuan into pounds (£) when the exchange rate was £1 = 15.2978 Chinese Yuan.
Calculate the amount he received, giving your answer correct to 2 decimal places.

Answer(a) £ ..... [2]

(b) In 2006, the exchange rate was £1 = 15.9128 Chinese Yuan.
Calculate the percentage decrease in the number of Chinese Yuan for each £1 from 2006 to 2007.

Answer(b) ..... % [2]

www.xtrapapers.com
www.PapaCambridge.com

18

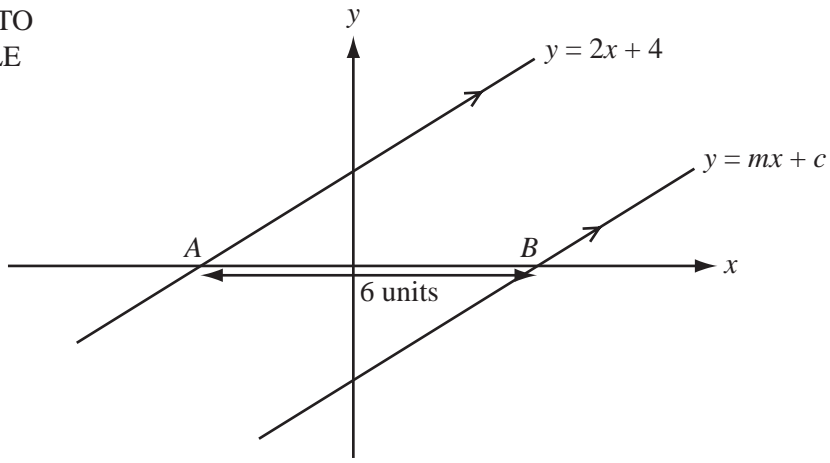

For
iner's

NOT TO SCALE

The line $y = mx + c$ is parallel to the line $y = 2x + 4$.
The distance AB is 6 units.

Find the value of m and the value of c.

Answer m = ... and c = ... [4]

www.xtrapapers.com
www.PapaCambridge.com

19

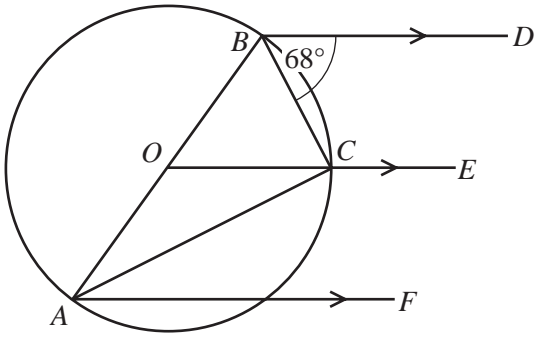

For Examiner's Use

NOT TO SCALE

Points A, B and C lie on a circle, centre O, with diameter AB.
BD, OCE and AF are parallel lines.
Angle $CBD = 68°$.

Calculate

(a) angle BOC,

Answer(a) Angle BOC = ... [2]

(b) angle ACE.

Answer(b) Angle ACE = ... [2]

www.xtrapapers.com
www.PapaCambridge.com

For Examiner's

20

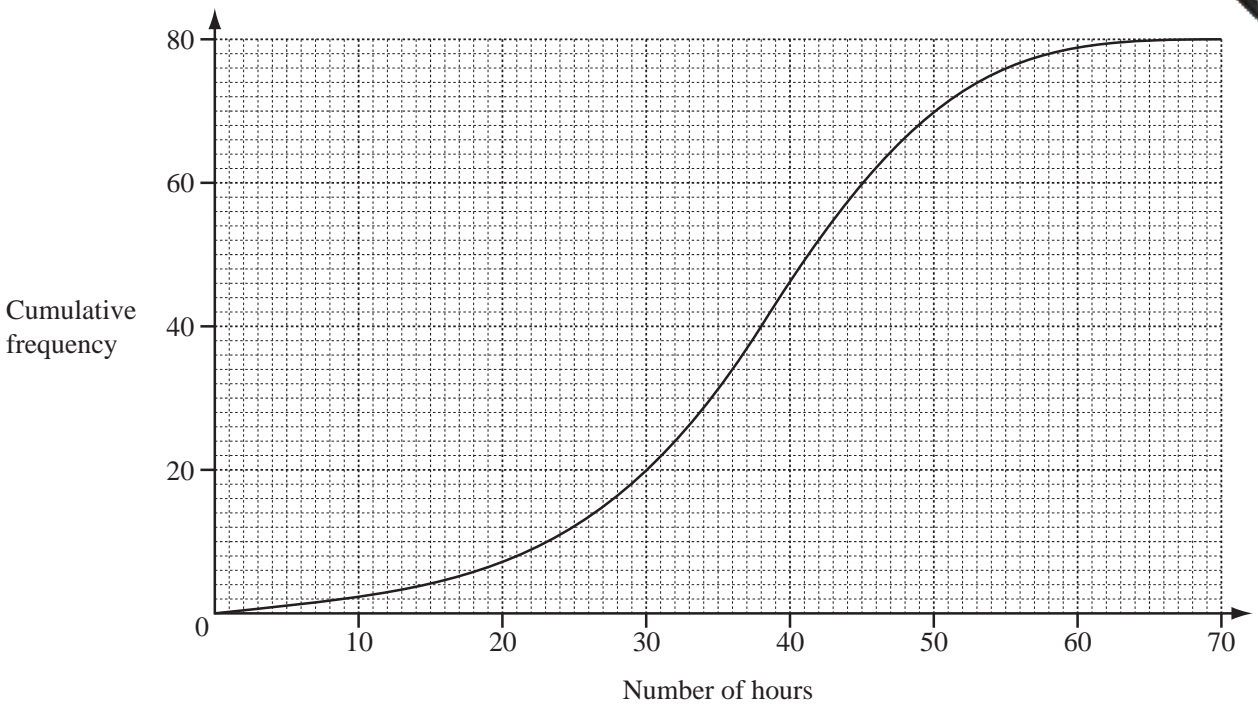

The number of hours that a group of 80 students spent using a computer in a week was recorde
The results are shown by the cumulative frequency curve.

Use the cumulative frequency curve to find

(a) the median,

Answer(a) ..... h [1]

(b) the upper quartile,

Answer(b) ..... h [1]

(c) the interquartile range,

Answer(c) ..... h [1]

(d) the number of students who spent more than 50 hours using a computer in a week.

Answer(d) ..... [2]

www.xtrapapers.com
www.PapaCambridge.com

For
iner's

21

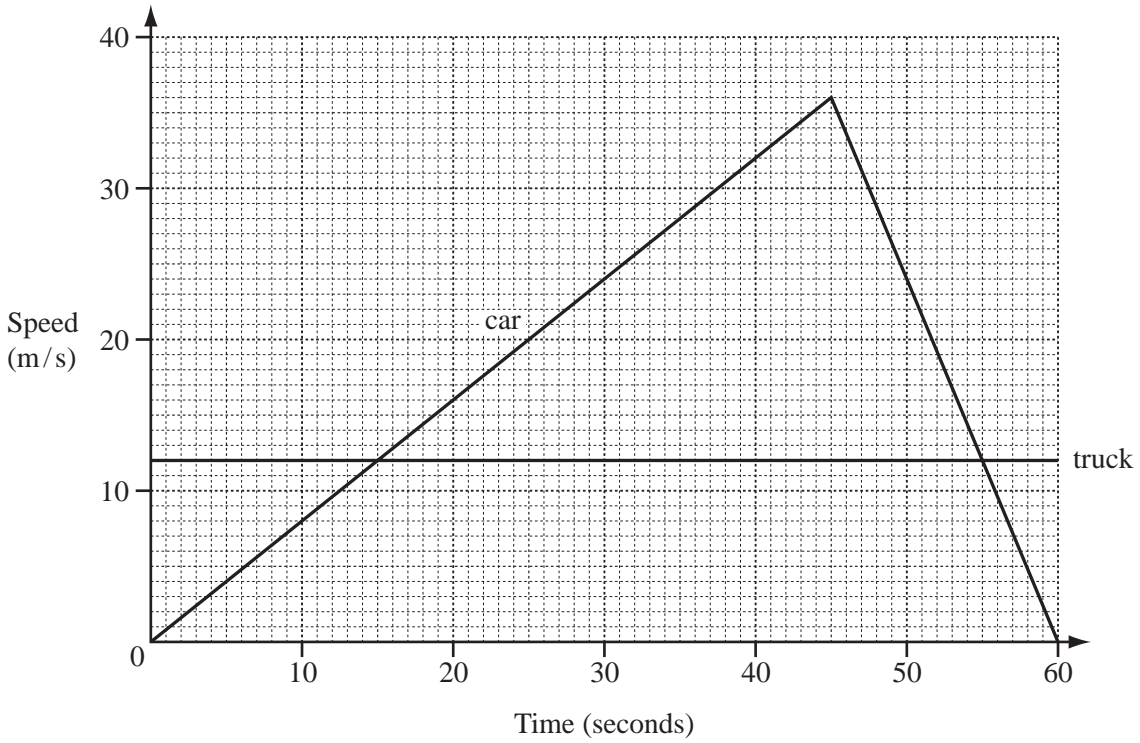

The graph shows the speed of a truck and a car over 60 seconds.

(a) Calculate the acceleration of the car over the first 45 seconds.

Answer(a) ..... m/s^2 [2]

(b) Calculate the distance travelled by the car while it was travelling faster than the truck.

Answer(b) ..... m [3]

www.xtrapapers.com

www.PapaCambridge.com

For Examiner's

22 $f(x) = 4x + 1$ $g(x) = x^3 + 1$ $h(x) = \dfrac{2x+1}{3}$

(a) Find the value of gf(0).

Answer(a) ..... [2]

(b) Find fg(x). Simplify your answer.

Answer(b) ..... [2]

(c) Find $h^{-1}(x)$.

Answer(c) ..... [2]

Permission to reproduce items where third-party owned material protected by copyright is included has been sought and cleared where possible. Every reasonable effort has been made by the publisher (UCLES) to trace copyright holders, but if any items requiring clearance have unwittingly been included, the publisher will be pleased to make amends at the earliest possible opportunity.

University of Cambridge International Examinations is part of the Cambridge Assessment Group. Cambridge Assessment is the brand name of University of