www.xtrapapers.com

Cambridge Assessment International Education

Cambridge IGCSE™

CANDIDATE NAME	

CENTRE NUMBER						CANDIDATE NUMBER				

MATHEMATICS **0580/23**

Paper 2 (Extended) **May/June 2021**

1 hour 30 minutes

You must answer on the question paper.

You will need: Geometrical instruments

INSTRUCTIONS

- Answer **all** questions.
- Use a black or dark blue pen. You may use an HB pencil for any diagrams or graphs.
- Write your name, centre number and candidate number in the boxes at the top of the page.
- Write your answer to each question in the space provided.
- Do **not** use an erasable pen or correction fluid.
- Do **not** write on any bar codes.
- You should use a calculator where appropriate.
- You may use tracing paper.
- You must show all necessary working clearly.
- Give non-exact numerical answers correct to 3 significant figures, or 1 decimal place for angles in degrees, unless a different level of accuracy is specified in the question.
- For π, use either your calculator value or 3.142.

INFORMATION

- The total mark for this paper is 70.
- The number of marks for each question or part question is shown in brackets [ ].

This document has **12** pages.

DC (LK/SG) 200346/3
© UCLES 2021

[Turn over

www.xtrapapers.com

1 Write down the number that is 23 less than -1.6 .

..... [1]

2 Write as a fraction in its simplest form.

(a) 72%

..... [1]

(b) 0.004

..... [1]

3

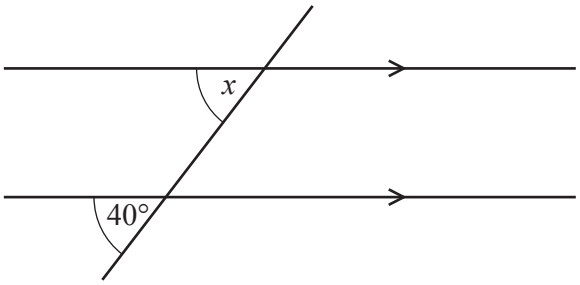

NOT TO SCALE

The diagram shows a pair of parallel lines and a straight line.

Complete the statement with the correct geometrical reason.

$x = 40°$ because the angles are ..... [1]

www.xtrapapers.com

4

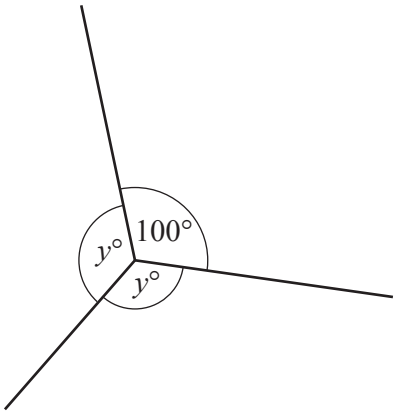

NOT TO SCALE

Find the value of y.

y = ... [2]

5 Jo invests \$600 for 7 years at a rate of 1.5% per year simple interest.

Calculate the total interest earned during the 7 years.

\$ ..... [2]

6 Maria buys n pencils that cost p cents each.
She pays with a \$$y$ note.

Find, in terms of n, p and y, the amount of change Maria receives.
Give your answer in cents.

..... cents [2]

www.xtrapapers.com

7 12 18 29 49 91 125

From the list of numbers, write down

(a) a cube number,

..... [1]

(b) a prime number.

..... [1]

8 Alex changes 190 euros (€) into pounds (£) when £1 = €1.1723 .

Calculate the amount Alex receives.
Give your answer correct to 2 decimal places.

£ ..... [2]

9 **Without using a calculator**, work out $1\frac{2}{3} \div 7\frac{1}{2}$.
You must show all your working and give your answer as a fraction in its simplest form.

..... [3]

www.xtrapapers.com

10

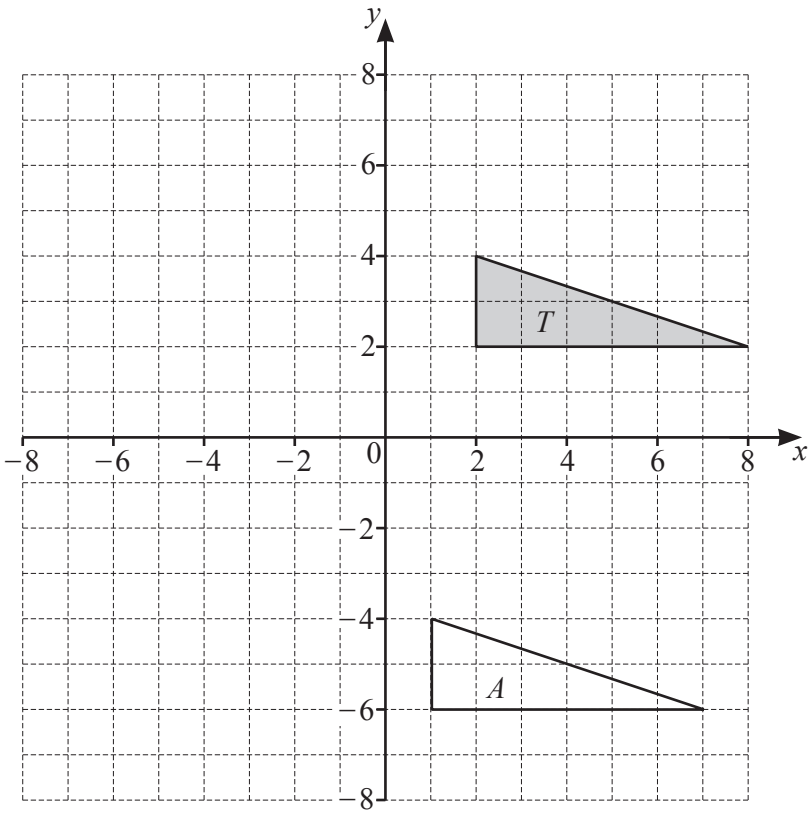

(a) Describe fully the **single** transformation that maps triangle T onto triangle A.

.....

..... [2]

(b) Draw the image of triangle T after an enlargement, scale factor $-\frac{1}{2}$, centre (0, 0). [2]

11 Simplify $3x^3 \times 4x^4$.

..... [2]

www.xtrapapers.com

12 x is an integer and $-3 \leqslant 2x - 1 < 3$.

Find the values of x.

..... [2]

13 Expand and simplify.

$$6(t-q) - 2(t-3q)$$

..... [2]

14 The magnitude of the vector $\begin{pmatrix} 20 \\ k \end{pmatrix}$ is 29.

Find the value of k.

$k =$ ..... [3]

www.xtrapapers.com

15

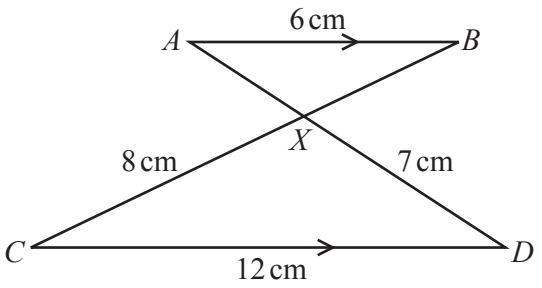

NOT TO SCALE

In the diagram, AB is parallel to CD.
AD and BC intersect at X.
$AB = 6\,\text{cm}$, $CD = 12\,\text{cm}$, $CX = 8\,\text{cm}$ and $DX = 7\,\text{cm}$.

(a) Complete the statement.

Triangle ABX is ..... to triangle DCX. [1]

(b) Work out the length of BX.

$BX =$ ..... cm [2]

(c) The area of triangle DCX is $26.906\,\text{cm}^2$.

Use this value to find the area of

(i) triangle ABX,

..... cm^2 [2]

(ii) triangle ACX.

..... cm^2 [1]

www.xtrapapers.com

16 The sides of a regular hexagon are 80 mm, correct to the nearest millimetre.

Calculate the lower bound of the perimeter of the hexagon.

..... mm [2]

17 The interior angle of a regular polygon is 175°.

Calculate the number of sides.

..... [2]

18

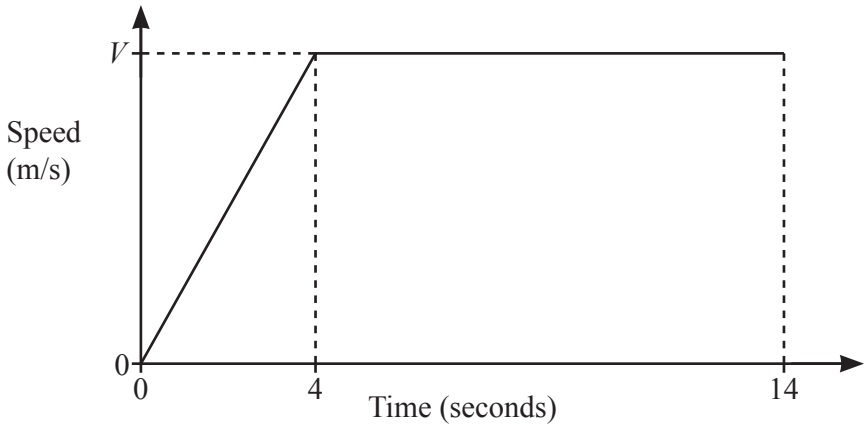

A car starts from rest and accelerates at a rate of 3 m/s^2 for 4 seconds.
The car then travels at a constant speed for 10 seconds.

NOT TO SCALE

The diagram shows the speed–time graph for this journey.

(a) Find the value of V.

V = ... [1]

(b) Calculate the total distance travelled by the car during the 14 seconds.

..... m [2]

www.xtrapapers.com

19 (a)

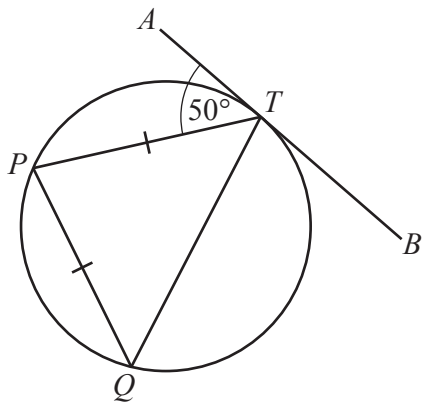

NOT TO SCALE

P, Q and T are points on a circle.
ATB is a tangent to the circle at T and $PT = PQ$.

Find angle TPQ.

Angle TPQ = ... [2]

(b)

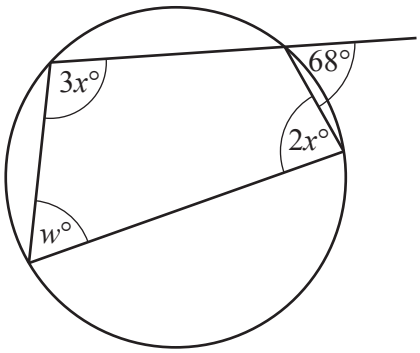

NOT TO SCALE

The diagram shows a cyclic quadrilateral with an exterior angle of 68°.

Find the value of w and the value of x.

w = ...

x = ... [3]

www.xtrapapers.com

20 Simplify $2.1 \times 10^{p} + 2.1 \times 10^{p-1}$.
Give your answer in standard form.

..... [2]

21

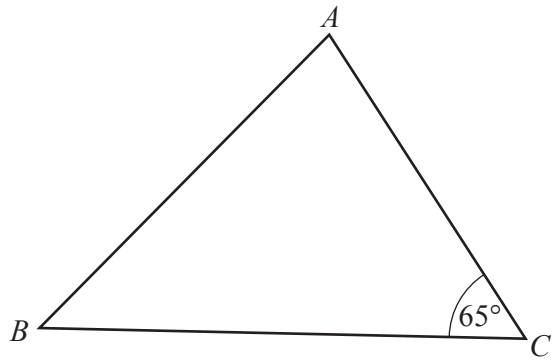

NOT TO SCALE

The shortest distance from B to AC is 12.8 cm.

Calculate BC.

$BC =$ ..... cm [3]

22 z is inversely proportional to the square of $(y - 2)$.
When $y = 5$, $z = 9$.

Find z in terms of y.

$z =$ ..... [2]

www.xtrapapers.com

23 A triangle has sides of length 11 cm, 10 cm and 9 cm.

Calculate the largest angle in the triangle.

..... [4]

24 On the axes, sketch the graph of each of these functions.

(a)

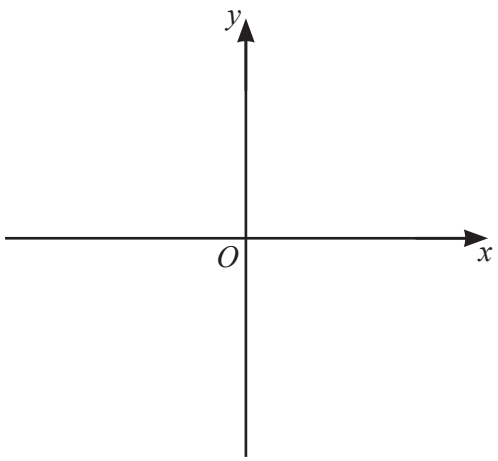

$y = \frac{2}{x}$

[2]

(b)

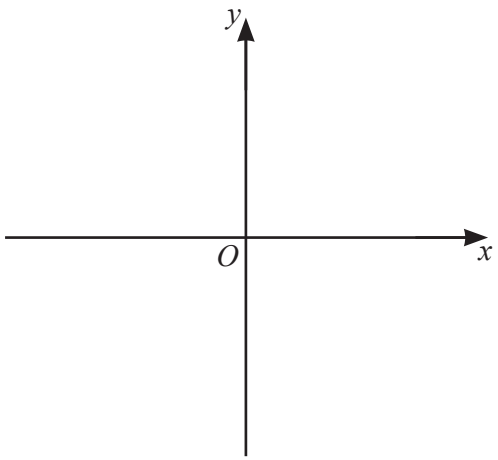

$y = 2^{-x}$

[2]

Questions 25 and 26 are printed on the next page.

www.xtrapapers.com

25 Find the x-coordinates of the points on the graph of $y = x^5 - 5x^4$ where the gradient is 0.

..... [4]

26 Malik goes to a shop every day to buy bread.

On any day, the probability that Malik goes to the shop in the morning is 0.7 .

If he goes in the morning, the probability that there is bread for Malik to buy is 0.95 .
If he goes later, the probability that there is bread for Malik to buy is 0.6 .

Calculate the probability that, on any day, there is bread for Malik to buy.

..... [3]

Permission to reproduce items where third-party owned material protected by copyright is included has been sought and cleared where possible. Every reasonable effort has been made by the publisher (UCLES) to trace copyright holders, but if any items requiring clearance have unwittingly been included, the publisher will be pleased to make amends at the earliest possible opportunity.

To avoid the issue of disclosure of answer-related information to candidates, all copyright acknowledgements are reproduced online in the Cambridge Assessment International Education Copyright Acknowledgements Booklet. This is produced for each series of examinations and is freely available to download at www.cambridgeinternational.org after the live examination series.

Cambridge Assessment International Education is part of the Cambridge Assessment Group. Cambridge Assessment is the brand name of the University of Cambridge Local Examinations Syndicate (UCLES), which itself is a department of the University of Cambridge.

© UCLES 2021