www.xtrapapers.com
www.PapaCambridge.com

UNIVERSITY OF CAMBRIDGE INTERNATIONAL EXAMINATIONS
International General Certificate of Secondary Education

**ADDITIONAL MATHEMATICS** **0606/12**

Paper 1 **May/June 2010**

**2 hours**

Additional Materials: Answer Booklet/Paper Electronic calculator
Graph paper (2 sheets)

**READ THESE INSTRUCTIONS FIRST**

If you have been given an Answer Booklet, follow the instructions on the front cover of the Booklet.
Write your Centre number, candidate number and name on all the work you hand in.
Write in dark blue or black pen.
You may use a soft pencil for any diagrams or graphs.
Do not use staples, paper clips, highlighters, glue or correction fluid.

Answer **all** the questions.
Write your answers on the separate Answer Booklet/Paper provided.
Give non-exact numerical answers correct to 3 significant figures, or 1 decimal place in the case of angles in degrees, unless a different level of accuracy is specified in the question.
The use of an electronic calculator is expected, where appropriate.
You are reminded of the need for clear presentation in your answers.

At the end of the examination, fasten all your work securely together.
The number of marks is given in brackets [ ] at the end of each question or part question.
The total number of marks for this paper is 80.

This document consists of **6** printed pages and **2** blank pages.


© UCLES 2010

www.xtrapapers.com

www.PapaCambridge.com



*Mathematical Formulae*

## 1. ALGEBRA

*Quadratic Equation*

For the equation $ax^2 + bx + c = 0$,

$$x = \frac{-b \pm \sqrt{b^2 - 4ac}}{2a}.$$

*Binomial Theorem*

$$(a + b)^n = a^n + \binom{n}{1}a^{n-1}b + \binom{n}{2}a^{n-2}b^2 + \ldots + \binom{n}{r}a^{n-r}b^r + \ldots + b^n,$$

where $n$ is a positive integer and $\binom{n}{r} = \frac{n!}{(n-r)!r!}$.

## 2. TRIGONOMETRY

*Identities*

$$\sin^2 A + \cos^2 A = 1.$$

$$\sec^2 A = 1 + \tan^2 A.$$

$$\operatorname{cosec}^2 A = 1 + \cot^2 A.$$

*Formulae for $\Delta ABC$*

$$\frac{a}{\sin A} = \frac{b}{\sin B} = \frac{c}{\sin C}.$$

$$a^2 = b^2 + c^2 - 2bc \cos A.$$

$$\Delta = \frac{1}{2}bc \sin A.$$

www.xtrapapers.com

www.PapaCambridge.com



**1** Find the coordinates of the points of intersection of the curve $y^2 + y = 10x - 8x^2$ and the line $y + 4x + 1 = 0$.

**2** The expression $6x^3 + ax^2 - (a + 1)x + b$ has a remainder of 15 when divided by $x + 2$ and a remainder of 24 when divided by $x + 1$. Show that $a = 8$ and find the value of $b$. [5]

**3** Given that $\overrightarrow{OA} = \begin{pmatrix} -17 \\ 25 \end{pmatrix}$ and $\overrightarrow{OB} = \begin{pmatrix} 4 \\ 5 \end{pmatrix}$, find

**(i)** the unit vector parallel to $\overrightarrow{AB}$, [3]

**(ii)** the vector $\overrightarrow{OC}$, such that $\overrightarrow{AC} = 3\overrightarrow{AB}$. [2]

**4**

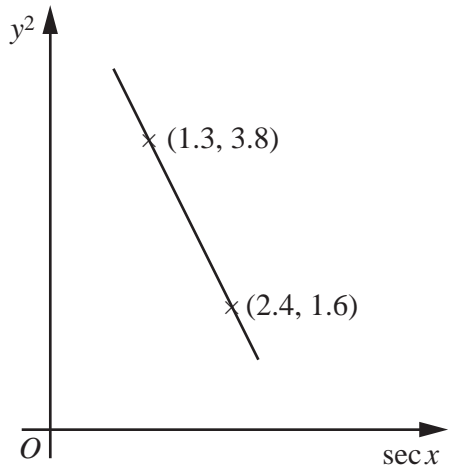


Variables $x$ and $y$ are such that, when $y^2$ is plotted against $\sec x$, a straight line graph passing through the points (2.4, 1.6) and (1.3, 3.8) is obtained.

**(i)** Express $y^2$ in terms of $\sec x$. [3]

**(ii)** Hence find the exact value of $\cos x$ when $y = 2$. [2]

www.xtrapapers.com
www.PapaCambridge.com



**5**

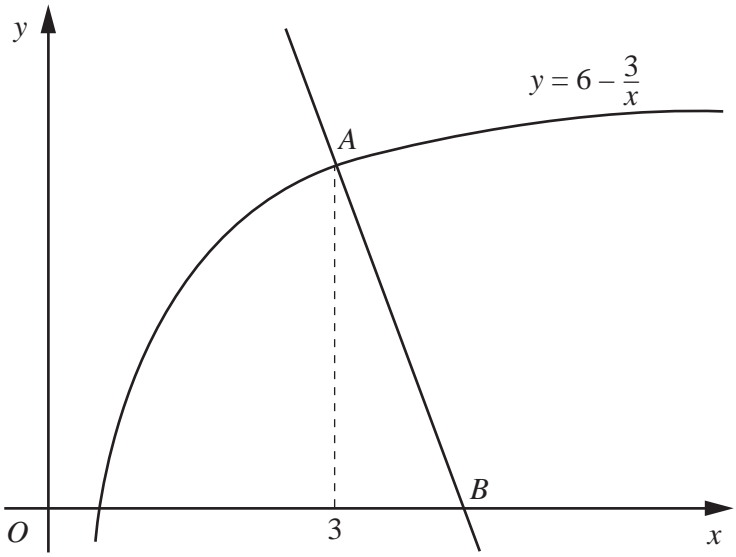


The diagram shows part of the curve $y = 6 - \frac{3}{x}$ which passes through the point $A$ where $x = 3$. The normal to the curve at the point $A$ meets the $x$-axis at the point $B$. Find the coordinates of the point $B$. [5]

**6** **(a)** **(i)** On the same diagram, sketch the curves $y = \cos x$ and $y = 1 + \cos 2x$ for $0 \leqslant x \leqslant 2\pi$. [3]

**(ii)** Hence state the **number** of solutions of the equation

$$\cos 2x - \cos x + 1 = 0 \text{ where } 0 \leqslant x \leqslant 2\pi.$$ [1]

**(b)** The function f is given by $f(x) = 5\sin 3x$. Find

**(i)** the amplitude of f, [1]

**(ii)** the period of f. [1]

**7** The table shows values of the variables $p$ and $v$ which are related by the equation $p = kv^n$, where $k$ and $n$ are constants.

| $v$ | 10 | 50 | 110 | 230 |
|---|---|---|---|---|
| $p$ | 1412 | 151 | 53 | 19 |

**(i)** Using graph paper, plot $\lg p$ against $\lg v$ and draw a straight line graph. [3]

Use your graph to estimate

**(ii)** the value of $n$, [2]

**(iii)** the value of $p$ when $v = 170$. [2]

www.xtrapapers.com
www.PapaCambridge.com



**8** Given that $\mathbf{A} = \begin{pmatrix} 4 & 3 \\ 1 & 2 \end{pmatrix}$ and $\mathbf{B} = \begin{pmatrix} -2 & 0 \\ 1 & 4 \end{pmatrix}$, find

**(i)** $3\mathbf{A} - 2\mathbf{B}$,

**(ii)** $\mathbf{A}^{-1}$, [2]

**(iii)** the matrix $\mathbf{X}$ such that $\mathbf{X}\mathbf{B}^{-1} = \mathbf{A}$. [3]

**9**

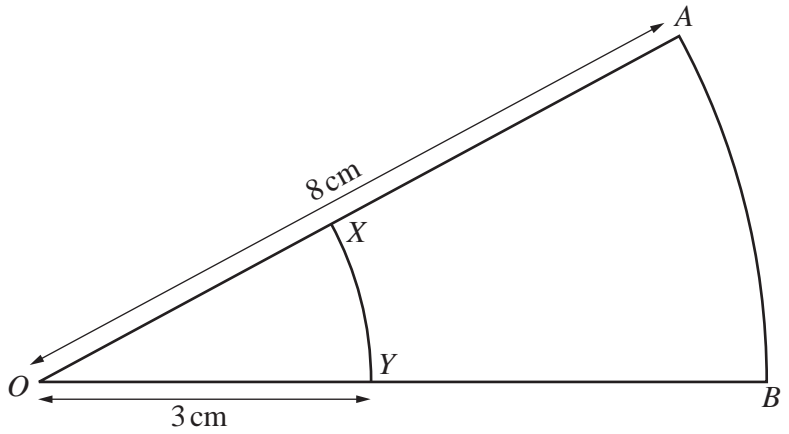


The diagram shows a sector $OXY$ of a circle centre $O$, radius 3 cm and a sector $OAB$ of a circle centre $O$, radius 8 cm. The point $X$ lies on the line $OA$ and the point $Y$ lies on the line $OB$. The perimeter of the region $XABYX$ is 15.5 cm. Find

**(i)** the angle $AOB$ in radians, [3]

**(ii)** the ratio of the area of the sector $OXY$ to the area of the region $XABYX$ in the form $p : q$, where $p$ and $q$ are integers. [4]

**10** A music student needs to select 7 pieces of music from 6 classical pieces and 4 modern pieces. Find the number of different selections that she can make if

**(i)** there are no restrictions, [1]

**(ii)** there are to be only 2 modern pieces included, [2]

**(iii)** there are to be more classical pieces than modern pieces. [4]

www.xtrapapers.com
www.PapaCambridge.com



**11** A particle moves in a straight line such that its displacement, $x$ m, from a fixed point $O$ at time $t$ seconds is given by $x = 12\{\ln(2t + 3)\}$. Find

**(i)** the value of $t$ when the displacement of the particle from $O$ is 48 m,

**(ii)** the velocity of the particle when $t = 1$, [3]

**(iii)** the acceleration of the particle when $t = 1$. [3]

**12** Answer only **one** of the following two alternatives.

**EITHER**

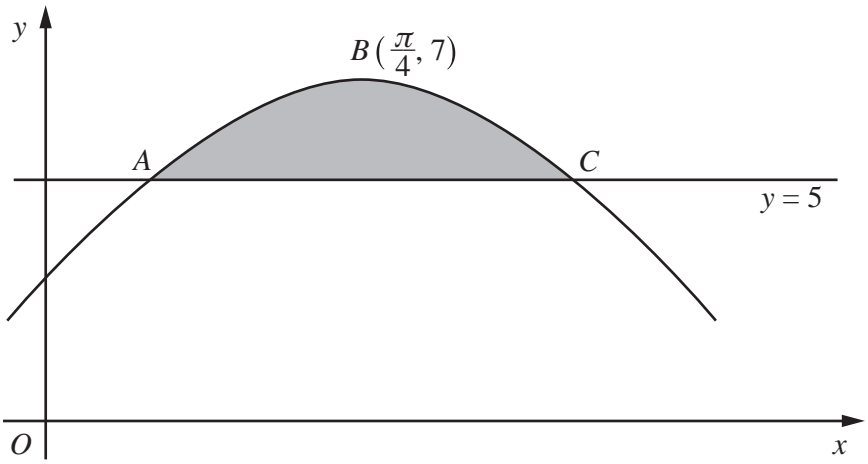


The diagram shows part of a curve for which $\frac{dy}{dx} = 8\cos 2x$. The curve passes through the point $B\left(\frac{\pi}{4}, 7\right)$. The line $y = 5$ meets the curve at the points $A$ and $C$.

**(i)** Show that the curve has equation $y = 3 + 4\sin 2x$. [3]

**(ii)** Find the $x$-coordinate of the point $A$ and of the point $C$. [4]

**(iii)** Find the area of the shaded region. [5]

**OR**

A curve is such that $\frac{dy}{dx} = 6e^{3x} - 12$. The curve passes through the point (0, 1).

**(i)** Find the equation of the curve. [4]

**(ii)** Find the coordinates of the stationary point of the curve. [3]

**(iii)** Determine the nature of the stationary point. [2]

**(iv)** Find the coordinates of the point where the tangent to the curve at the point (0, 1) meets the $x$-axis. [3]

www.xtrapapers.com

www.PapaCambridge.com



**BLANK PAGE**

www.xtrapapers.com

www.PapaCambridge.com



**BLANK PAGE**

Permission to reproduce items where third-party owned material protected by copyright is included has been sought and cleared where possible. Every reasonable effort has been made by the publisher (UCLES) to trace copyright holders, but if any items requiring clearance have unwittingly been included, the publisher will be pleased to make amends at the earliest possible opportunity.

University of Cambridge International Examinations is part of the Cambridge Assessment Group. Cambridge Assessment is the brand name of University of