www.xtrapapers.com
www.PapaCambridge.com

UNIVERSITY OF CAMBRIDGE INTERNATIONAL EXAMINATIONS
International General Certificate of Secondary Education

CANDIDATE NAME	

CENTRE NUMBER						CANDIDATE NUMBER				

1264537134

PHYSICS **0625/21**

Paper 2 Core **October/November 2011**

1 hour 15 minutes

Candidates answer on the Question Paper.

No Additional Materials are required.

READ THESE INSTRUCTIONS FIRST

Write your Centre number, candidate number and name on all the work you hand in.
Write in dark blue or black pen.
You may use a soft pencil for any diagrams, graphs or rough working.
Do not use staples, paper clips, highlighters, glue or correction fluid.
DO **NOT** WRITE IN ANY BARCODES.

Answer **all** questions.
You may lose marks if you do not show your working or if you do not use appropriate units.
Take the weight of 1 kg to be 10 N (i.e. acceleration of free fall = 10 m/s^2).

At the end of the examination, fasten all your work securely together.
The number of marks is given in brackets [ ] at the end of each question or part question.

This document consists of **15** printed pages and **1** blank page.

© UCLES 2011

www.xtrapapers.com
www.PapaCambridge.com

1

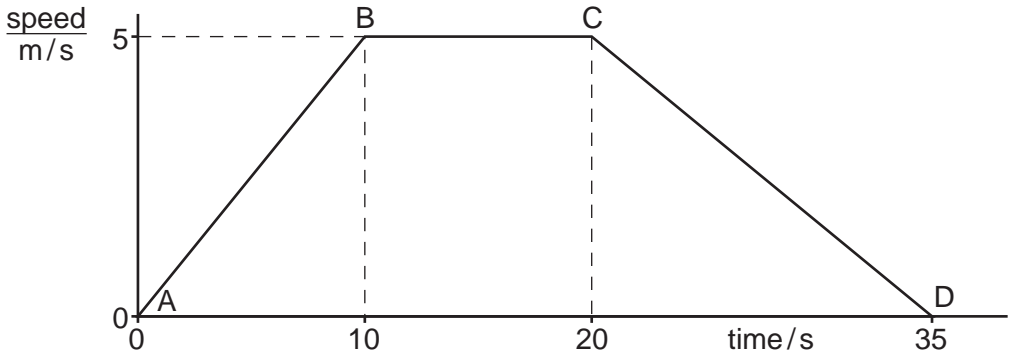

Fig. 1.1

Fig. 1.1 shows the speed-time graph of a moving object.

(a) Which part, or parts, of Fig. 1.1 indicate when the object is

(i) travelling at uniform speed, ...[1]

(ii) accelerating? .....[1]

(b) Calculate the distance travelled in the last 15 s.

distance = ... m [3]

[Total: 5]

www.xtrapapers.com
www.PapaCambridge.com

2

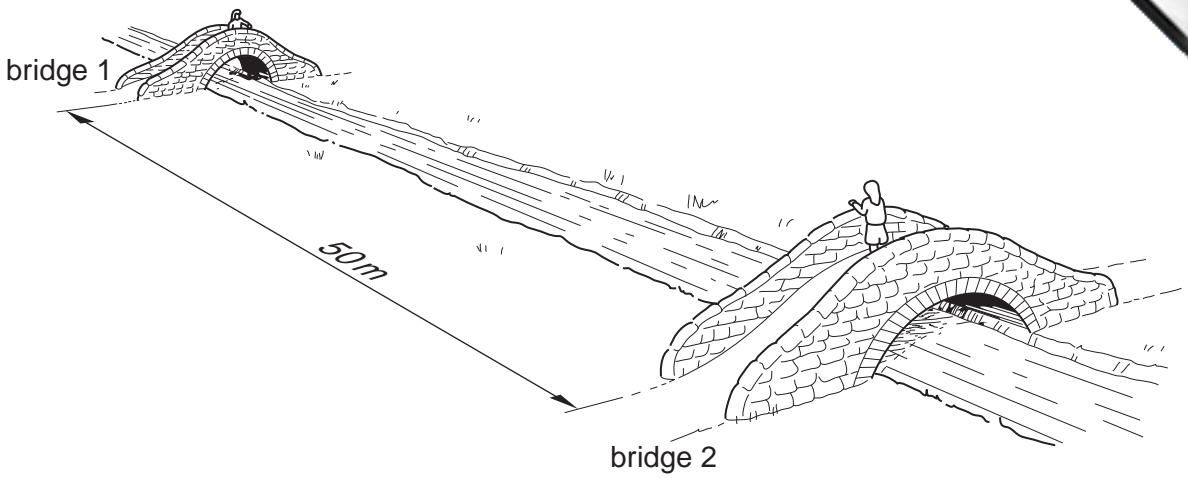

Fig. 2.1

Two girls attempt to measure the speed of the water in a river, as shown in Fig. 2.1.

(a) The distance between the two bridges is measured as 50 m.

Suggest an appropriate instrument that they might use to measure this distance.

.....[1]

(b) The girl on bridge 1 drops a piece of wood into the water. The girl on bridge 2 measures how long it takes for the piece of wood to reach bridge 2. It takes 400 s to travel between the two bridges.

(i) Name an appropriate instrument that could be used to measure this time.

.....[1]

(ii) Describe the procedure for measuring this time.

.....

.....

.....

.....

.....[3]

(iii) Calculate the speed of the water.

speed = ...[4]

[Total: 9]

www.xtrapapers.com
www.PapaCambridge.com

3

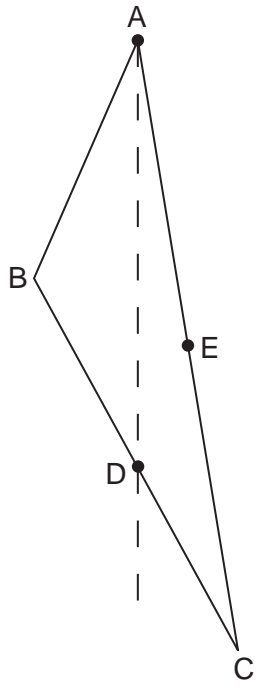

Fig. 3.1

(a) In a laboratory experiment to find the centre of mass of a triangular piece of card, it is suspended first from point A and then from point B, as shown in Figs. 3.1 and 3.2.

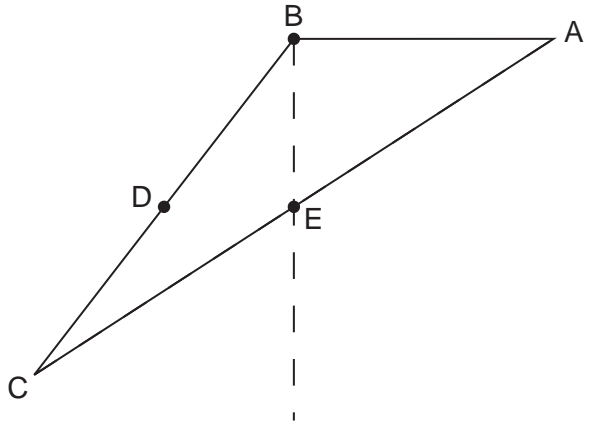

Fig. 3.2

When suspended from A, point D is found to be vertically below A.

When suspended from B, point E is vertically below B.

(i) What piece of apparatus might be used to determine the vertical lines through A and B?

.....[1]

(ii)

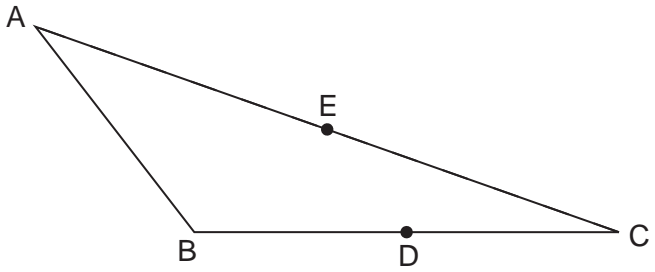

On Fig. 3.3 below, draw construction lines to find the position of the centre of mass of the triangular card. Label this point clearly with the letter G.

[3]

Fig. 3.3

www.xtrapapers.com
www.PapaCambridge.com

(b)

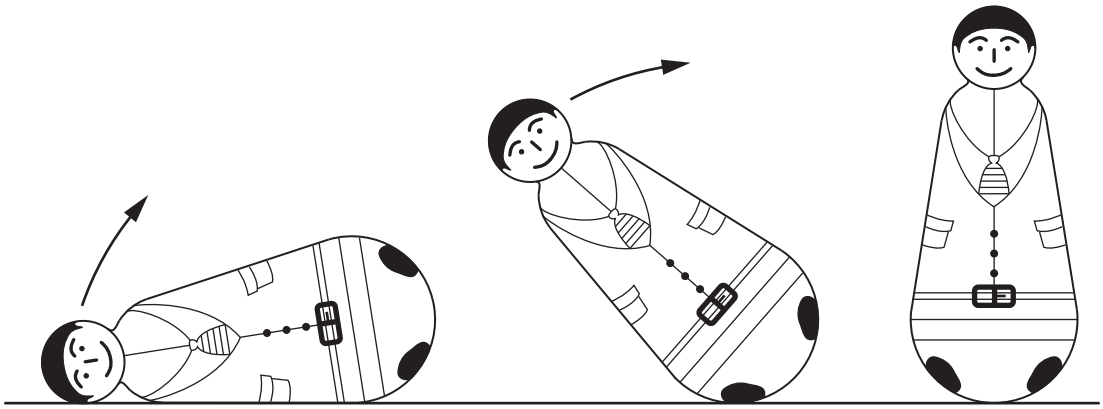

Fig. 3.4

Fig. 3.4 illustrates a toy that always returns to the upright position, whatever pos t in to start with.

On one of the three positions of the toy shown in Fig. 4.3, clearly mark X at a possible position for the centre of mass of the toy. [2]

[Total: 6]

www.xtrapapers.com
www.PapaCambridge.com

4

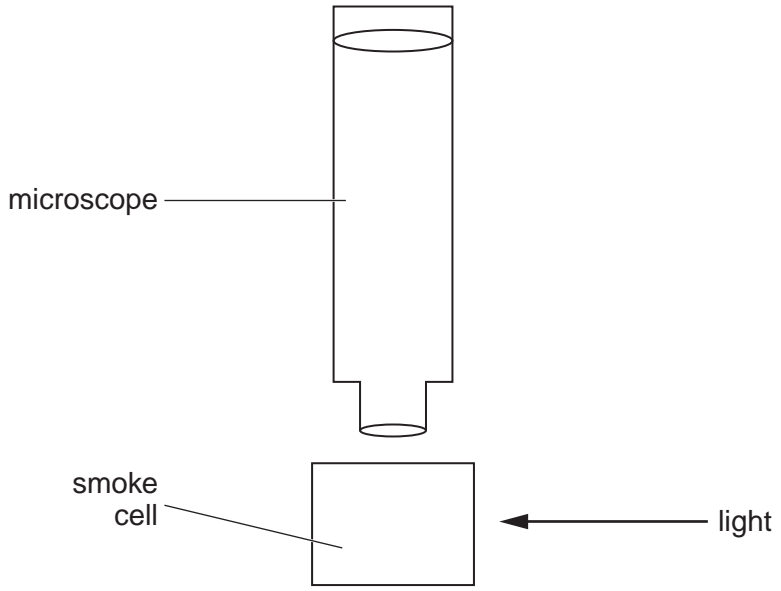

Fig. 4.1

In Fig. 4.1, the smoke cell consists of an illuminated glass box into which some smo[illegible] injected.

(a) Describe briefly what is **seen** when the contents of the smoke cell are viewed through the focused microscope.

.....

.....

.....

.....[3]

(b) State the name we normally give to what is seen.

.....[1]

(c) What deductions about the properties and behaviour of air molecules can be made from these observations?

.....

.....

.....

.....[3]

[Total: 7]

www.xtrapapers.com

www.PapaCambridge.com

5

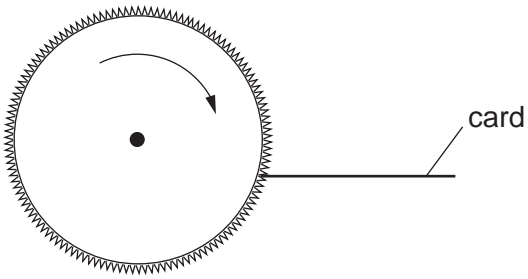

Fig. 5.1

A card is held against a rotating toothed wheel, as shown in Fig. 5.1.

The wheel has 150 teeth and rotates 3 times per second.

(a) Calculate the frequency of the sound produced.

frequency = ... Hz [2]

(b) State the approximate range of frequencies that can be heard by a healthy human ear.

lowest frequency = ... Hz

highest frequency = ... Hz [1]

(c) The speed of rotation of the wheel is increased.

What happens, if anything, to the pitch of the sound that is heard?

.....[1]

[Total: 4]

www.xtrapapers.com

www.PapaCambridge.com

6 The list below contains the names of the various regions of the electromagnetic spectr are in the wrong order and an extra, non-electromagnetic type of wave motion has been

infra-red radiation

X-rays

gamma rays

visible light

radio waves

ultrasound waves

ultra-violet radiation

(a) Which one of these is not electromagnetic?

.....[1]

(b) **(i)** In the boxes below, list the various regions of the electromagnetic spectrum in order of wavelength. The first and last boxes have been filled in for you.

radio waves
gamma rays

[2]

(ii) Which of these has the longest wavelength?

.....[1]

(iii) Which of these produces a significant heating effect?

.....[1]

(iv) Which of these may be used to obtain a picture of a broken bone inside the body?

.....[1]

[Total: 6]

www.xtrapapers.com
www.PapaCambridge.com

7

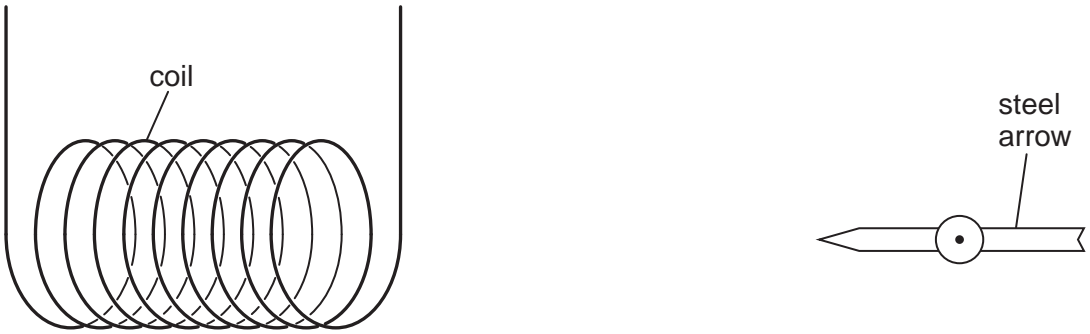

Fig. 7.1

The pivoted steel arrow from a small compass has become demagnetised.

The coil shown in Fig. 7.1 is to be used to magnetise it again.

(a) Describe carefully

(i) how the coil is used to magnetise the steel arrow,

.....

.....

.....

.....

.....[3]

(ii) how the polarity of the magnetised needle may be checked.

.....

.....

.....

.....[1]

(b) On Fig. 7.1, draw the magnetic field pattern of the magnetised needle. [2]

[Total: 6]

www.xtrapapers.com
www.PapaCambridge.com

8

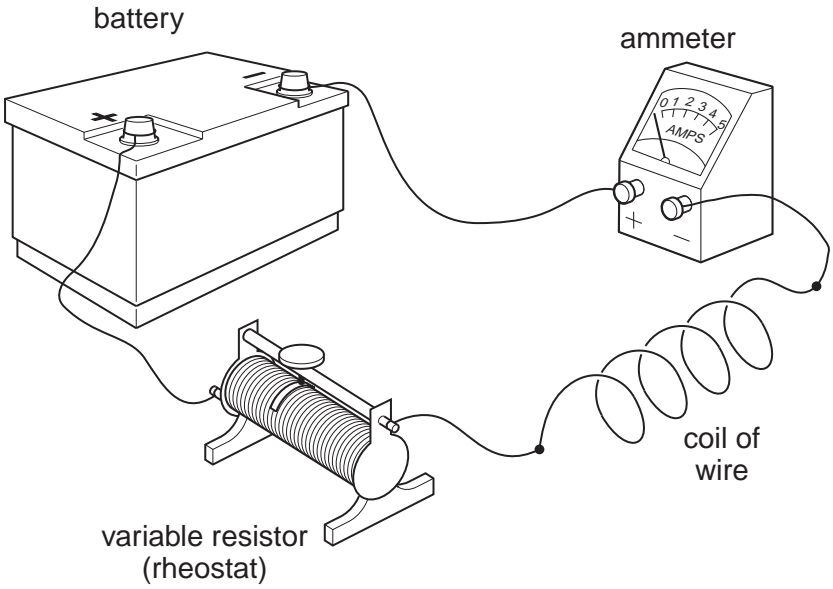

Fig. 8.1

A student learning about electric circuits connects up the circuit shown in Fig. 8.1.

(a) The student has already made one mistake with his connections.

What is his mistake?

.....[1]

(b) In the space below, draw the circuit diagram of the arrangement shown in Fig. 8.1, using standard symbols. [2]

(c) The student now connects a voltmeter to the circuit, so that readings can be taken to find the resistance of the coil of wire. **On your circuit diagram**, draw the voltmeter, connected to measure the potential difference across the coil. [1]

www.xtrapapers.com
www.PapaCambridge.com

(d)

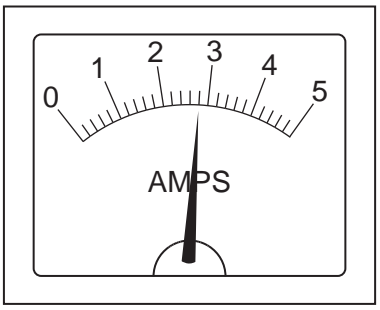

Fig. 8.2

Having obtained a correctly-working circuit, the readings on the two meters for o f the variable resistor are as shown in Figs. 8.2 and 8.3.

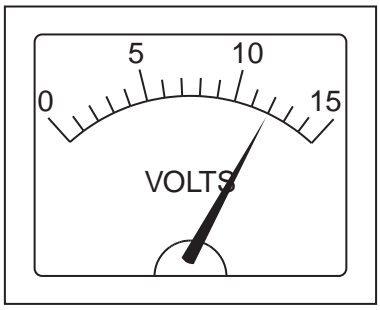

Fig. 8.3

(i) Record these two readings.

ammeter reading = ... A

voltmeter reading = ... V [1]

(ii) The slider on the variable resistor (see Fig. 8.1) is moved a small distance to the left, reducing its resistance.

State what happens to the readings on the two meters.

ammeter reading .....

voltmeter reading .....[2]

(iii) The slider is adjusted so that the total resistance in the circuit is double that which gave the readings in Figs. 8.2 and 8.3.

Calculate the new values of the readings on the meters.

ammeter reading = ... A

voltmeter reading = ... V [2]

[Total: 9]

www.xtrapapers.com
www.PapaCambridge.com

9

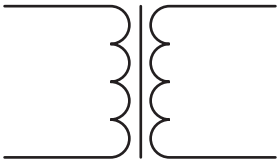

Fig. 9.1

(a) The circuit symbol shown in Fig. 9.1 represents a device often used in electrical

State the name of this device.

.....[1]

(b)

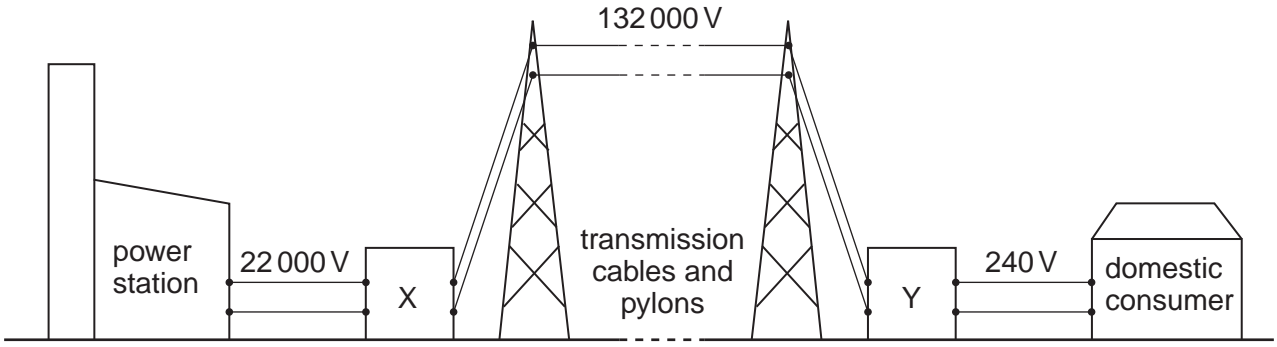

Fig. 9.2

Fig. 9.2 shows, in simplified form, the essential parts of a grid system for distributing electrical energy from a power station to domestic consumers. The device in part **(a)** is used both at X and at Y.

(i) Using information from Fig. 9.2, deduce the ratio $\frac{\text{secondary turns}}{\text{primary turns}}$ necessary at X and at Y.

turns ratio at X = ...

turns ratio at Y = ...[3]

(ii) State two reasons why power transmission is cheaper if the voltage across the cables is very high.

1. .....

.....

2. .....

.....[2]

www.xtrapapers.com
www.PapaCambridge.com

10 **(a)** Complete the following statement about an electric field.

An electric field is a region in which .....

experiences a ..... [2]

(b)

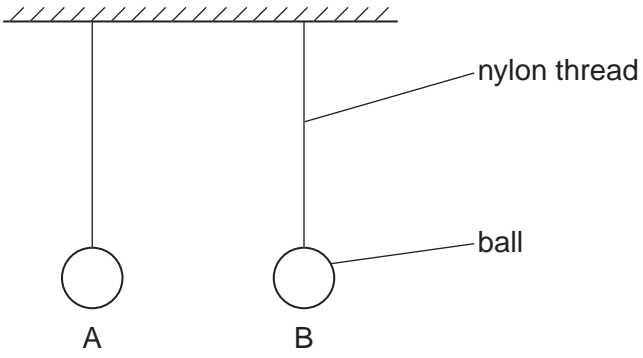

Fig. 10.1

Fig. 10.1 shows two identical light uncharged balls suspended on thin nylon threads.

Ball A is given a positive charge and ball B is given a negative charge.

In the space below, draw a diagram showing the positions that the balls and threads will take, now that the balls are charged.

[2]

(c) On ball B in your diagram, use labelled arrows to show the directions of

(i) the electrostatic force on the ball (label it E),

(ii) the weight of the ball (label it W),

(iii) the tension force of the thread on the ball (label it T). [2]

(d) Ball B is in equilibrium. State the value of the resultant of forces E, W and T.

resultant = ...[1]

[Total: 7]

www.xtrapapers.com
www.PapaCambridge.com

11

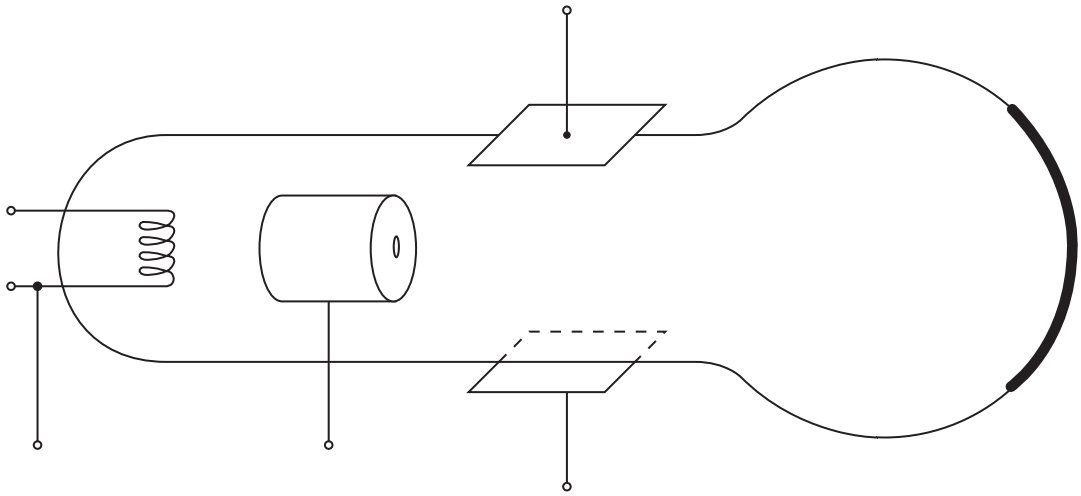

Fig. 11.1

Fig. 11.1 shows a tube that can be used to produce cathode rays. Metal plates above and below the tube have zero potential difference between them.

(a) On Fig. 11.1, clearly label

(i) the filament cathode (label it C),

(ii) the anode (label it A). [2]

(b) On Fig. 11.1, draw

(i) a battery (label it B), connected to cause thermionic emission of electrons,

(ii) a 1000 V power supply (label it P), connected to cause a beam of cathode rays along the tube,

(iii) the path of the beam of cathode rays along the tube.

[3]

(c) What is seen when the beam of cathode rays hits the screen?

.....

.....[1]

(d) A high potential difference is now connected between the two metal plates, so that the lower plate is positive and the upper plate is negative.

What change is seen on the screen?

.....

.....[1]

[Total: 7]

www.xtrapapers.com
www.PapaCambridge.com

12

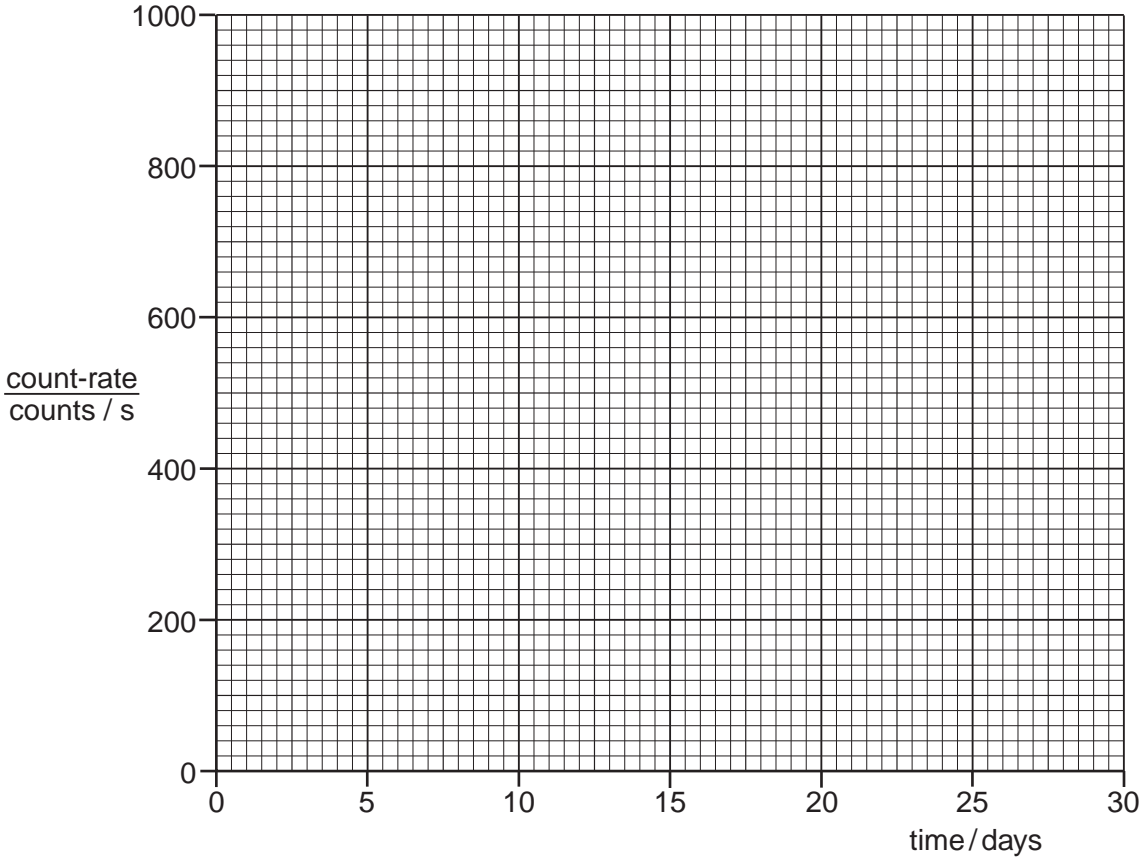

Fig. 12.1

The count-rate from a sample of radioactive material is investigated by a team of s laboratory.

(a) With the radioactive sample in place, the count-rate from the sample is determined e 7 days, with the results shown below. The background count-rate has already been subtracte

time / days	0	7	14	21	28
count-rate / counts / s	1000	550	300	160	90

On Fig. 12.1, plot a graph of count-rate from the sample against time. [3]

(b) **(i)** From your graph, find the time at which the count-rate is

1. 800 counts / s, ... days

2. 200 counts / s. ..... days [2]

(ii) From the figures in **(b)(i)**, find the value of the half-life of the substance.

half-life = ... days [3]

www.xtrapapers.com

www.PapaCambridge.com

BLANK PAGE

Permission to reproduce items where third-party owned material protected by copyright is included has been sought and cleared where possible. Every reasonable effort has been made by the publisher (UCLES) to trace copyright holders, but if any items requiring clearance have unwittingly been included, the publisher will be pleased to make amends at the earliest possible opportunity.

University of Cambridge International Examinations is part of the Cambridge Assessment Group. Cambridge Assessment is the brand name of University of