www.xtrapapers.com
www.PapaCambridge.com

UNIVERSITY OF CAMBRIDGE INTERNATIONAL EXAMINATIONS
International General Certificate of Secondary Education

**COMBINED SCIENCE** **0653/01**

Paper 1 Multiple Choice

October/November 2006

**45 minutes**

Additional Materials: Multiple Choice Answer Sheet
Soft clean eraser
Soft pencil (type B or HB is recommended)

**READ THESE INSTRUCTIONS FIRST**

Write in soft pencil.
Do not use staples, paper clips, highlighters, glue or correction fluid.
Write your name, Centre number and candidate number on the Answer Sheet in the spaces provided unless this has been done for you.

There are **forty** questions on this paper. Answer **all** questions. For each question there are four possible answers **A**, **B**, **C** and **D**.
Choose the **one** you consider correct and record your choice in **soft pencil** on the separate Answer Sheet.

**Read the instructions on the Answer Sheet very carefully.**

Each correct answer will score one mark. A mark will not be deducted for a wrong answer.
Any rough working should be done in this booklet.
A copy of the Periodic Table is printed on page 16.

This document consists of **16** printed pages.


© UCLES 2006

www.xtrapapers.com
www.PapaCambridge.com



1 Living and dead plant cells are placed in a dilute solution of red dye. After a few minutes are observed using a microscope. Only the dead cells are stained red.

Which part of the living cells stops the uptake of the red dye?

**A** cell membrane

**B** cell wall

**C** cytoplasm

**D** nucleus

2 Which type of chemical is the enzyme catalase?

**A** fat

**B** protein

**C** starch

**D** sugar

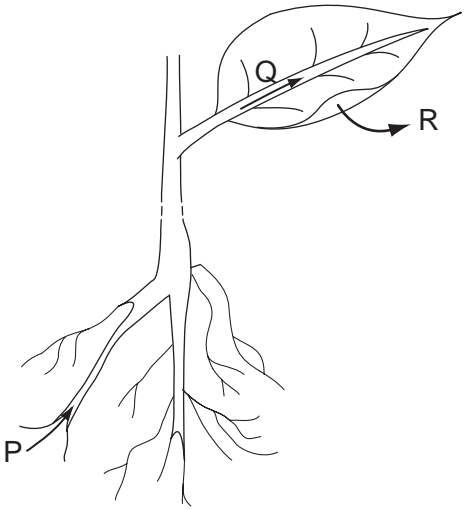

3 The diagram shows the pathway taken by water as it passes through a plant.

In which state is the water at positions P, Q and R?

| | P | Q | R |
|---|---|---|---|
| **A** | liquid | liquid | liquid |
| **B** | liquid | liquid | vapour |
| **C** | liquid | vapour | vapour |
| **D** | vapour | vapour | vapour |

www.xtrapapers.com
www.PapaCambridge.com



**4** Four foods are each tested separately with Benedict's, biuret and iodine solutions.

Which food contains starch and reducing sugar?

| food | Benedict's test | biuret test | iodine test |
|---|---|---|---|
| **A** | ✓ | ✓ | ✗ |
| **B** | ✓ | ✗ | ✓ |
| **C** | ✗ | ✗ | ✓ |
| **D** | ✗ | ✓ | ✗ |

key
✓ = positive result
✗ = negative result

**5**

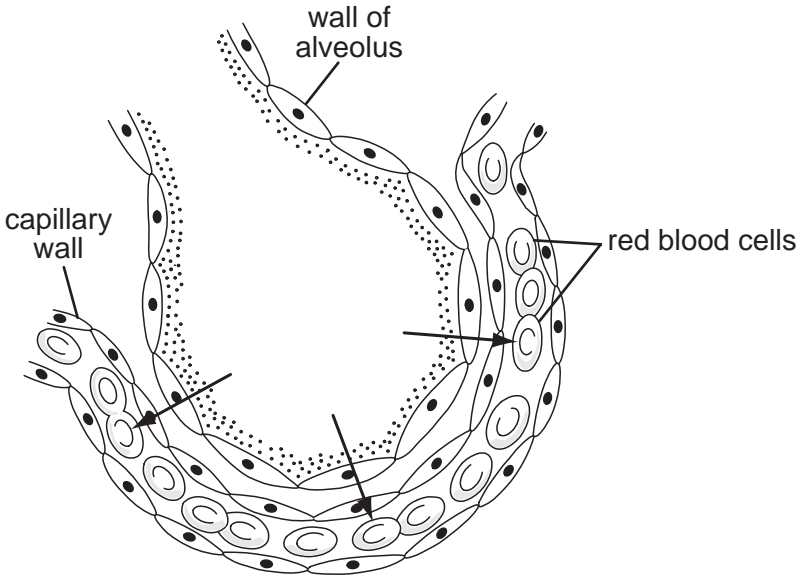

The diagram shows an alveolus and one of its capillaries.

What moves in the direction shown by the arrows?

**A** carbon dioxide

**B** hydrogen

**C** oxygen

**D** water

www.xtrapapers.com
www.PapaCambridge.com



**6**

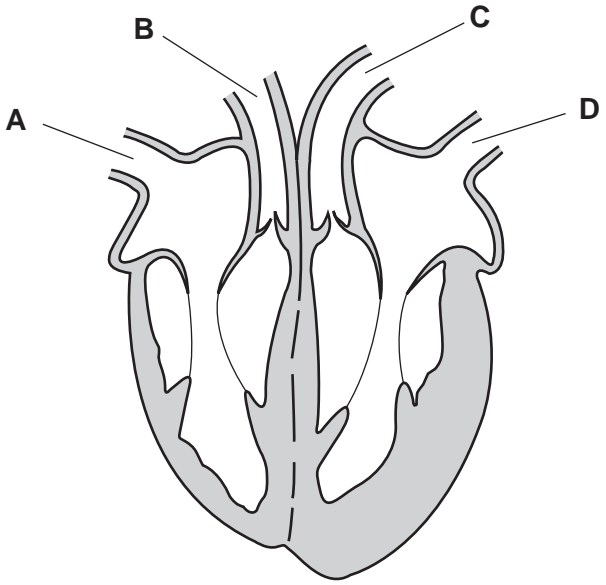

The diagram shows a section through the human heart.

Which vessel is a vein containing oxygenated blood?

**7**

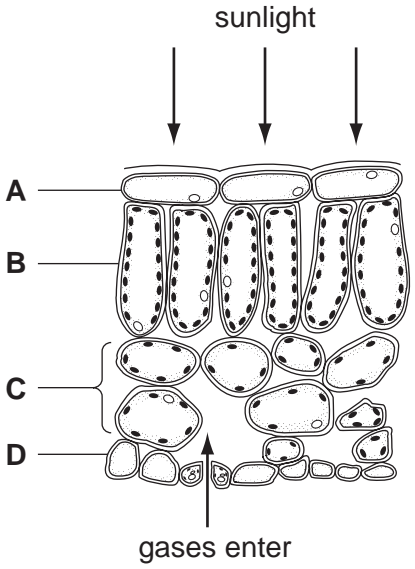

The diagram shows some cells in a leaf of a green plant.

In which layer of cells does most photosynthesis occur?

www.xtrapapers.com

www.PapaCambridge.com



**8** In a healthy person, which shows the correct relationship between blood sugar level, insulin level in the blood, and liver activity?

| | blood sugar level | insulin level | liver activity |
|---|---|---|---|
| **A** | high | high | removes glucose from the blood |
| **B** | high | low | releases glucose into the blood |
| **C** | low | high | releases glucose into the blood |
| **D** | low | low | removes glucose from the blood |

**9** A variety of potato plant produces red tubers ('potatoes') that grow into new potato plants which then produce red 'potatoes' the following year.

Why is this?

**A** Asexual reproduction produces identical potato plants.

**B** Asexual reproduction results in different coloured 'potatoes'.

**C** Sexual reproduction requires the potato plant to produce flowers.

**D** Sexual reproduction produces only red coloured 'potatoes'.

**10** After it has been fertilised, which part of a flower develops into a seed?

**A** egg

**B** ovary

**C** ovule

**D** pollen

**11** Which pairs of human features are inherited and **not** affected by the environment?

**A** blood group and body mass

**B** blood group and sex

**C** hair colour and height

**D** sex and body mass

www.xtrapapers.com
www.PapaCambridge.com



**12**

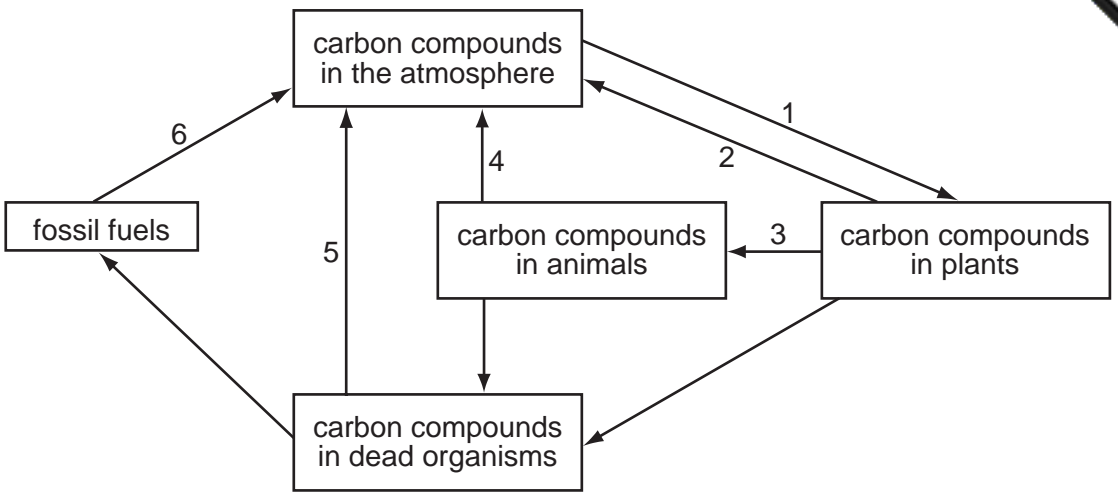

The diagram shows the carbon cycle.

Which of the numbered processes represent respiration and photosynthesis?

| | respiration | photosynthesis |
|---|---|---|
| **A** | 3 | 1 |
| **B** | 4 | 1 |
| **C** | 5 | 2 |
| **D** | 6 | 3 |

**13** Which statement describes species diversity?

**A** the number of different types of habitat in which species are found

**B** the total number of habitats in which a species is found

**C** the number of species in a community

**D** the number of variations within a species

**14** Which substance is an element?

**A** air

**B** brass

**C** iron

**D** water

**15** Atoms of four different elements are shown.

Which atom contains six neutrons?

**A** $^{4}_{2}He$ **B** $^{6}_{3}Li$ **C** $^{11}_{5}B$ **D** $^{14}_{6}C$

www.xtrapapers.com
www.PapaCambridge.com



**16** Which substance is an ionic compound?

| | melting point | electrical conductivity when melted |
|---|---|---|
| **A** | high | high |
| **B** | high | low |
| **C** | low | high |
| **D** | low | low |

**17** Which property of an element **cannot** be predicted from its position in the Periodic Table?

**A** the charge on its ion

**B** the melting point of the element

**C** the metallic / non-metallic character of the element

**D** the number of protons in its nucleus

**18** The diagram shows some elements in Groups III, IV and V of the Periodic Table.

| III | IV | V |
|---|---|---|
| A*l* | Si | P |
| Ga | Ge | As |
| In | Sn | Sb |
| T*l* | Pb | Bi |

Which two elements would be expected to form an oxide of the type $XO_2$?

| | In and Sn | Sn and Pb |
|---|---|---|
| **A** | ✓ | ✓ |
| **B** | ✓ | ✗ |
| **C** | ✗ | ✓ |
| **D** | ✗ | ✗ |

**19** Which element, present in fossil fuels, is responsible for causing ‘acid rain’?

**A** carbon

**B** hydrogen

**C** oxygen

**D** sulphur

www.xtrapapers.com
www.PapaCambridge.com



**20**

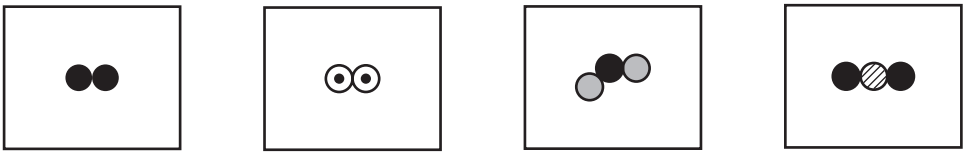

The diagrams show some molecules of substances present in air. Different circles represent atoms of different elements.

Which elements could be shown as ⊙ and ●?

| | ⊙ = nitrogen | ● = oxygen |
|---|---|---|
| **A** | ✓ | ✓ |
| **B** | ✓ | ✗ |
| **C** | ✗ | ✓ |
| **D** | ✗ | ✗ |

**21** Three metals are listed.

copper

magnesium

zinc

Which of these metals react with dilute sulphuric acid?

**A** copper and magnesium only

**B** copper and zinc only

**C** magnesium and zinc only

**D** copper, magnesium and zinc

www.xtrapapers.com
www.PapaCambridge.com



**22**

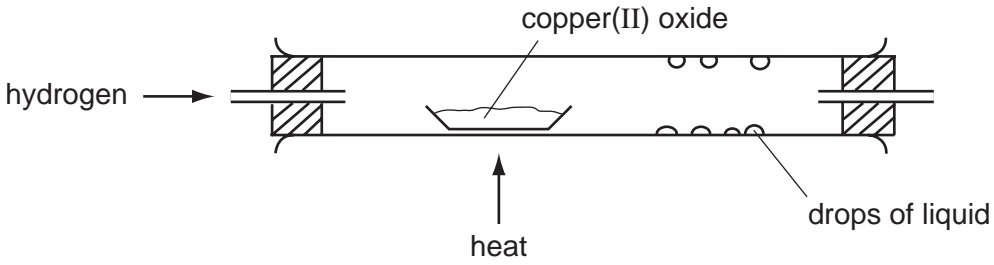

Hydrogen is passed over heated copper(II) oxide as shown.

The copper(II) oxide is reduced.

Which other statement also describes a change that occurs during the reaction?

**A** Copper is distilled.

**B** Copper(II) oxide is thermally decomposed.

**C** Hydrogen is condensed.

**D** Hydrogen is oxidised.

**23** Sodium chloride is an ionic salt that is used industrially as an electrolyte.

Under which conditions does sodium chloride behave as an electrolyte?

| | solid | molten | in aqueous solution |
|---|---|---|---|
| **A** | no | no | yes |
| **B** | no | yes | yes |
| **C** | yes | no | no |
| **D** | yes | yes | no |

www.xtrapapers.com
www.PapaCambridge.com



**24**

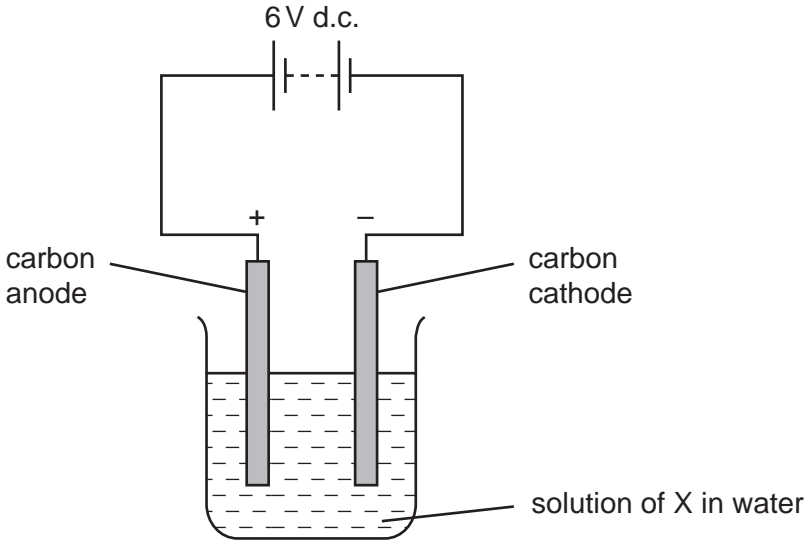

A substance, X, is dissolved in water and electrolysed as shown.

A yellow-green gas is given off at the anode and the cathode becomes brown.

What is X?

**A** copper(II) chloride

**B** lead(II) bromide

**C** sodium bromide

**D** sodium chloride

**25** Which fuel burns to form only one product?

**A** coal

**B** hydrogen

**C** methane

**D** petrol

**26** Why is water often used to extinguish fires?

**A** Water is a compound.

**B** Water is neutral.

**C** Water reacts with most fuels.

**D** Water removes heat from the fire.

www.xtrapapers.com
www.PapaCambridge.com



**27** Some man-made plastics are made from small molecules which join together by cova

What is the main source of these small molecules and what is the structure of the plastics?

| | *source of small molecules* | *structure* |
|---|---|---|
| **A** | coal | 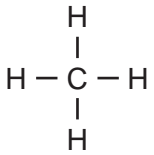 |
| **B** | coal | 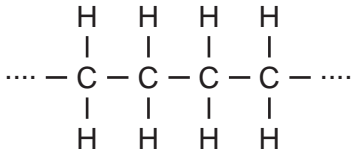 |
| **C** | oil | 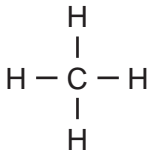 |
| **D** | oil | 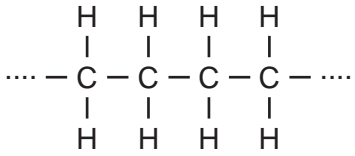 |

**28**

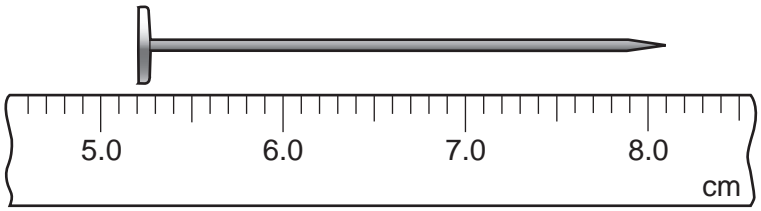

A ruler is used to measure the length of a nail.

What is the length of the nail?

**A** 1.3 cm **B** 2.9 cm **C** 5.2 cm **D** 8.1 cm

**29** A newton is a unit of force.

Which quantity is measured in newtons?

**A** acceleration

**B** density

**C** mass

**D** weight

www.xtrapapers.com
www.PapaCambridge.com



**30**

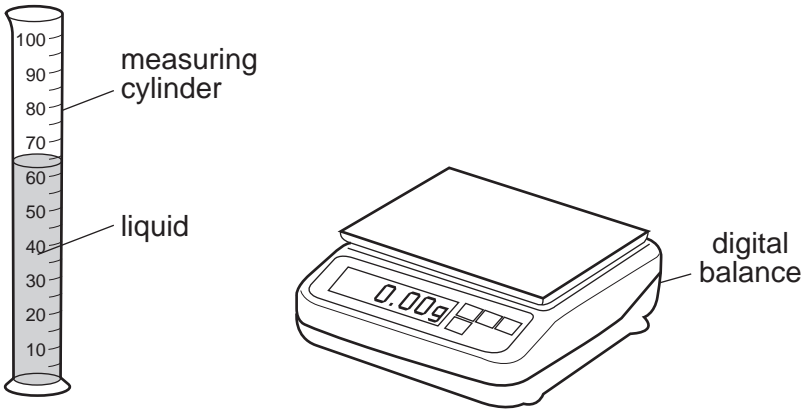

A student pours liquid into a measuring cylinder.

The student records the volume of the liquid from the scale on the measuring cylinder. He then puts the measuring cylinder containing the liquid on a balance and records the mass.

What else needs to be measured before the density of the liquid can be calculated?

**A** the depth of the liquid in the measuring cylinder

**B** the mass of the empty measuring cylinder

**C** the temperature of the liquid in the measuring cylinder

**D** the volume of the empty measuring cylinder

**31** Which source of energy uses the production of steam to generate electricity?

**A** hydroelectric

**B** nuclear

**C** tides

**D** waves

www.xtrapapers.com
www.PapaCambridge.com



**32**

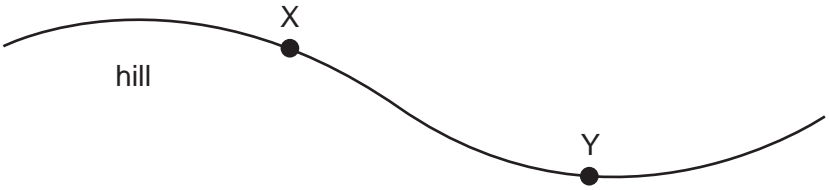

A cyclist travels down a hill from rest at point X without pedalling.

The cyclist applies his brakes and the cycle stops at point Y.

Which energy changes have taken place between X and Y?

**A** kinetic → heat → potential

**B** kinetic → potential → heat

**C** potential → heat → kinetic

**D** potential → kinetic → heat

**33** Which line in the table is correct about conduction and convection?

| | conduction | convection |
|---|---|---|
| **A** | can happen in a solid | can happen in a solid |
| **B** | can happen in a solid | only happens in fluids |
| **C** | only happens in fluids | can happen in a solid |
| **D** | only happens in fluids | only happens in fluids |

**34** A parallel beam of light falls on a converging lens.

Which diagram shows what happens to the beam of light?

**A**

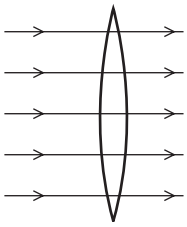

**B**

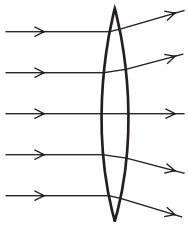

**C**

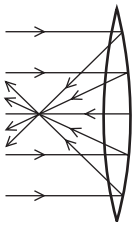

**D**

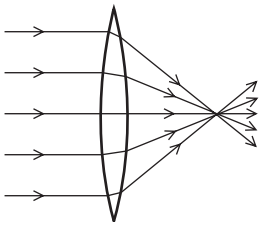

www.xtrapapers.com
www.PapaCambridge.com



**35**

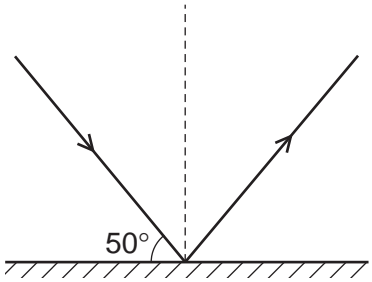

The diagram shows a ray of light striking a plane mirror.

What is the angle of reflection?

**A** 40 °  **B** 50 °  **C** 80 °  **D** 130 °

**36** When electricity is transmitted over long distances energy is wasted.

How can the wasted energy be kept as small as possible?

**A** Keep the current in the transmission lines as large as possible.

**B** Keep the power supplied to the transmission lines as large as possible.

**C** Keep the resistance of the transmission lines as large as possible.

**D** Keep the voltage supplied to the transmission lines as large as possible.

**37**

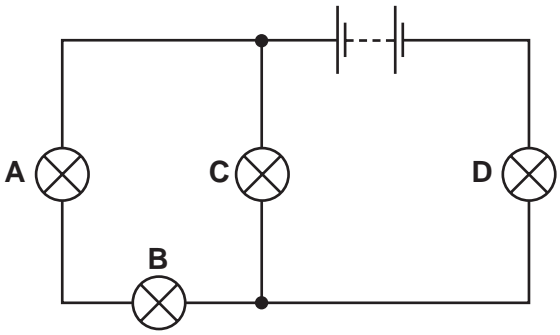

In the circuit below, one of the lamps breaks, causing all the other lamps to go out.

Which lamp breaks?

**38** An electric heater is connected to the mains using insulated copper wires. The wires become very warm.

What can be done to prevent so much heat being produced in the connecting wires?

**A** Use thicker copper wires.

**B** Use thinner copper wires.

**C** Use thicker insulation.

**D** Use thinner insulation.

www.xtrapapers.com
www.PapaCambridge.com



**39**

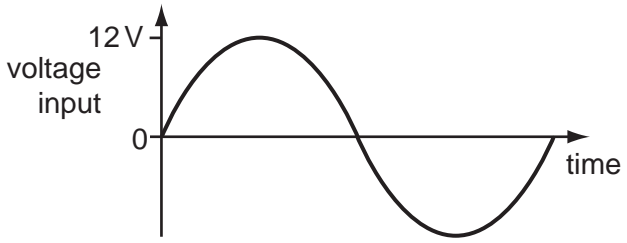

The graph shows the voltage input to a step-down transformer.

Which diagram shows the voltage output from the transformer?

**A**

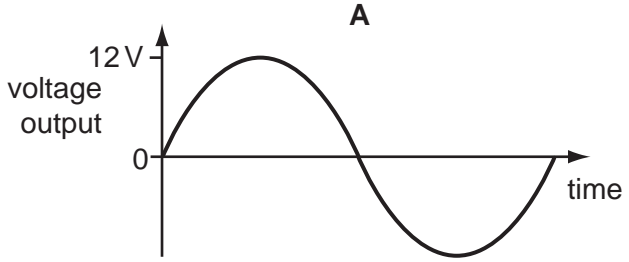


**B**

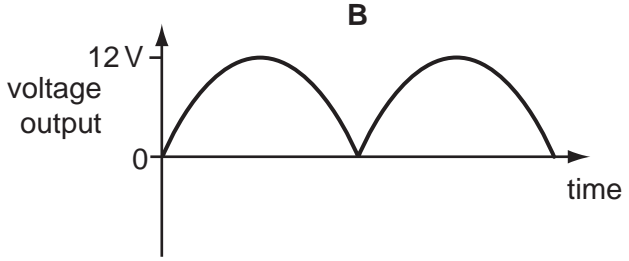


**C**

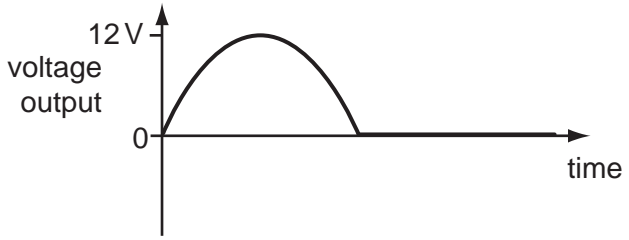


**D**

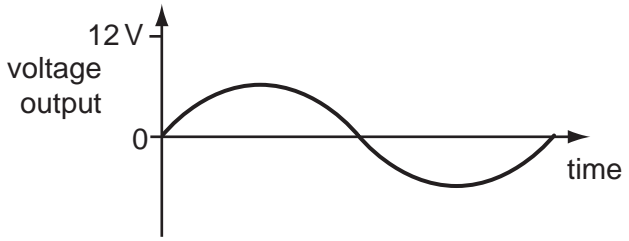


**40** Which line in the table describes the nature of an alpha-particle and of a gamma-ray?

| | alpha-particle | gamma-ray |
|---|---|---|
| **A** | helium nucleus | electromagnetic radiation |
| **B** | helium nucleus | electron |
| **C** | proton | electromagnetic radiation |
| **D** | proton | electron |

Permission to reproduce items where third-party owned material protected by copyright is included has been sought and cleared where possible. Every reasonable effort has been made by the publisher (UCLES) to trace copyright holders, but if any items requiring clearance have unwittingly been included, the publisher will be pleased to make amends at the earliest possible opportunity.

# DATA SHEET
## The Periodic Table of the Elements

| Group I | Group II | | | | | | | | | | | Group III | Group IV | Group V | Group VI | Group VII | Group 0 |
|---|---|---|---|---|---|---|---|---|---|---|---|---|---|---|---|---|---|
| | | | | | | | 1 **H** Hydrogen 1 | | | | | | | | | | 4 **He** Helium 2 |
| 7 **Li** Lithium 3 | 9 **Be** Beryllium 4 | | | | | | | | | | | 11 **B** Boron 5 | 12 **C** Carbon 6 | 14 **N** Nitrogen 7 | 16 **O** Oxygen 8 | 19 **F** Fluorine 9 | 20 **Ne** Neon 10 |
| 23 **Na** Sodium 11 | 24 **Mg** Magnesium 12 | | | | | | | | | | | 27 **Al** Aluminium 13 | 28 **Si** Silicon 14 | 31 **P** Phosphorus 15 | 32 **S** Sulphur 16 | 35.5 **Cl** Chlorine 17 | 40 **Ar** Argon 18 |
| 39 **K** Potassium 19 | 40 **Ca** Calcium 20 | 45 **Sc** Scandium 21 | 48 **Ti** Titanium 22 | 51 **V** Vanadium 23 | 52 **Cr** Chromium 24 | 55 **Mn** Manganese 25 | 56 **Fe** Iron 26 | 59 **Co** Cobalt 27 | 59 **Ni** Nickel 28 | 64 **Cu** Copper 29 | 65 **Zn** Zinc 30 | 70 **Ga** Gallium 31 | 73 **Ge** Germanium 32 | 75 **As** Arsenic 33 | 79 **Se** Selenium 34 | 80 **Br** Bromine 35 | 84 **Kr** Krypton 36 |
| 85 **Rb** Rubidium 37 | 88 **Sr** Strontium 38 | 89 **Y** Yttrium 39 | 91 **Zr** Zirconium 40 | 93 **Nb** Niobium 41 | 96 **Mo** Molybdenum 42 | **Tc** Technetium 43 | 101 **Ru** Ruthenium 44 | 103 **Rh** Rhodium 45 | 106 **Pd** Palladium 46 | 108 **Ag** Silver 47 | 112 **Cd** Cadmium 48 | 115 **In** Indium 49 | 119 **Sn** Tin 50 | 122 **Sb** Antimony 51 | 128 **Te** Tellurium 52 | 127 **I** Iodine 53 | 131 **Xe** Xenon 54 |
| 133 **Cs** Caesium 55 | 137 **Ba** Barium 56 | 139 **La** Lanthanum 57 * | 178 **Hf** Hafnium 72 | 181 **Ta** Tantalum 73 | 184 **W** Tungsten 74 | 186 **Re** Rhenium 75 | 190 **Os** Osmium 76 | 192 **Ir** Iridium 77 | 195 **Pt** Platinum 78 | 197 **Au** Gold 79 | 201 **Hg** Mercury 80 | 204 **Tl** Thallium 81 | 207 **Pb** Lead 82 | 209 **Bi** Bismuth 83 | **Po** Polonium 84 | **At** Astatine 85 | **Rn** Radon 86 |
| **Fr** Francium 87 | 226 **Ra** Radium 88 | 227 **Ac** Actinium 89 † | | | | | | | | | | | | | | | |

| | | | | | | | | | | | | | |
|---|---|---|---|---|---|---|---|---|---|---|---|---|---|
| 140 **Ce** Cerium 58 | 141 **Pr** Praseodymium 59 | 144 **Nd** Neodymium 60 | **Pm** Promethium 61 | 150 **Sm** Samarium 62 | 152 **Eu** Europium 63 | 157 **Gd** Gadolinium 64 | 159 **Tb** Terbium 65 | 162 **Dy** Dysprosium 66 | 165 **Ho** Holmium 67 | 167 **Er** Erbium 68 | 169 **Tm** Thulium 69 | 173 **Yb** Ytterbium 70 | 175 **Lu** Lutetium 71 |
| 232 **Th** Thorium 90 | **Pa** Protactinium 91 | 238 **U** Uranium 92 | **Np** Neptunium 93 | **Pu** Plutonium 94 | **Am** Americium 95 | **Cm** Curium 96 | **Bk** Berkelium 97 | **Cf** Californium 98 | **Es** Einsteinium 99 | **Fm** Fermium 100 | **Md** Mendelevium 101 | **No** Nobelium 102 | **Lr** Lawrencium 103 |

*58-71 Lanthanoid series
†90-103 Actinoid series

Key

| a | |
|---|---|
| **X** | a = relative atomic mass |
| b | **X** = atomic symbol |
| | b = proton (atomic) number |

The volume of one mole of any gas is 24 $dm^3$ at room temperature and pressure (r.t.p.).

www.xtrapapers.com
www.PapaCambridge.com