www.xtrapapers.com
www.PapaCambridge.com

UNIVERSITY OF CAMBRIDGE INTERNATIONAL EXAMINATIONS
International General Certificate of Secondary Education

CANDIDATE NAME

CENTRE NUMBER

CANDIDATE NUMBER

5827600 62

COMBINED SCIENCE **0653/32**

Paper 3 (Extended) **October/November 2011**

1 hour 15 minutes

Candidates answer on the Question Paper.

No Additional Materials are required.

READ THESE INSTRUCTIONS FIRST

Write your Centre number, candidate number and name on all the work you hand in.
Write in dark blue or black pen.
You may use a soft pencil for any diagrams, graphs, tables or rough working.
Do not use staples, paper clips, highlighters, glue or correction fluid.
DO **NOT** WRITE IN ANY BARCODES.

Answer **all** questions.
A copy of the Periodic Table is printed on page 24.

At the end of the examination, fasten all your work securely together.
The number of marks is given in brackets [ ] at the end of each question or part question.

For Examiner's Use	
1	
2	
3	
4	
5	
6	
7	
8	
9	
Total	

This document consists of **22** printed pages and **2** blank pages.

© UCLES 2011

www.xtrapapers.com

www.PapaCambridge.com

For Examiner's

1 Coral reefs are found in shallow seawater. Limestone is a common type of rock found Earth's crust. Both coral reefs and limestone are made mainly of the ionic compo calcium carbonate.

(a)

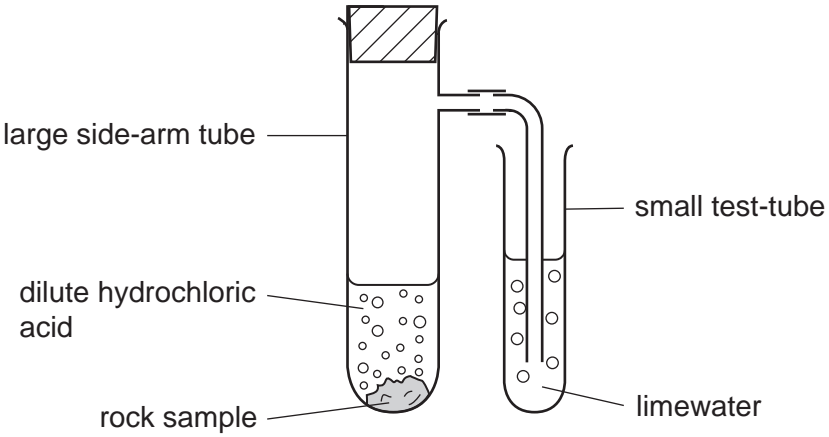

Fig. 1.1

A student uses the apparatus shown in Fig. 1.1 to test a rock sample to discover whether or not it is limestone.

The student observed that a gas was given off and that the limewater in the small test-tube became cloudy.

(i) Name the gas that was given off. ..... [1]

(ii) Explain whether or not the student gained enough evidence from the result of his test to show that the rock sample is made of limestone.

.....

.....

..... [2]

(b) In recent years, the amount of carbon dioxide in the atmosphere has increased. This has contributed to a decrease in the average pH of seawater.

During this period, many coral reefs have become weakened and damaged.

(i) Explain why increased levels of carbon dioxide in the atmosphere could cause the average pH of the sea to decrease.

.....

.....

..... [2]

www.xtrapapers.com

www.PapaCambridge.com

For
iner's

(ii) Suggest why a decrease in the average pH of seawater could damage coral

.....

..... [1]

www.xtrapapers.com
www.PapaCambridge.com

For
iner's

2 Most cells obtain energy from carbohydrates and other nutrients by aerobic respiratio

(a) Write the word equation for aerobic respiration.

..... [2]

(b) Describe how oxygen is transported from the lungs to a cell in a human muscle.

.....

.....

..... [2]

(c)

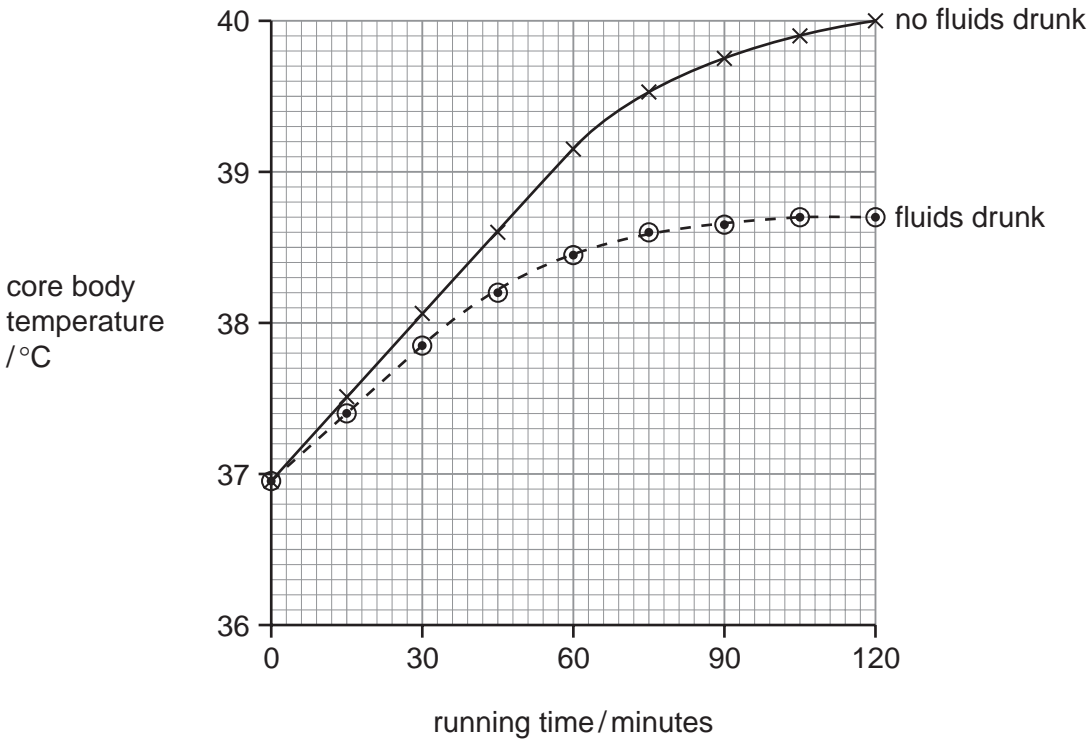

Fig. 2.1

When a person runs, muscles generate heat energy, which increases the body temperature. Body temperature can be lowered by sweating.

The core temperature of an athlete was measured as she ran steadily for 120 minutes, drinking no fluids while running. She repeated the run the next day, but this time drank fluids throughout the run. The environmental temperature and humidity were the same on both days.

The results are shown in Fig. 2.1.

www.xtrapapers.com

www.PapaCambridge.com

For Examiner's

(i) Explain how sweating can reduce body temperature.

.....

.....

..... [2]

(ii) Compare the body temperature of the athlete when she ran without drinking fluids to her body temperature when she ran while drinking fluids.

.....

.....

..... [2]

(iii) Suggest an explanation for the differences you have described in **(ii)**.

.....

.....

..... [2]

www.xtrapapers.com

www.PapaCambridge.com

For
iner's

3

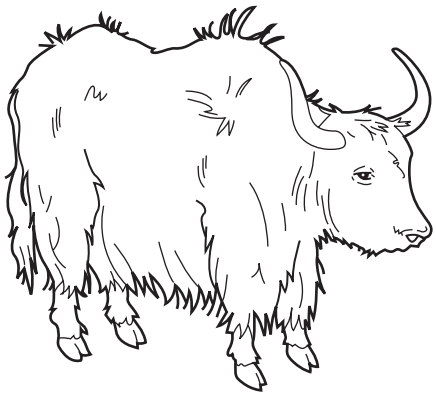

Fig. 3.1

Yaks are animals that live in the cold mountainous region of the Himalayas.

Fig. 3.1 shows a yak.

(a) Explain how the long hair of the yak keeps it warm during the cold weather.

.....

.....

..... [2]

(b) Yak dung is commonly burned as a fuel in the Himalayas. However, it is slowly being replaced by kerosene.

State and explain **one** environmental reason why yak dung is a better fuel to use than kerosene.

.....

.....

..... [2]

www.xtrapapers.com

www.PapaCambridge.com

For
iner's

(c) Yaks communicate with each other using low frequency sounds that humans ca

(i) Suggest a possible frequency for this sound.

..... [1]

(ii) Explain what is happening when this sound travels through the air. You may use a diagram to help you answer this question.

.....

..... [2]

www.xtrapapers.com

www.PapaCambridge.com

For Examiner's

4

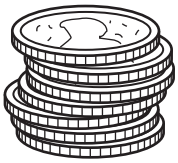

Nordic gold is an alloy of four metals used to make coins.

Table 4.1 shows information about the metals contained in Nordic gold.

Table 4.1

metal	% by mass in Nordic gold	compound from which the metal is extracted
aluminium	5	Al_2O_3
copper	89	$CuFeS_2$
tin	1	SnO_2
zinc	5	ZnS

(a) In the right hand column, the elements present in compounds can be identified by their symbols.

Name a metallic element present in one of the compounds in Table 4.1 which is **not** present in Nordic gold.

..... [1]

(b) The method used to extract a metal from its compound depends on the reactivity of the metal.

(i) Tin may be extracted from tin oxide, SnO_2, by heating a mixture of tin oxide and carbon. The other product of this reaction is carbon monoxide, CO.

Construct a balanced, symbolic equation for this reaction.

..... [2]

www.xtrapapers.com

www.PapaCambridge.com

For Examiner's

(ii) When aluminium oxide is heated with carbon, no reaction occurs.

Explain why it is possible to extract tin but **not** aluminium by heating their oxides with carbon.

.....

.....

..... [2]

(iii) Aluminium is extracted from the insoluble compound aluminium oxide by electrolysis.

Outline the stages by which solid aluminium oxide, containing aluminium **ions**, is converted into metallic aluminium, made of aluminium **atoms**, using electrolysis.

.....

.....

.....

.....

..... [3]

(c) **(i)** Calculate the formula mass of the compound, $CuFeS_2$.

Show your working.

..... [1]

(ii) A coin made of Nordic gold has a mass of 7.80 g.

Calculate the mass of copper in the coin.

Show your working.

..... [1]

www.xtrapapers.com
www.PapaCambridge.com

For
iner's

5

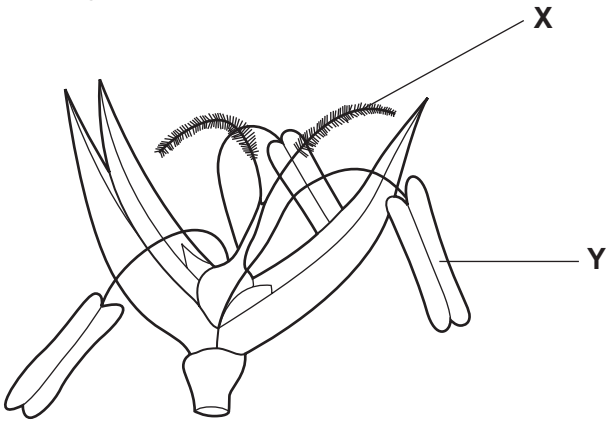

Fig. 5.1

Fig. 5.1 shows a flower from a sugar cane plant.

(a) **(i)** Name the parts labelled **X** and **Y**.

X .....

Y ..... [2]

(ii) Describe **two** features of the sugar cane flower which indicate that it is wind-pollinated.

1 .....

2 ..... [2]

(iii) Flowers are involved in sexual reproduction.

State **two** ways in which sexual reproduction differs from asexual reproduction.

1 .....

.....

2 .....

..... [2]

(b) In many parts of the world, fields of sugar cane are burned before harvesting. Burning the sugar cane plants releases nitrogen oxides into the air.

Explain how this could harm the environment.

.....

.....

.....

..... [3]

www.xtrapapers.com

www.PapaCambridge.com

BLANK PAGE

Please turn over for Question 6.

www.xtrapapers.com

www.PapaCambridge.com

For
iner's

6

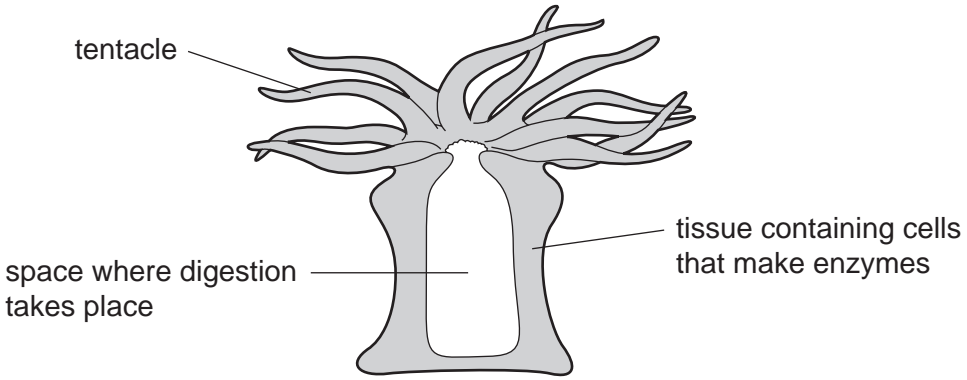

Fig. 6.1

Sea anemones are animals that live attached to rocks or the sea bed. Fig. 6.1 sh
section through a sea anemone.

(a) Explain the meaning of the term *tissue*.

.....

..... [2]

(b) Sea anemones feed by capturing small animals with their tentacles. The tentacles push the small animal into the space in the middle of the body. The cells lining the space secrete enzymes, which digest the animal.

(i) One of the enzymes that is secreted is protease. This breaks down large molecules to small, soluble molecules.

State the name of

the large molecules that are broken down by protease,

.....

the small, soluble molecules produced.

..... [2]

(ii) Because sea anemones are small, they do not need a blood system to transport nutrients to all the different cells in their body.

Suggest how the small, soluble molecules produced by digestion can spread to all the cells in the sea anemone's body.

.....

.....

..... [2]

www.xtrapapers.com

www.PapaCambridge.com

For
iner's

(c) Sea anemones usually stay firmly fixed to rocks. Because sea anemones do no
around, some people think they are plants.

A student looks at a small part of a sea anemone through a microscope.

Suggest what the student would observe that would show that a sea anemone is an animal and not a plant.

.....

.....

..... [2]

www.xtrapapers.com

www.PapaCambridge.com

For Examiner's

7

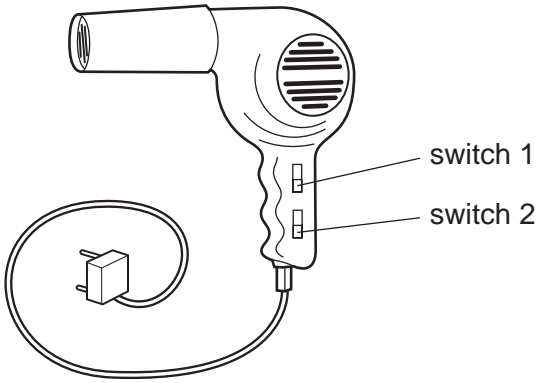

Fig. 7.1

Fig. 7.1 shows an electric hairdryer.

(a)

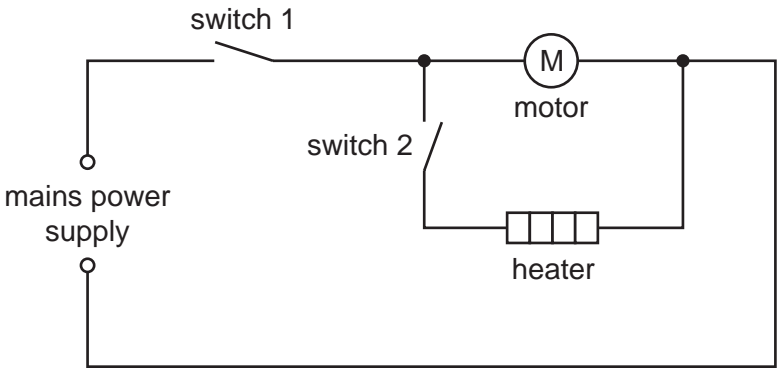

Fig. 7.2

Fig. 7.2 shows the circuit diagram for the hairdryer.

(i) State which of the switches must be closed (on) for the heater in the hairdryer to work.

..... [1]

www.xtrapapers.com

www.PapaCambridge.com

For Examiner's

(ii) A student wanted to determine the resistance of the heater.

Fig. 7.3 shows the circuit he built to measure the current passing through the heater and the potential difference across the heater.

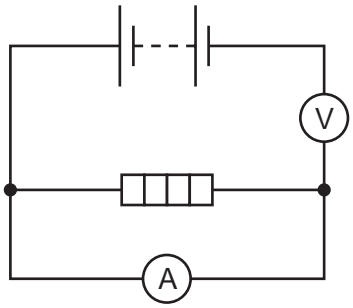

Fig. 7.3

His experiment did not work because his circuit was incorrect.

Draw the correct circuit in the space below.

[1]

(b) (i) The electricity used in the hairdryer was generated at a power station.

Power is transmitted from the power station over large distances.

A high voltage is always used. Explain why.

.....

..... [1]

www.xtrapapers.com

www.PapaCambridge.com

For Examiner's

(ii) The high voltage is produced by a transformer.

Fig. 7.4 shows a diagram of a simple transformer.

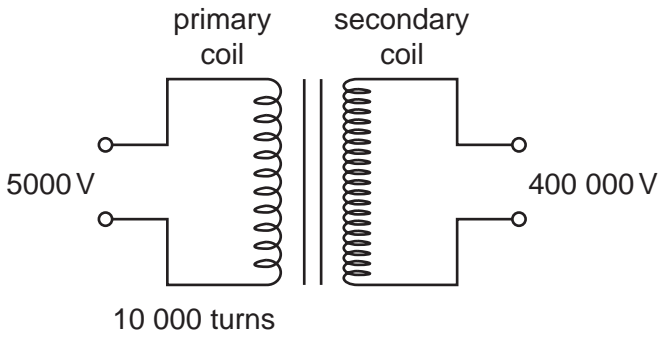

Fig. 7.4

Calculate the number of turns in the secondary coil.

State the formula that you use and show your working.

formula used

working

number of turns = ... [2]

(iii) Explain how a transformer changes the voltage of an electrical supply. Your explanation should include the terms *induced voltage* and *magnetic field*.

.....

.....

.....

.....

..... [3]

www.xtrapapers.com

www.PapaCambridge.com

For Examiner's

8 Hydrocarbons are compounds which contain only the elements hydrogen and carbon.

(a) The simplest hydrocarbon is methane, CH_4, which is an important fuel.

(i) State **one** natural source of methane.

..... [1]

(ii) A free (unbonded) carbon atom has four electrons in its outer shell.

State the number of electrons in the outer shell of a carbon atom in a methane molecule. Describe their arrangement.

You may wish to draw a diagram to help you answer this question.

.....

.....

..... [2]

www.xtrapapers.com
www.PapaCambridge.com

For
iner's

(b) Table 8.1 shows the displayed formulae and boiling points of four hydrocarbons, **C** and **D**.

Table 8.1

	displayed formula	boiling point / °C
A	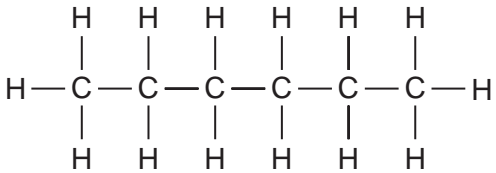	69
B	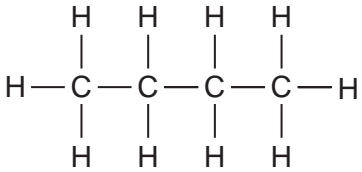	−0.5
C	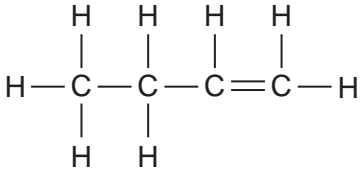	−6.3
D	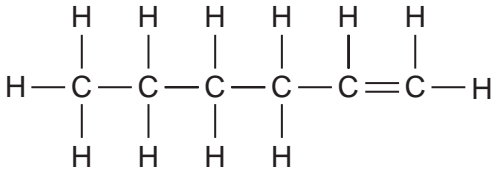	63

(i) Name a process which could be used to separate a mixture of the four compounds in Table 8.1.

..... [1]

(ii) Use the information in Table 8.1 to suggest **one** way in which the boiling point of a hydrocarbon is affected by its molecular structure.

.....

.....

..... [2]

www.xtrapapers.com

www.PapaCambridge.com

For
iner's

(iii) A bottle contains a colourless liquid which is thought to be either hydro
A or **D**.

Describe a **chemical** test, and its result, which could be used to identify which hydrocarbon is in the bottle.

Explain your choice of test.

.....

.....

.....

..... [3]

www.xtrapapers.com

www.PapaCambridge.com

For Examiner's

9 **(a)** An aircraft has a mass of 400 000 kg. It has four engines each capable of produ maximum force of 300 000 N.

Calculate the maximum acceleration of the aircraft.

State the formula that you use and show your working.

formula

working

..... [3]

(b)

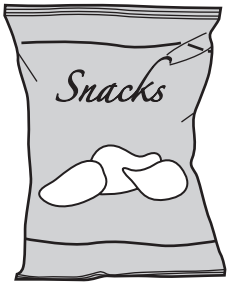

Potato snacks are packed in airtight packets and filled with an unreactive gas at atmospheric pressure.

(i) Suggest why an unreactive gas is used, rather than air.

.....

..... [1]

(ii) A passenger has a packet of potato snacks in his hand luggage on the aircraft. During the flight, the aircraft cabin is at a pressure less than normal atmospheric pressure.

The passenger notices that the packet has expanded.

Explain why this happens.

.....

..... [1]

www.xtrapapers.com
www.PapaCambridge.com

For
iner's

(c)

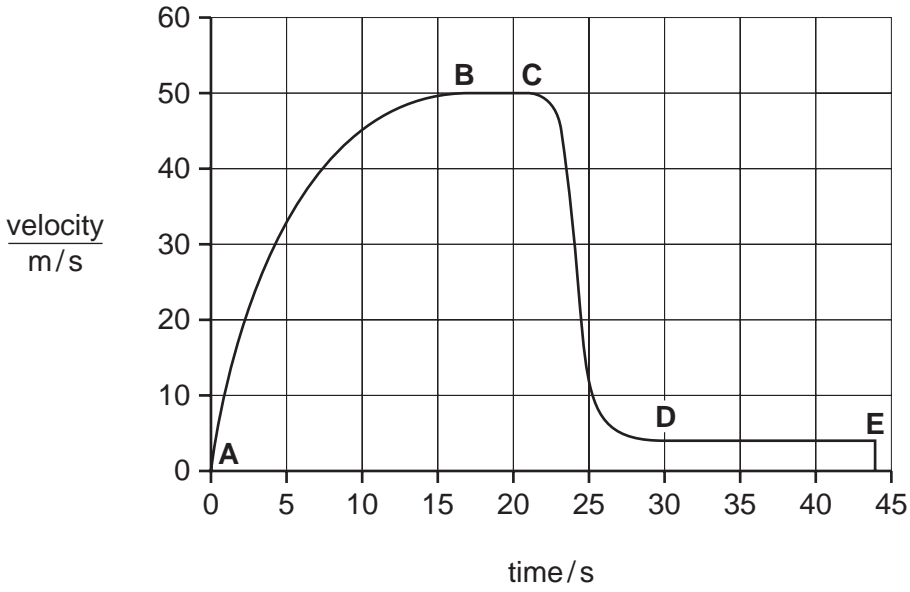

Fig 9.1

A skydiver jumps from an aircraft and falls through the air. Eventually she rea
constant terminal velocity. When she opens her parachute, her velocity decreases
she falls slowly to the ground. Fig. 9.1 shows how her velocity varies during the fall.

(i) State the difference between speed and velocity.

.....

..... [1]

(ii) State **one** region on the graph when she is accelerating.

..... [1]

(iii) Is this acceleration constant over this region?

Explain your answer.

..... [1]

(iv) Give the letter of the point at which the parachute opens.

..... [1]

(v) State the terminal velocity before the parachute opens.

..... [1]

www.xtrapapers.com

www.PapaCambridge.com

For Examiner's Use

(vi) Explain why the skydiver reaches a terminal velocity.

.....

.....

.....

..... [2]

(vii) Explain why the open parachute slows down the skydiver.

.....

..... [1]

www.xtrapapers.com

www.PapaCambridge.com

BLANK PAGE

DATA SHEET
The Periodic Table of the Elements

Group I	Group II											Group III	Group IV	Group V	Group VI	Group VII	Group 0
							1 **H** Hydrogen 1										4 **He** Helium 2
7 **Li** Lithium 3	9 **Be** Beryllium 4											11 **B** Boron 5	12 **C** Carbon 6	14 **N** Nitrogen 7	16 **O** Oxygen 8	19 **F** Fluorine 9	20 **Ne** Neon 10
23 **Na** Sodium 11	24 **Mg** Magnesium 12											27 **Al** Aluminium 13	28 **Si** Silicon 14	31 **P** Phosphorus 15	32 **S** Sulfur 16	35.5 **Cl** Chlorine 17	40 **Ar** Argon 18
39 **K** Potassium 19	40 **Ca** Calcium 20	45 **Sc** Scandium 21	48 **Ti** Titanium 22	51 **V** Vanadium 23	52 **Cr** Chromium 24	55 **Mn** Manganese 25	56 **Fe** Iron 26	59 **Co** Cobalt 27	59 **Ni** Nickel 28	64 **Cu** Copper 29	65 **Zn** Zinc 30	70 **Ga** Gallium 31	73 **Ge** Germanium 32	75 **As** Arsenic 33	79 **Se** Selenium 34	80 **Br** Bromine 35	84 **Kr** Krypton 36
85 **Rb** Rubidium 37	88 **Sr** Strontium 38	89 **Y** Yttrium 39	91 **Zr** Zirconium 40	93 **Nb** Niobium 41	96 **Mo** Molybdenum 42	**Tc** Technetium 43	101 **Ru** Ruthenium 44	103 **Rh** Rhodium 45	106 **Pd** Palladium 46	108 **Ag** Silver 47	112 **Cd** Cadmium 48	115 **In** Indium 49	119 **Sn** Tin 50	122 **Sb** Antimony 51	128 **Te** Tellurium 52	127 **I** Iodine 53	131 **Xe** Xenon 54
133 **Cs** Caesium 55	137 **Ba** Barium 56	139 **La** Lanthanum 57 *	178 **Hf** Hafnium 72	181 **Ta** Tantalum 73	184 **W** Tungsten 74	186 **Re** Rhenium 75	190 **Os** Osmium 76	192 **Ir** Iridium 77	195 **Pt** Platinum 78	197 **Au** Gold 79	201 **Hg** Mercury 80	204 **Tl** Thallium 81	207 **Pb** Lead 82	209 **Bi** Bismuth 83	**Po** Polonium 84	**At** Astatine 85	**Rn** Radon 86
Fr Francium 87	226 **Ra** Radium 88	227 **Ac** Actinium 89 †															

140 **Ce** Cerium 58	141 **Pr** Praseodymium 59	144 **Nd** Neodymium 60	**Pm** Promethium 61	150 **Sm** Samarium 62	152 **Eu** Europium 63	157 **Gd** Gadolinium 64	159 **Tb** Terbium 65	162 **Dy** Dysprosium 66	165 **Ho** Holmium 67	167 **Er** Erbium 68	169 **Tm** Thulium 69	173 **Yb** Ytterbium 70	175 **Lu** Lutetium 71
232 **Th** Thorium 90	**Pa** Protactinium 91	238 **U** Uranium 92	**Np** Neptunium 93	**Pu** Plutonium 94	**Am** Americium 95	**Cm** Curium 96	**Bk** Berkelium 97	**Cf** Californium 98	**Es** Einsteinium 99	**Fm** Fermium 100	**Md** Mendelevium 101	**No** Nobelium 102	**Lr** Lawrencium 103

*58-71 Lanthanoid series
†90-103 Actinoid series

Key

a **X** b	a = relative atomic mass **X** = atomic symbol b = proton (atomic) number

The volume of one mole of any gas is 24 dm^3 at room temperature and pressure (r.t.p.).

Permission to reproduce items where third-party owned material protected by copyright is included has been sought and cleared where possible. Every reasonable effort has been made by the publisher (UCLES) to trace copyright holders, but if any items requiring clearance have unwittingly been included, the publisher will be pleased to make amends at the earliest possible opportunity.

University of Cambridge International Examinations is part of the Cambridge Assessment Group. Cambridge Assessment is the brand name of University of

www.xtrapapers.com

www.PapaCambridge.com