www.xtrapapers.com
www.PapaCambridge.com

UNIVERSITY OF CAMBRIDGE INTERNATIONAL EXAMINATIONS
International General Certificate of Secondary Education

CANDIDATE NAME

CENTRE NUMBER

CANDIDATE NUMBER

0594931566

COMBINED SCIENCE **0653/53**

Paper 5 Practical Test **May/June 2012**

1 hour 30 minutes

Candidates answer on the Question Paper.

Additional Materials: As listed in Instructions to Supervisors.

READ THESE INSTRUCTIONS FIRST

Write your Centre number, candidate number and name on all the work you hand in.
Write in dark blue or black pen.
You may use a pencil for any diagrams, graphs or rough working.
Do not use staples, paper clips, highlighters, glue or correction fluid.
DO **NOT** WRITE IN ANY BARCODES.

Answer **all** questions.
Chemistry practical notes for this paper are printed on page 12.

At the end of the examination, fasten all your work securely together.
The number of marks is given in brackets [ ] at the end of each question or part question.

For Examiner's Use	
1	
2	
3	
Total	

This document consists of **10** printed pages and **2** blank pages.

© UCLES 2012

www.xtrapapers.com

www.PapaCambridge.com

For Examiner's

1 You are going to test the effect of light on the chemical composition of leaves. Y provided with two leaves from two separate plants of the same species.

Leaf **A** has been removed from a plant that has been in strong light for a period of 24 hours.

Leaf **B** has been removed from a plant that has been kept in the dark for 48 hours.

- Half fill a 250 cm^3 beaker with water. Heat the water with a Bunsen burner until it is boiling.
- **Turn off the Bunsen burner.**
- Pick up leaf **A** with a pair of tweezers (forceps) and hold it in the hot water for 15 seconds.
- Using the tweezers place the leaf into the bottom of the large test-tube labelled **A**.
- Repeat the above procedure for leaf **B**, but place the leaf into the bottom of the large test-tube labelled **B**.
- Cover the leaves with alcohol and place the tubes **A** and **B**, into the beaker of hot water (water bath) for 5 minutes. The Bunsen burner must **not** be lit.
- Carefully remove both tubes from the water bath and pour off the alcohol into the waste beaker.

(a) (i) Describe the colour of the alcohol that you have poured off from the tubes. Suggest what substance from the leaf has dissolved in the alcohol to produce the colour you have described.

colour .....

substance ..... [2]

(ii)
- Remove the leaves from the tubes with tweezers and hold them in the water bath for 2 to 3 seconds.
- Place the leaves into the separate petri dishes (or onto the white tiles) labelled **A** and **B**. Use the tweezers to lay them flat and cover both leaves with iodine solution. Leave for about 2 minutes.
- Wash off the excess iodine solution with cold water. Pour any excess liquid into the waste beaker.
- Observe and record the colour of the leaves in Table 1.1.
- The colour of each leaf suggests a substance that may be present or absent in it. Use your observation to make a conclusion about each leaf. Record your conclusion in Table 1.1.

www.xtrapapers.com

www.PapaCambridge.com

For Examiner's

Table 1.1

	leaf A	leaf B
colour of leaf after 2 minutes		
conclusion		

[3]

(b) **(i)** Explain why leaves **A** and **B** were placed in boiling water before being placed in alcohol.

.....

..... [1]

(ii) Why must the Bunsen burner be turned off before the tubes containing leaves and alcohol are immersed in the water bath?

..... [1]

(iii) Explain how light has caused the difference in colour, shown by the iodine test, between leaves **A** and **B**.

.....

.....

.....

..... [3]

www.xtrapapers.com

www.PapaCambridge.com

BLANK PAGE

www.xtrapapers.com
www.PapaCambridge.com

For
iner's

2

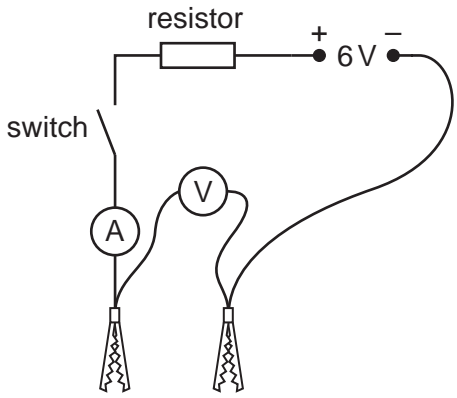

Fig. 2.1

(i)

(a) You are going to find the cross-sectional area of a piece of resistance wire us
apparatus in Fig. 2.1 and Fig. 2.2.

- Construct the circuit shown in Fig. 2.1. You will be connecting the crocodile clips to the resistance wire.
- Connect one crocodile clip at the 0 cm point on the rule, with most of the length of the wire pointing along the rule. This will become the point **X** shown on Fig. 2.2.

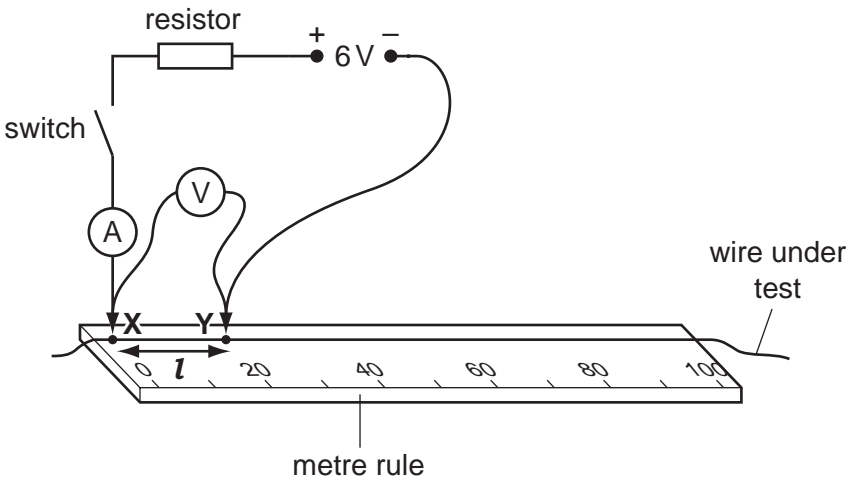

Fig. 2.2

- Complete the circuit by pressing the other crocodile clip firmly on to the resistance wire at point **Y** shown in Fig. 2.2. Make sure that the length, ***l***, between point **X** and point **Y** is 20 cm.
- Close the switch and read the current, ***I***, on the ammeter and the potential difference, ***V***, on the voltmeter. Record these readings in Table 2.1. [1]
- Open the switch.

www.xtrapapers.com

www.PapaCambridge.com

For Examiner's

Table 2.1

length of wire, l / cm	potential difference, V / volts	current, I / amps	resistance, R / ohms
20			
40			
60			
80			
100			

(ii) Repeat the procedure described in **(i)**, adjusting point **Y** so that the length, l, is 40 cm. Close the switch and read the current, I, on the ammeter and the potential difference, V, on the voltmeter. Record these readings in Table 2.1. [1]

Open the switch.

(iii) Repeat **(i)** for l = 60 cm, 80 cm and 100 cm. For each length, l, record the current, I, and the potential difference, V, in Table 2.1. [2]

Open the switch.

(iv) Calculate the resistance, **R**, of each length of the resistance wire and enter the values in Table 2.1.

Use the formula below.

$$\text{resistance, } R = \frac{V}{I}$$

[1]

www.xtrapapers.com
www.PapaCambridge.com

For Examiner's

(b)

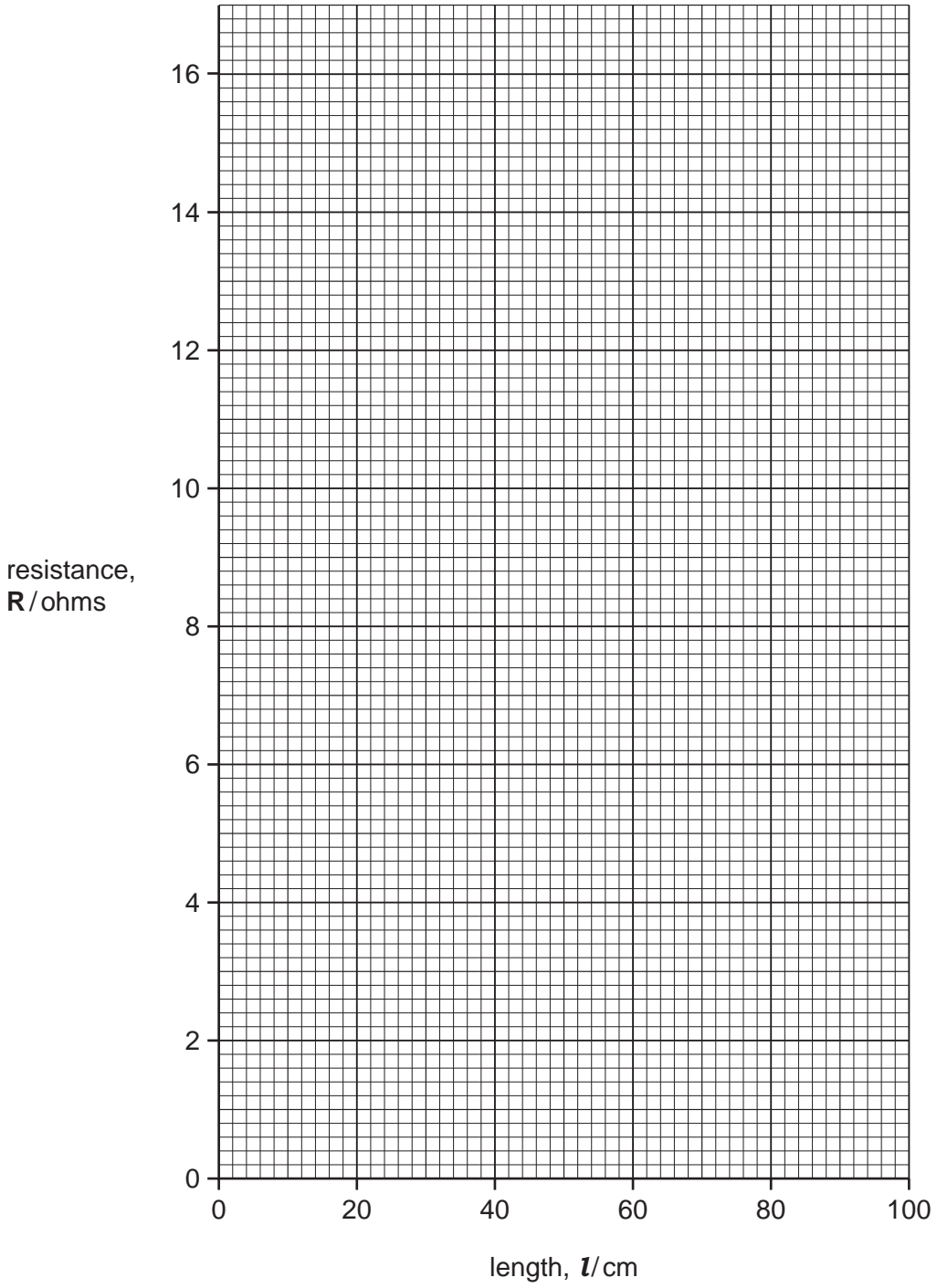

(i) Plot a graph of resistance, **R**, (vertical axis) against length of wire, l. D straight line of best fit. Your line should pass through the origin, (0,0).

[2]

(ii) Find the gradient of the line and show clearly your working either on the graph or below.

gradient = ... [2]

www.xtrapapers.com

www.PapaCambridge.com

For
iner's

(iii) Calculate the cross-sectional area, **C**, of the resistance wire using the f
given below.

$$\mathbf{C} = \frac{0.000\,049}{\text{gradient}}$$

C = ... cm^2 [1]

www.xtrapapers.com

www.PapaCambridge.com

BLANK PAGE

Please turn over for Question 3.

www.xtrapapers.com

www.PapaCambridge.com

For Examiner's

3 Solid mixture **A** contains one cation and two anions. Use the following tests to identify

(a) (i)

- Place the mixture **A** in a 100 cm^3 beaker and add about 30 cm^3 of distilled or deionised water.
- Stir the mixture well.
- Filter the mixture into the large test-tube for use in **(b)(i)** and **(b)(ii)**. Keep the residue in the filter paper for use in **(a)(ii)**.
- Describe the colour of the residue and the filtrate.

residue .....

filtrate ..... [2]

(ii) Scrape a little of the residue (about one-tenth) from **(a)(i)** into a clean test-tube. Slowly add dilute hydrochloric acid using a teat pipette (or dropper), 1 cm^3 at a time, until it has all dissolved.

Record all your observations and make a conclusion about the anion present in the residue. Keep this solution for **(a)(iii)**.

observations .....

.....

conclusion .....

..... [2]

(iii) To the solution from **(a)(ii)** add aqueous sodium hydroxide using a teat pipette, 1 cm^3 at a time, until there is no further change.

Record your observations and conclusion about the cation in the residue from **(a)(i)**.

observations .....

.....

conclusion .....

..... [2]

www.xtrapapers.com

www.PapaCambridge.com

For Examiner's

(b) **(i)** Place about 2 cm^3 of the filtrate from **(a)(i)** into a clean test-tube. Add 5 d aqueous silver nitrate.

Record your observations and conclusion.

observations .....

.....

conclusion .....

..... [2]

(ii) Place about 2 cm^3 of the filtrate from **(a)(i)** into a clean test-tube. Add about 1 cm^3 of aqueous barium chloride.

Record your observations and conclusion.

observations .....

.....

conclusion .....

..... [2]

www.xtrapapers.com

www.PapaCambridge.com

CHEMISTRY PRACTICAL NOTES

Test for anions

anion	*test*	*test result*
carbonate (CO_3^{2-})	add dilute acid	effervescence, carbon dioxide produced
chloride (Cl^-) [in solution]	acidify with dilute nitric acid, then add aqueous silver nitrate	white ppt.
nitrate (NO_3^-) [in solution]	add aqueous sodium hydroxide then aluminium foil; warm carefully	ammonia produced
sulfate (SO_4^{2-}) [in solution]	acidify then add aqueous barium chloride *or* aqueous barium nitrate	white ppt.

Test for aqueous cations

cation	*effect of aqueous sodium hydroxide*	*effect of aqueous ammonia*
ammonium (NH_4^+)	ammonia produced on warming	-
copper(II) (Cu^{2+})	light blue ppt., insoluble in excess	light blue ppt., soluble in excess giving a dark blue solution
iron(II) (Fe^{2+})	green ppt., insoluble in excess	green ppt., insoluble in excess
iron(III) (Fe^{3+})	red-brown ppt., insoluble in excess	red-brown ppt., insoluble in excess
zinc (Zn^{2+})	white ppt., soluble in excess giving a colourless solution	white ppt., soluble in excess giving a colourless solution

Test for gases

gas	*test and test results*
ammonia (NH_3)	turns damp red litmus paper blue
carbon dioxide (CO_2)	turns limewater milky
chlorine (Cl_2)	bleaches damp litmus paper
hydrogen (H_2)	“pops” with a lighted splint
oxygen (O_2)	relights a glowing splint

Permission to reproduce items where third-party owned material protected by copyright is included has been sought and cleared where possible. Every reasonable effort has been made by the publisher (UCLES) to trace copyright holders, but if any items requiring clearance have unwittingly been included, the publisher will be pleased to make amends at the earliest possible opportunity.

University of Cambridge International Examinations is part of the Cambridge Assessment Group. Cambridge Assessment is the brand name of University of