www.xtrapapers.com
www.PapaCambridge.com

Cambridge IGCSE

Cambridge International Examinations
Cambridge International General Certificate of Secondary Education

CO-ORDINATED SCIENCES (DOUBLE) (US) **0442/13**

Paper 1 Multiple Choice **May/June 2015**

45 minutes

Additional Materials: Multiple Choice Answer Sheet
Soft clean eraser
Soft pencil (type B or HB is recommended)

* 3 6 9 7 0 1 3 4 0 7 *

READ THESE INSTRUCTIONS FIRST

Write in soft pencil.
Do not use staples, paper clips, glue or correction fluid.
Write your name, Center number and candidate number on the Answer Sheet in the spaces provided unless this has been done for you.
DO **NOT** WRITE IN ANY BARCODES.

There are **forty** questions on this paper. Answer **all** questions. For each question there are four possible answers **A**, **B**, **C** and **D**.
Choose the **one** you consider correct and record your choice in **soft pencil** on the separate Answer Sheet.

Read the instructions on the Answer Sheet very carefully.

Each correct answer will score one mark. A mark will not be deducted for a wrong answer.
Any rough working should be done in this booklet.
A copy of the Periodic Table is printed on page 16.
Electronic calculators may be used.

This document consists of **16** printed pages.

© UCLES 2015

CAMBRIDGE International Examinations

PA CAMBRIDGE

www.xtrapapers.com
www.PapaCambridge.com

1 What are all living things capable of?

A excretion

B digestion

C photosynthesis

D sexual reproduction

2

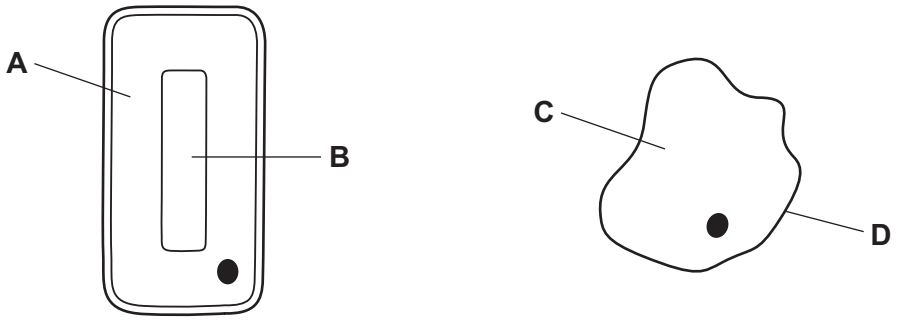

The diagram shows two cells.

Which labeled part might contain chloroplasts?

3

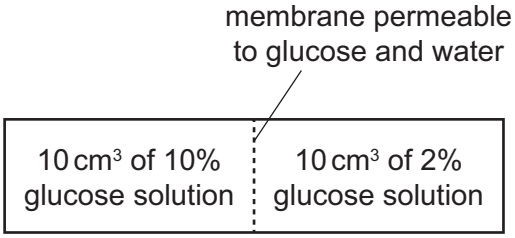

Diffusion occurs between the two solutions shown.

What is the final concentration of glucose solution in each region?

A 2% **B** 6% **C** 8% **D** 12%

© UCLES 2015

PAPA CAMBRIDGE

www.xtrapapers.com

www.PapaCambridge.com

4

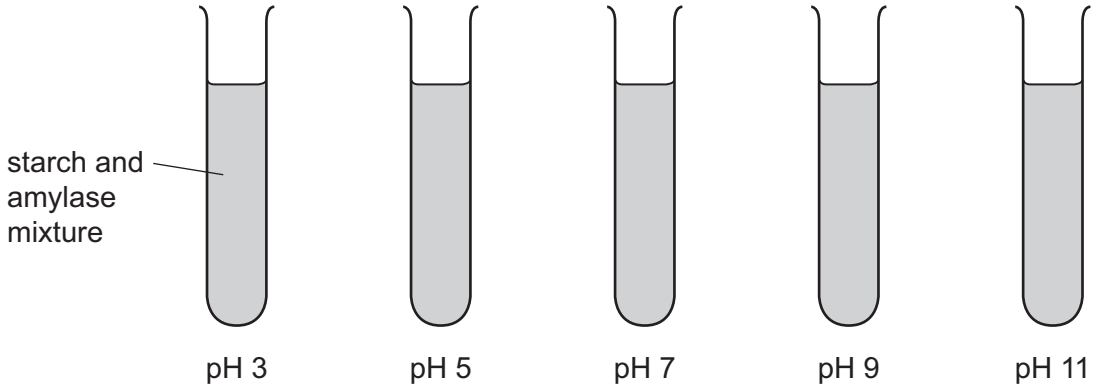

A student carried out an experiment to investigate the effect of pH on the activity of amylase.

She set up five test-tubes of starch and amylase mixture, each at a different pH.

At which temperature(s) should the test-tubes be kept during this experiment?

A all at 37 °C

B all at 100 °C

C at a range of temperatures between 0 °C and 50 °C

D at a range of temperatures between 20 °C and 70 °C

5 In a balanced diet, which constituents provide most energy?

A carbohydrate and protein

B fat and carbohydrate

C fat and fiber

D vitamins and protein

© UCLES 2015

PAPA CAMBRIDGE

www.xtrapapers.com
www.PapaCambridge.com

6

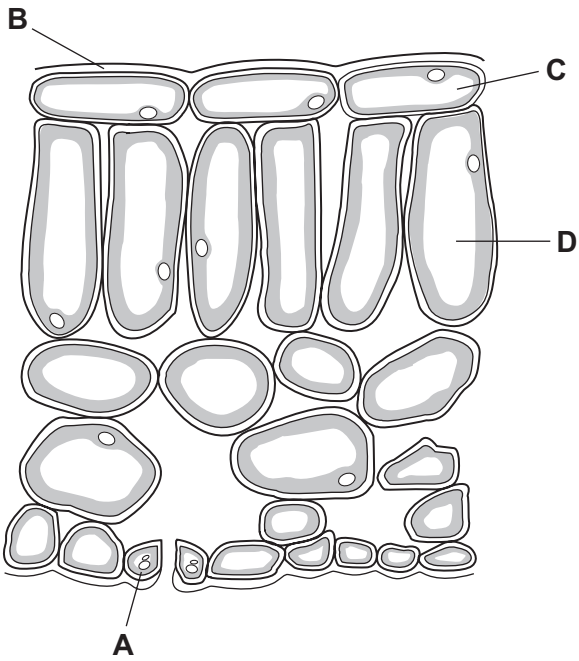

The diagram shows a section through a leaf.

Which is a cell with **no** chloroplasts?

7

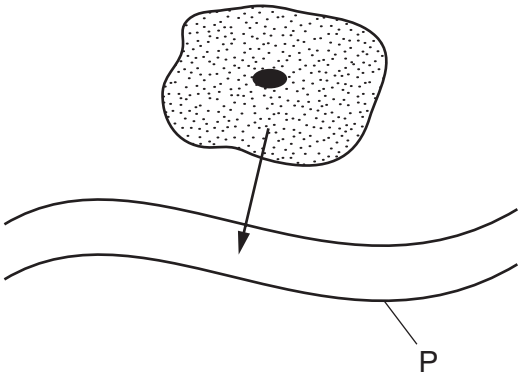

The arrow shows urea leaving a cell and passing into structure P.

What is P?

A a capillary

B an artery

C a vein

D the small intestine

© UCLES 2015

PA CAMBRIDGE

www.xtrapapers.com
www.PapaCambridge.com

8 What describes respiration?

A absorption of oxygen in the alveoli

B carbohydrate production in plant cells

C the break down of nutrient molecules to release energy

D the inspiration of gases in an animal

9 A person touches a hot object which triggers a reflex action.

In which order does the signal travel in the reflex arc?

A relay neurone → spinal cord → sensory neurone

B sensory neurone → spinal cord → motor neurone

C spinal cord → sensory neurone → stimulus

D stimulus → motor neurone → spinal cord

10 Which are target organs for adrenaline?

	heart	liver
A	✗	✗
B	✗	✓
C	✓	✗
D	✓	✓

11 What is fertilization?

A a pollen tube nucleus reaching an ovule

B a sperm reaching an ovum

C a zygote being formed

D pollen grains reaching a stigma

12 Which process is responsible for the flow of energy along a food chain?

A excretion

B feeding

C respiration

D seed dispersal

© UCLES 2015

PAPA CAMBRIDGE

www.xtrapapers.com
www.PapaCambridge.com

13 Which two gases are considered to be air-polluting gases and contribute to global wa

A carbon dioxide and methane

B carbon dioxide and nitrogen

C oxygen and methane

D oxygen and nitrogen

14

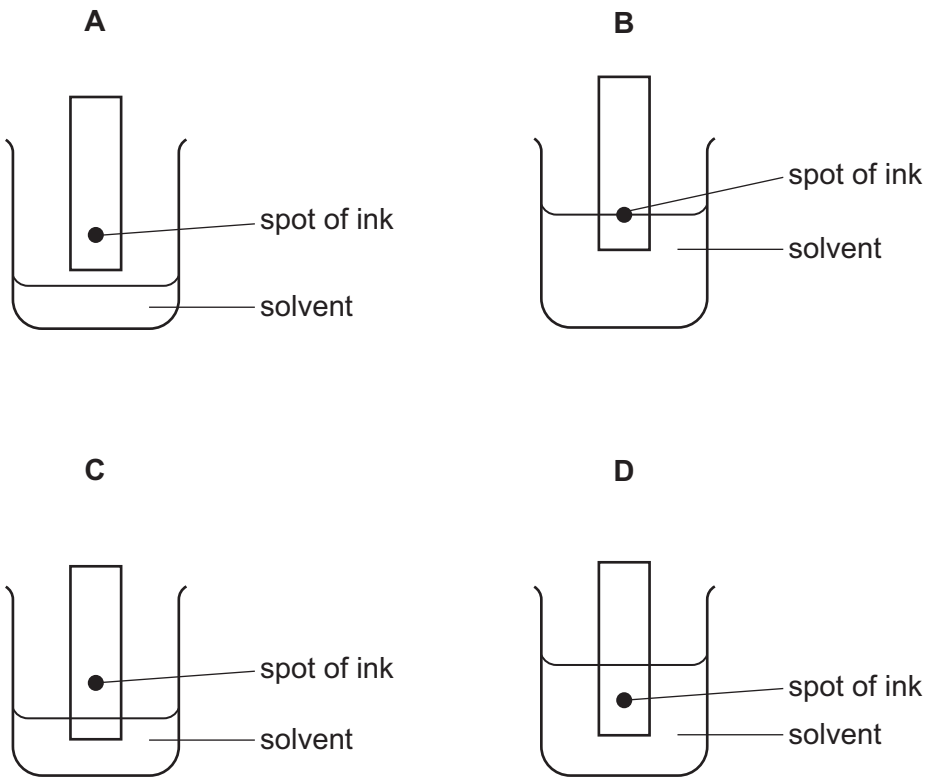

The colors in an ink can be separated by chromatography.

Which diagram shows the correct way to set up the apparatus?

15

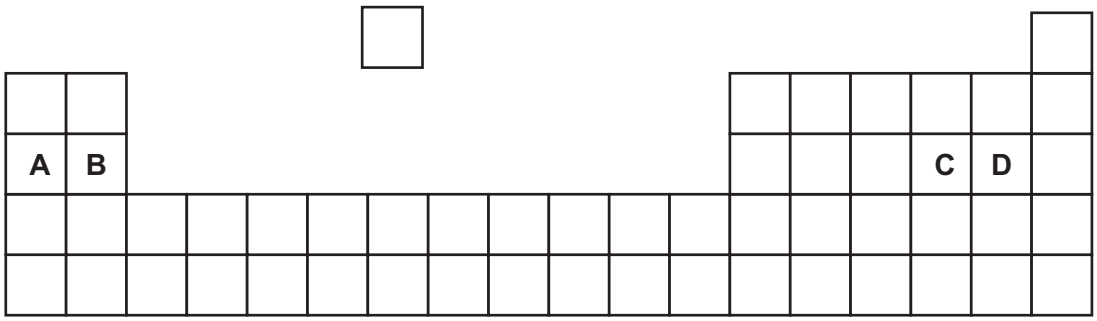

The positions of four elements are shown on the outline of part of the Periodic Table.

Which element forms an ion with a charge of 2+?

© UCLES 2015

PAPA CAMBRIDGE

www.xtrapapers.com

www.PapaCambridge.com

16

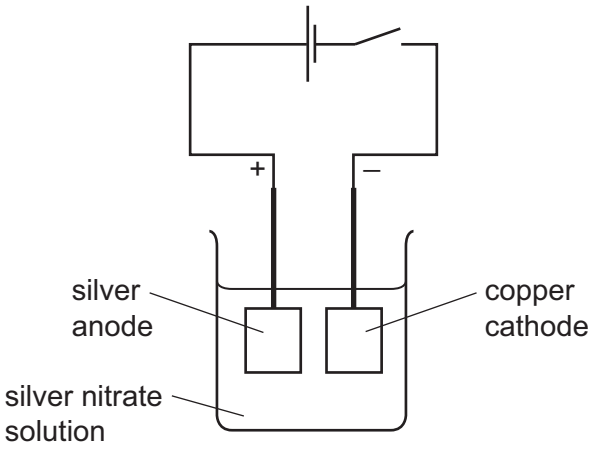

The diagram shows an electroplating experiment.

Which row shows the change in mass of each electrode?

	anode	cathode
A	decrease	decrease
B	decrease	increase
C	increase	decrease
D	increase	increase

17 Which statement about the energetics of a reaction is correct?

A In an endothermic reaction heat is given out and the temperature decreases.

B In an endothermic reaction heat is taken in and the temperature increases.

C In an exothermic reaction heat is given out and the temperature increases.

D In an exothermic reaction heat is taken in and the temperature decreases.

18 Dilute sulfuric acid reacts with a piece of zinc.

Which change does **not** speed up the reaction?

A Use a catalyst.

B Use a larger volume of dilute sulfuric acid.

C Use an equal volume of more concentrated sulfuric acid.

D Use the same mass of powdered zinc.

© UCLES 2015

PAPA CAMBRIDGE

www.xtrapapers.com

www.PapaCambridge.com

19 Hydrogen and oxygen react explosively to form water.

Which words describe this reaction?

	combustion	oxidation
A	✓	✓
B	✓	✗
C	✗	✓
D	✗	✗

key
✓ = yes
✗ = no

20 The equation shown is incomplete.

acid + alkali → X + water

What is X?

A base

B carbon dioxide

C hydrogen

D salt

21 Sodium hydroxide solution and aluminum powder are added to a salt solution and warmed.

A gas is produced that turns moist red litmus paper blue.

Which anion is present in the salt?

A carbonate

B chloride

C nitrate

D sulfate

22 A gas is used in welding metals together at high temperatures.

The gas is used to provide an inert atmosphere.

What is the gas?

A argon

B carbon dioxide

C fluorine

D oxygen

© UCLES 2015

PA CAMBRIDGE

www.xtrapapers.com
www.PapaCambridge.com

23 The table shows information about some minerals.

mineral	chemical formula
bauxite	Al_2O_3
galena	PbS
hematite	Fe_2O_3
rutile	TiO_2

Which minerals contain a transition element?

A bauxite and galena

B bauxite and hematite

C galena and rutile

D hematite and rutile

24

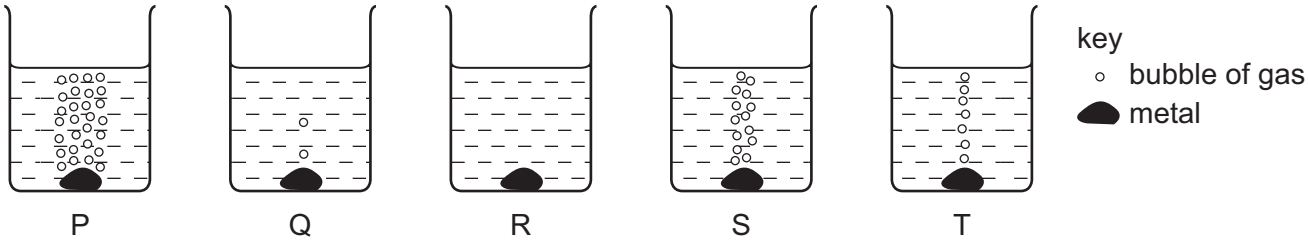

Similar sized pieces of five different metals P, Q, R, S and T are reacted with equal volumes of dilute hydrochloric acid of the same concentration.

The results are shown below.

What is the order of reactivity?

	least reactive		→		most reactive
A	P	S	T	Q	R
B	R	Q	T	S	P
C	R	T	Q	P	S
D	Q	R	S	T	P

25 Which gas forms 78% of the air?

A argon

B carbon dioxide

C nitrogen

D water vapor

© UCLES 2015

PAPA CAMBRIDGE

www.xtrapapers.com
www.PapaCambridge.com

26

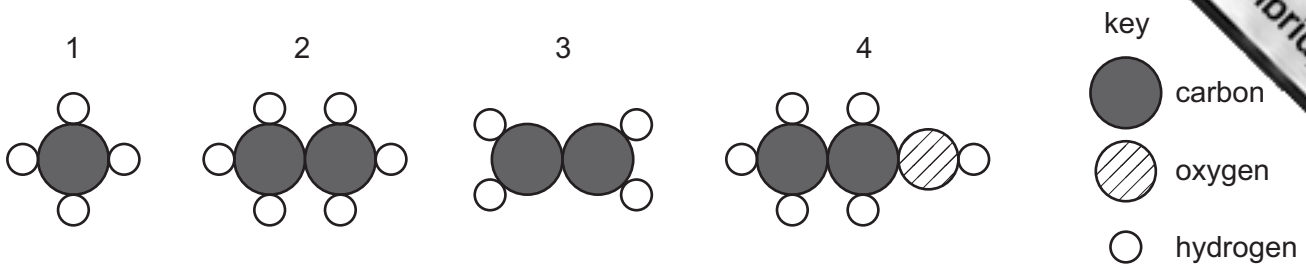

The structures of four organic molecules are shown.

Which row correctly identifies these compounds?

	1	2	3	4
A	ethane	ethanol	methane	ethene
B	ethanol	ethene	ethane	methane
C	ethene	methane	ethanol	ethane
D	methane	ethane	ethene	ethanol

27 A fuel used for cooking food is the hydrocarbon …1… that burns in an …2… reaction.

Which words correctly complete gaps 1 and 2?

	1	2
A	coke	endothermic
B	coke	exothermic
C	methane	endothermic
D	methane	exothermic

28 The circuit of a motor racing track is 3.0 km in length. In a race, a car goes 25 times round the circuit in 30 minutes.

What is the average speed of the car?

A 75 km / hour

B 90 km / hour

C 150 km / hour

D 750 km / hour

© UCLES 2015

PAPA CAMBRIDGE

www.xtrapapers.com
www.PapaCambridge.com

29

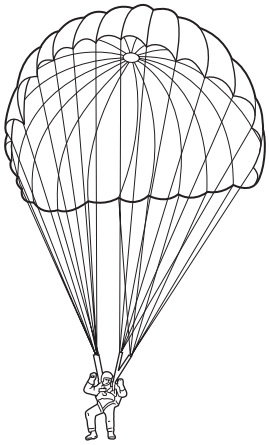

Inside an airplane, a parachutist has a mass of 70 kg.

What is his mass after he has jumped from the airplane?

A 0 kg

B between 0 kg and 70 kg

C 70 kg

D greater than 70 kg

30

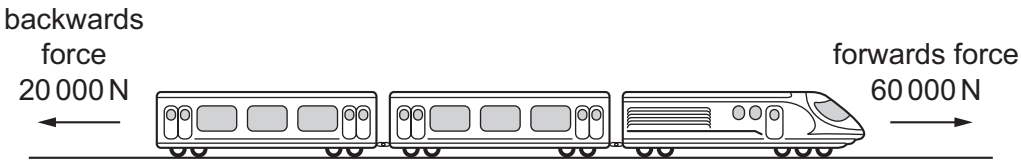

A train travels along a horizontal track at constant speed. Two of the forces acting on the train are shown in the diagram.

A force of air resistance is also acting on the train to give it a resultant force of zero.

What is this air resistance force?

A 40 000 N backwards

B 80 000 N backwards

C 40 000 N forwards

D 80 000 N forwards

31 Which energy sources are both renewable?

A oil and coal

B oil and tidal

C tidal and geothermal

D tidal and nuclear fission

© UCLES 2015

PAPA CAMBRIDGE

www.xtrapapers.com

www.PapaCambridge.com

32 Which row describes the molecules of a solid at 0 °C, a liquid at 0 °C and a gas at 0 °C

	solid	liquid	gas
A	stationary	stationary	stationary
B	stationary	stationary	moving
C	stationary	moving	moving
D	moving	moving	moving

33 There is a vacuum between the double walls of a vacuum flask.

Which types of heat transfer are reduced by the vacuum?

A conduction, convection and radiation

B conduction and convection only

C conduction and radiation only

D convection and radiation only

34

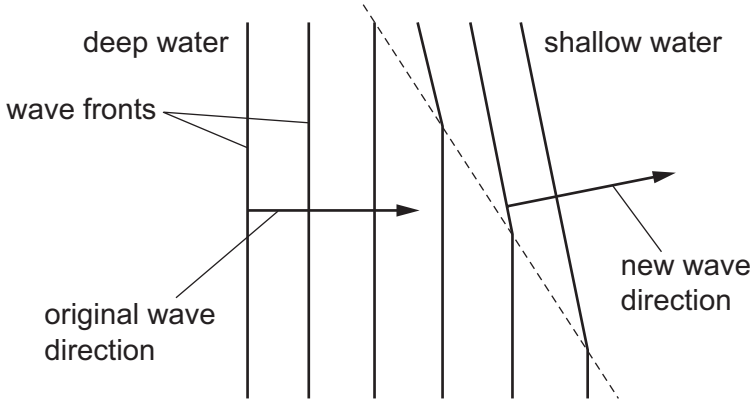

The diagram represents a water wave changing direction as it moves into a shallower region.

What happens to the speed and what happens to the wavelength of the wave as it changes direction?

	speed	wavelength
A	changes	changes
B	changes	stays the same
C	stays the same	changes
D	stays the same	stays the same

© UCLES 2015

PAPA CAMBRIDGE

www.xtrapapers.com

www.PapaCambridge.com

35

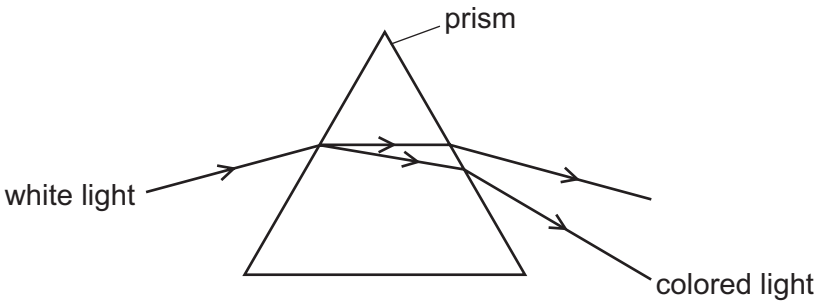

One of the effects of passing a ray of white light through a prism is to split the light int

What is the name given to this splitting effect?

A dispersion

B radiation

C reflection

D refraction

36 Sound waves may cause an echo.

What happens to sound waves to cause an echo and what is the nature of sound waves?

	what an echo is caused by	nature of sound waves
A	reflection	longitudinal
B	reflection	transverse
C	refraction	longitudinal
D	refraction	transverse

© UCLES 2015

PA CAMBRIDGE

www.xtrapapers.com
www.PapaCambridge.com

37

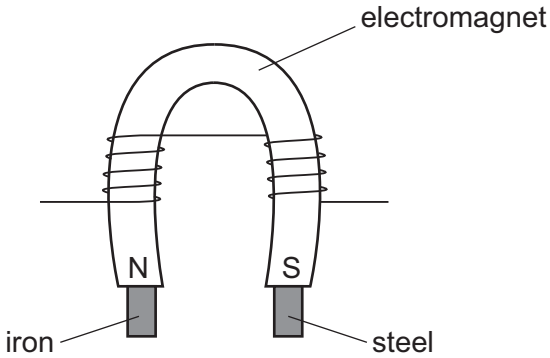

A piece of iron and a piece of steel are attracted to an electromagnet as shown.

The electromagnet is now switched off.

What happens?

A Both the iron and the steel remain magnetized.

B Neither the iron nor the steel remains magnetized.

C Only the iron remains magnetized.

D Only the steel remains magnetized.

38

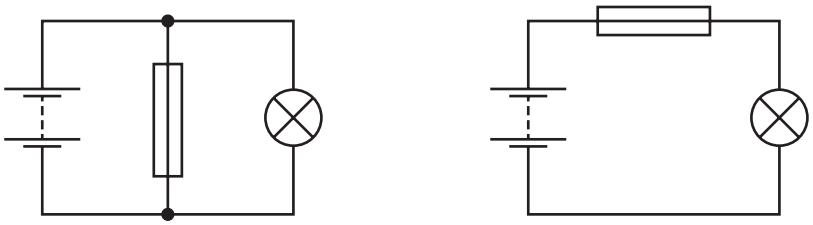

diagram 1 diagram 2

The diagrams show two possible ways in which a fuse and a lamp can be connected in a circuit. The current in the lamp is 2.0 A.

A fault develops. The current in the lamp increases, and the fuse blows.

Which row gives the correct position of the fuse, and the effect of the fuse when it blows?

	correct position	effect
A	as in diagram 1	reduces current to 0
B	as in diagram 1	reduces current to 2.0 A
C	as in diagram 2	reduces current to 0
D	as in diagram 2	reduces current to 2.0 A

© UCLES 2015

PAPA CAMBRIDGE

www.xtrapapers.com

www.PapaCambridge.com

39

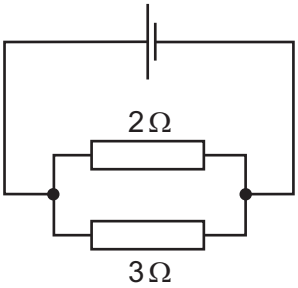

A 2 Ω and a 3 Ω resistor are connected as shown.

What is the total resistance of the two resistors?

A less than 2 Ω

B between 2 Ω and 3 Ω

C between 3 Ω and 5 Ω

D exactly 5 Ω

40 Which type of radiation has the greatest ionizing effect?

A infra-red rays

B α–particles

C β–particles

D γ–rays

© UCLES 2015

PAPA CAMBRIDGE

DATA SHEET
The Periodic Table of the Elements

Group I	Group II											Group III	Group IV	Group V	Group VI	Group VII	Group 0
							1 **H** Hydrogen 1										4 **He** Helium 2
7 **Li** Lithium 3	9 **Be** Beryllium 4											11 **B** Boron 5	12 **C** Carbon 6	14 **N** Nitrogen 7	16 **O** Oxygen 8	19 **F** Fluorine 9	20 **Ne** Neon 10
23 **Na** Sodium 11	24 **Mg** Magnesium 12											27 **Al** Aluminum 13	28 **Si** Silicon 14	31 **P** Phosphorus 15	32 **S** Sulfur 16	35.5 **Cl** Chlorine 17	40 **Ar** Argon 18
39 **K** Potassium 19	40 **Ca** Calcium 20	45 **Sc** Scandium 21	48 **Ti** Titanium 22	51 **V** Vanadium 23	52 **Cr** Chromium 24	55 **Mn** Manganese 25	56 **Fe** Iron 26	59 **Co** Cobalt 27	59 **Ni** Nickel 28	64 **Cu** Copper 29	65 **Zn** Zinc 30	70 **Ga** Gallium 31	73 **Ge** Germanium 32	75 **As** Arsenic 33	79 **Se** Selenium 34	80 **Br** Bromine 35	84 **Kr** Krypton 36
85 **Rb** Rubidium 37	88 **Sr** Strontium 38	89 **Y** Yttrium 39	91 **Zr** Zirconium 40	93 **Nb** Niobium 41	96 **Mo** Molybdenum 42	**Tc** Technetium 43	101 **Ru** Ruthenium 44	103 **Rh** Rhodium 45	106 **Pd** Palladium 46	108 **Ag** Silver 47	112 **Cd** Cadmium 48	115 **In** Indium 49	119 **Sn** Tin 50	122 **Sb** Antimony 51	128 **Te** Tellurium 52	127 **I** Iodine 53	131 **Xe** Xenon 54
133 **Cs** Caesium 55	137 **Ba** Barium 56	139 **La** Lanthanum 57 *	178 **Hf** Hafnium 72	181 **Ta** Tantalum 73	184 **W** Tungsten 74	186 **Re** Rhenium 75	190 **Os** Osmium 76	192 **Ir** Iridium 77	195 **Pt** Platinum 78	197 **Au** Gold 79	201 **Hg** Mercury 80	204 **Tl** Thallium 81	207 **Pb** Lead 82	209 **Bi** Bismuth 83	**Po** Polonium 84	**At** Astatine 85	**Rn** Radon 86
Fr Francium 87	226 **Ra** Radium 88	227 **Ac** Actinium 89 †															

140 **Ce** Cerium 58	141 **Pr** Praseodymium 59	144 **Nd** Neodymium 60	**Pm** Promethium 61	150 **Sm** Samarium 62	152 **Eu** Europium 63	157 **Gd** Gadolinium 64	159 **Tb** Terbium 65	162 **Dy** Dysprosium 66	165 **Ho** Holmium 67	167 **Er** Erbium 68	169 **Tm** Thulium 69	173 **Yb** Ytterbium 70	175 **Lu** Lutetium 71
232 **Th** Thorium 90	**Pa** Protactinium 91	238 **U** Uranium 92	**Np** Neptunium 93	**Pu** Plutonium 94	**Am** Americium 95	**Cm** Curium 96	**Bk** Berkelium 97	**Cf** Californium 98	**Es** Einsteinium 99	**Fm** Fermium 100	**Md** Mendelevium 101	**No** Nobelium 102	**Lr** Lawrencium 103

*58-71 Lanthanoid series
†90-103 Actinoid series

Key

a **X** b	a = relative atomic mass **X** = atomic symbol b = proton (atomic) number

The volume of one mole of any gas is 24 dm^3 at room temperature and pressure (r.t.p.).

www.xtrapapers.com
www.PapaCambridge.com

To avoid the issue of disclosure of answer-related information to candidates, all copyright acknowledgements are reproduced online in the Cambridge International Examinations Copyright Acknowledgements Booklet. This is produced for each series of examinations and is freely available to download at www.cie.org.uk after the live examination series.

© UCLES 2015

PAPA CAMBRIDGE