www.xtrapapers.com

Cambridge IGCSE

Cambridge International Examinations
Cambridge International General Certificate of Secondary Education

CO-ORDINATED SCIENCES **0654/12**

Paper 1 Multiple Choice **May/June 2015**

45 minutes

Additional Materials: Multiple Choice Answer Sheet
Soft clean eraser
Soft pencil (type B or HB is recommended)

1671359395

READ THESE INSTRUCTIONS FIRST

Write in soft pencil.
Do not use staples, paper clips, glue or correction fluid.
Write your name, Centre number and candidate number on the Answer Sheet in the spaces provided unless this has been done for you.
DO **NOT** WRITE IN ANY BARCODES.

There are **forty** questions on this paper. Answer **all** questions. For each question there are four possible answers **A**, **B**, **C** and **D**.
Choose the **one** you consider correct and record your choice in **soft pencil** on the separate Answer Sheet.

Read the instructions on the Answer Sheet very carefully.

Each correct answer will score one mark. A mark will not be deducted for a wrong answer.
Any rough working should be done in this booklet.
A copy of the Periodic Table is printed on page 20.
Electronic calculators may be used.

This document consists of **18** printed pages and **2** blank pages.

IB15 06_0654_12/3RP
© UCLES 2015

CAMBRIDGE International Examinations

www.xtrapapers.com

1

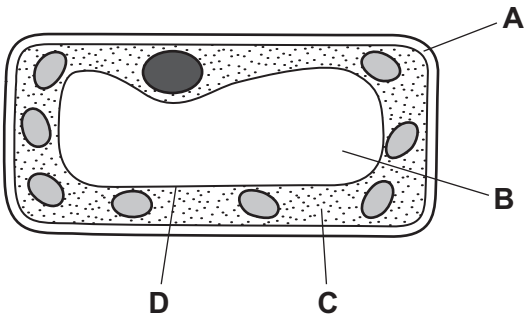

The diagram shows a palisade cell from a leaf.

Which labelled structure is a membrane?

2 Which of these types of substances contains molecules that do **not** diffuse?

A gases

B solids

C solutes

D solvents

3

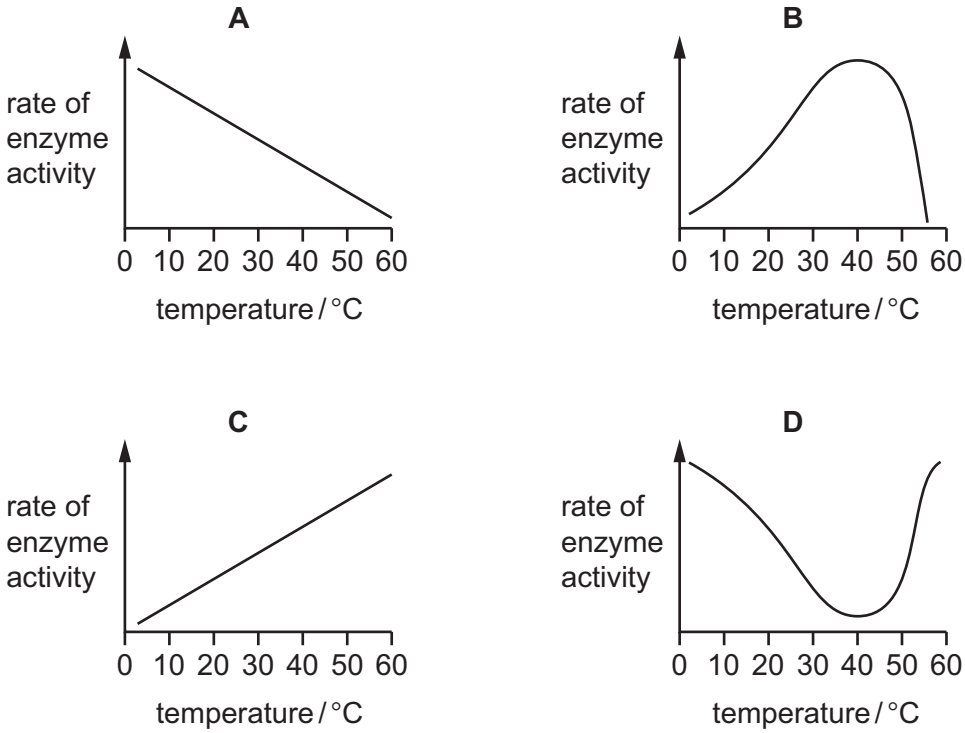

Which graph shows the effect of temperature on the rate of enzyme activity for a human enzyme?

www.xtrapapers.com

4 In a balanced diet, which constituents provide most energy?

A carbohydrate and protein

B fat and carbohydrate

C fat and fibre

D vitamins and protein

5

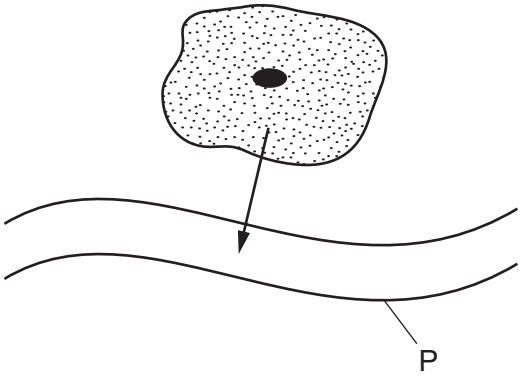

The arrow shows urea leaving a cell and passing into structure P.

What is P?

A a capillary

B an artery

C a vein

D the small intestine

www.xtrapapers.com

6 The diagram shows samples of blood from two different people as seen under a microscope.

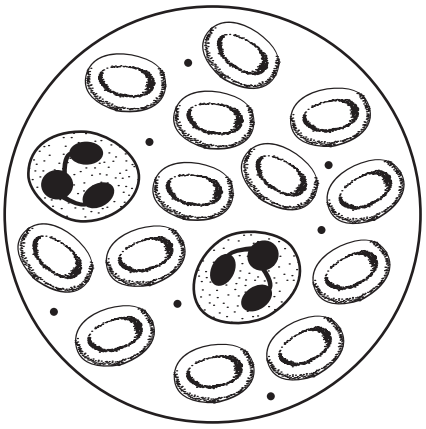

person X

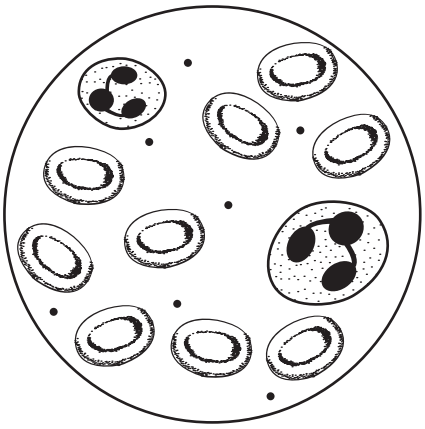

person Y

Compared with the blood of person Y, the blood of person X can

A carry out more phagocytosis.

B clot more easily.

C produce more antibodies.

D transport more oxygen.

7 Which process in living organisms does **not** use energy from respiration?

A growth

B movement

C photosynthesis

D temperature maintenance

8 A person touches a hot object which triggers a reflex action.

In which order does the signal travel in the reflex arc?

A relay neurone → spinal cord → sensory neurone

B sensory neurone → spinal cord → motor neurone

C spinal cord → sensory neurone → stimulus

D stimulus → motor neurone → spinal cord

www.xtrapapers.com

9 Which statement about reproduction is correct?

A Asexual reproduction involves the formation of haploid zygotes.

B Asexual reproduction produces offspring from two parents.

C Sexual reproduction involves the formation of diploid gametes.

D Sexual reproduction produces offspring that are genetically dissimilar.

10

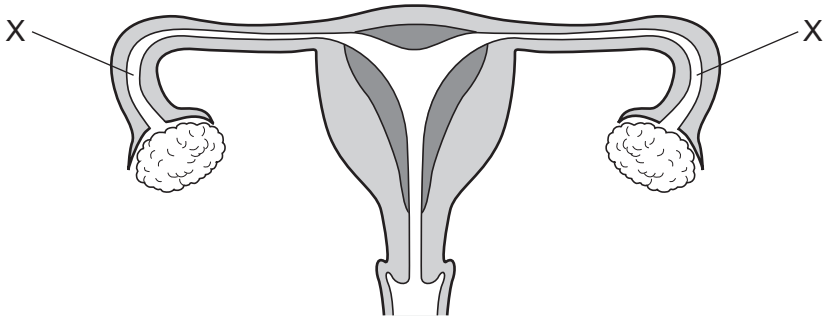

The diagram shows the female reproductive system.

Sometimes the tubes at X can become blocked.

What is the result of this?

A Eggs cannot reach the uterus.

B Menstruation is prevented.

C Ovulation is prevented.

D Sperms cannot reach the uterus.

11 Which process is responsible for the flow of energy along a food chain?

A excretion

B feeding

C respiration

D seed dispersal

www.xtrapapers.com

12 What can directly result from deforestation?

	build-up of atmospheric methane	flooding	loss of species
A	✓	✓	✗
B	✓	✗	✗
C	✗	✓	✓
D	✗	✗	✓

13 In the carbon cycle, which process removes carbon dioxide from the atmosphere?

A combustion

B decomposition

C photosynthesis

D respiration

14 The colours in an ink can be separated by chromatography.

Which diagram shows the correct way to set up the apparatus?

A

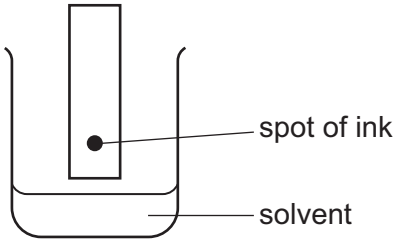

B

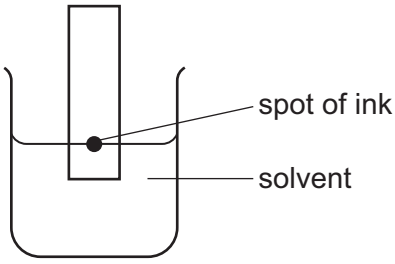

C

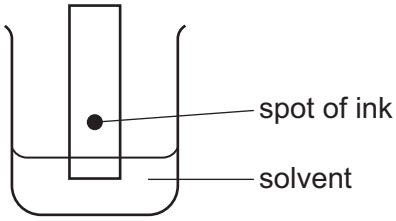

D

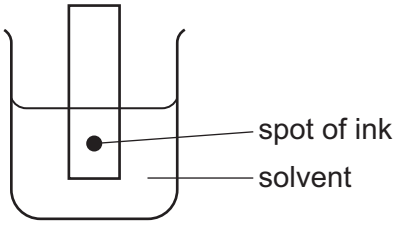

www.xtrapapers.com

15

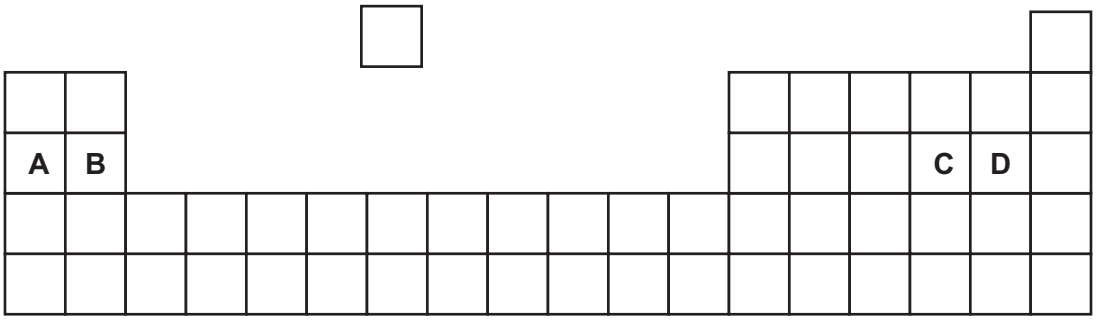

The positions of four elements are shown on the outline of part of the Periodic Table.

Which element forms an ion with a charge of 2+?

16 When dilute sulfuric acid is electrolysed using inert electrodes two gases are produced.

Which two gases are formed?

A hydrogen and hydrogen sulfide

B hydrogen and oxygen

C hydrogen and sulfur dioxide

D oxygen and sulfur dioxide

17

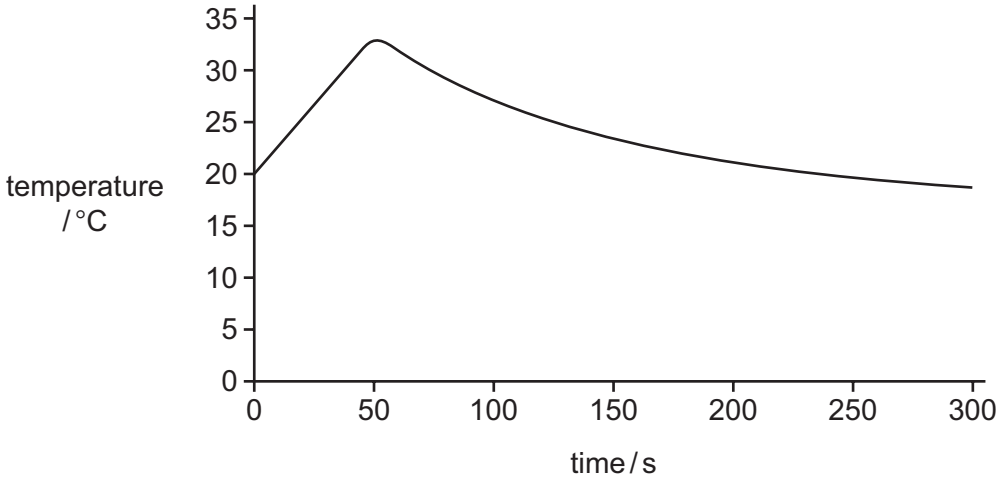

When sodium hydroxide and hydrochloric acid are mixed they react immediately.

The graph shows how the temperature of the mixture changes over time.

Which type of chemical reaction takes place?

A both endothermic and exothermic

B endothermic

C exothermic

D neither endothermic nor exothermic

www.xtrapapers.com

18 Pure iron can be extracted from iron oxide using carbon monoxide.

The equation for the reaction is

iron oxide + carbon monoxide → iron + carbon dioxide

Which row shows what happens to the iron oxide and carbon monoxide?

	iron oxide	carbon monoxide
A	oxidised	oxidised
B	oxidised	reduced
C	reduced	oxidised
D	reduced	reduced

19 Hydrogen and oxygen react explosively to form water.

Which words describe this reaction?

	combustion	oxidation
A	✓	✓
B	✓	✗
C	✗	✓
D	✗	✗

key
✓ = yes
✗ = no

20 Which processes are used to obtain crystals of sodium chloride from a mixture of sodium chloride and sand in water?

	first stage	second stage
A	crystallise	neutralise
B	evaporate	filter
C	filter	dissolve
D	filter	evaporate

21 What is observed when aqueous barium ions are added to sulfuric acid?

A blue precipitate

B brown gas

C colourless gas

D white precipitate

www.xtrapapers.com

22 Elements X, Y and Z are the first three members of a group in the Periodic Table.

The elements are soft.

The elements react vigorously with water to produce hydrogen.

In which group of the Periodic Table are X, Y and Z found?

A Group 0

B Group I

C Group II

D Group VII

23 The table shows information about some minerals.

mineral	chemical formula
bauxite	Al_2O_3
galena	PbS
hematite	Fe_2O_3
rutile	TiO_2

Which minerals contain a transition element?

A bauxite and galena

B bauxite and hematite

C galena and rutile

D hematite and rutile

www.xtrapapers.com

24

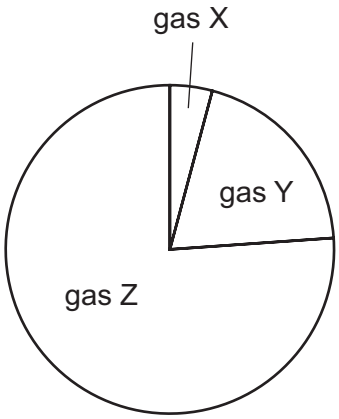

Air is a mixture of gases.

The diagram shows the composition of air.

What are gases X, Y and Z?

	gas X	gas Y	gas Z
A	N_2	O_2	noble gases, CO_2, H_2O
B	noble gases, CO_2, H_2O	N_2	O_2
C	noble gases, CO_2, H_2O	O_2	N_2
D	O_2	noble gases, CO_2, H_2O	N_2

25 When limestone is heated, the following reaction takes place.

limestone → lime + carbon dioxide

What are the chemical names of limestone and lime and which type of reaction does the limestone undergo?

	limestone	lime	type of reaction
A	calcium carbonate	calcium oxide	reduction
B	calcium carbonate	calcium oxide	thermal decomposition
C	calcium oxide	calcium carbonate	reduction
D	calcium oxide	calcium carbonate	thermal decomposition

www.xtrapapers.com

26 The hydrocarbon dodecane has the formula $C_{12}H_{26}$.

Dodecane forms ethene and some ethane when it is heated.

What is the name of the process?

A cracking

B distillation

C evaporation

D fractional distillation

27 A fuel used for cooking food is the hydrocarbon …1… that burns in an …2… reaction.

Which words correctly complete gaps 1 and 2?

	1	2
A	coke	endothermic
B	coke	exothermic
C	methane	endothermic
D	methane	exothermic

28 The circuit of a motor racing track is 3.0 km in length. In a race, a car goes 25 times round the circuit in 30 minutes.

What is the average speed of the car?

A 75 km / hour

B 90 km / hour

C 150 km / hour

D 750 km / hour

www.xtrapapers.com

29

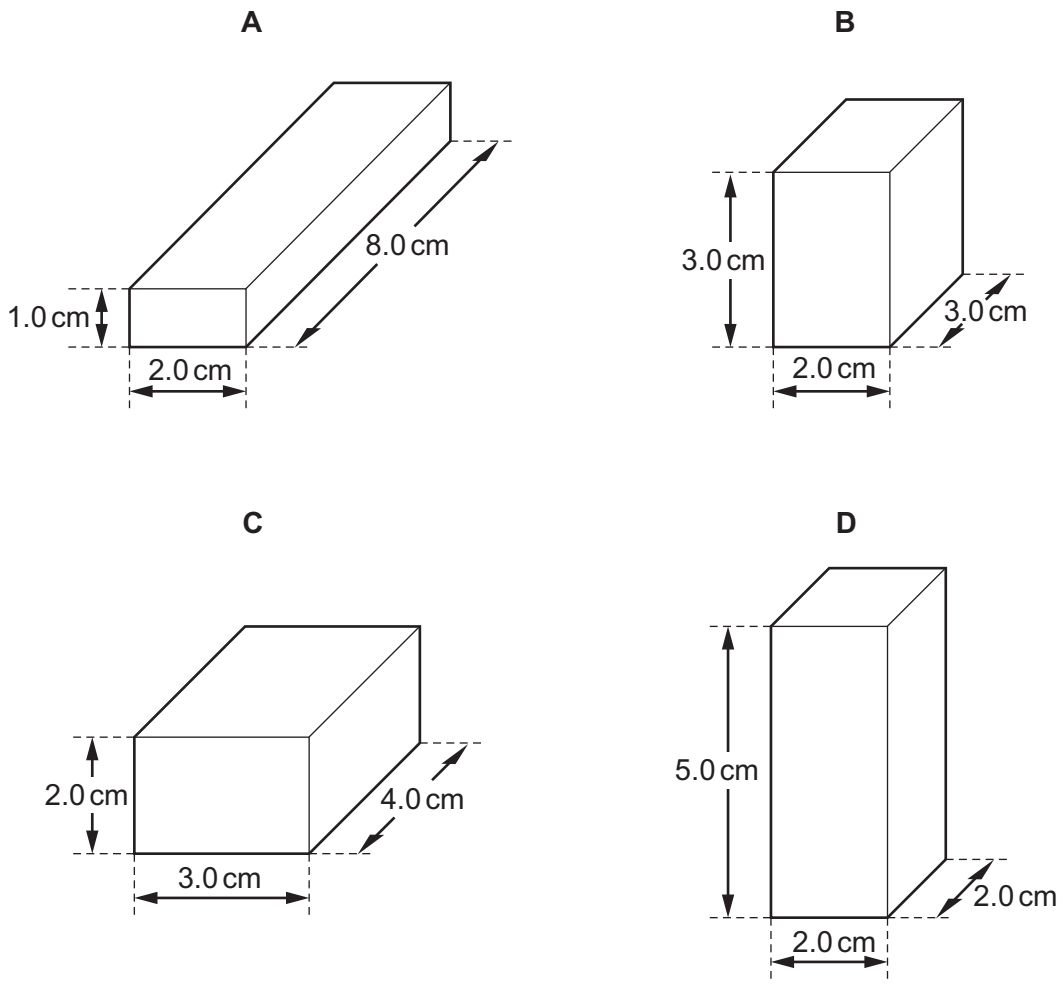

The diagrams show four solid blocks with the same mass.

Which block is made from the **least** dense material?

30

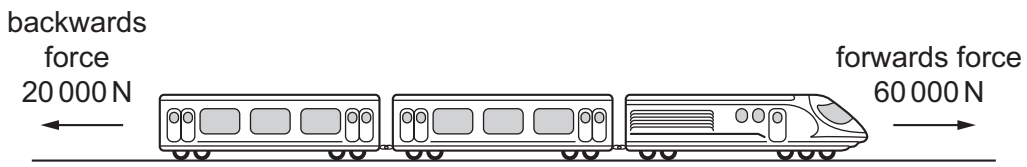

A train travels along a horizontal track at constant speed. Two of the forces acting on the train are shown in the diagram.

A force of air resistance is also acting on the train to give it a resultant force of zero.

What is this air resistance force?

A 40 000 N backwards

B 80 000 N backwards

C 40 000 N forwards

D 80 000 N forwards

www.xtrapapers.com

31 What is the source of the energy converted by a hydro-electric power station?

A chemical energy of oil

B gravitational energy of falling water

C kinetic energy of waves

D thermal energy of hot rocks

32 Which is the best description of the molecules in a solid at 0 °C?

A close together and moving from one position to another and changing places with other molecules

B close together and vibrating about a fixed position

C far apart and moving from one position to another and changing places with other molecules

D far apart and not moving at all

33 There is a vacuum between the double walls of a vacuum flask.

Which types of heat transfer are reduced by the vacuum?

A conduction, convection and radiation

B conduction and convection only

C conduction and radiation only

D convection and radiation only

www.xtrapapers.com

34 The diagrams show examples of wave motion.

1

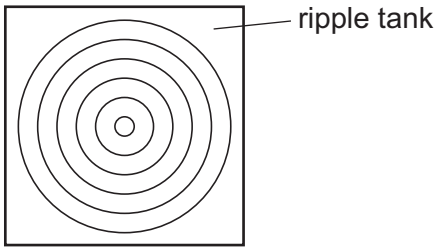

waves on water

2

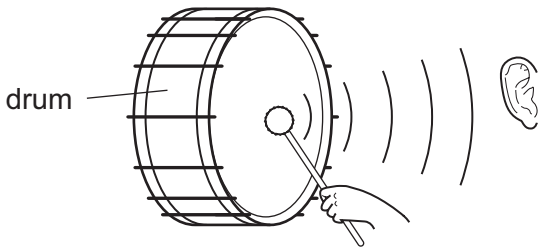

waves in air

3

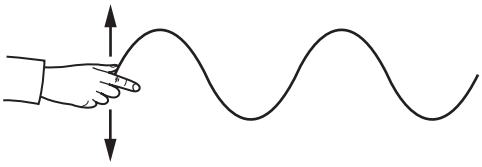

waves on a rope

4

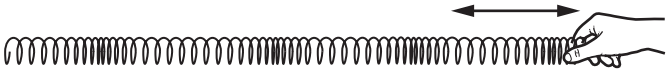

waves in a spring
(as shown)

Which waves are longitudinal?

A 1 only

B 2 and 3 only

C 2, 3 and 4 only

D 2 and 4 only

www.xtrapapers.com

35

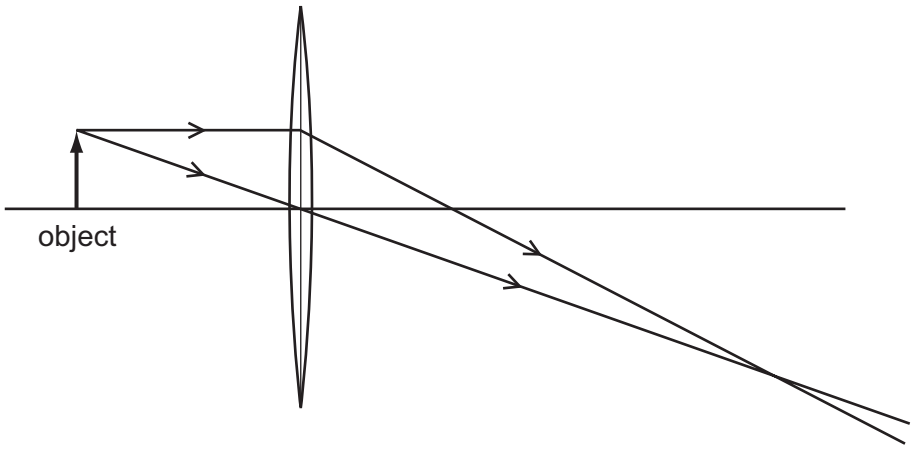

The diagram shows two rays of light passing through a converging lens.

Which type of image is formed?

A inverted and larger than the object

B inverted and smaller than the object

C upright (erect) and larger than the object

D upright (erect) and smaller than the object

36

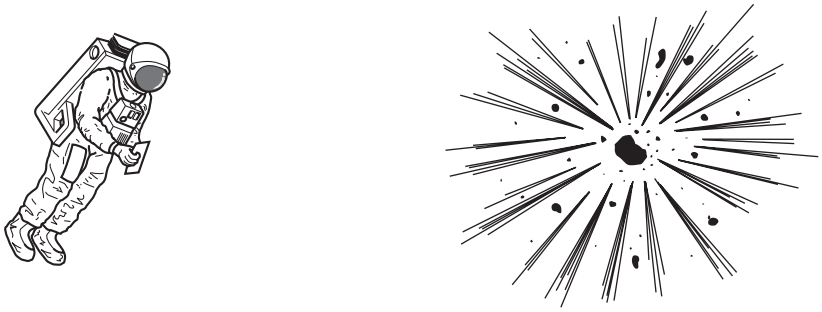

An explosion experiment is carried out on Earth. The experiment is repeated by an astronaut in space where there is no gas or air.

How does the explosion sound to the astronaut in space?

A slightly louder than on Earth

B the same loudness as on Earth

C slightly quieter than on Earth

D completely silent

www.xtrapapers.com

37 A student makes a permanent magnet using a piece of metal and a magnetising coil.

Which metal should she use?

A aluminium

B copper

C iron

D steel

38

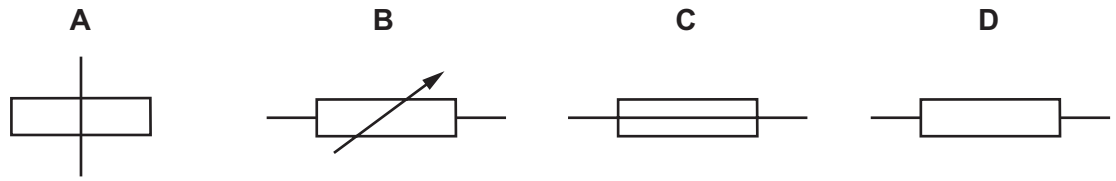

What is the symbol for a fuse?

39

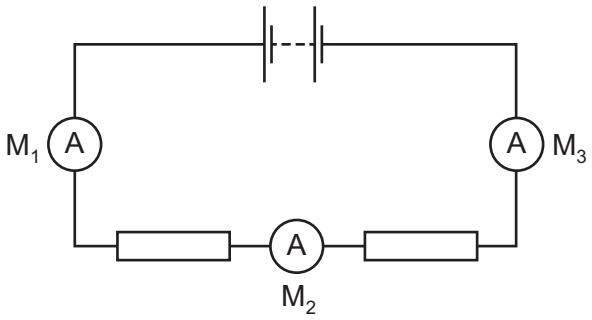

The diagram shows a battery connected to two resistors. Three ammeters M_1, M_2 and M_3 are connected in the circuit.

Meter M_1 reads 1.0 A.

What are the readings on M_2 and on M_3?

	reading on M_2 / A	reading on M_3 / A
A	0.5	0.0
B	0.5	0.5
C	0.5	1.0
D	1.0	1.0

www.xtrapapers.com

40 Which type of radiation has the greatest ionising effect?

A infra-red rays

B α–particles

C β–particles

D γ–rays

www.xtrapapers.com

BLANK PAGE

www.xtrapapers.com

BLANK PAGE

www.xtrapapers.com

DATA SHEET
The Periodic Table of the Elements

Group I	Group II											Group III	Group IV	Group V	Group VI	Group VII	Group 0
							1 **H** Hydrogen 1										4 **He** Helium 2
7 **Li** Lithium 3	9 **Be** Beryllium 4											11 **B** Boron 5	12 **C** Carbon 6	14 **N** Nitrogen 7	16 **O** Oxygen 8	19 **F** Fluorine 9	20 **Ne** Neon 10
23 **Na** Sodium 11	24 **Mg** Magnesium 12											27 **Al** Aluminium 13	28 **Si** Silicon 14	31 **P** Phosphorus 15	32 **S** Sulfur 16	35.5 **Cl** Chlorine 17	40 **Ar** Argon 18
39 **K** Potassium 19	40 **Ca** Calcium 20	45 **Sc** Scandium 21	48 **Ti** Titanium 22	51 **V** Vanadium 23	52 **Cr** Chromium 24	55 **Mn** Manganese 25	56 **Fe** Iron 26	59 **Co** Cobalt 27	59 **Ni** Nickel 28	64 **Cu** Copper 29	65 **Zn** Zinc 30	70 **Ga** Gallium 31	73 **Ge** Germanium 32	75 **As** Arsenic 33	79 **Se** Selenium 34	80 **Br** Bromine 35	84 **Kr** Krypton 36
85 **Rb** Rubidium 37	88 **Sr** Strontium 38	89 **Y** Yttrium 39	91 **Zr** Zirconium 40	93 **Nb** Niobium 41	96 **Mo** Molybdenum 42	**Tc** Technetium 43	101 **Ru** Ruthenium 44	103 **Rh** Rhodium 45	106 **Pd** Palladium 46	108 **Ag** Silver 47	112 **Cd** Cadmium 48	115 **In** Indium 49	119 **Sn** Tin 50	122 **Sb** Antimony 51	128 **Te** Tellurium 52	127 **I** Iodine 53	131 **Xe** Xenon 54
133 **Cs** Caesium 55	137 **Ba** Barium 56	139 **La** Lanthanum 57 *	178 **Hf** Hafnium 72	181 **Ta** Tantalum 73	184 **W** Tungsten 74	186 **Re** Rhenium 75	190 **Os** Osmium 76	192 **Ir** Iridium 77	195 **Pt** Platinum 78	197 **Au** Gold 79	201 **Hg** Mercury 80	204 **Tl** Thallium 81	207 **Pb** Lead 82	209 **Bi** Bismuth 83	**Po** Polonium 84	**At** Astatine 85	**Rn** Radon 86
Fr Francium 87	226 **Ra** Radium 88	227 **Ac** Actinium 89 †															

140 **Ce** Cerium 58	141 **Pr** Praseodymium 59	144 **Nd** Neodymium 60	**Pm** Promethium 61	150 **Sm** Samarium 62	152 **Eu** Europium 63	157 **Gd** Gadolinium 64	159 **Tb** Terbium 65	162 **Dy** Dysprosium 66	165 **Ho** Holmium 67	167 **Er** Erbium 68	169 **Tm** Thulium 69	173 **Yb** Ytterbium 70	175 **Lu** Lutetium 71
232 **Th** Thorium 90	**Pa** Protactinium 91	238 **U** Uranium 92	**Np** Neptunium 93	**Pu** Plutonium 94	**Am** Americium 95	**Cm** Curium 96	**Bk** Berkelium 97	**Cf** Californium 98	**Es** Einsteinium 99	**Fm** Fermium 100	**Md** Mendelevium 101	**No** Nobelium 102	**Lr** Lawrencium 103

*58-71 Lanthanoid series
†90-103 Actinoid series

Key

a	a = relative atomic mass
X	**X** = atomic symbol
b	b = proton (atomic) number

The volume of one mole of any gas is 24 dm^3 at room temperature and pressure (r.t.p.).

To avoid the issue of disclosure of answer-related information to candidates, all copyright acknowledgements are reproduced online in the Cambridge International Examinations Copyright Acknowledgements Booklet. This is produced for each series of examinations and is freely available to download at www.cie.org.uk after the live examination series.

© UCLES 2015