www.xtrapapers.com
www.PapaCambridge.com

UNIVERSITY OF CAMBRIDGE INTERNATIONAL EXAMINATIONS
International General Certificate of Secondary Education

CANDIDATE NAME

CENTRE NUMBER

CANDIDATE NUMBER

0672942237

TRAVEL AND TOURISM **0471/01**

Core Module **May/June 2007**

2 hours

Candidates answer on the Question Paper.

No Additional Materials are required.

READ THESE INSTRUCTIONS FIRST

Write your Centre number, candidate number and name on all the work you hand in.
Write in dark blue or black pen.
You may use a soft pencil for any diagrams, graphs or rough working.
Do not use staples, paper clips, highlighters, glue or correction fluid.
DO **NOT** WRITE IN ANY BARCODES.

Answer **all** questions.

At the end of the examination, fasten all your work securely together.
The number of marks is given in brackets [ ] at the end of each question or part question.

For Examiner's Use	
1	
2	
3	
4	
Total	

This document consists of **16** printed pages.

© UCLES 2007

www.xtrapapers.com
www.PapaCambridge.com

Question 1

Photograph A

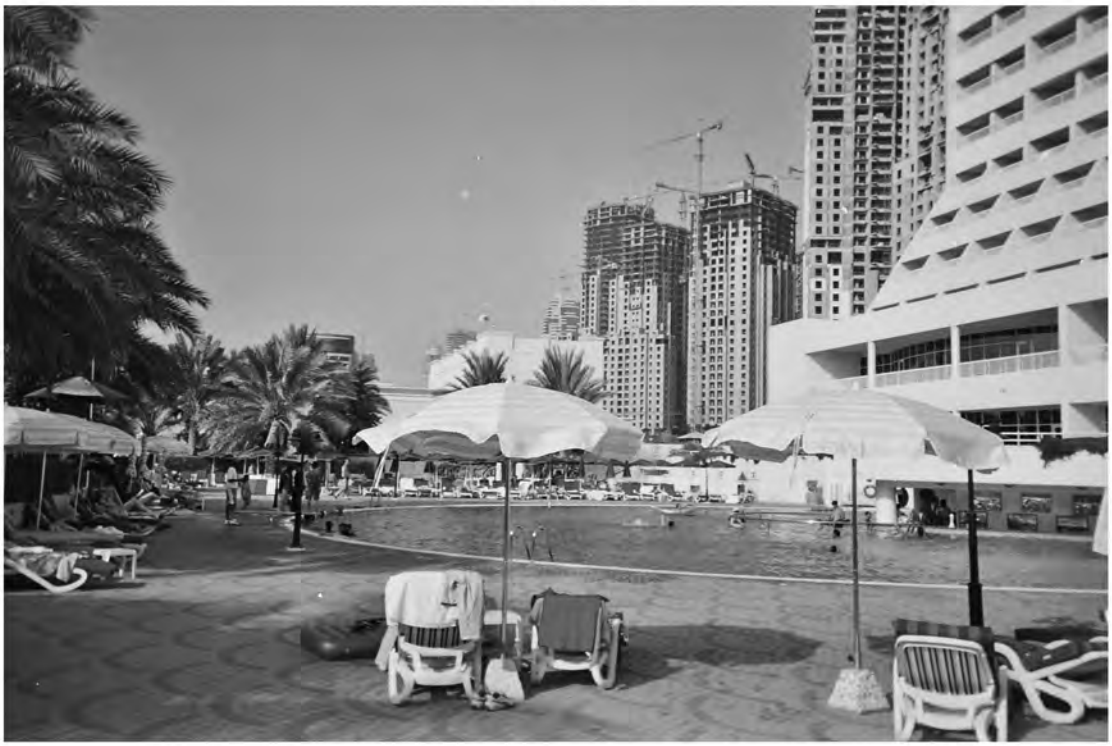

Photograph B

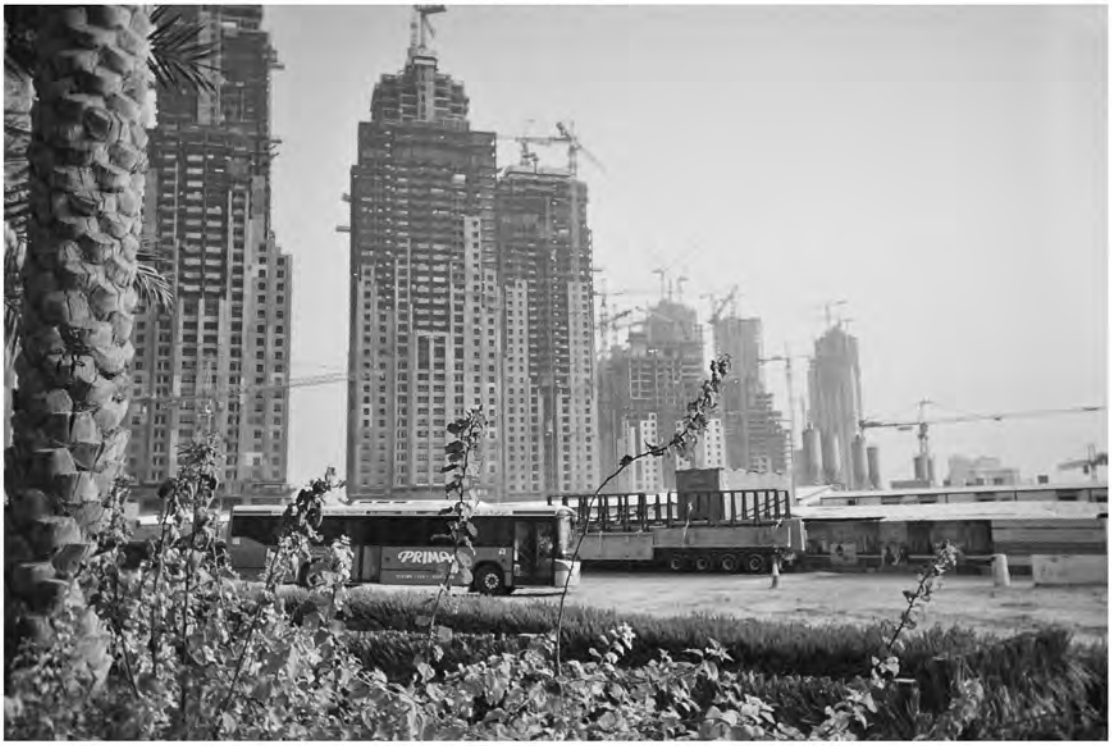

Fig. 1

www.xtrapapers.com

www.PapaCambridge.com

For Examiner's

Refer to Fig. 1. Photographs A and B show part of the new developments taking place ne the new marina complex in Dubai.

(a) State **three** impacts that the development work may have on guests staying at the hotel in Photograph A.

.....

.....

..... [3]

(b) Explain **two** reasons why foreign buyers may be attracted to the new developments shown in Photographs A and B.

.....

.....

.....

..... [4]

(c) Many visitors to Dubai will be travelling as part of a package holiday.

(i) State **four** components usually included in the price of a package holiday.

.....

.....

.....

..... [4]

www.xtrapapers.com

www.PapaCambridge.com

For Examiner's

(ii) Describe **four** ancillary services that a travel agency would be likely to offer at the time of booking a package holiday.

.....

.....

.....

.....

.....

.....

.....

.....

.....

.....

.....

..... [8]

www.xtrapapers.com

www.PapaCambridge.com

For Examiner's

(d) Explain the range of services that are provided for passengers with special ne
major international airports.

.....

.....

.....

.....

.....

.....

.....

.....

.....

.....

.....

.....

.....

.....

.....

..... [6]

[Total : 25]

www.xtrapapers.com
www.PapaCambridge.com

Question 2

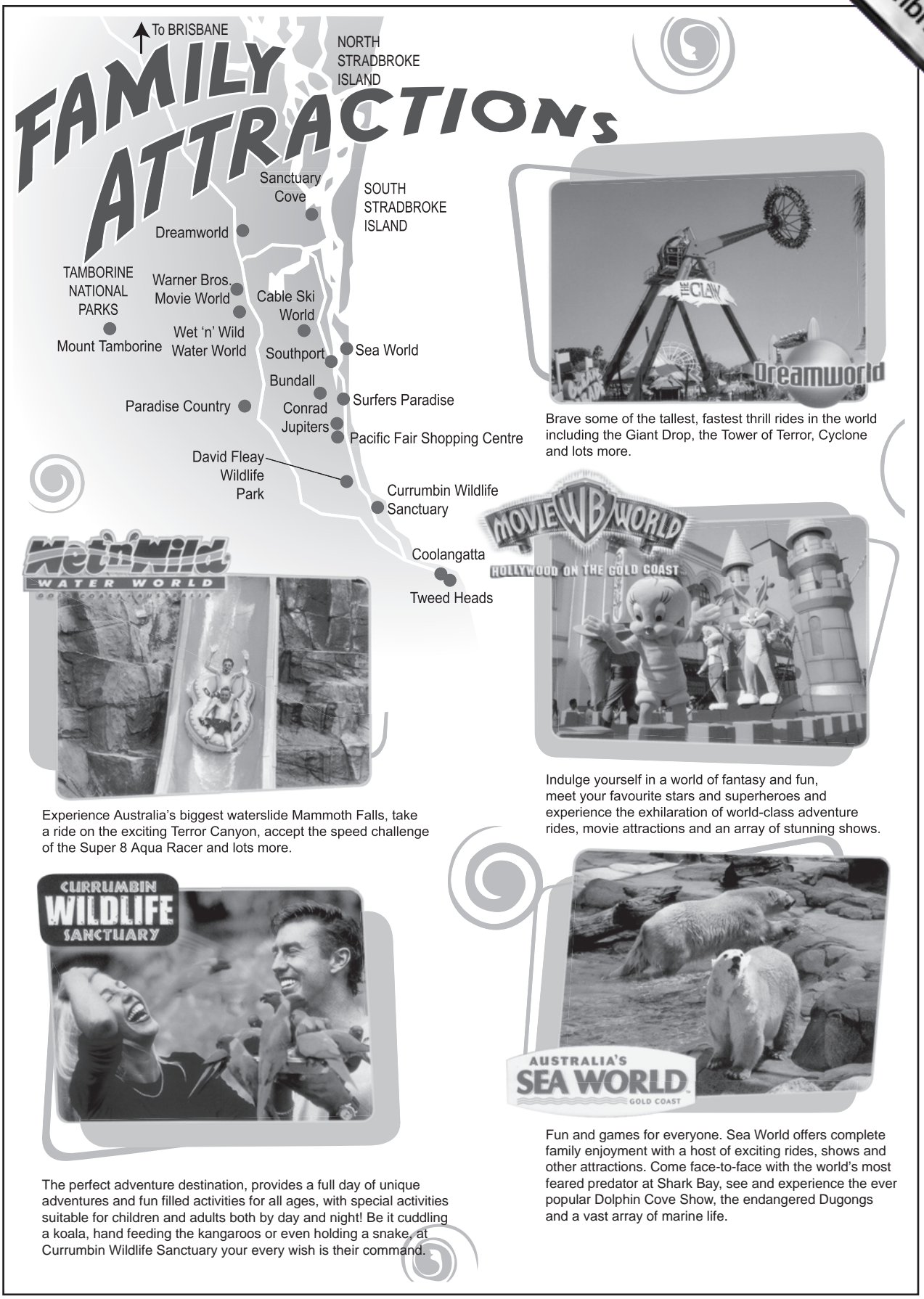

Fig. 2

www.xtrapapers.com

www.PapaCambridge.com

For Examiner's

Refer to Fig. 2, part of a promotional leaflet for holidays to Australia's Gold Coast.

(a) Using only evidence from Fig. 2

(i) identify **three** thrill rides at Dreamworld

.....

.....

..... [3]

(ii) identify **three** activities for visitors at Currumbin Wildlife Sanctuary.

.....

.....

..... [3]

(b) Explain **three** advantages for tourists of hiring a car when visiting this part of Australia.

.....

.....

.....

.....

.....

..... [6]

www.xtrapapers.com

www.PapaCambridge.com

For
iner's

(c) The area around Mount Tamborine contains several National Parks.

(i) Briefly describe the purpose of National Parks.

.....

.....

.....

..... [3]

(ii) Explain **two** environmental problems caused by visitors to National Parks.

.....

.....

.....

.....

.....

..... [4]

www.xtrapapers.com

www.PapaCambridge.com

For Examiner's

(d) Evaluate the different ways in which a new tourist facility in an Australian Nationa
might promote itself to potential customers.

.....

.....

.....

.....

.....

.....

.....

.....

.....

.....

.....

.....

.....

.....

.....

..... [6]

[Total : 25]

www.xtrapapers.com
www.PapaCambridge.com

Question 3

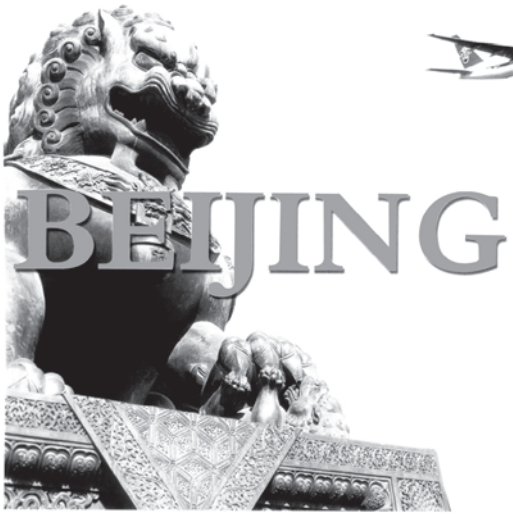

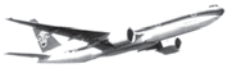

中国南方航空
CHINA SOUTHERN

NO-ONE OFFERS YOU MORE...

Air Ticket with Free Tour Packages

As the first Chinese professional travel agency to arrange mystical trips to China for guests from the Middle East, Tourism Development Company Ltd. of the China Southern Airlines Group will, via excellent itineraries and high-quality service, accompany you to experience the "Oriental Glamour". In the homeland for dragons, your tour will be perfectly customised by us.

We offer you real VIP treatment and complete personalised service. During your stay in China, the VIP service includes new ideas, attractive benefits and loads of tours and hotel options.

Dubai / Beijing / Dubai $601/pax (Economy Class)
All fare holders can stay FREE at our hotels and also receive FREE city tour.
There are 2 options for the free package of your choice as below.

OPTION 1
- 1 night 3* hotel accommodation with breakfast
- 1 day Beijing City Tour with 2 meals and English tour guide
- Transfer APT/HTL/APT

OPTION 2
- 2 night 4* hotel accommodation with breakfast
- Transfer APT/HTL/APT

N.B.: You can choose any one of the itineraries for your city tour as below.

Itinerary One: After breakfast at hotel, you will proceed to the Tian An Men Square. Then go to visit the Forbidden City, the Imperial Palace where the Chinese emperors of Ming and Qing dynasties lived. After lunch, visit the Summer Palace in the afternoon.

Itinerary Two: Breakfast at hotel. Visit the famous attraction The Great Wall, one of the "Seven Wonders in the World".
And then explore the Ming tombs after lunch.

Not included in package:
- Air tax
- Personal expenses

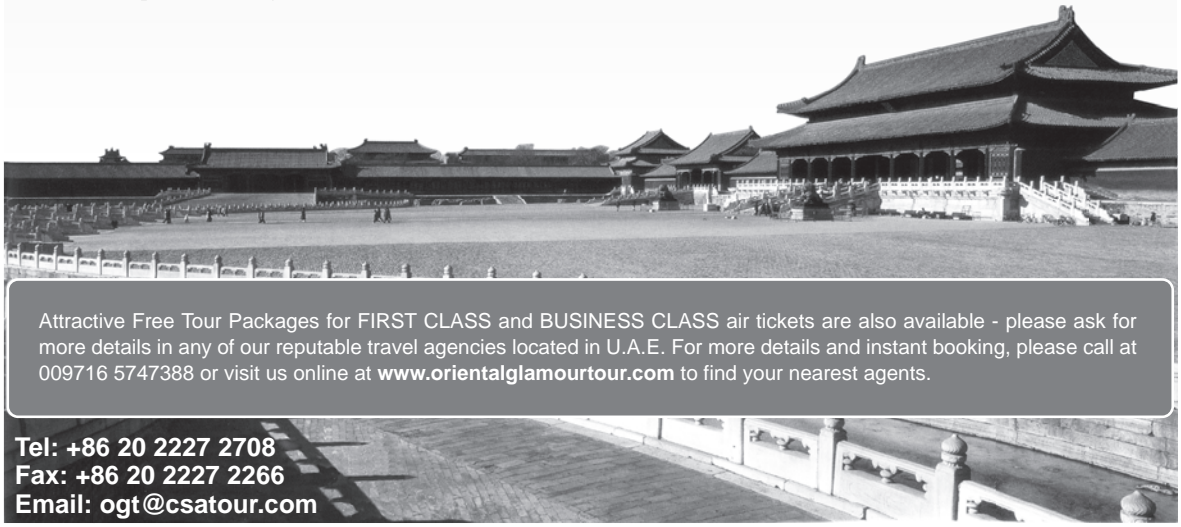

Attractive Free Tour Packages for FIRST CLASS and BUSINESS CLASS air tickets are also available - please ask for more details in any of our reputable travel agencies located in U.A.E. For more details and instant booking, please call at 009716 5747388 or visit us online at **www.orientalglamourtour.com** to find your nearest agents.

Tel: +86 20 2227 2708
Fax: +86 20 2227 2266
Email: ogt@csatour.com

Fig. 3

www.xtrapapers.com

www.PapaCambridge.com

For Examiner's

Refer to Fig. 3, a promotional advertisement by China Southern Airlines.

(a) Identify the **five** attractions included in the city tour itineraries.

.....

.....

.....

.....

..... [5]

(b) This Beijing package is aimed at the United Arab Emirates (U.A.E.) market.

(i) State the basic cost of the advertised package.

..... [1]

(ii) Identify the departure airport used.

..... [1]

(iii) State whether Beijing time will be in advance or behind U.A.E.

..... [1]

(iv) Identify the **two** items not included in the package.

.....

..... [2]

(v) Suggest reasons why this product is being introduced in the U.A.E.

.....

.....

..... [3]

www.xtrapapers.com

www.PapaCambridge.com

For Examiner's Use

(c) The package can be upgraded to include a business class flight. Explain **three** advantages for passengers who upgrade.

.....

.....

.....

.....

.....

.....

.....

.....

.....

..... [6]

www.xtrapapers.com

www.PapaCambridge.com

For Examiner's

(d) Using information from Fig. 3, explain why an integrated tour operator, such as Southern Airlines, is able to achieve cost savings.

.....

.....

.....

.....

.....

.....

.....

.....

.....

.....

.....

.....

.....

.....

.....

..... [6]

[Total : 25]

www.xtrapapers.com
www.PapaCambridge.com

Question 4

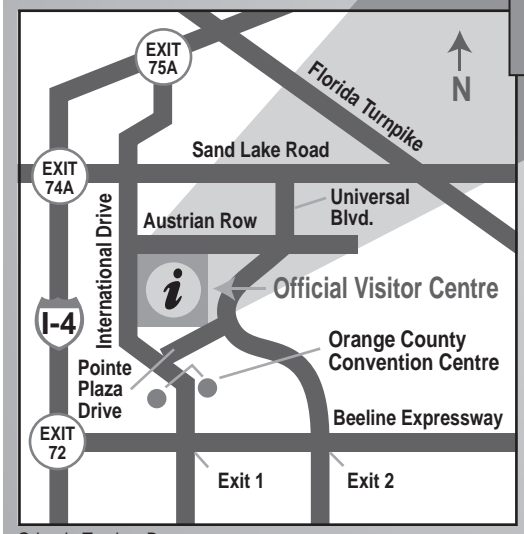

ORLANDO'S OFFICIAL VISITOR CENTRE

Your first must-see attraction.

OFFICIAL VISITOR CENTRE

Orlando Tourism Bureau

To see Orlando the proper way, make the Official Visitor Centre your first stop. Whether you need directions, a list of places to eat, attraction tickets, holiday-planning assistance or any other information, our cordial, multi-lingual Official Travel Counsellors are there to help you.

Orlando's only Official Visitor Centre is centrally located at the south-east corner of International Drive and Austrian Row.

The Official Visitor Centre:
- Open year-round (except 25 December) from 8 a.m. to 7 p.m.
- Discount attraction tickets available from 8 a.m. to 6 p.m.
- Complimentary assistance for every aspect of your Orlando holiday
- Official Orlando logo merchandise

ORLANDO

Orlando's Official Visitors Centre - 8273 International Drive, Suite 101 - 407-363-5872 - orlandoinfo.com/uk

Fig. 4

www.xtrapapers.com

www.PapaCambridge.com

For Examiner's

Refer to Fig. 4, an advertisement for Orlando's Visitor Centre in Florida.

(a) Identify **four** products/services available at the Centre.

.....

.....

.....

..... [4]

(b) Explain **three** personal skills that staff working at the Centre should possess.

.....

.....

.....

.....

.....

..... [6]

(c) Much of Florida has a sub-tropical climate. Give **three** reasons for each of the following:

(i) July and August are 'low season' months.

.....

.....

..... [3]

(ii) December is a 'high season' month.

.....

.....

..... [3]

www.xtrapapers.com
www.PapaCambridge.com

For Examiner's Use

(d) Briefly describe how visitors might use the Orange County Convention Centre.

.....

.....

.....

..... [3]

(e) Discuss the main economic benefits that tourism brings to destinations such as Orlando.

.....

.....

.....

.....

.....

.....

.....

.....

.....

.....

.....

.....

.....

.....

..... [6]

[Total : 25]

Copyright Acknowledgements:

Question 1 Photograph A	Mr J.D. Smith © UCLES.
Question 1 Photograph B	Mr J.D. Smith © UCLES.
Question 2	© Australia's Sea World, Gold Coast.
Question 3	© China Southern.
Question 4	© Orlando's Official Visitors Centre (www.orlandoinfo.com/uk)

Permission to reproduce items where third-party owned material protected by copyright is included has been sought and cleared where possible. Every reasonable effort has been made by the publisher (UCLES) to trace copyright holders, but if any items requiring clearance have unwittingly been included, the publisher will be pleased to make amends at the earliest possible opportunity.

University of Cambridge International Examinations is part of the Cambridge Assessment Group. Cambridge Assessment is the brand name of University of