www.xtrapapers.com
www.PapaCambridge.com

UNIVERSITY OF CAMBRIDGE INTERNATIONAL EXAMINATIONS
International General Certificate of Secondary Education

CANDIDATE NAME

CENTRE NUMBER

CANDIDATE NUMBER

8559577196

TRAVEL AND TOURISM **0471/01**

Core Module **May/June 2010**

2 hours

Candidates answer on the Question Paper.

No Additional Materials are required.

READ THESE INSTRUCTIONS FIRST

Write your Centre number, candidate number and name on all the work you hand in.
Write in dark blue or black pen.
You may use a soft pencil for any diagrams, graphs or rough working.
Do not use staples, paper clips, highlighters, glue or correction fluid.
DO **NOT** WRITE IN ANY BARCODES.

Answer **all** questions.

At the end of the examination, fasten all your work securely together.
The number of marks is given in brackets [ ] at the end of each question or part question.

For Examiner's Use	
1	
2	
3	
4	
Total	

This document consists of **14** printed pages and **2** blank pages.

© UCLES 2010

www.xtrapapers.com
www.PapaCambridge.com

Question 1

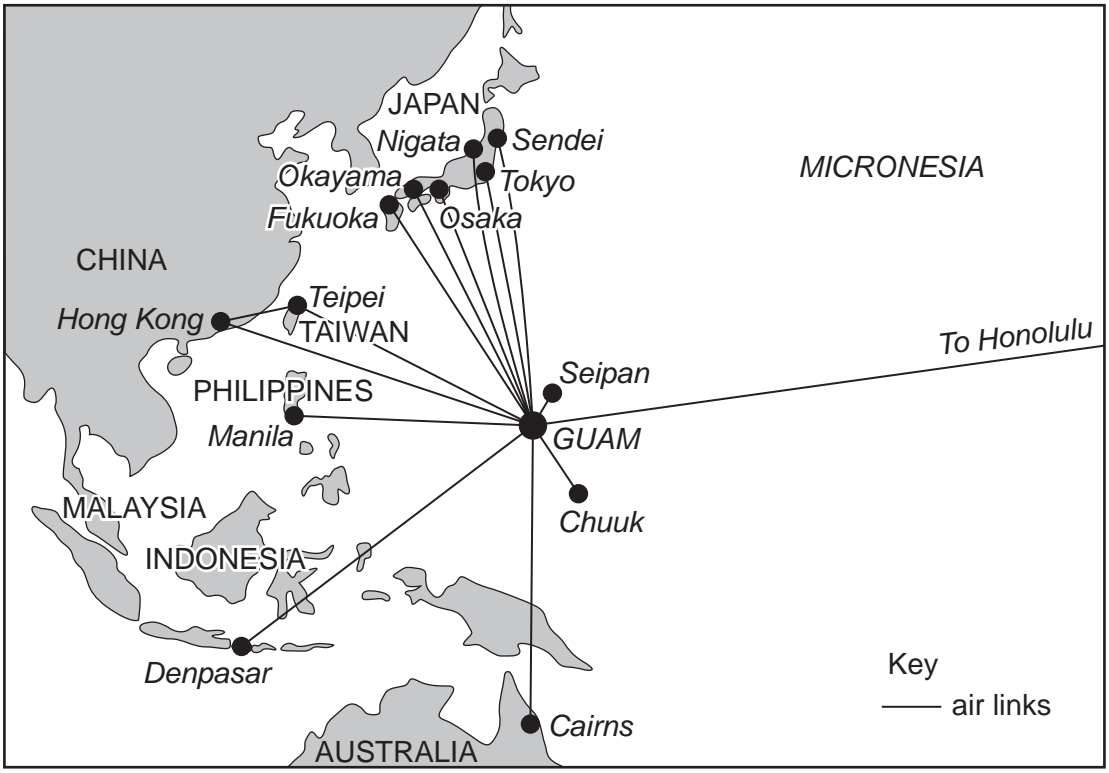

Fig. 1(a)

ANNUAL TOURISM SPENDING IN GUAM

Refer to Figs 1(a) and 1(b) which show tourism information about Guam (13º 30N, 144º 48E).

Component	Amount spent $US Millions
Accommodation	$353.7
Entertainment	$161.1
Transportation	$27.1
Food	$132.2
Retail	$492.9
TOTAL	$1 167

Fig. 1(b)

www.xtrapapers.com

www.PapaCambridge.com

For Examiner's Use

(a) State the following:

- The name of the ocean in which Guam is located.

.....

- The country with most direct links to Guam.

.....

- The term that best describes the climate of Guam.

.....

- Whether local time in Guam is in advance of or behind local time in Beijing.

..... [4]

(b) Fig. 1(b) shows evidence that visitors to Guam create a strong 'Multiplier Effect'. Identify and explain **three** ways in which the local economy is likely to benefit.

1 .....

.....

.....

2 .....

.....

.....

3 .....

.....

..... [6]

www.xtrapapers.com

www.PapaCambridge.com

For Examiner's Use

(c) Explain **three** ways in which the Guam Visitors Bureau could help to increase the number of international visitors to the destination.

1 .....

.....

.....

2 .....

.....

.....

3 .....

.....

..... [6]

(d) Most package holidays include airport transfers. Identify **three** stages in the transfer process.

1 .....

2 .....

3 ..... [3]

www.xtrapapers.com

www.PapaCambridge.com

For Examiner's Use

(e) Many small island destinations are visited by cruise ships. With reference to an example with which you are familiar, discuss the island's appeal to cruise ship visitors.

Chosen island destination .....

.....

.....

.....

.....

.....

.....

.....

.....

.....

.....

..... [6]

[Total: 25]

www.xtrapapers.com

www.PapaCambridge.com

For Examiner's

Question 2

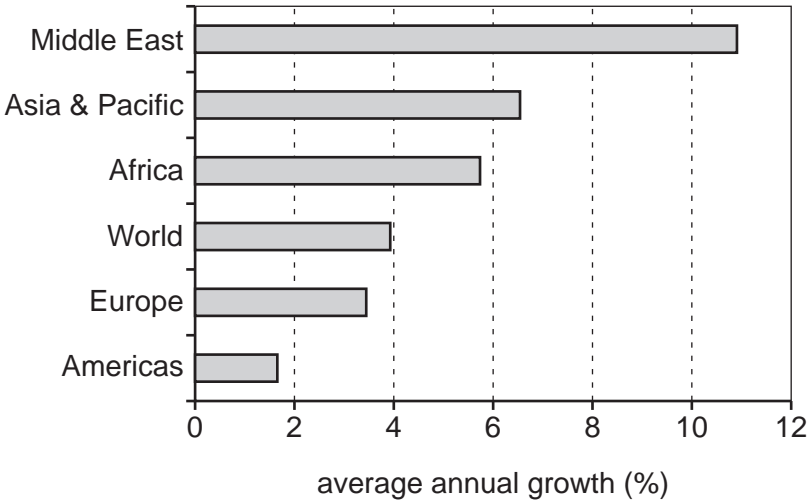

Fig. 2

Refer to Fig. 2, a graph showing the growth in world tourist arrivals for the period 1997-2007.

(a) State **four** categories into which tourists are usually classified according to their purpose of visit.

1 .....

2 .....

3 .....

4 ..... [4]

www.xtrapapers.com

www.PapaCambridge.com

For Examiner's Use

(b) With reference to Fig. 2, identify and comment on **three contrasting** variations in tourist arrivals for the period 1997-2007.

1 .....

.....

.....

2 .....

.....

.....

3 .....

.....

..... [6]

(c) Once at their chosen destination, international visitors are likely to visit a local Tourist Information Centre (TIC). State **three** services provided by a TIC and for each explain why an international visitor might use each service.

Service 1 .....

Explanation .....

.....

Service 2 .....

Explanation .....

.....

Service 3 .....

Explanation .....

..... [6]

www.xtrapapers.com

www.PapaCambridge.com

For Examiner's

(d) Holiday brochures are a source of information for international visitors. In the fo table, circle the **three** types of information usually found in holiday brochures:

List of cinemas	Details of supermarkets	Local climate statistics
Hotel descriptions	Cooking recipes	Local sport fixtures
Train timetables	Destination map	TV programme guide

[3]

(e) Evaluate the main security measures that are currently in place at major international airports.

.....

.....

.....

.....

.....

.....

.....

.....

.....

.....

.....

.....

.....

.....

..... [6]

[Total: 25]

www.xtrapapers.com
www.PapaCambridge.com

For
miner's
e

Question 3

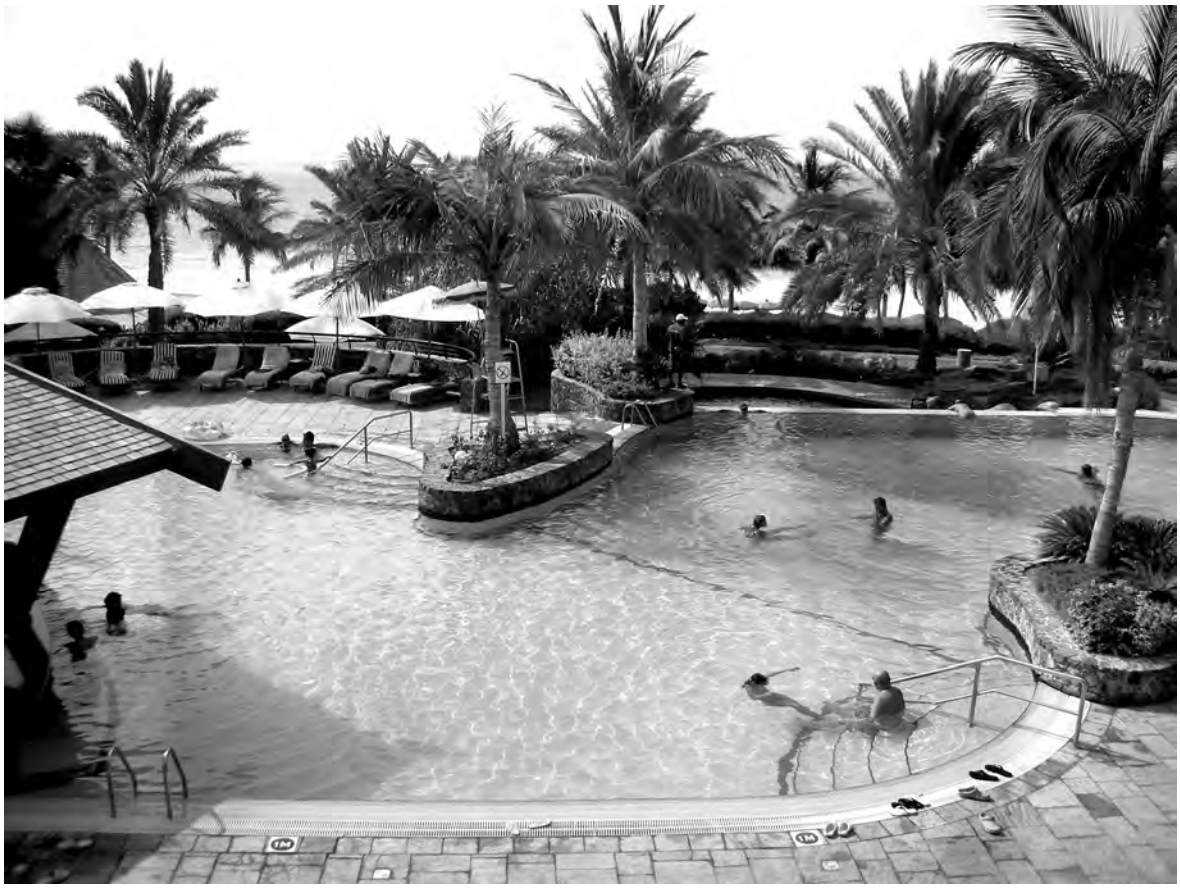

Fig. 3

Refer to Fig. 3, a photograph taken at a resort hotel's swimming pool.

(a) Identify and explain **three** ways in which the hotel has provided a safe and comfortable environment for guests.

1 .....

.....

.....

2 .....

.....

.....

3 .....

.....

..... [6]

www.xtrapapers.com
www.PapaCambridge.com

For
iner's

(b) The hotel holds a special buffet each weekend so that local residents can have
and make use of the pool and beach facilities for an inclusive price. Explain **three**
in which this offer might be promoted to local residents.

1 .....

.....

.....

2 .....

.....

.....

3 .....

.....

..... [6]

(c) Guests arriving for the weekend buffet are likely to be served by hotel staff, such as the ones shown in photographs A, B and C.

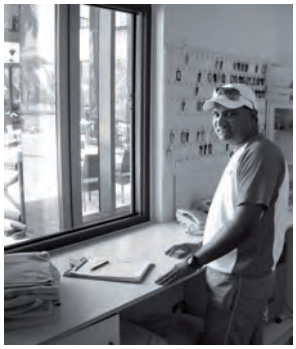	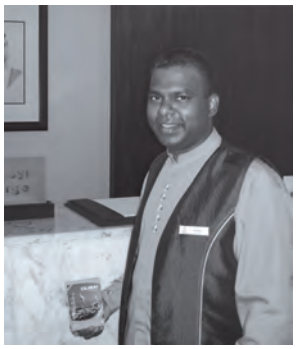	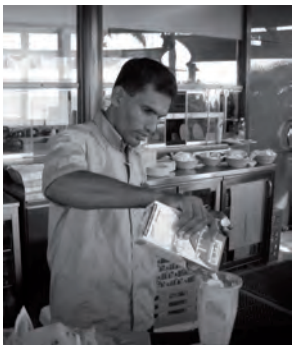
photograph A	photograph B	photograph C

Complete the table by identifying the member of staff most likely to have provided the following guest services.

Guest service	Photograph
Give directions, order a taxi	
Issue towels and locker keys	
Prepare a fruit cocktail to welcome guests	

[3]

www.xtrapapers.com

www.PapaCambridge.com

For Examiner's Use

(d) Outline **two** reasons to explain why all the hotel staff are in uniform.

1 .....

.....

.....

2 .....

.....

..... [4]

(e) Assess the essential personal skills that front of house hotel staff will be expected to possess.

.....

.....

.....

.....

.....

.....

.....

.....

.....

.....

.....

.....

.....

.....

..... [6]

[Total: 25]

www.xtrapapers.com
www.PapaCambridge.com

Question 4

Refer to Fig. 4, a news item about low cost flights in Uganda.

East Africa's first low-cost carrier scheduled to take flight

The region's first true low-cost airline, Fly540, will be starting operations from Uganda by the end of next month, after obtaining its Air Operator Certificate from the Uganda Civil Aviation Authority (CAA).

The news created excitement among travel agents and travellers, as a range of additional destinations may be offered for them from Entebbe, besides the twice-daily service already in place between Entebbe and Nairobi.

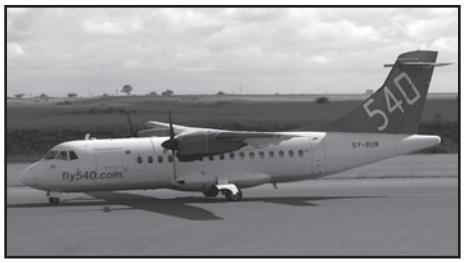

The airline is expected to register at least two ATR42 planes in Uganda and is presently putting final touches on its operations set up at the airport. The Fly540 sales and reservations office is strategically located opposite the main entrance of "Garden City", in Kampala. This is a prestigious shopping, entertainment and hospitality centre, which eases access for potential travellers. The airline also offers a state of the art booking engine via their website (www.fly540.com) to allow for direct internet bookings.

Since commencing Entebbe operations earlier in the year, the airline has already transported over 7 000 passengers on the route. There have been significant load increases recently, mainly at the expense of Air Uganda.

Fly540 is here to stay, and likely to expand, bringing new choices and destinations to Uganda. New operations, after Kenya and Uganda, are likely to take off in Tanzania and Angola before moving to other parts of Western Africa. Final confirmation is also expected soon about a partnership agreement with Rwandair, which would further boost Fly540's standing in the region.

Fig. 4

www.xtrapapers.com

www.PapaCambridge.com

For Examiner's

(a) Identify the following:

- The existing Fly540 route in East Africa.

  .....

- The type of aircraft used on this service.

  .....

- **Two** destinations likely to be added to the Fly540 route network in the future.

  1 .....

  2 .....

- **Two** airlines in competition with Fly540.

  1 .....

  2 ..... [6]

(b) Outline **two** reasons to explain why Fly540 chose to open a sales and reservations office opposite the main entrance of "Garden City".

1 .....

.....

.....

2 .....

.....

..... [4]

(c) Explain **two** advantages to Fly540's customers of using the Internet to make bookings.

1 .....

.....

.....

2 .....

.....

..... [4]

www.xtrapapers.com

www.PapaCambridge.com

For Examiner's Use

(d) Many tourists visit East Africa to see the wildlife. State **one** negative environmental impact caused by such tourists and explain **two** ways in which this impact might be controlled.

Chosen impact: .....

1 .....

.....

.....

2 .....

.....

..... [5]

(e) With reference to examples with which you are familiar, discuss why the 'Demonstration Effect' can cause serious social problems.

.....

.....

.....

.....

.....

.....

.....

.....

.....

.....

.....

.....

.....

..... [6]

[Total: 25]

www.xtrapapers.com

www.PapaCambridge.com

BLANK PAGE

www.xtrapapers.com
www.PapaCambridge.com

BLANK PAGE

Question 2 Figure 2 © Graph of Tourist Arrivals; www.earthtrends.wri.org.
Question 3 Photograph A J D Smith © UCLES.
Question 3 Photograph B J D Smith © UCLES.
Question 3 Photograph C J D Smith © UCLES.
Question 3 Figure 3 Photograph J.D Smith © UCLES.
Question 4 Figure 4 © www.eturbonews.com/4441/east-africas-first-low-cost-carrier-scheduled-take -flight

Permission to reproduce items where third-party owned material protected by copyright is included has been sought and cleared where possible. Every reasonable effort has been made by the publisher (UCLES) to trace copyright holders, but if any items requiring clearance have unwittingly been included, the publisher will be pleased to make amends at the earliest possible opportunity.

University of Cambridge International Examinations is part of the Cambridge Assessment Group. Cambridge Assessment is the brand name of University of