www.xtrapapers.com
www.PapaCambridge.com

UNIVERSITY OF CAMBRIDGE INTERNATIONAL EXAMINATIONS
International General Certificate of Secondary Education

21ST CENTURY SCIENCE (EXTENDED) **0608/02**

Paper 2 Multiple Choice **October/November 2009**

1 hour

Additional Materials: Multiple Choice Answer Sheet
Soft clean eraser
Soft pencil (type B or HB is recommended)

2460194638

READ THESE INSTRUCTIONS FIRST

Write in soft pencil.
Do not use staples, paper clips, highlighters, glue or correction fluid.
Write your name, Centre number and candidate number on the Answer Sheet in the spaces provided unless this has been done for you.

There are **forty** questions on this paper. Answer **all** questions. For each question there are four possible answers **A**, **B**, **C** and **D**.
Choose the **one** you consider correct and record your choice in **soft pencil** on the separate Answer Sheet.

Read the instructions on the Answer Sheet very carefully.

Each correct answer will score one mark. A mark will not be deducted for a wrong answer.
Any rough working should be done in this booklet.
You may use a calculator.

This document consists of **16** printed pages and **4** blank pages.

© UCLES 2009

www.xtrapapers.com
www.PapaCambridge.com

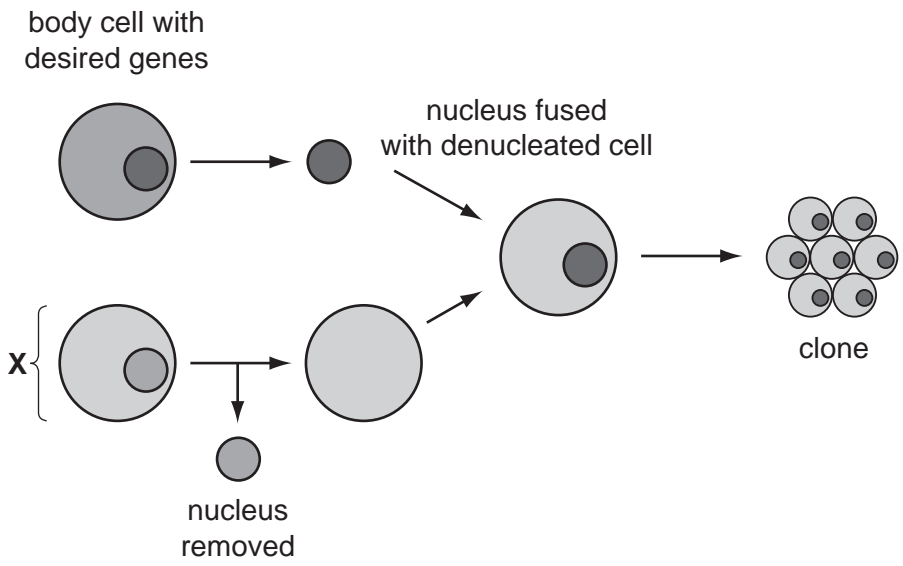

1 What does the structure labelled **X** represent?

A bacteria

B egg cell

C male gamete

D zygote

2 Why is it difficult to design a vaccine against HIV?

A The virus contains DNA.

B The virus is made of protein.

C The virus multiplies slowly.

D The virus mutates rapidly.

www.xtrapapers.com

www.PapaCambridge.com

3 Ten samples of bacteria from a hospital were tested with antibiotic X.

The table shows the percentage of the bacteria that were killed in each sample.

sample	percentage of bacteria killed
1	70
2	63
3	71
4	77
5	85
6	65
7	64
8	75
9	72
10	69

What are the reasons for the differences in percentages?

1 the antibiotic was tested for safety and effectiveness using human cells grown in the laboratory

2 the bacteria in different parts of the hospital vary

3 the method used caused the results to vary slightly

4 the patients in the hospital always complete their course of antibiotic

A 1 and 2 **B** 2 and 3 **C** 1 and 4 **D** 3 and 4

www.xtrapapers.com
www.PapaCambridge.com

4

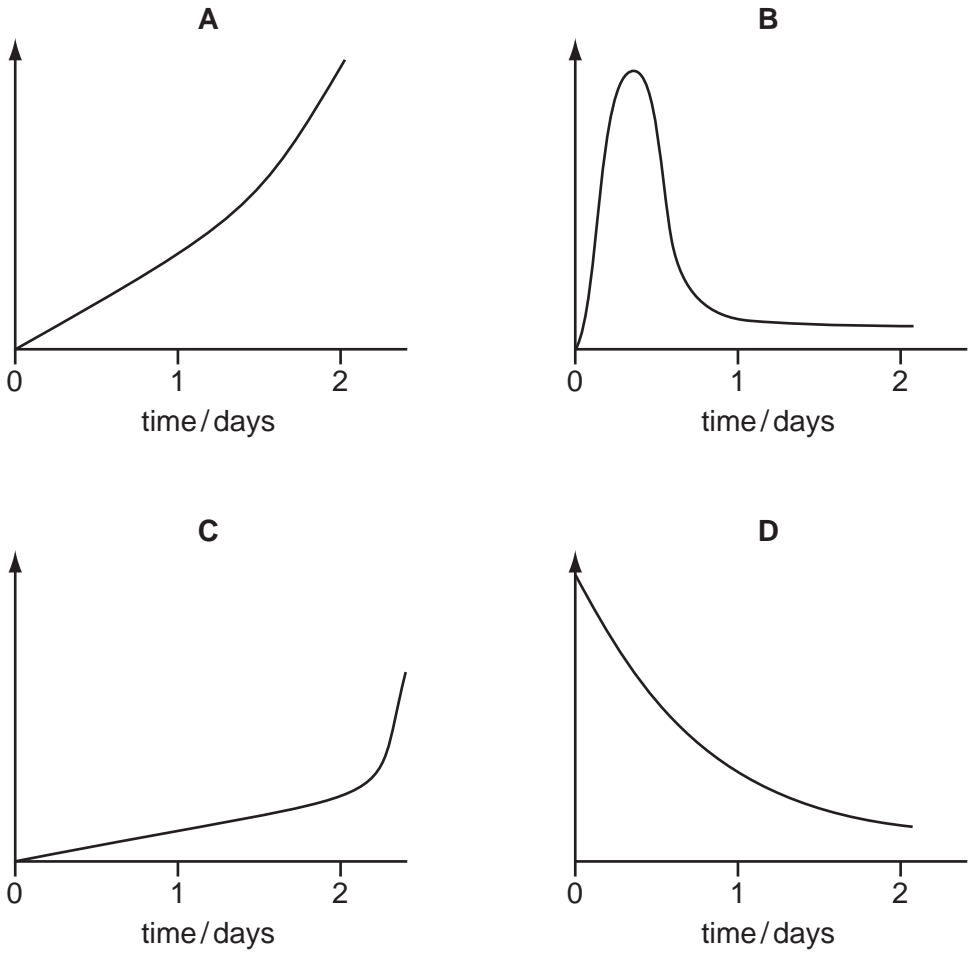

The body makes an antibody to recognise a particular microorganism.

Which graph shows the production of the antibodies after the body is exposed microorganism for a second time?

5

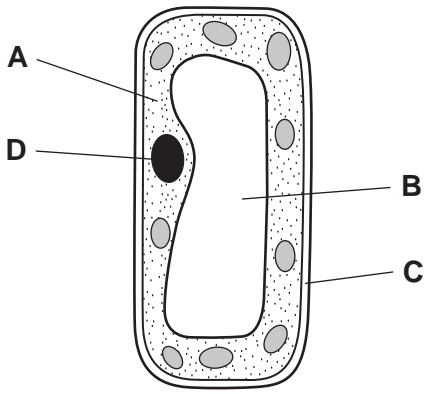

The diagram shows a plant cell.

Which structure contains genes?

www.xtrapapers.com
www.PapaCambridge.com

6 Rocks which are made in an atmosphere with no oxygen are often dark grey in c[illegible]s which are made in an atmosphere with oxygen are often red in colour.

One view of the origin of life on Earth is that the first organisms did not need oxygen to live a[illegible] that the oxygen in the atmosphere was released by later organisms.

Which statements are consistent with this view?

	young rocks made recently	old rocks made when the first organisms lived
A	dark grey rocks	dark grey rocks
B	dark grey rocks	red rocks
C	red rocks	dark grey rocks
D	red rocks	red rocks

7

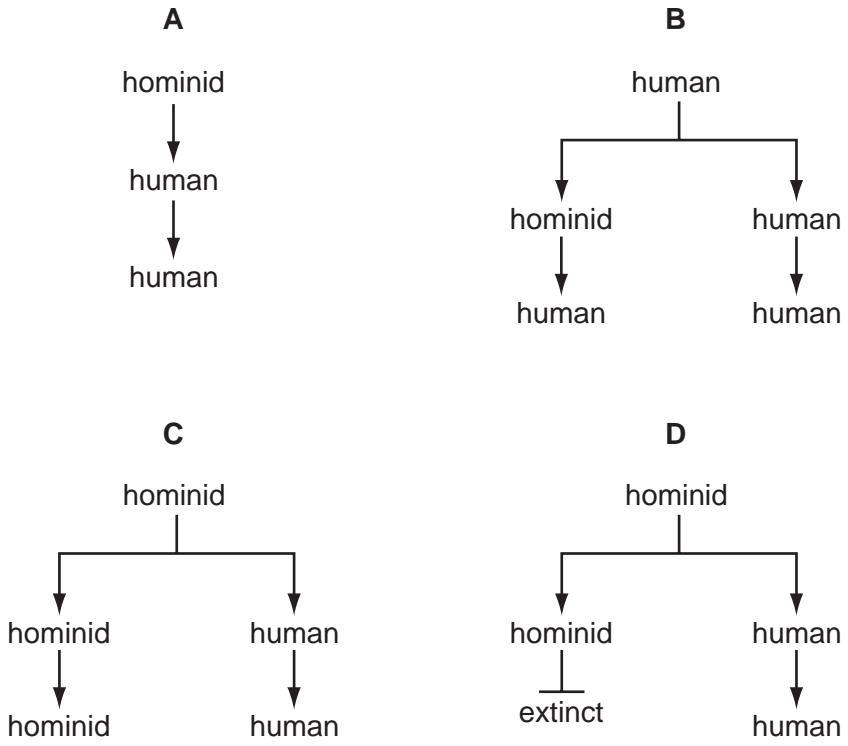

Which diagram represents human evolution?

www.xtrapapers.com
www.PapaCambridge.com

8 Which is a feature of evolution by natural selection?

	variation	competition	increased chance of survival	selective breeding	increased number of individuals with certain characteristics in later generations
A	✓	✗	✓	✓	✗
B	✗	✗	✗	✓	✓
C	✓	✓	✗	✓	✓
D	✓	✓	✓	✗	✓

9 Which row shows the sex chromosomes in the body cells and in the sex cells in a man?

	body cells	sex cells
A	XY	XY
B	XY	X or Y
C	XX	XX
D	XX	X

10

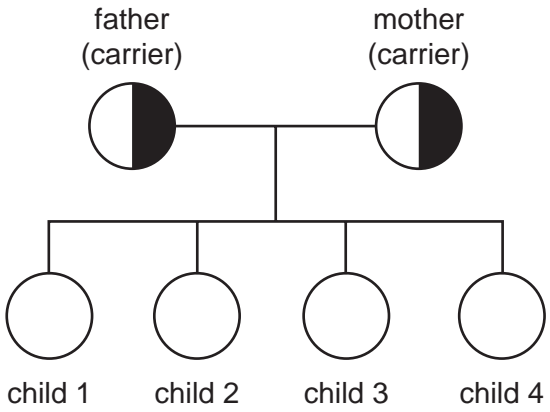

What is the chance of the second child being a carrier of cystic fibrosis?

A 25 % **B** 50 % **C** 75 % **D** 100 %

www.xtrapapers.com
www.PapaCambridge.com

11

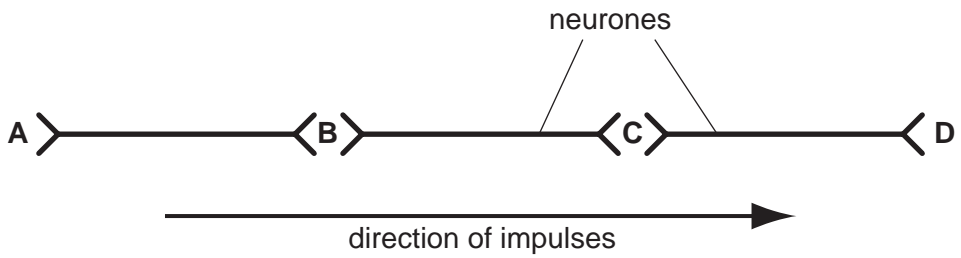

The diagram represents part of a nervous system.

Where would effector cells be found?

12 In deciding if children should be vaccinated against a disease, which should be considered?

1 the chance of getting infected if not vaccinated

2 the chance of serious or irreversible harm occurring if not vaccinated

3 the various degrees of side effects of the vaccine on different individuals

A 1 only **B** 1 and 2 only **C** 1, 2 and 3 **D** 2 and 3 only

13

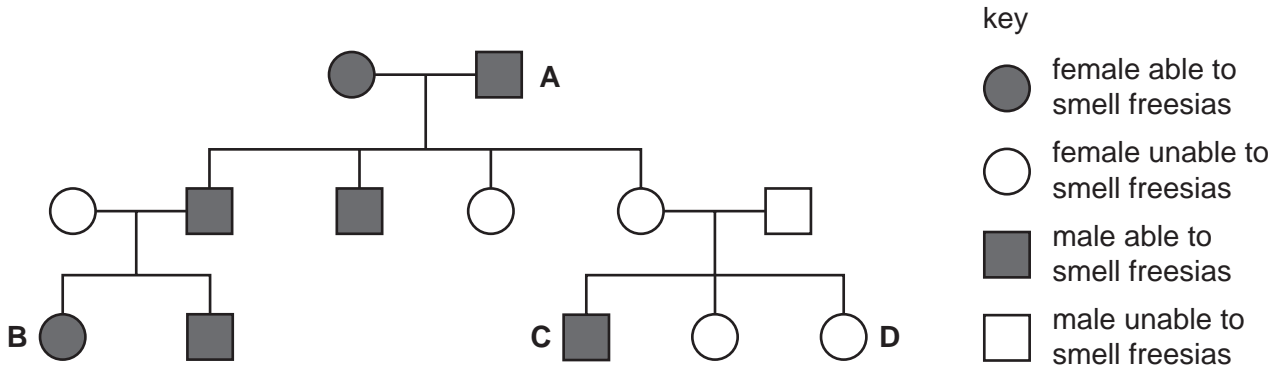

The family pedigree tree shows the inheritance of the ability to smell certain flowers called freesias. The allele for the ability to smell freesias is dominant.

Which individual must be **incorrectly** marked?

14

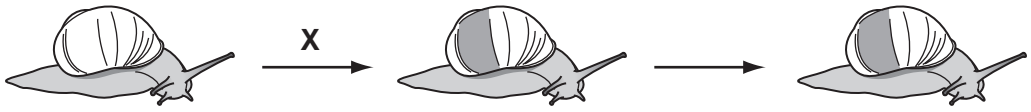

The diagram shows a new species of snail being formed.

Which process is occurring during step **X**?

A mutation

B natural selection

C reproduction

D variation

www.xtrapapers.com
www.PapaCambridge.com

15 Which is a harmful chemical produced by mould that can contaminate crops during st

A aflatoxin in nuts and cereals

B antioxidants in barley

C gluten in wheat

D hydrocyanic acid in uncooked cassava

16 What is needed in the diet of a person working hard in a hot climate?

	extra water	high energy intake	protein
A	✓	✓	✓
B	✓	✓	✗
C	✓	✗	✓
D	✗	✓	✓

key
✓ = needed
✗ = not needed

17 Which substance contains nitrogen?

A amino acids

B cellulose

C starch

D sugar

18

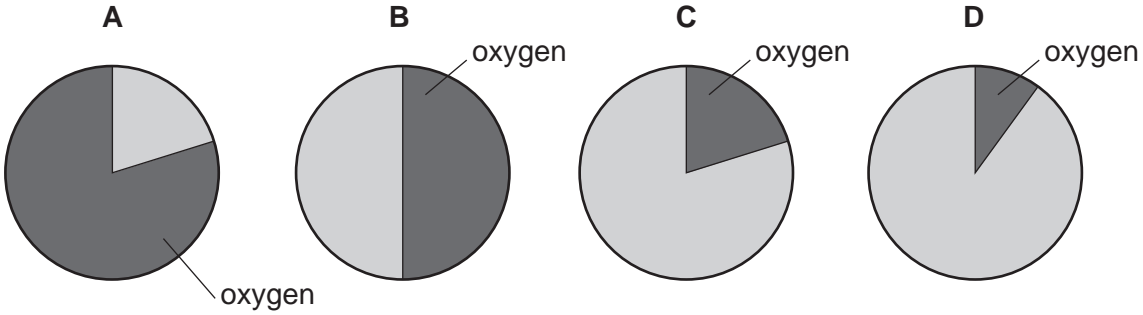

Which pie chart shows the proportion of oxygen in air?

19 Propane, C_3H_8, combusts readily in air.

How many molecules of water would be formed from the combustion of one molecule of propane?

A 2 **B** 3 **C** 4 **D** 5

www.xtrapapers.com
www.PapaCambridge.com

20

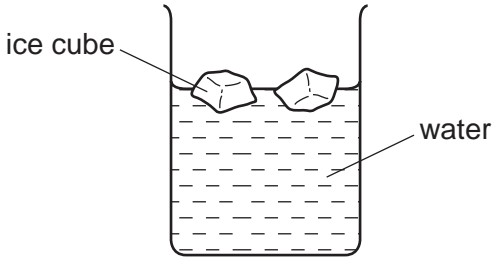

The diagram shows a drink of water containing ice cubes

The density of water is $1.0\,g/cm^3$.

Which is a likely value for the density of ice?

A $0.5\,g/cm^3$ **B** $0.9\,g/cm^3$ **C** $1.0\,g/cm^3$ **D** $1.2\,g/cm^3$

21

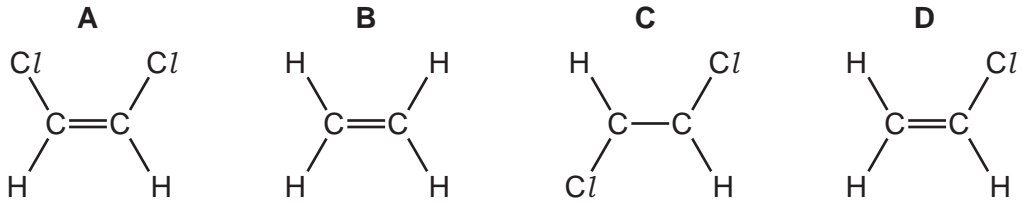

Which diagram shows the monomer used in the manufacture of PVC?

22

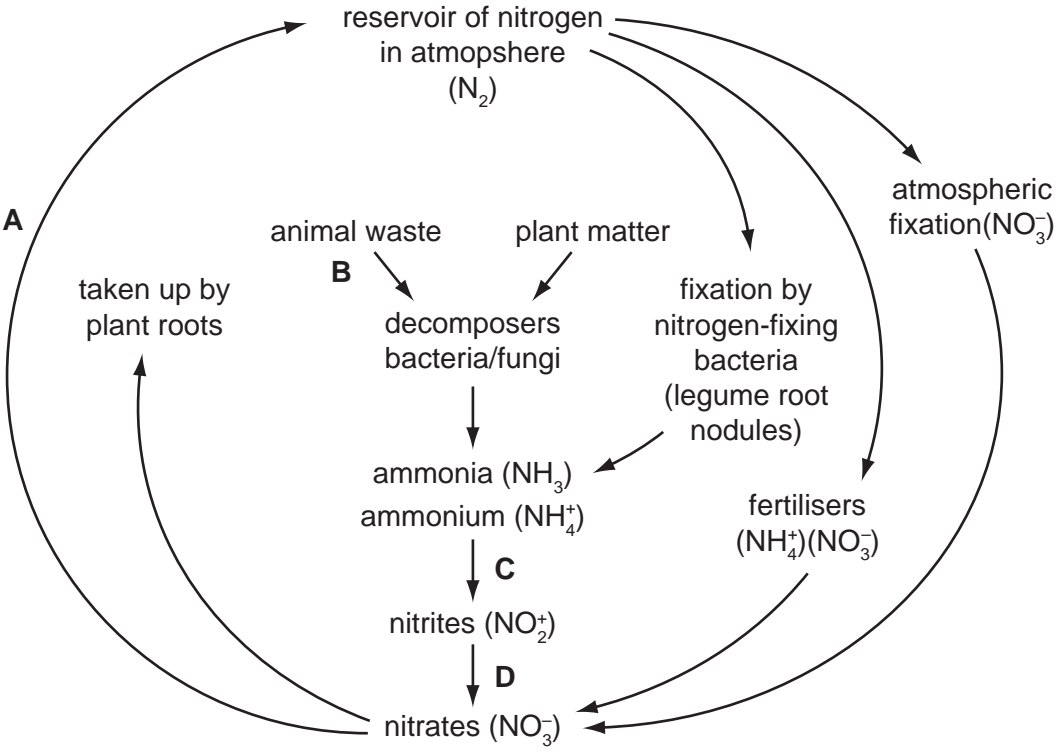

The diagram shows the nitrogen cycle.

Which process is represented by denitrifying bacteria?

www.xtrapapers.com

www.PapaCambridge.com

23 The atmospheric pollution caused by power stations which burn fossil fuels can be re

1 fitting a catalytic converter to convert carbon monoxide to carbon dioxide

2 reducing the use of air conditioning to use less electricity

3 removing sulfur from natural gas and fuel oil

4 removing particulates from the gases

Which is correct?

A 1, 2 and 3 **B** 1, 2 and 4 **C** 1, 3 and 4 **D** 2, 3 and 4

24

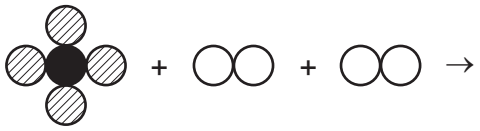

Two molecules of oxygen and one molecule of methane react when methane burns in air.

The diagram shows the molecules that react.

Which diagram shows the correct arrangement of the atoms after the reaction?

A 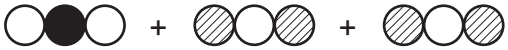

B 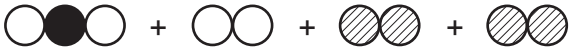

C 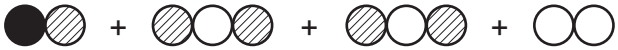

D 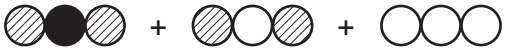

25 Which factor is **not** a key feature of a life cycle assessment for a product?

A environmental impact of disposing of the product

B environmental impact of using the product

C production costs

D requirement for energy input

www.xtrapapers.com
www.PapaCambridge.com

26

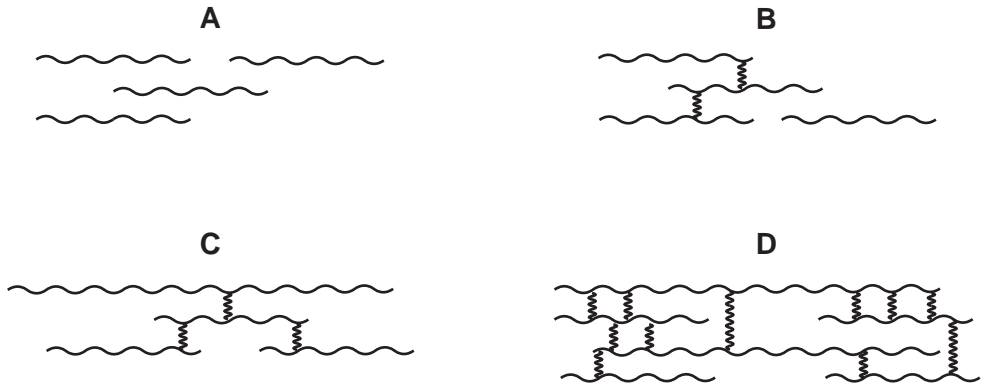

A polymer is modified to increase its melting point.

Which polymer shown below would have the highest melting point?

27

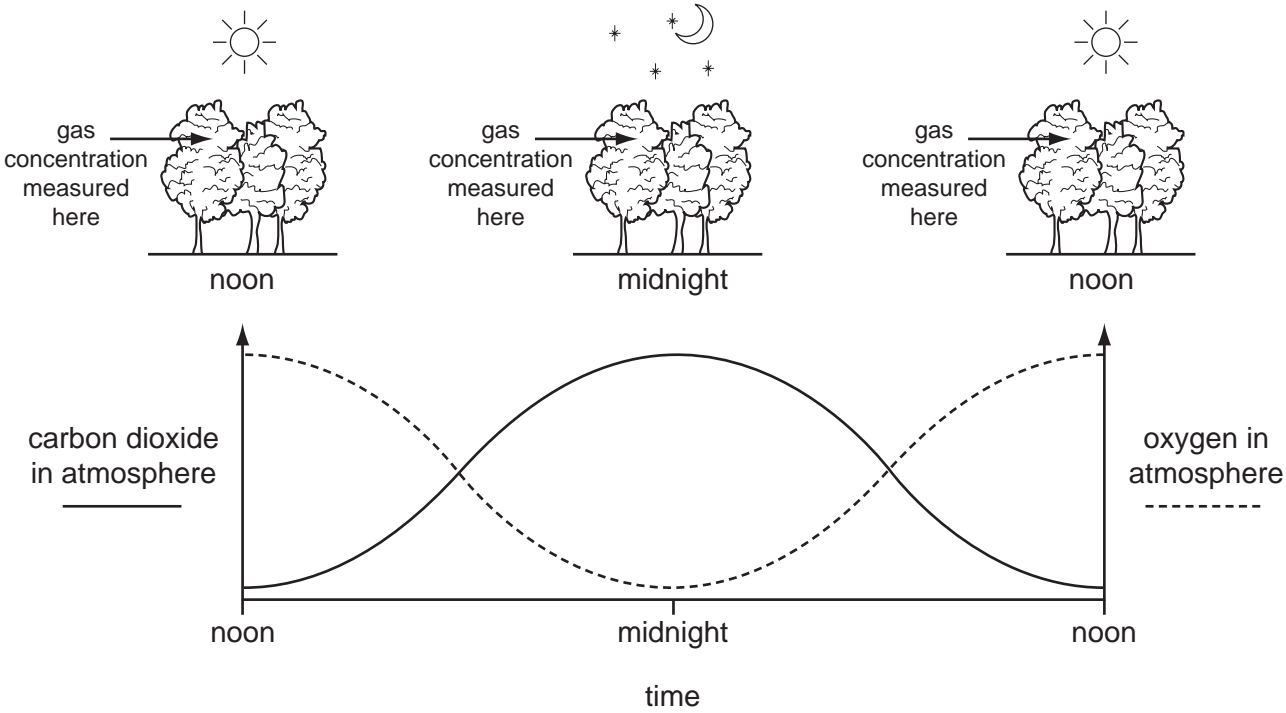

The diagram shows where carbon dioxide and oxygen concentrations were measured in a forest, and a graph of the results.

Which statement correctly explains the shape of the graph?

A During the day photosynthesis removes carbon dioxide from the atmosphere and adds oxygen.

B During the day respiration removes carbon dioxide from the atmosphere and adds oxygen.

C During the night photosynthesis adds carbon dioxide to the atmosphere and removes oxygen.

D During the night respiration removes carbon dioxide from the atmosphere and adds oxygen.

www.xtrapapers.com
www.PapaCambridge.com

28

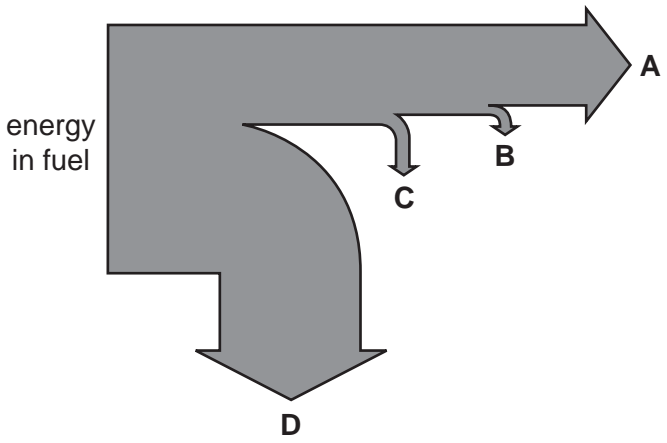

The diagram shows a Sankey diagram for the production of electricity in a nuclear po

Which arrow represents the electrical energy produced?

29 Which shows the forms of radiation in increasing energy per photon?

A gamma rays → radio waves → microwaves → infra-red → red light violet → ultraviolet → X-rays

B radio waves → microwaves → infra-red → red light violet → ultraviolet → X-rays → gamma rays

C radio waves → infra-red → red light violet → microwaves → ultraviolet → X-rays → gamma rays

D X-rays → gamma rays → radio waves → microwaves → infra-red → red light violet → ultraviolet

30 In an investigation into atmospheric pollution by a coal fired power station the sulfur dioxide concentration of the air was measured in parts per million (ppm).

sample	day 1	day 2	day 3	day 4
1	101	113	91	82
2	99	114	99	84
3	91	108	87	84
4	102	116	87	76
5	78	112	95	83
6	110	115	92	82
7	109	109	95	87
8	99	113	90	79
9	103	110	94	88
10	100	117	89	85

One of the measurements was discarded as an error.

On which day was this measurement made?

A day 1 **B** day 2 **C** day 3 **D** day 4

www.xtrapapers.com

www.PapaCambridge.com

31 CT scans use several beams of x-rays. When a patient is being scanned they are [illegible] ionising radiation.

Which person would be most at risk from receiving an x-ray?

A a five year old child

B a thirty year old man

C a thirty year old pregnant woman

D a sixty year old woman

32 In the Atlantic Ocean the sea floor is spreading.

By how much is it spreading every year?

A 1 cm **B** 10 cm **C** 1 m **D** 10 m

33 The table lists electromagnetic radiation and their approximate range of frequencies.

electromagnetic radiation	range of frequencies (Hz)
gamma rays	10^{22} to 10^{19}
x-rays	10^{21} to 10^{18}
ultraviolet	10^{18} to 10^{15}
visible	10^{15} to 10^{14}
infra-red	10^{14} to 10^{12}
microwaves	10^{12} to 10^{9}
radio waves	10^{9} to 10^{3}

Which range of frequencies include ionising radiation?

A 10^{3} to 10^{9}

B 10^{9} to 10^{12}

C 10^{12} to 10^{15}

D 10^{15} to 10^{22}

www.xtrapapers.com
www.PapaCambridge.com

34

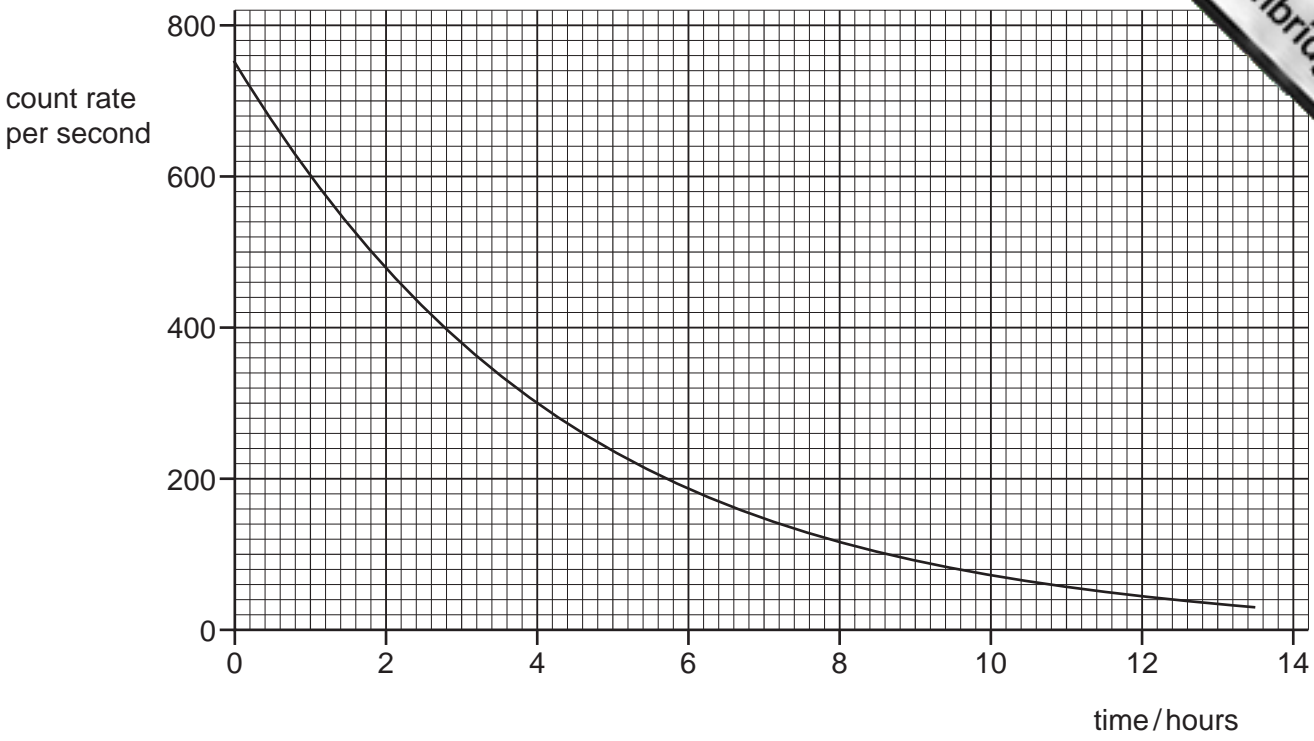

The graph shows the decay curve for a radioactive source.

What is the half-life of the source?

A 2.0 hours **B** 2.5 hours **C** 3.0 hours **D** 3.5 hours

35

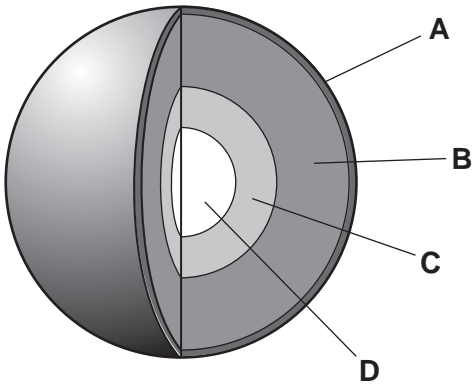

The diagram shows the structure of the Earth.

Which is the mantle?

www.xtrapapers.com
www.PapaCambridge.com

36 What are the correct descriptions of the motion and size of a comet?

	motion	size
A	orbits around the Earth	larger than the Earth
B	orbits around the Earth	smaller than the Earth
C	orbits around the Sun	larger than the Earth
D	orbits around the Sun	smaller than the Earth

37

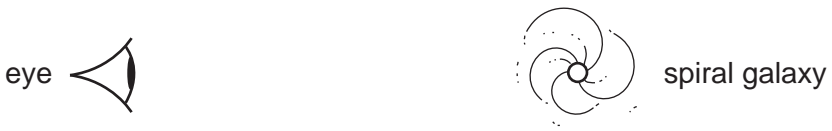

The diagram shows a person looking at the light from a galaxy.

The light has taken ……1…… years to get to the eye of the person. This is because the galaxy is very ……2…… .

Which words correctly complete gaps 1 and 2?

	1	2
A	ten	close
B	one thousand	distant
C	two million	distant
D	one billion	close

38 Wegener suggested the theory of continental drift. This was rejected by the geologists of his time.

Which reasons caused Wegener's theory to be rejected?

1 continents fit together in a geometric pattern

2 matching fossils can be found in different continents

3 mountain chains in separate continents match up

4 Wegener was an outsider in the community of geologists

A 1 only

B 1, 2 and 4

C 2 and 4 only

D 4 only

www.xtrapapers.com
www.PapaCambridge.com

39

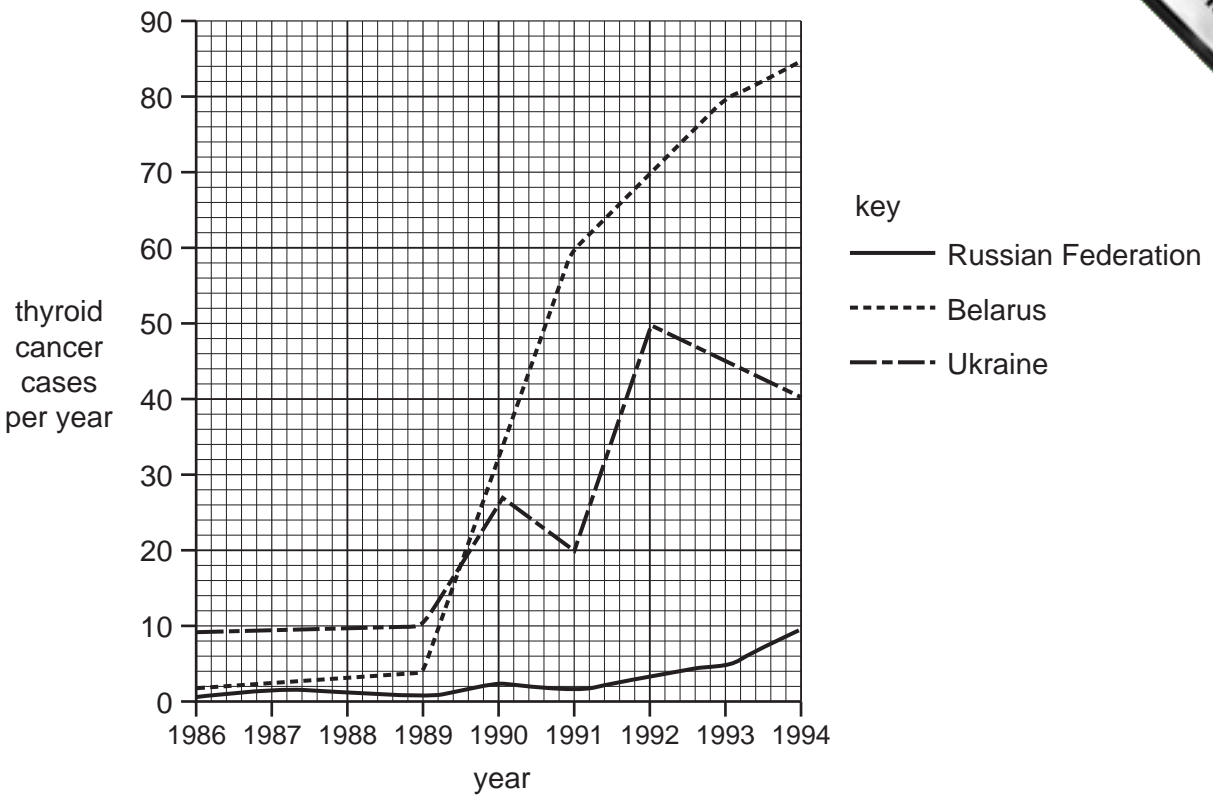

The graph shows some data on thyroid cancer.

During which year was the number of thyroid cancer cases per year in Belarus three times greater than that in the Ukraine?

A 1987 **B** 1989 **C** 1991 **D** 1993

40

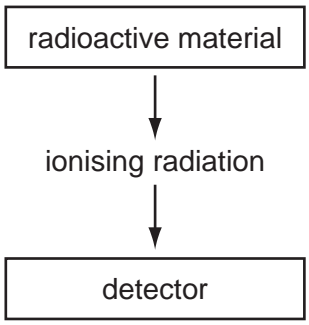

In a smoke detector a radioactive material and detector are set up as shown below.

Which material would be suitable as the radioactive material in a smoke detector?

	half-life	type of ionising radiation
A	a few hours	beta
B	a few hours	alpha
C	tens of years	alpha
D	tens of years	gamma

www.xtrapapers.com

www.PapaCambridge.com

BLANK PAGE

www.xtrapapers.com

www.PapaCambridge.com

BLANK PAGE

www.xtrapapers.com

www.PapaCambridge.com

BLANK PAGE

www.xtrapapers.com

www.PapaCambridge.com

BLANK PAGE

Permission to reproduce items where third-party owned material protected by copyright is included has been sought and cleared where possible. Every reasonable effort has been made by the publisher (UCLES) to trace copyright holders, but if any items requiring clearance have unwittingly been included, the publisher will be pleased to make amends at the earliest possible opportunity.

University of Cambridge International Examinations is part of the Cambridge Assessment Group. Cambridge Assessment is the brand name of University of