www.xtrapapers.com

Cambridge IGCSE

Cambridge International Examinations
Cambridge International General Certificate of Secondary Education (9–1)

CANDIDATE NAME	

CENTRE NUMBER						CANDIDATE NUMBER				

4951915096

CHEMISTRY **0971/62**

Paper 6 Alternative to Practical **October/November 2018**

1 hour

Candidates answer on the Question Paper.

No Additional Materials are required.

READ THESE INSTRUCTIONS FIRST

Write your Centre number, candidate number and name on all the work you hand in.
Write in dark blue or black pen.
You may use an HB pencil for any diagrams or graphs.
Do not use staples, paper clips, glue or correction fluid.
DO **NOT** WRITE IN ANY BARCODES.

Answer **all** questions.
Electronic calculators may be used.
You may lose marks if you do not show your working or if you do not use appropriate units.

At the end of the examination, fasten all your work securely together.
The number of marks is given in brackets [ ] at the end of each question or part question.

This document consists of **9** printed pages and **3** blank pages.

© UCLES 2018

CAMBRIDGE International Examinations

www.xtrapapers.com

1

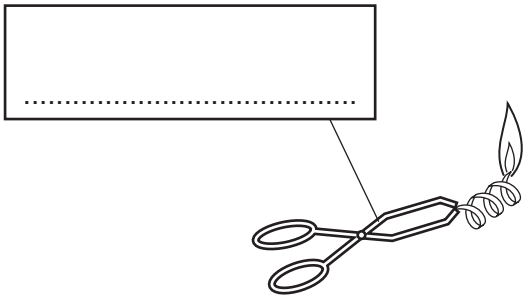

Magnesium ribbon was burned in air.

magnesium burning

(a) Complete the box to name the apparatus. [1]

(b) Suggest the appearance of the product formed when the magnesium ribbon was burned in air.

..... [1]

(c) Name the product formed when the magnesium ribbon was burned in air.

..... [1]

The product from burning the magnesium ribbon in air was added to water and heated. The solution formed was tested with Universal Indicator solution.

(d) Suggest why the product was heated after it had been added to water. Explain your answer.

.....

..... [2]

(e) Suggest the pH value shown when Universal Indicator was added to the mixture.

..... [1]

(f) State **one** safety precaution that should be taken when magnesium is burned in air.

..... [1]

[Total: 7]

© UCLES 2018

www.xtrapapers.com

2 A student investigated the rate of reaction between solution **L**, solution **M** and hydrochloric acid. When these chemicals react they form iodine. Sodium thiosulfate solution and starch solution were used to show how fast the reaction proceeded.

Five experiments were done.

Experiment 1

- A measuring cylinder was used to add 10 cm^3 of solution **L** to a conical flask.
- 10 cm^3 of dilute hydrochloric acid, 10 cm^3 of sodium thiosulfate solution and 1 cm^3 of starch solution were then added to the conical flask.
- The reaction was started by using a measuring cylinder to add 10 cm^3 of solution **M** to the conical flask. A timer was started immediately and the mixture was swirled.
- The time taken for the mixture to turn blue-black was measured.
- The conical flask was emptied and rinsed with distilled water.

Experiment 2

- A measuring cylinder was used to add 8 cm^3 of solution **L** and 2 cm^3 of distilled water to the conical flask.
- 10 cm^3 of dilute hydrochloric acid, 10 cm^3 of sodium thiosulfate solution and 1 cm^3 of starch solution were then added to the conical flask.
- The reaction was started by using a measuring cylinder to add 10 cm^3 of solution **M** to the conical flask. The timer was started immediately and the mixture was swirled.
- The time taken for the mixture to turn blue-black was measured.
- The conical flask was emptied and rinsed with distilled water.

Experiment 3

- Experiment 2 was repeated but 6 cm^3 of solution **L** and 4 cm^3 of distilled water were added to the conical flask before adding the other reagents.

Experiment 4

- Experiment 2 was repeated but 5 cm^3 of solution **L** and 5 cm^3 of distilled water were added to the conical flask before adding the other reagents.

Experiment 5

- Experiment 2 was repeated but 3 cm^3 of solution **L** and 7 cm^3 of distilled water were added to the conical flask before adding the other reagents.

www.xtrapapers.com

(a) Use the stop-clock diagrams to record the time taken for each experiment in the table.

experiment number	volume of solution **L** / cm^3	volume of distilled water / cm^3	stop-clock diagram	time taken for the mixture to turn blue-black / s
1	10	0	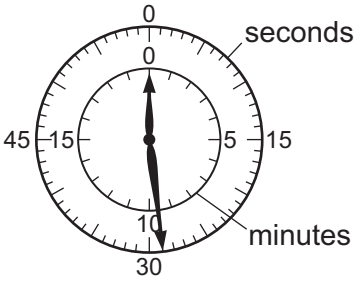	
2	8	2	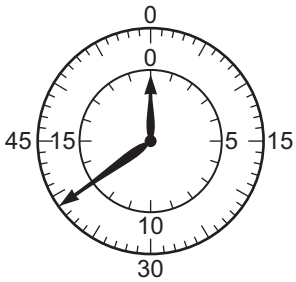	
3	6	4	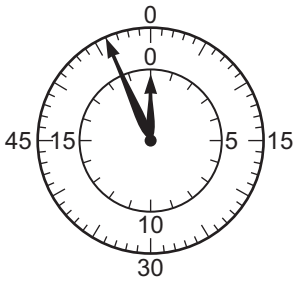	
4	5	5	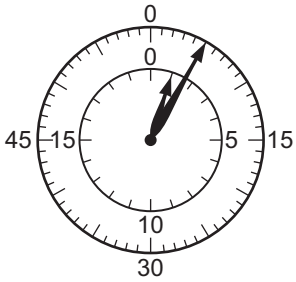	
5	3	7	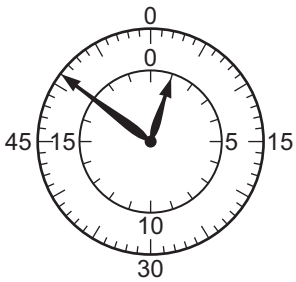	

[4]

www.xtrapapers.com

(b)

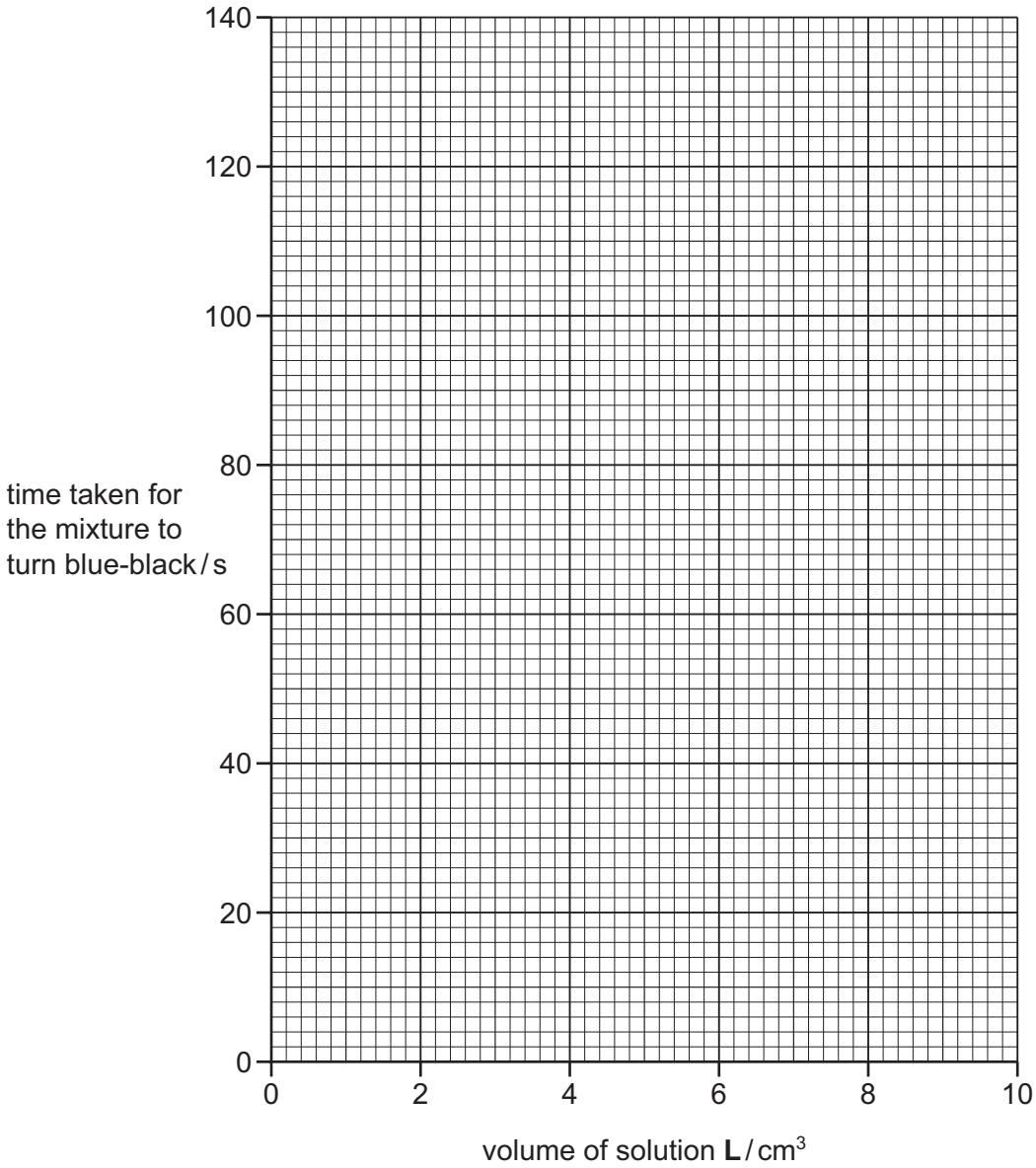

Plot the results for Experiments 1–5 on the grid. Draw a smooth line graph.

[4]

(c) **From your graph**, deduce the time taken for the mixture to turn blue-black if Experiment 2 were repeated using 4 cm^3 of solution **L** and 6 cm^3 of distilled water.

Show clearly **on the grid** how you worked out your answer.

..... [3]

www.xtrapapers.com

(d) **(i)** In which experiment, 1, 2, 3, 4 or 5, was the rate of reaction greatest?

..... [1]

(ii) Explain, in terms of particles, why the rate of reaction was greatest in this experiment.

.....

.....

..... [2]

(e) **(i)** Suggest an advantage of using a graduated pipette instead of a measuring cylinder to measure solution **L**.

..... [1]

(ii) Suggest and explain a disadvantage of using a graduated pipette instead of a measuring cylinder to measure solution **M**.

.....

..... [2]

(f) Suggest **one** way to improve the reliability of the results of these experiments.

..... [1]

[Total: 18]

© UCLES 2018

www.xtrapapers.com

3 Solid **N** and solid **O** were analysed. Solid **N** was ammonium sulfate. Tests were done on each solid.

tests on solid N

Complete the expected observations.

(a) Describe the appearance of solid **N**.

..... [1]

Solid **N** was dissolved in distilled water to form solution **N**. Solution **N** was divided into two portions in two test-tubes.

(b) Dilute nitric acid and aqueous barium nitrate were added to the first portion of solution **N**.

observations ..... [2]

(c) Aqueous sodium hydroxide was added to the second portion of solution **N**. The mixture was heated and the gas produced was tested.

observations .....

..... [2]

(d) Name the gas produced in **(c)**.

..... [1]

www.xtrapapers.com

tests on solid O

Some of the tests and observations are shown.

tests on solid **O**	observations
The appearance of solid **O** was studied.	white crystals
Distilled water was added to some of solid **O** to form solution **O**. Solution **O** was divided into two equal portions in two test-tubes. **test 1** An excess of aqueous sodium hydroxide was added to the first portion of solution **O**.	no reaction
test 2 Dilute nitric acid and aqueous silver nitrate were added to the second portion of solution **O**.	white precipitate
test 3 A flame test was done on the rest of solid **O**.	lilac colour

(e) What conclusion can you draw about the identity of solid **O** from **test 1**?

..... [1]

(f) Identify solid **O**.

..... [2]

[Total: 9]

www.xtrapapers.com

4 When solid **C** and solid **D** separately react with dilute hydrochloric acid, one reaction is exothermic and one reaction is endothermic.

Plan an investigation to determine:

- which reaction is exothermic and which reaction is endothermic
- which energy change is greater.

You are provided with solid **C** and solid **D**, dilute hydrochloric acid and common laboratory apparatus.

.....

.....

.....

.....

.....

.....

.....

.....

.....

..... [6]

[Total: 6]

www.xtrapapers.com

BLANK PAGE

www.xtrapapers.com

BLANK PAGE

www.xtrapapers.com

BLANK PAGE

Permission to reproduce items where third-party owned material protected by copyright is included has been sought and cleared where possible. Every reasonable effort has been made by the publisher (UCLES) to trace copyright holders, but if any items requiring clearance have unwittingly been included, the publisher will be pleased to make amends at the earliest possible opportunity.

To avoid the issue of disclosure of answer-related information to candidates, all copyright acknowledgements are reproduced online in the Cambridge International Examinations Copyright Acknowledgements Booklet. This is produced for each series of examinations and is freely available to download at www.cie.org.uk after the live examination series.

Cambridge International Examinations is part of the Cambridge Assessment Group. Cambridge Assessment is the brand name of University of Cambridge Local Examinations Syndicate (UCLES), which is itself a department of the University of Cambridge.

© UCLES 2018