www.xtrapapers.com

Cambridge Pre-U

Cambridge International Examinations
Cambridge Pre-U Certificate

GEOGRAPHY (PRINCIPAL) **9768/01**

Paper 1 Global Environments **May/June 2017**

INSERT

1 hour 30 minutes

6004007122-I

READ THESE INSTRUCTIONS FIRST

This Insert contains all the Figures and the Photographs referred to in the questions.

The syllabus is approved for use in England, Wales and Northern Ireland as a Cambridge International Level 3 Pre-U Certificate.

This document consists of **7** printed pages and **1** blank page.

DC (ST/FC) 132470/6
© UCLES 2017

CAMBRIDGE International Examinations

[Turn over

www.xtrapapers.com

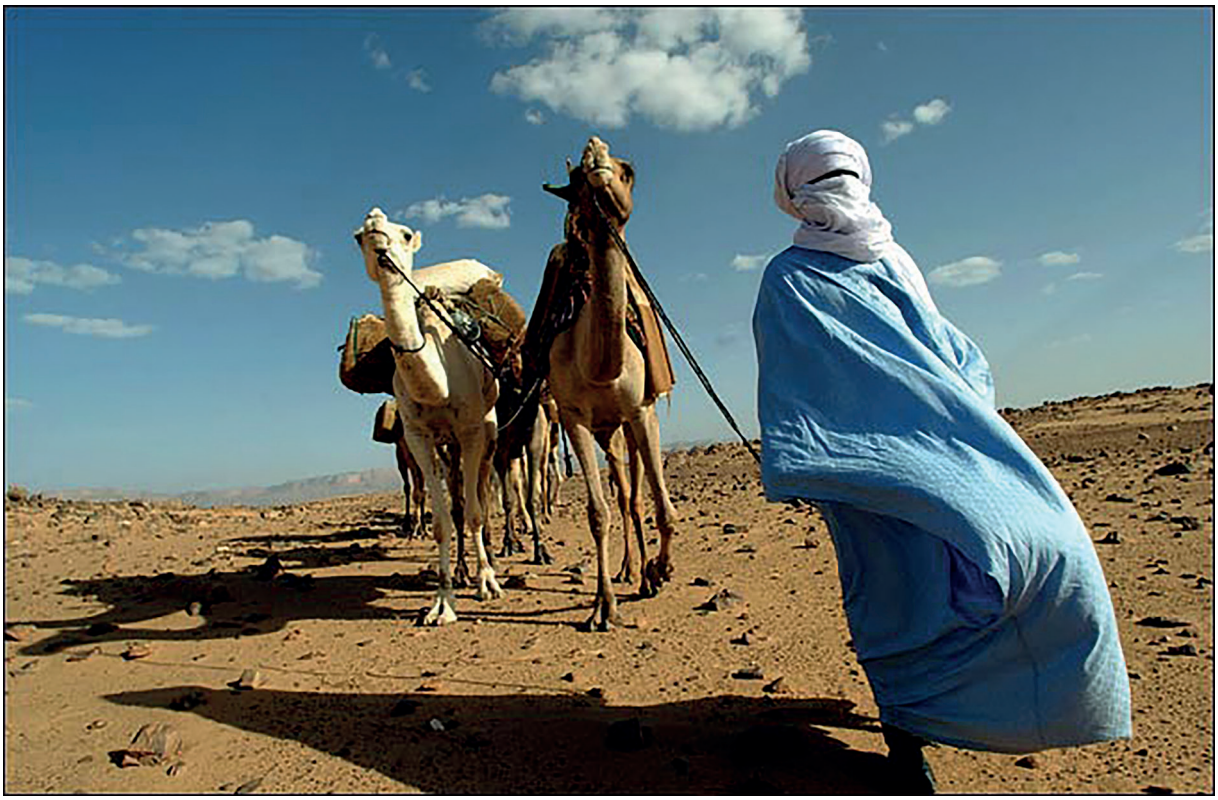

Photograph A for Question 1

A hot arid environment

www.xtrapapers.com

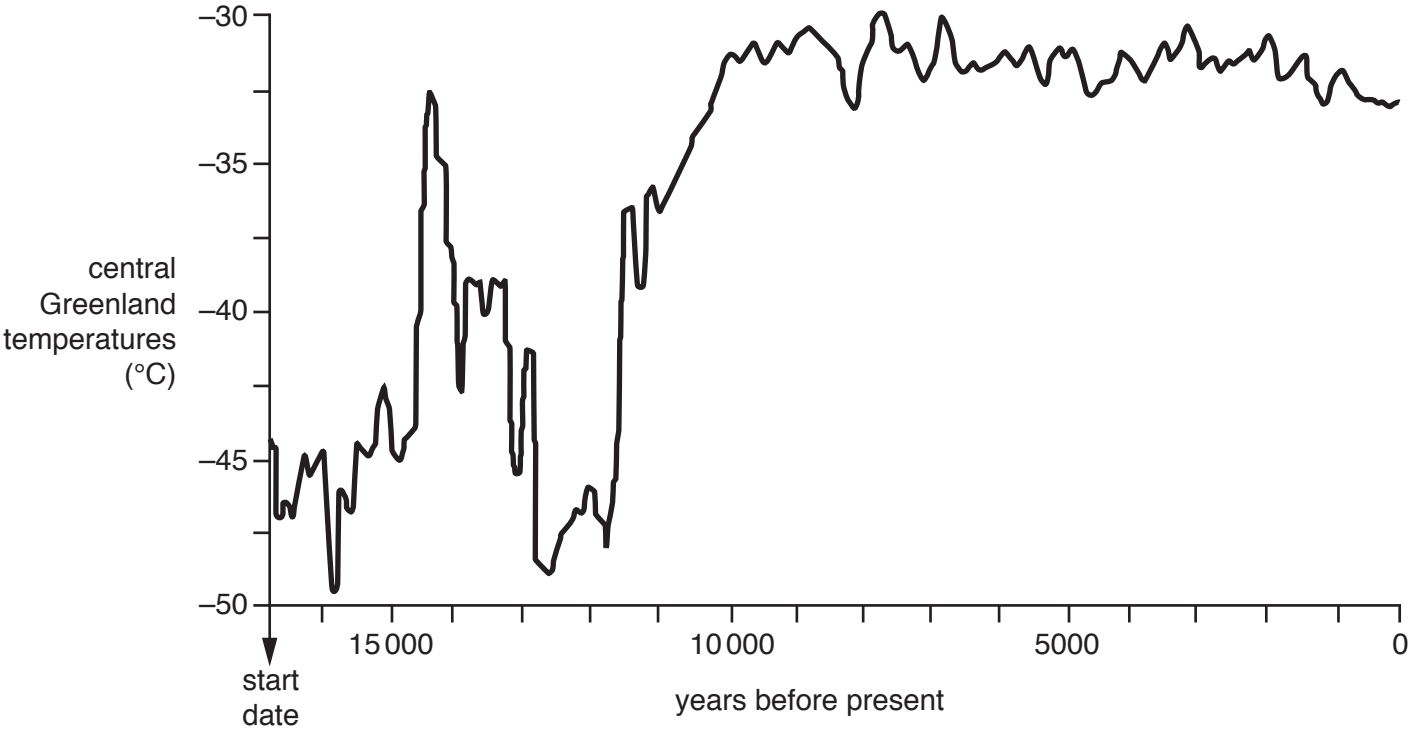

Figs. 1A and 1B for Question 2

A temperature graph for the last 17 000 years for central Greenland

Fig. 1A

The location of Greenland

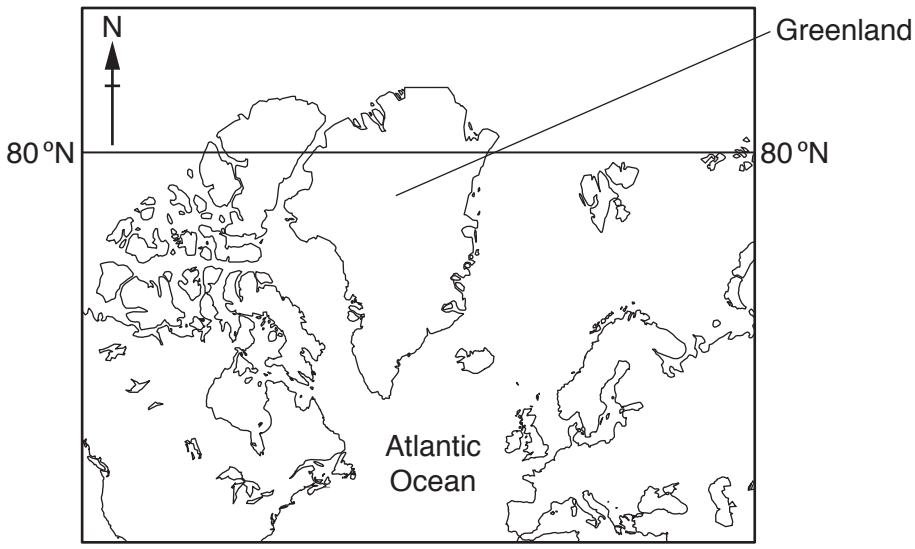

Fig. 1B

www.xtrapapers.com

Fig. 2 for Question 3

A cartoon illustrating the threats to a coral reef ecosystem

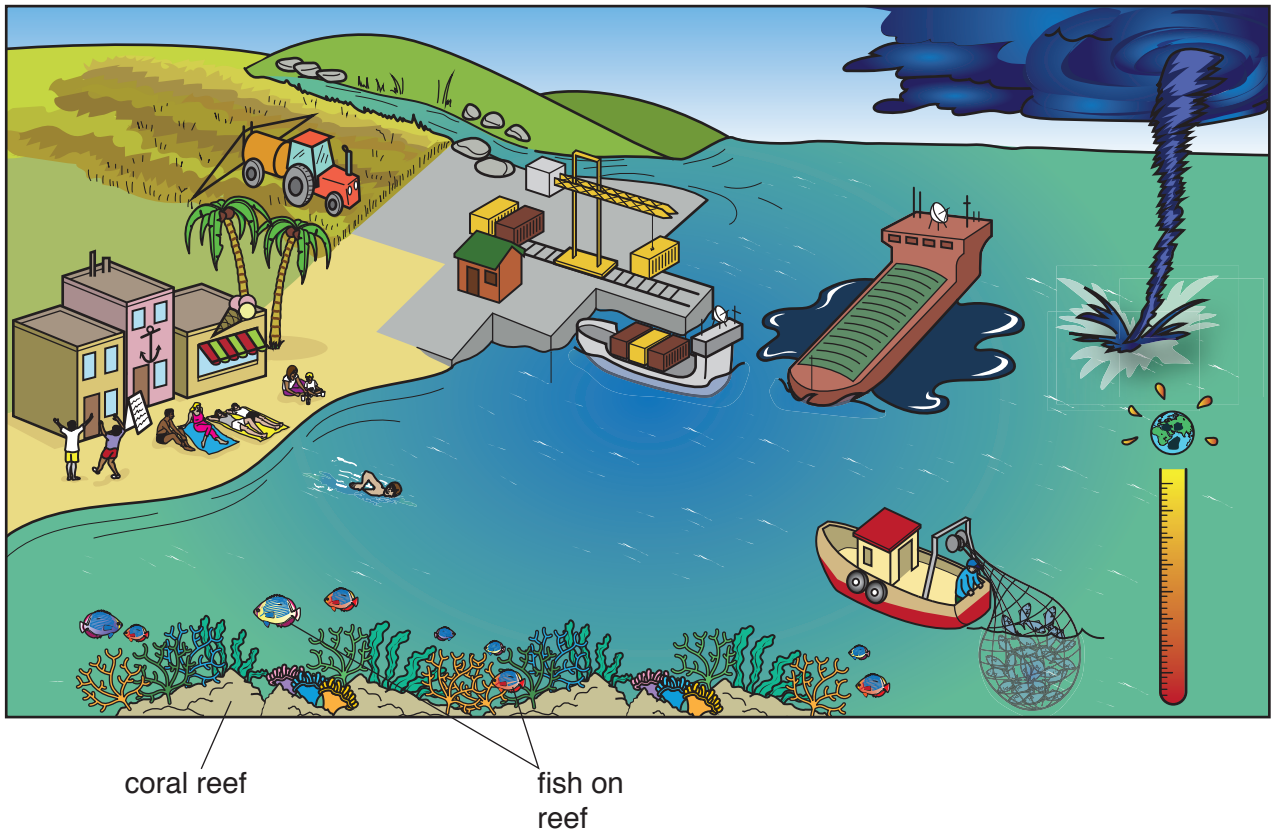

Fig. 2

www.xtrapapers.com

Fig. 3 for Question 4

The nutrient cycle for a tropical rainforest ecosystem

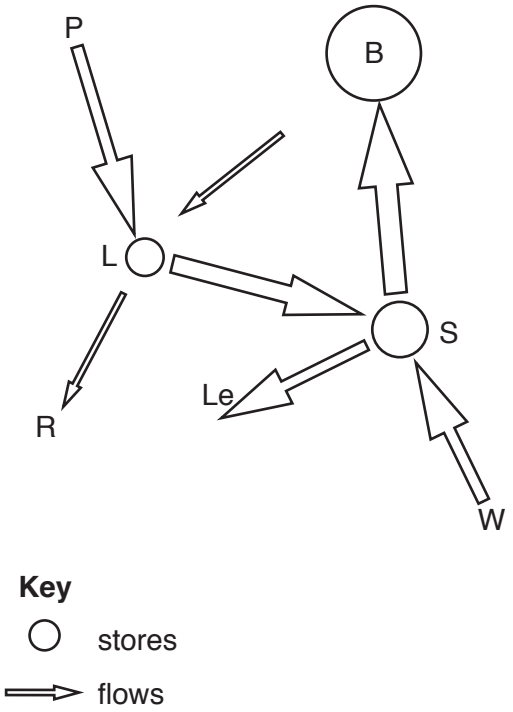

Fig. 3

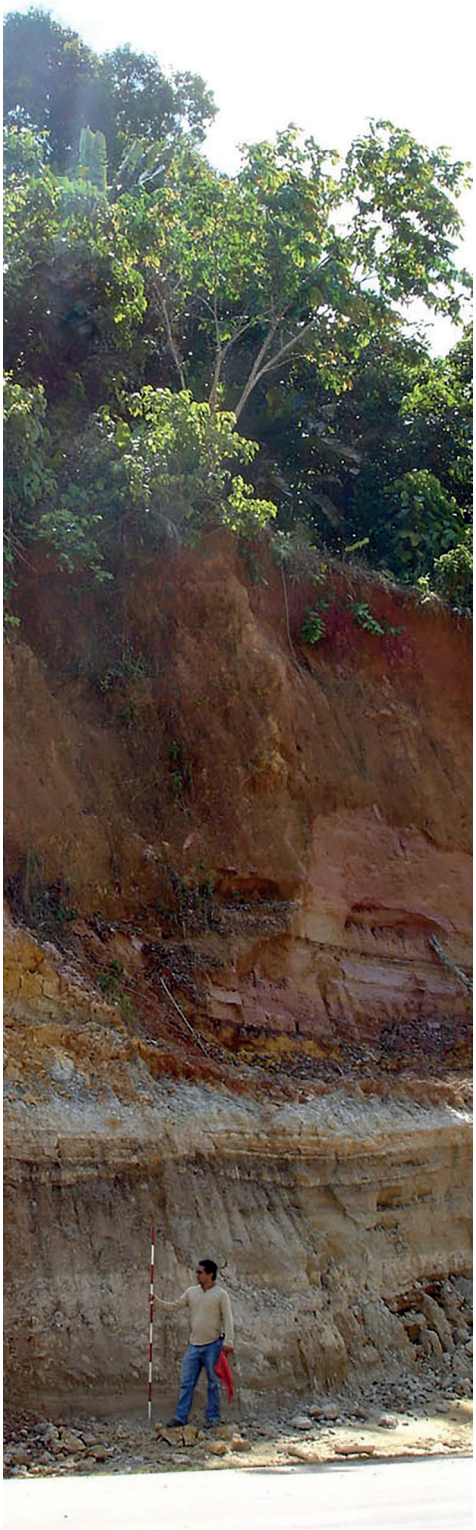

Photograph B for Question 4

A tropical soil profile

www.xtrapapers.com

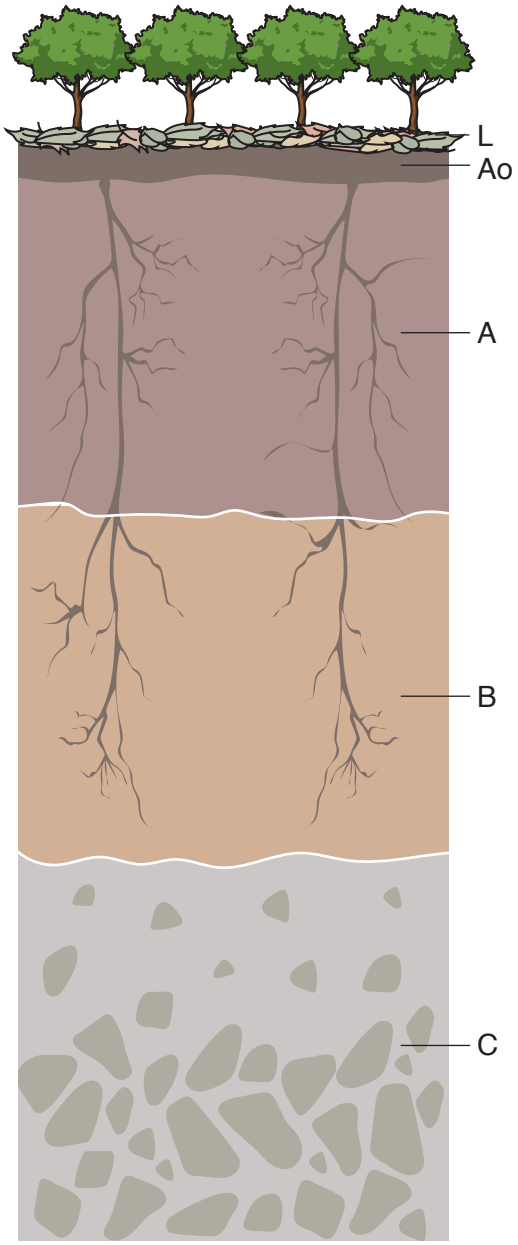

Figs. 4A and 4B for Question 5

Two zonal soils found in temperate environments.

Fig. 4A

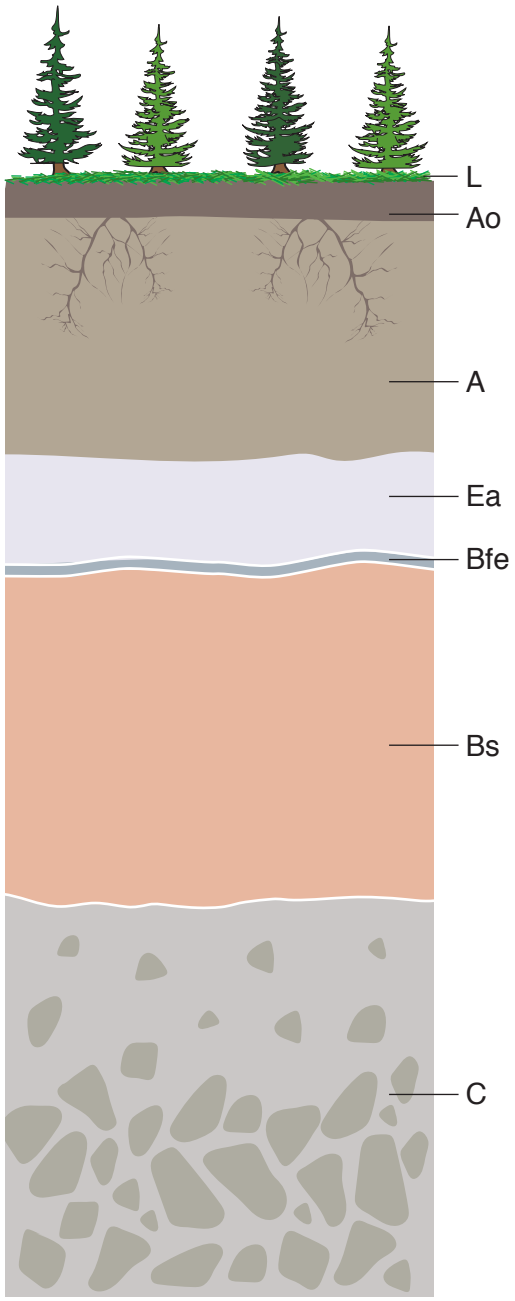

Fig. 4B

www.xtrapapers.com

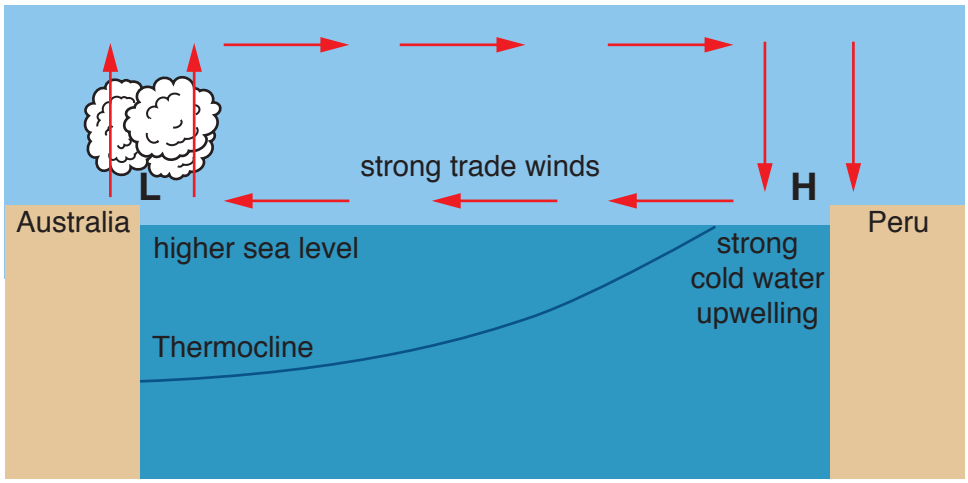

Figs. 5A and 5B for Question 6

Patterns of air and oceanic circulation in the southern Pacific Ocean

Fig. 5A

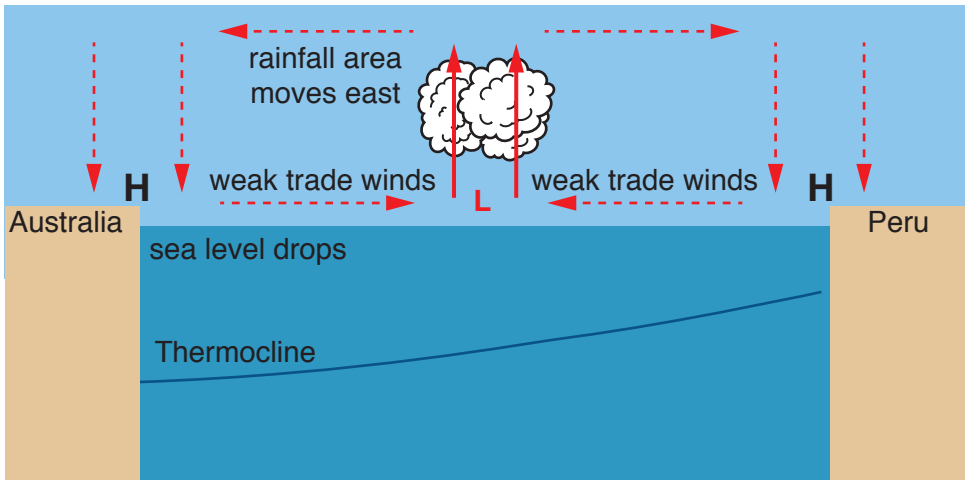

Fig. 5B

www.xtrapapers.com

BLANK PAGE

Permission to reproduce items where third-party owned material protected by copyright is included has been sought and cleared where possible. Every reasonable effort has been made by the publisher (UCLES) to trace copyright holders, but if any items requiring clearance have unwittingly been included, the publisher will be pleased to make amends at the earliest possible opportunity.

To avoid the issue of disclosure of answer-related information to candidates, all copyright acknowledgements are reproduced online in the Cambridge International Examinations Copyright Acknowledgements Booklet. This is produced for each series of examinations and is freely available to download at www.cie.org.uk after the live examination series.

Cambridge International Examinations is part of the Cambridge Assessment Group. Cambridge Assessment is the brand name of University of Cambridge Local Examinations Syndicate (UCLES), which is itself a department of the University of Cambridge.

© UCLES 2017