www.xtrapapers.com

Cambridge Pre-U

Cambridge International Examinations
Cambridge Pre-U Certificate

GEOGRAPHY (PRINCIPAL) **9768/01**

Paper 1 Global Environments **May/June 2018**

INSERT

1 hour 30 minutes

5740549643-I

READ THESE INSTRUCTIONS FIRST

This Insert contains all the Figures and the Photographs referred to in the questions.

This syllabus is approved for use in England, Wales and Northern Ireland as a Cambridge International Level 3 Pre-U Certificate.

This document consists of **7** printed pages and **1** blank page.

DC (LK/JG) 148150/4
© UCLES 2018

CAMBRIDGE International Examinations

www.xtrapapers.com

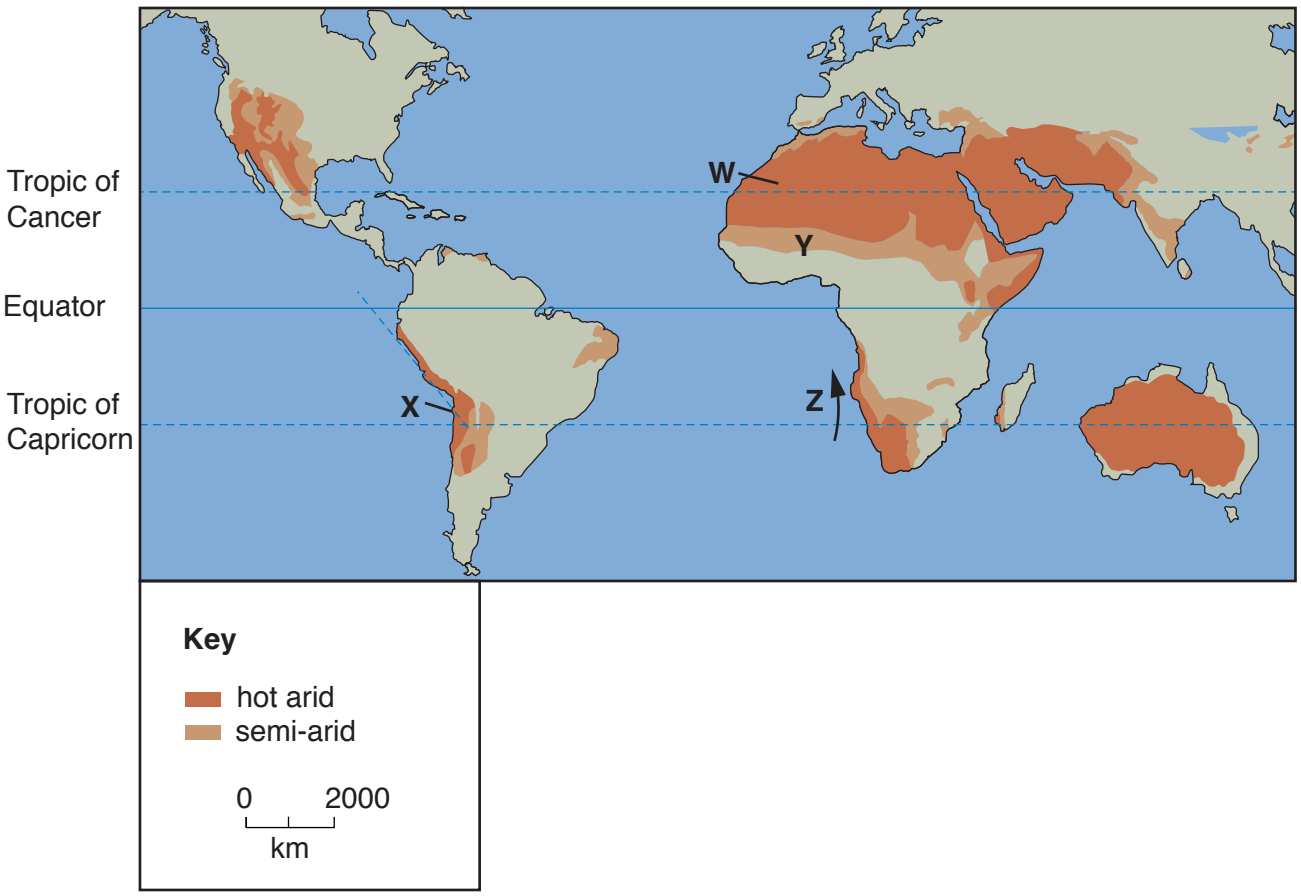

Fig. 1 for Question 1

The global distribution of hot arid and semi-arid environments

© UCLES 2018

www.xtrapapers.com

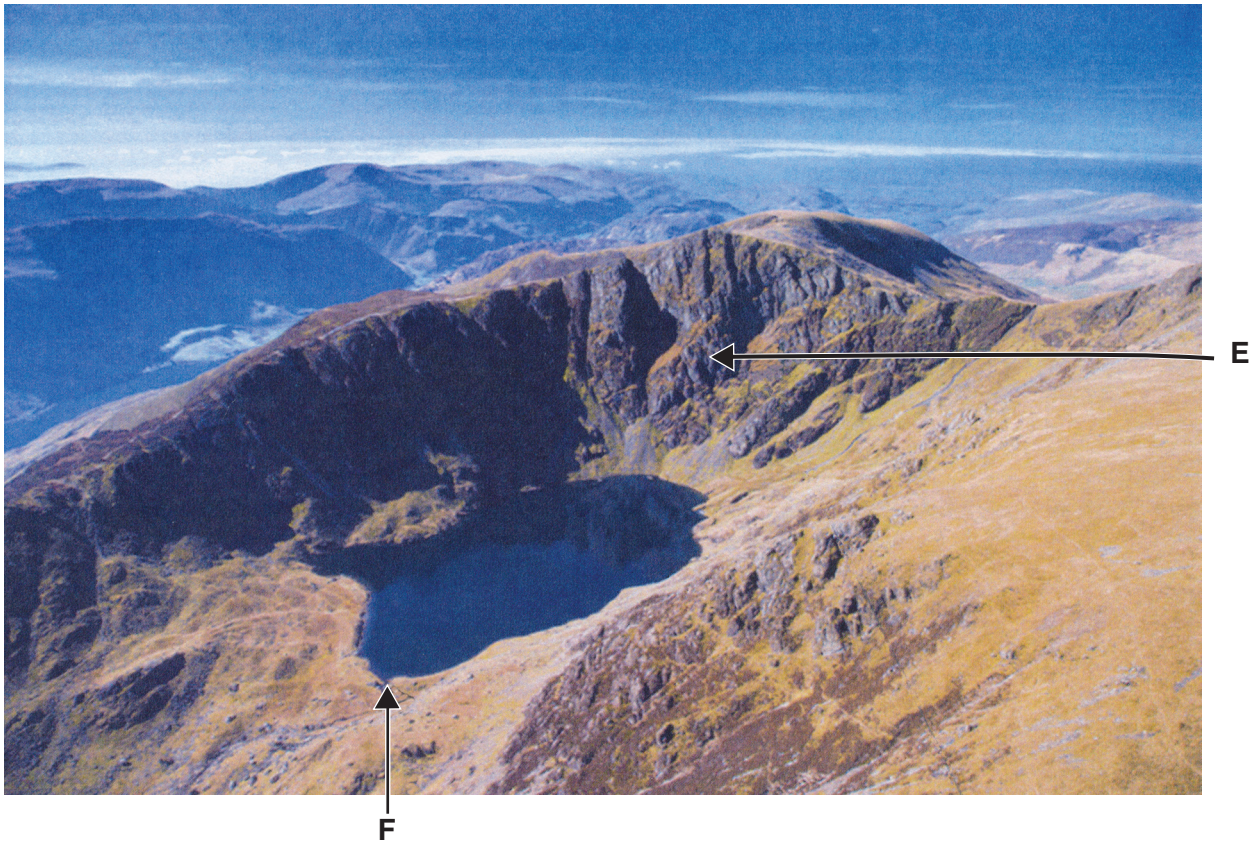

Photograph A for Question 2

A cirque (corrie/cwm) in Snowdonia, North Wales

www.xtrapapers.com

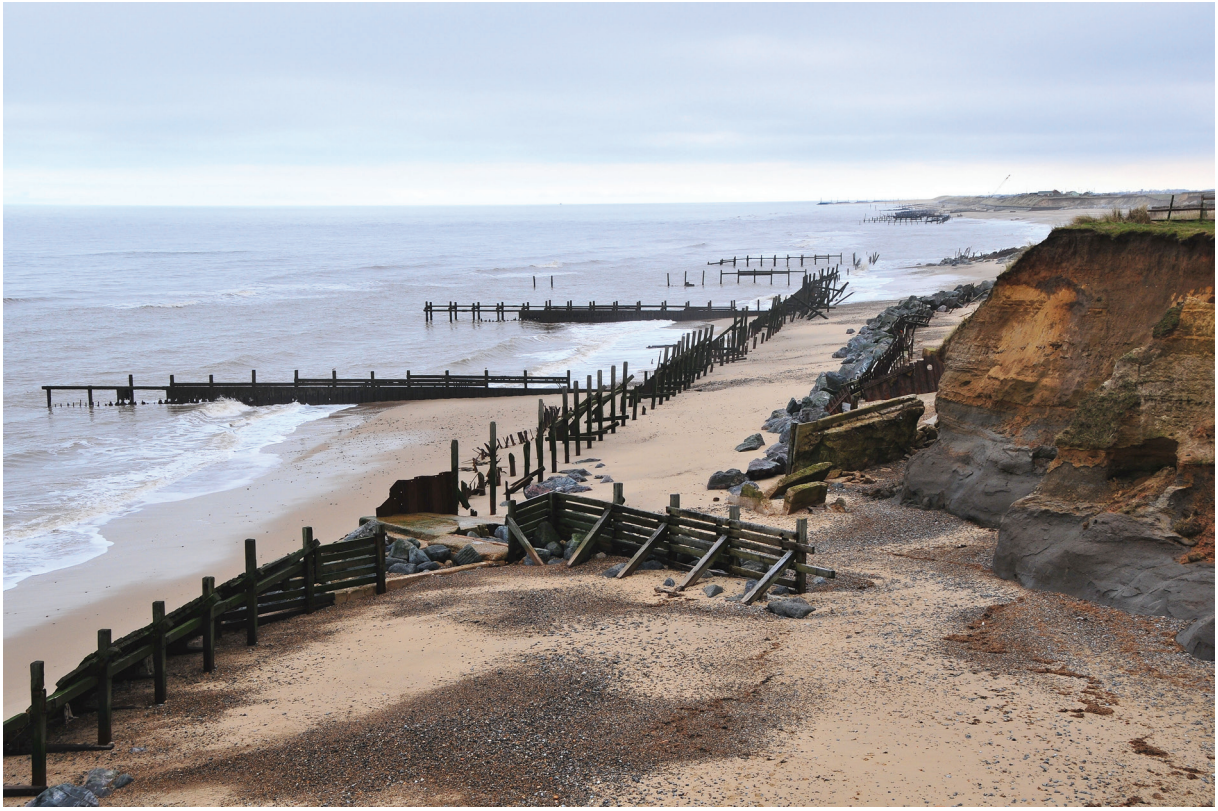

Photograph B for Question 3

A section of beach on a coastline

© UCLES 2018

www.xtrapapers.com

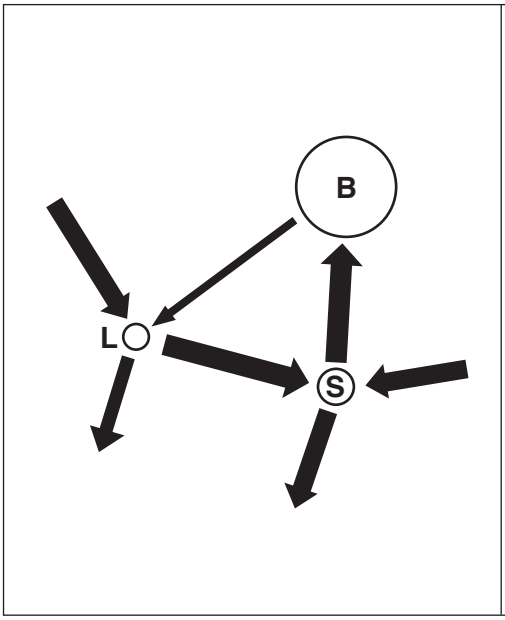

Figs. 2A and 2B for Question 4

The tropical rainforest nutrient cycle

Nutrient cycling before shifting cultivation

Fig. 2A

Nutrient cycling after clearance for shifting cultivation

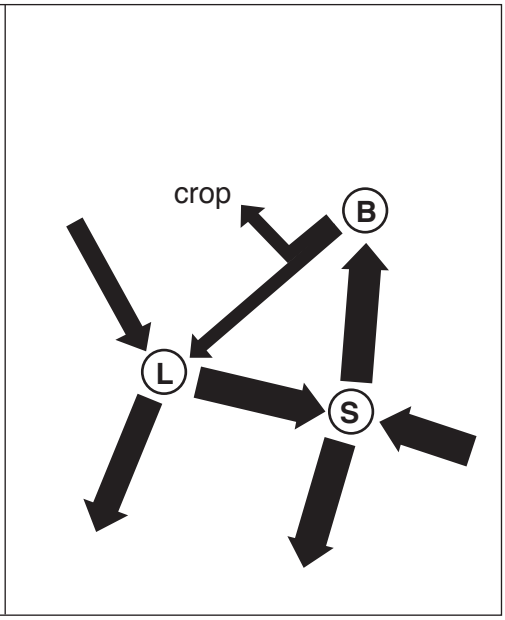

Fig. 2B

Key

B biomass
S soil
L litter
→ flows

www.xtrapapers.com

Figs. 3A and 3B for Question 5

Above to below ground biomass ratios

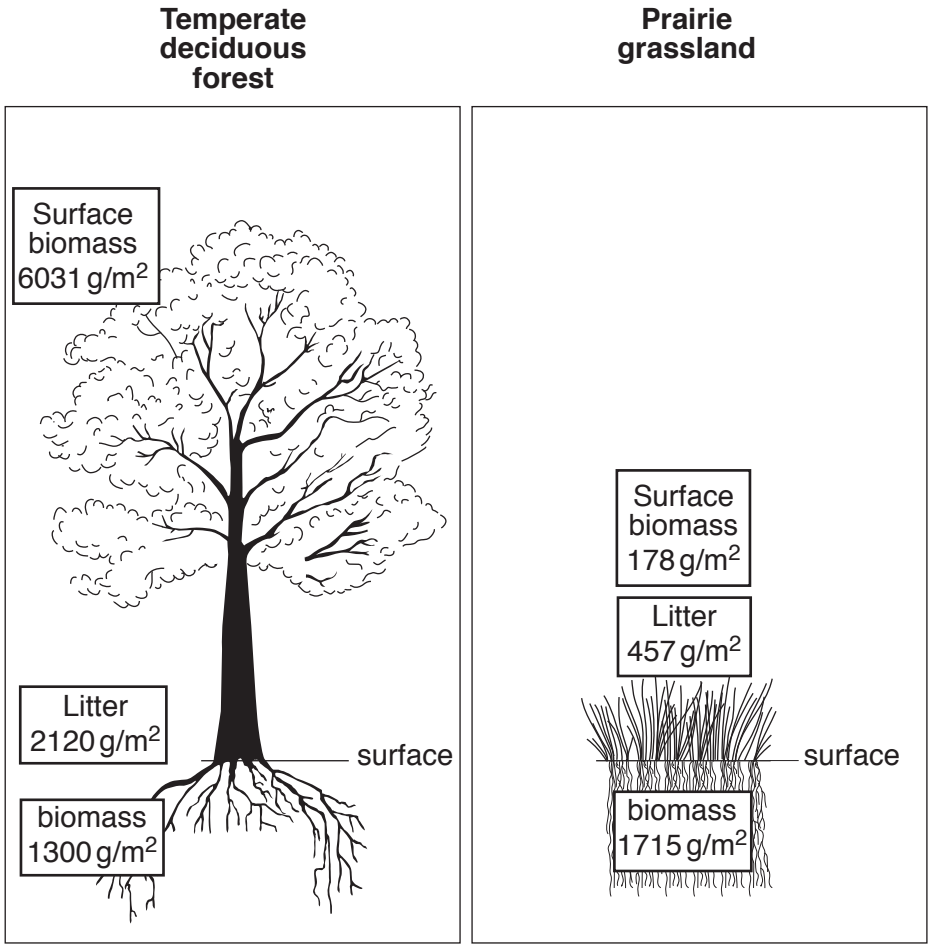

Fig. 3A **Fig. 3B**

www.xtrapapers.com

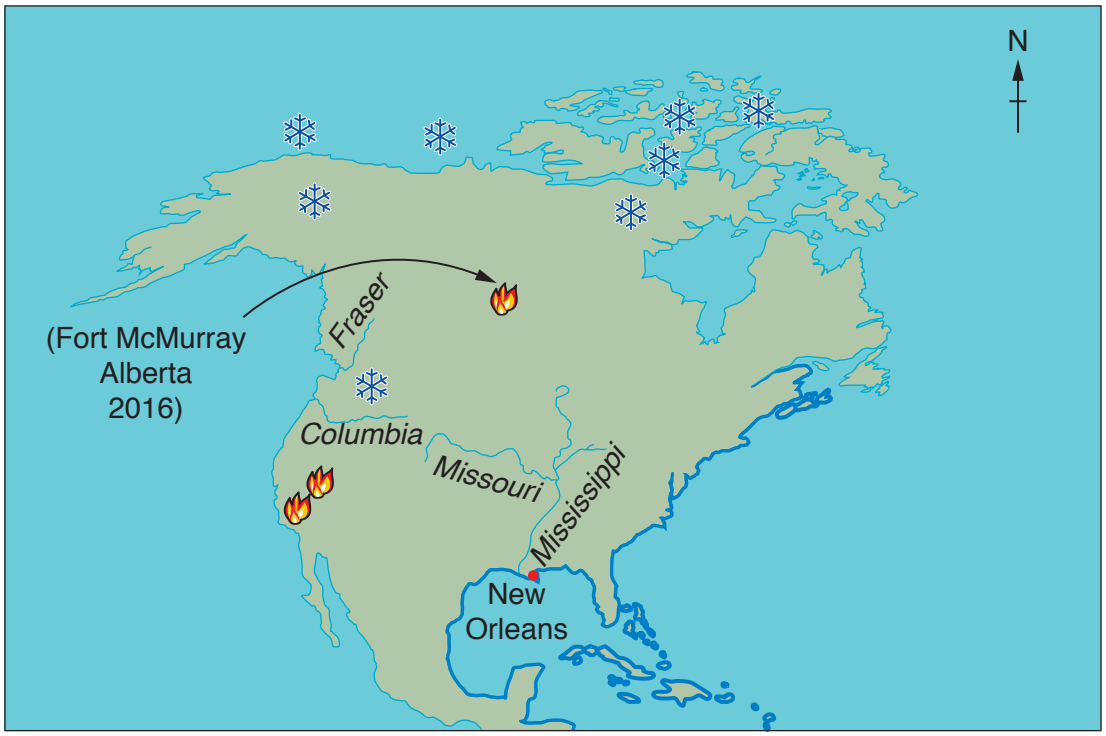

Fig. 4 for Question 6

Some possible consequences of global warming in North America

Key

- ice melt (glaciers, permafrost, ice shelves, sea ice)
- increased risk of forest fires
- river basins that are highly vulnerable to flooding
- coasts that are especially vulnerable to sea level rise

www.xtrapapers.com

BLANK PAGE

Permission to reproduce items where third-party owned material protected by copyright is included has been sought and cleared where possible. Every reasonable effort has been made by the publisher (UCLES) to trace copyright holders, but if any items requiring clearance have unwittingly been included, the publisher will be pleased to make amends at the earliest possible opportunity.

To avoid the issue of disclosure of answer-related information to candidates, all copyright acknowledgements are reproduced online in the Cambridge International Examinations Copyright Acknowledgements Booklet. This is produced for each series of examinations and is freely available to download at www.cie.org.uk after the live examination series.

Cambridge International Examinations is part of the Cambridge Assessment Group. Cambridge Assessment is the brand name of University of Cambridge Local Examinations Syndicate (UCLES), which is itself a department of the University of Cambridge.

© UCLES 2018