www.xtrapapers.com

Cambridge Assessment International Education

Cambridge Pre-U

GEOGRAPHY **9768/04**

Paper 4 Research Topic **October/November 2020**

INSERT **1 hour 30 minutes**

INFORMATION

- This insert contains all the resources referred to in the questions.
- You may annotate this insert and use the blank spaces for planning. **Do not write your answers** on the insert.

This syllabus is regulated for use in England, Wales and Northern Ireland as a Cambridge International Level 3 Pre-U Certificate.

This document has **12** pages. Blank pages are indicated.

DC (MB) 208030
© UCLES 2020

PapaCambridge

www.xtrapapers.com

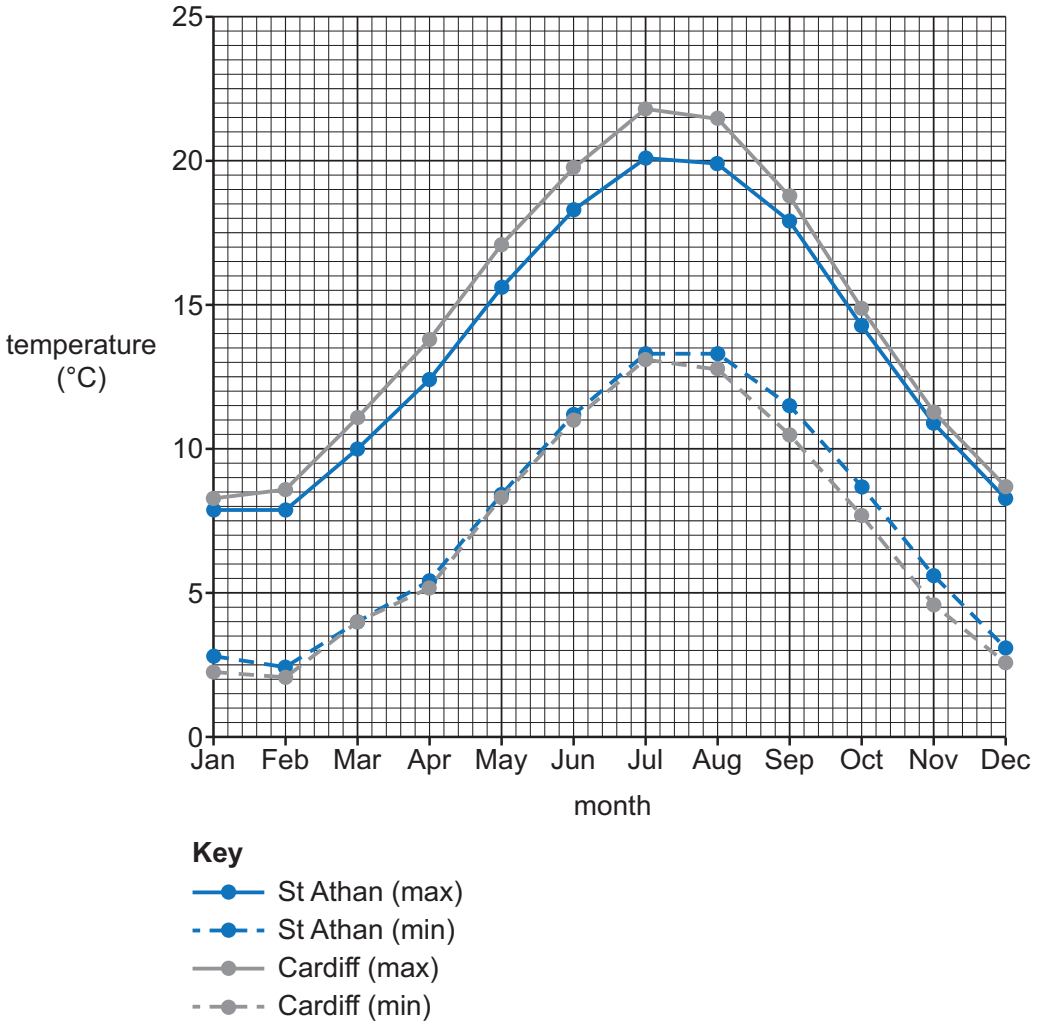

Fig. 1.1 for Question 1

Average monthly maximum and minimum temperatures for St Athan and Cardiff

Permission to reproduce items where third-party owned material protected by copyright is included has been sought and cleared where possible. Every reasonable effort has been made by the publisher (UCLES) to trace copyright holders, but if any items requiring clearance have unwittingly been included, the publisher will be pleased to make amends at the earliest possible opportunity.

To avoid the issue of disclosure of answer-related information to candidates, all copyright acknowledgements are reproduced online in the Cambridge Assessment International Education Copyright Acknowledgements Booklet. This is produced for each series of examinations and is freely available to download at www.cambridgeinternational.org after the live examination series.

Cambridge Assessment International Education is part of the Cambridge Assessment Group. Cambridge Assessment is the brand name of the University of Cambridge Local Examinations Syndicate (UCLES), which itself is a department of the University of Cambridge.

© UCLES 2020

PapaCambridge

www.xtrapapers.com

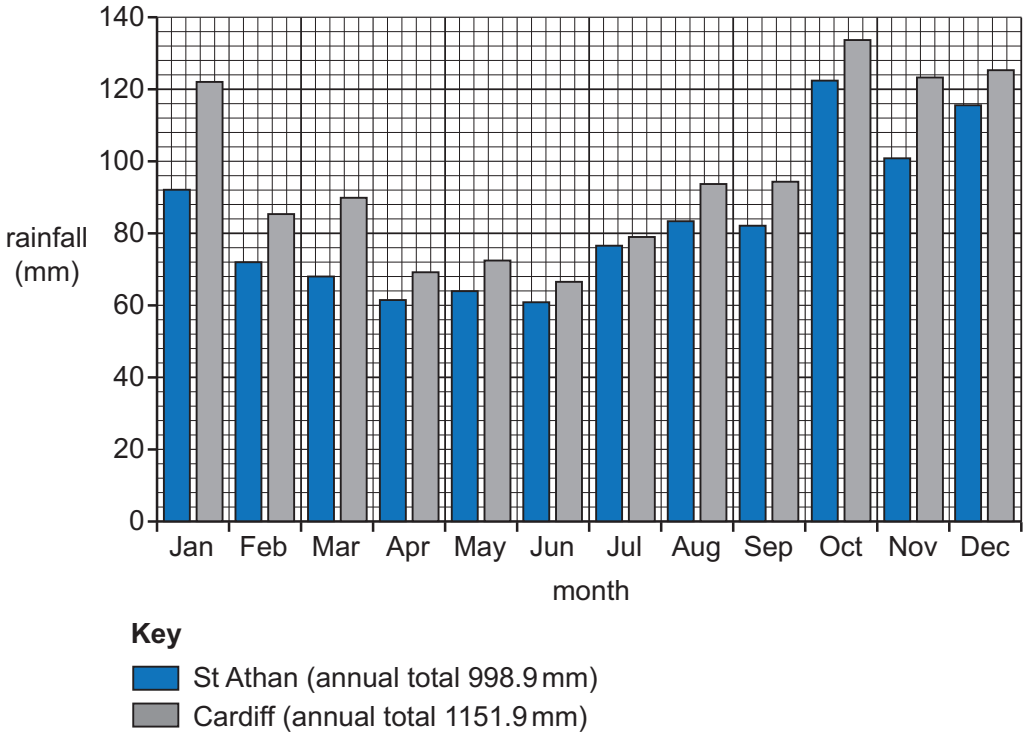

Fig. 1.2 for Question 1

Average monthly rainfall totals for St Athan and Cardiff

PapaCambridge

www.xtrapapers.com

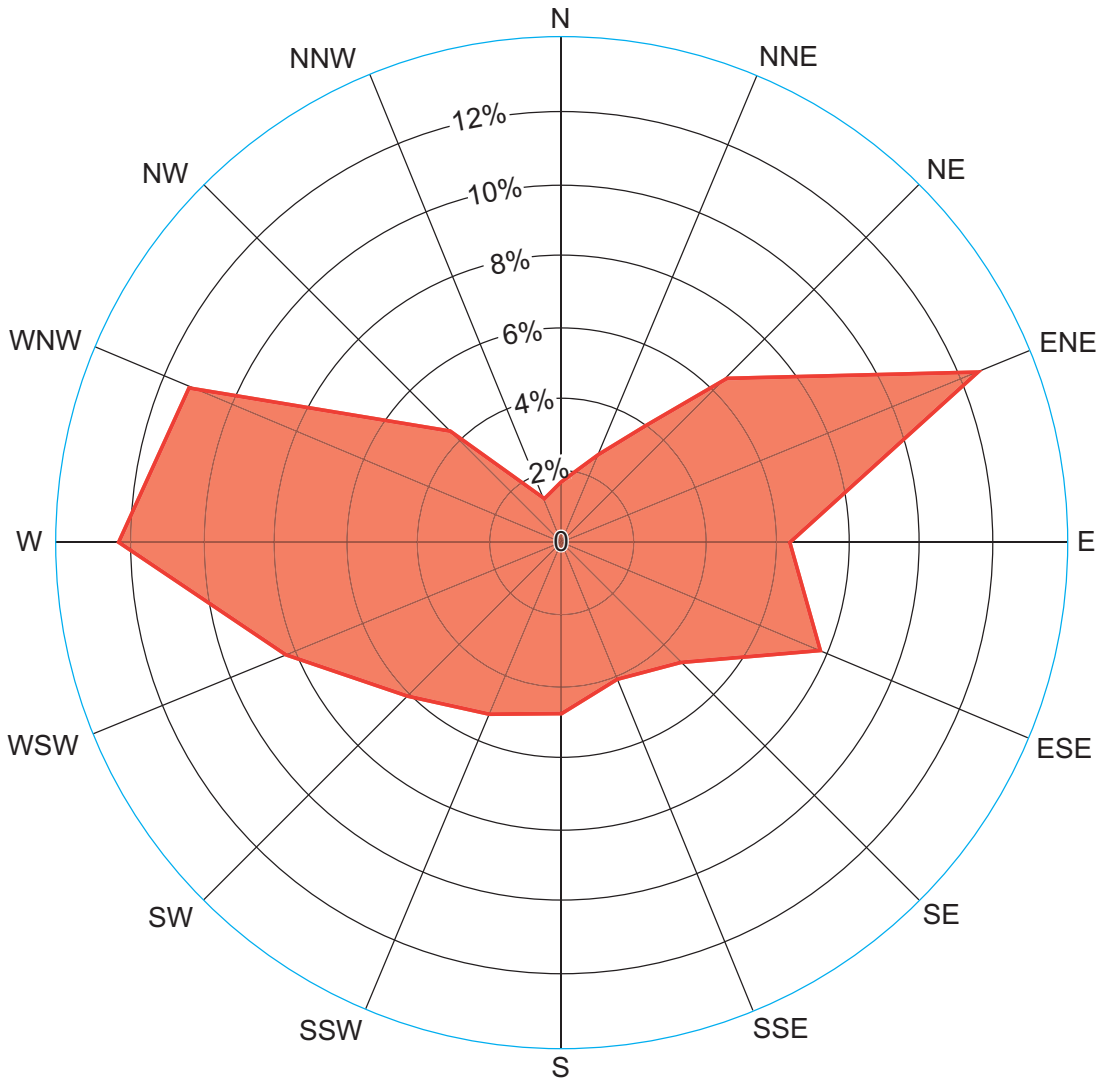

Fig. 1.3 for Question 1

Average wind direction percentages in October for Cardiff from 2001 to 2018

PapaCambridge

www.xtrapapers.com

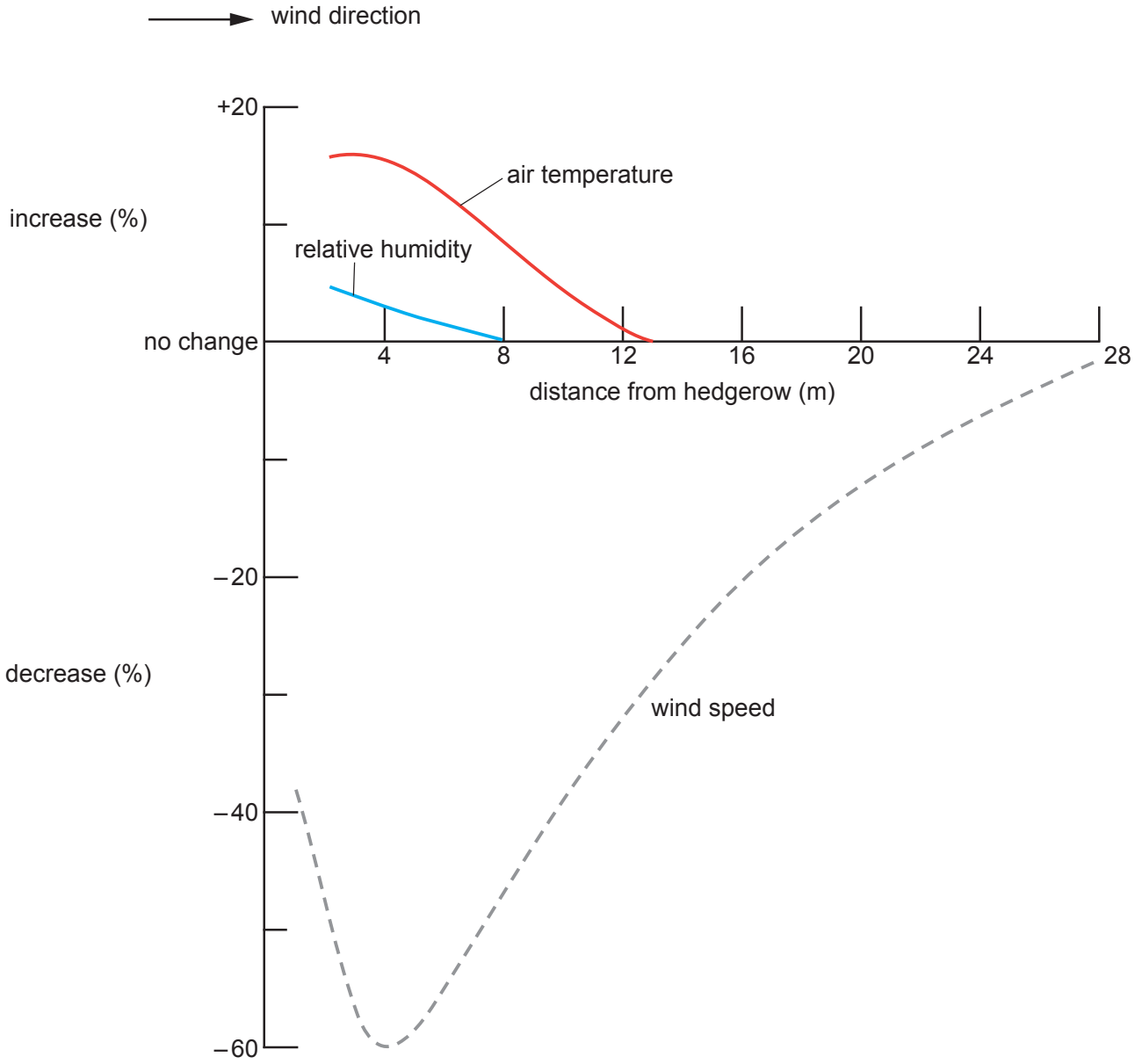

Fig. 2.1 for Question 2

The impact of a one-metre high hedgerow on air temperature, relative humidity and wind speed

PapaCambridge

www.xtrapapers.com

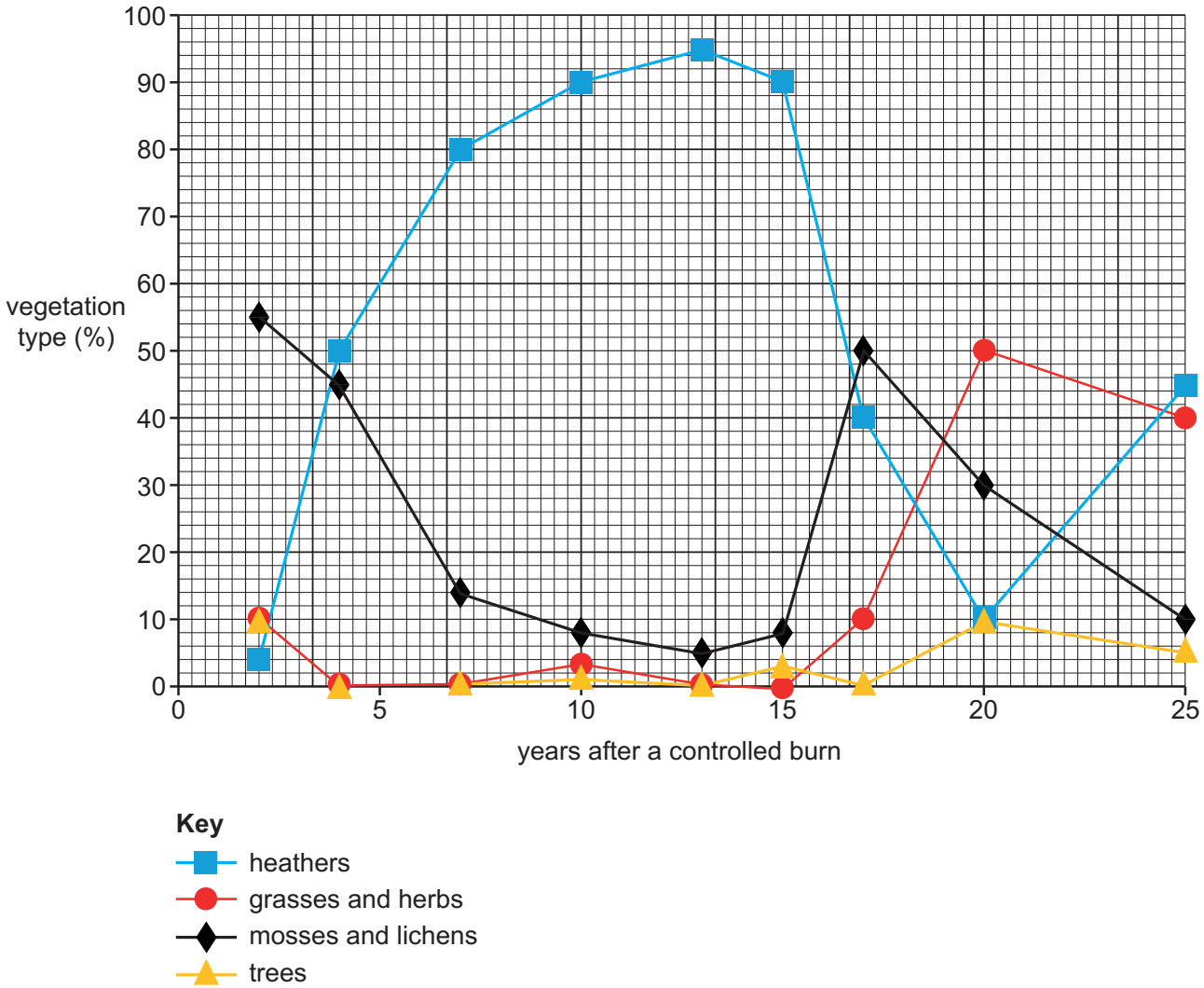

Fig. 5.1 for Question 5

Changes in percentage cover of selected vegetation types over time after a controlled burn on a heather moorland ecosystem in the North York Moors National Park

PapaCambridge

www.xtrapapers.com

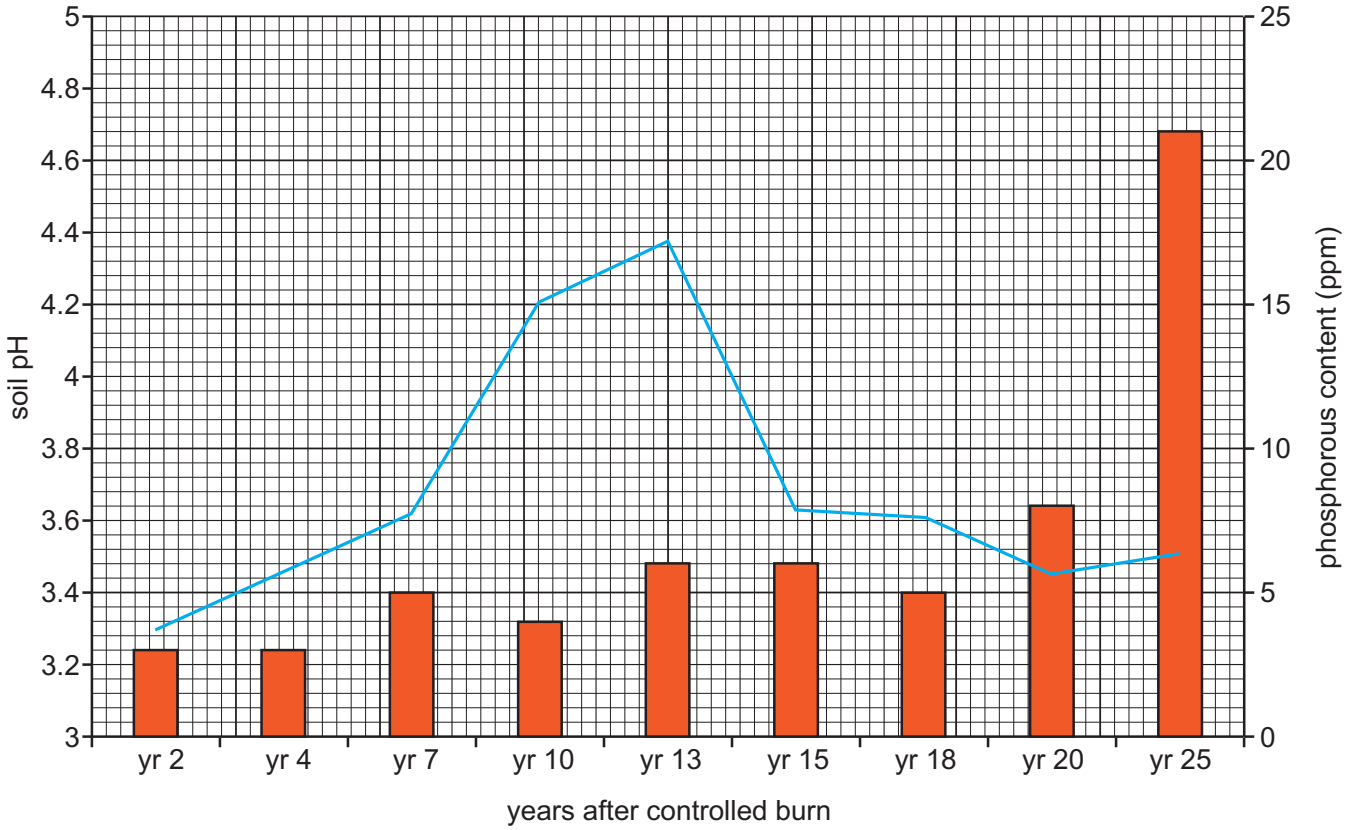

Fig. 5.2 for Question 5

Phosphorous content and pH of soils on heather moorland over time after a controlled burn

Key

phosphorus parts per million (ppm)

pH

PapaCambridge

www.xtrapapers.com

Fig. 6.1 for Question 6

Negative impacts of selected human activities on freshwater ecosystems in the state of Maine, USA

	PHYSICAL IMPACTS							IMPACTS ON WATER CHEMISTRY					
HUMAN ACTIVITIES	Habitat loss/degradation	Channel morphology modification	Sediment quality and quantity	Coarse woody debris	Vegetation reduction	Temperature change	Impeded passage	Nutrient enrichment	pH and alkalinity	Aluminium	Mercury and trace metals	Salt	Pesticides
Dams and bridges	X	X	X			X	X						
Stream flow modification		X	X	X		X							
Water extraction	X					X							
Mining			X						X	X	X		
Deforestation		X	X	X	X	X		X					
Agriculture	X		X	X	X	X		X	X				X
Residential/commercial development	X	X	X	X	X	X		X				X	X
Roads			X									X	
Point source pollution						X		X			X		
Invasive species	X												
Aquaculture								X					
Climate change	X					X							

Key

X = negative impact

PapaCambridge

www.xtrapapers.com

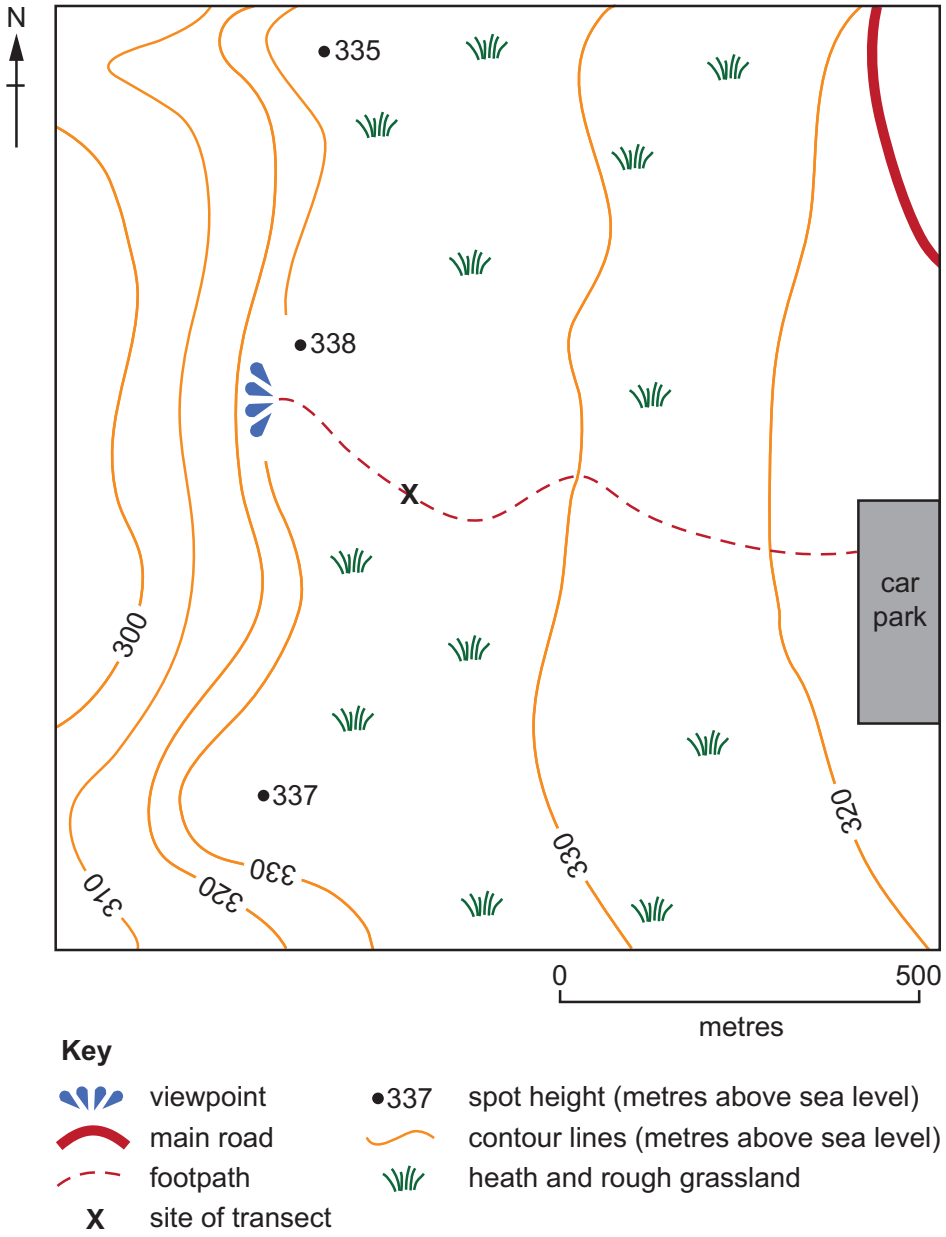

Fig. 9.1 for Question 9

Map to show the location of a footpath in a part of upland UK

PapaCambridge

www.xtrapapers.com

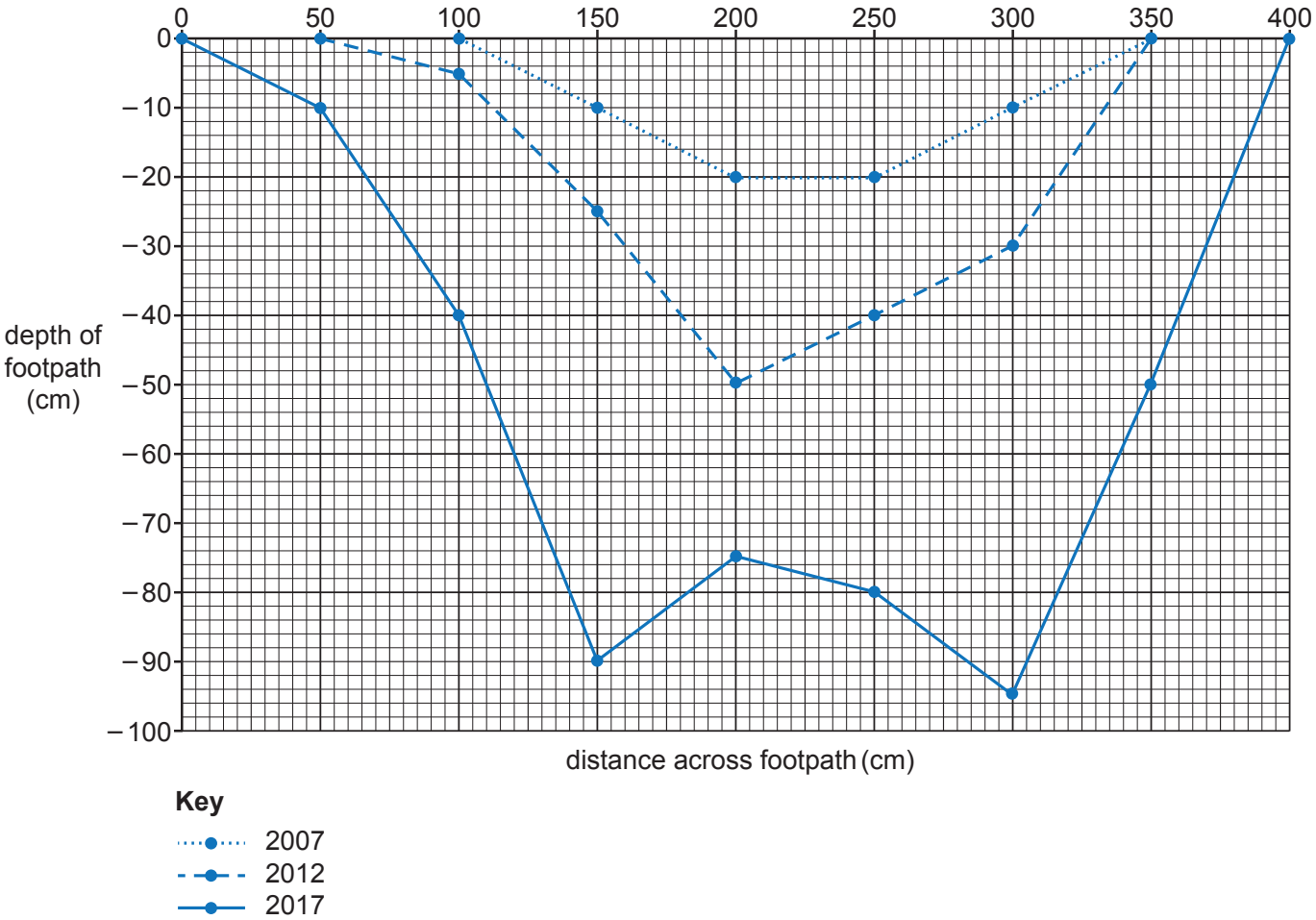

Fig. 9.2 for Question 9

Cross sections of part of the footpath at site X shown on Fig. 9.1 for 2007, 2012 and 2017

PapaCambridge

www.xtrapapers.com

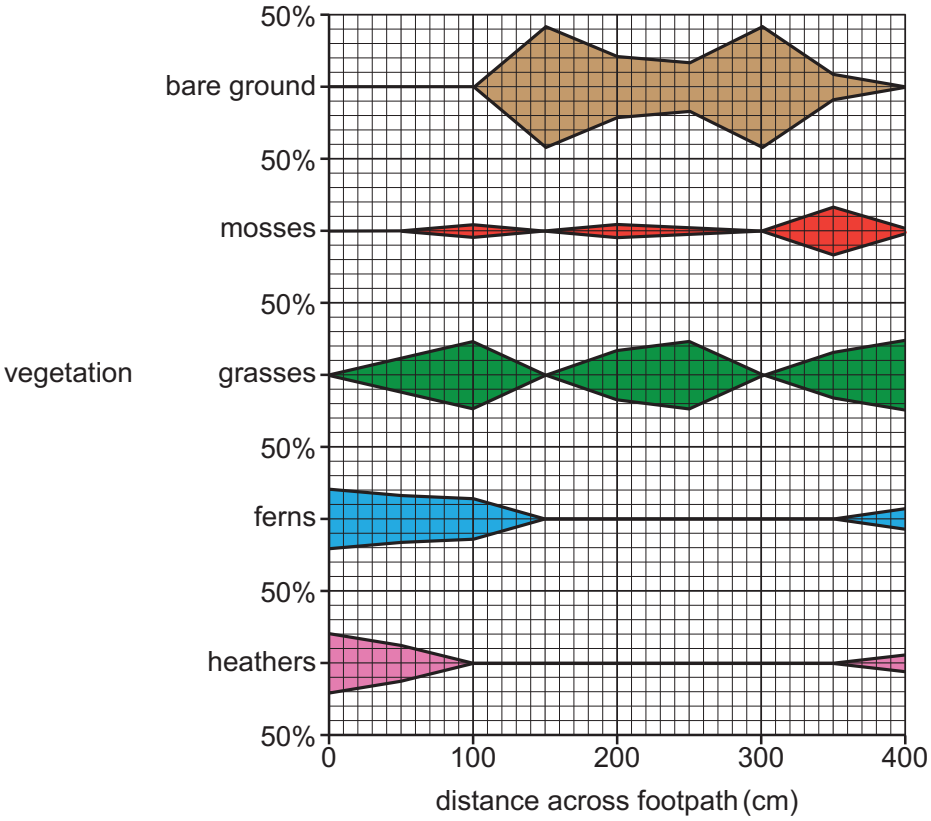

Fig. 9.3 for Question 9

Kite diagram of vegetation across the footpath at site X, 2017

PapaCambridge

www.xtrapapers.com

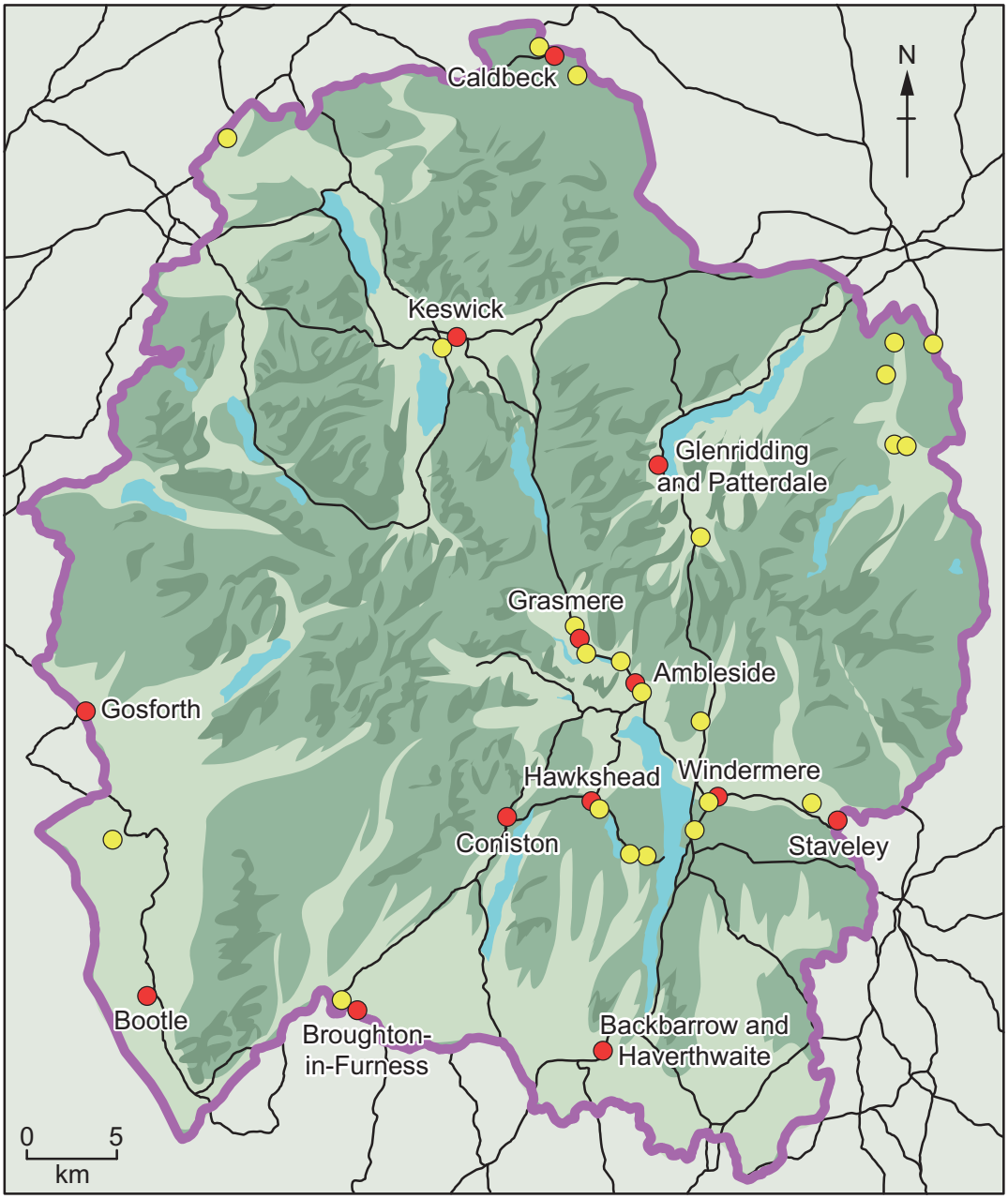

Fig. 10.1 for Question 10

Rural service centres and conservation areas in the Lake District National Park, England

Key

- rural service centre
- conservation area
- roads
- lakes
- Lake District National Park boundary

PapaCambridge